Cé mhéad balún?

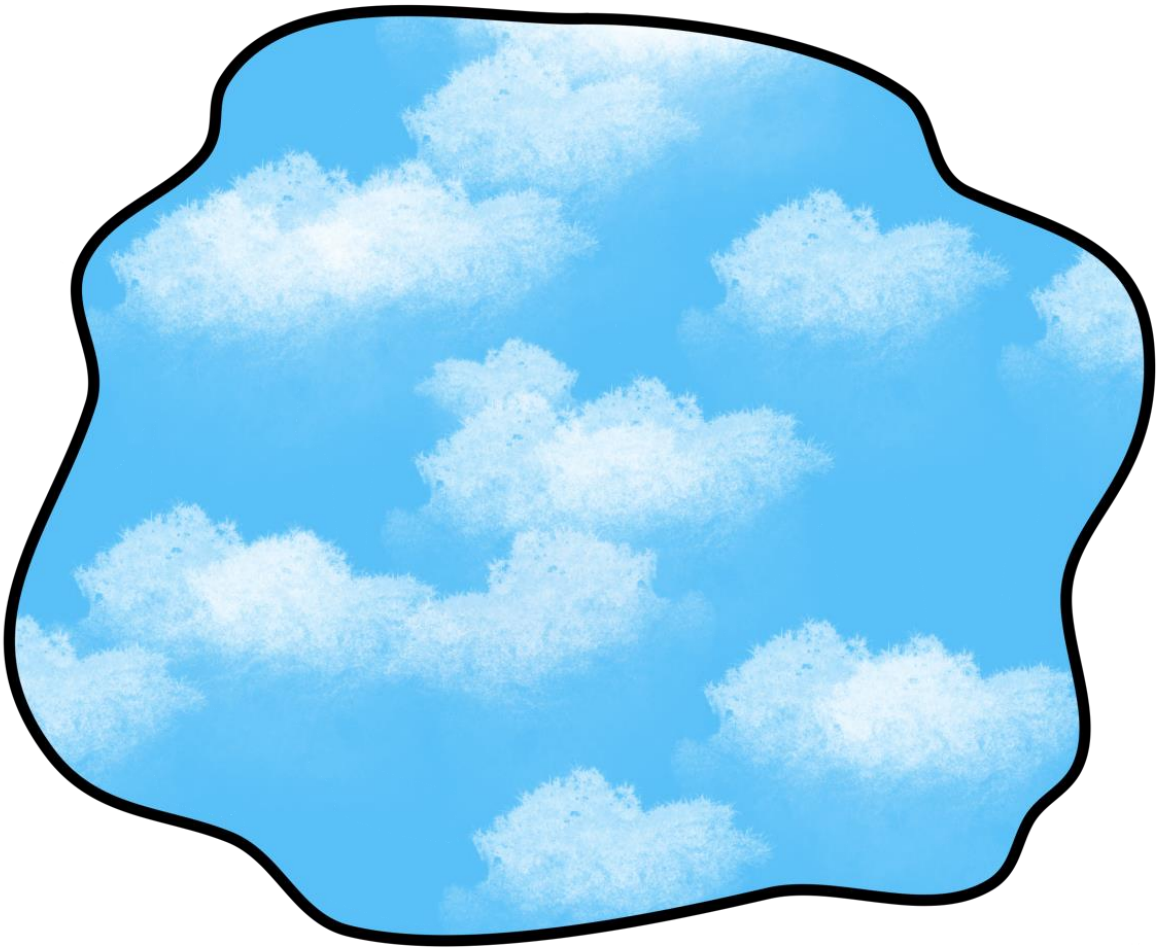

a naid

Seomra Ranga © Seomra Ranga 2020 www.seomraranga.com

Cé mhéad balún?

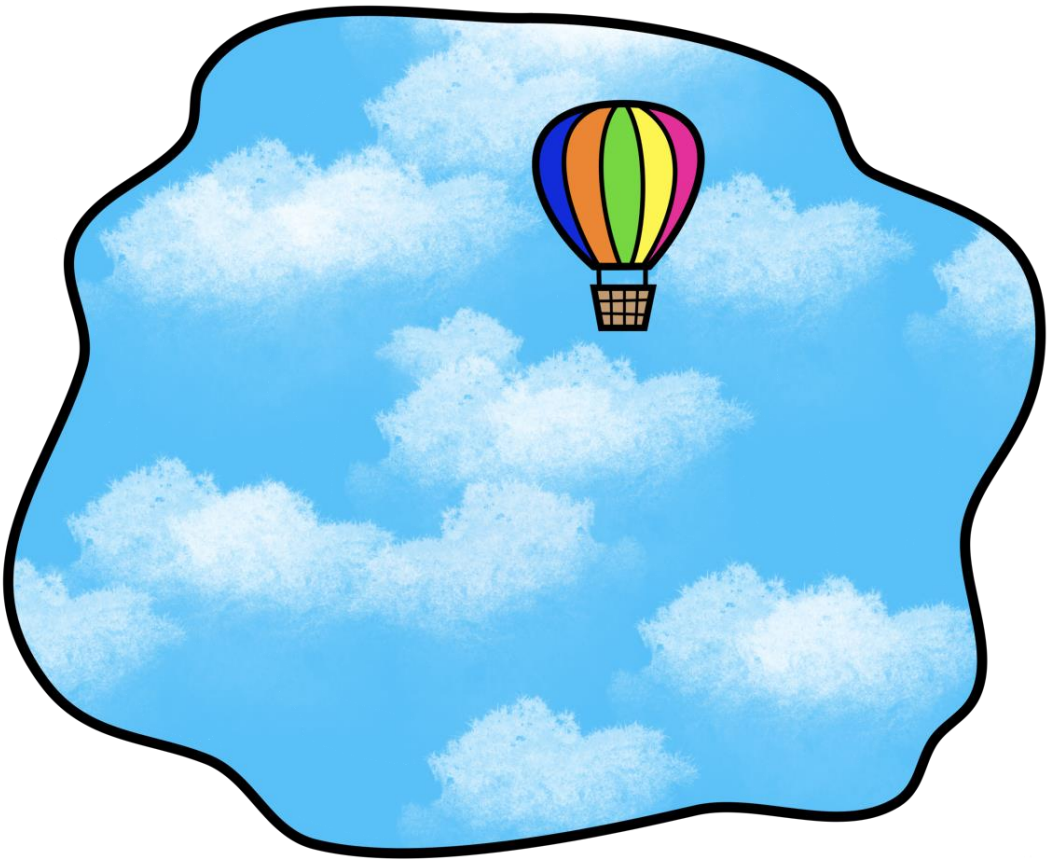

a haon

Seomra Ranga © Seomra Ranga 2020 www.seomraranga.com

Cé mhéad balún?

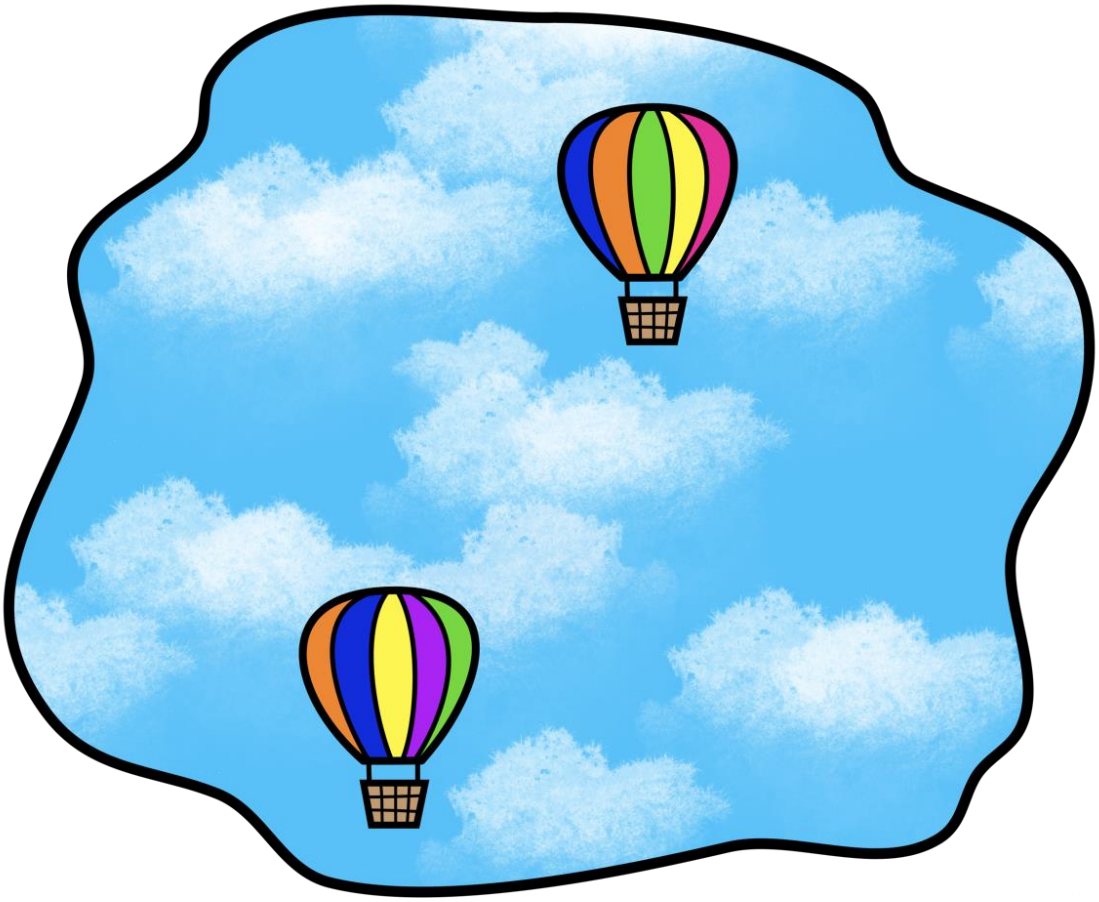

a dó

Seomra Ranga © Seomra Ranga 2020 www.seomraranga.com

Cé mhéad balún?

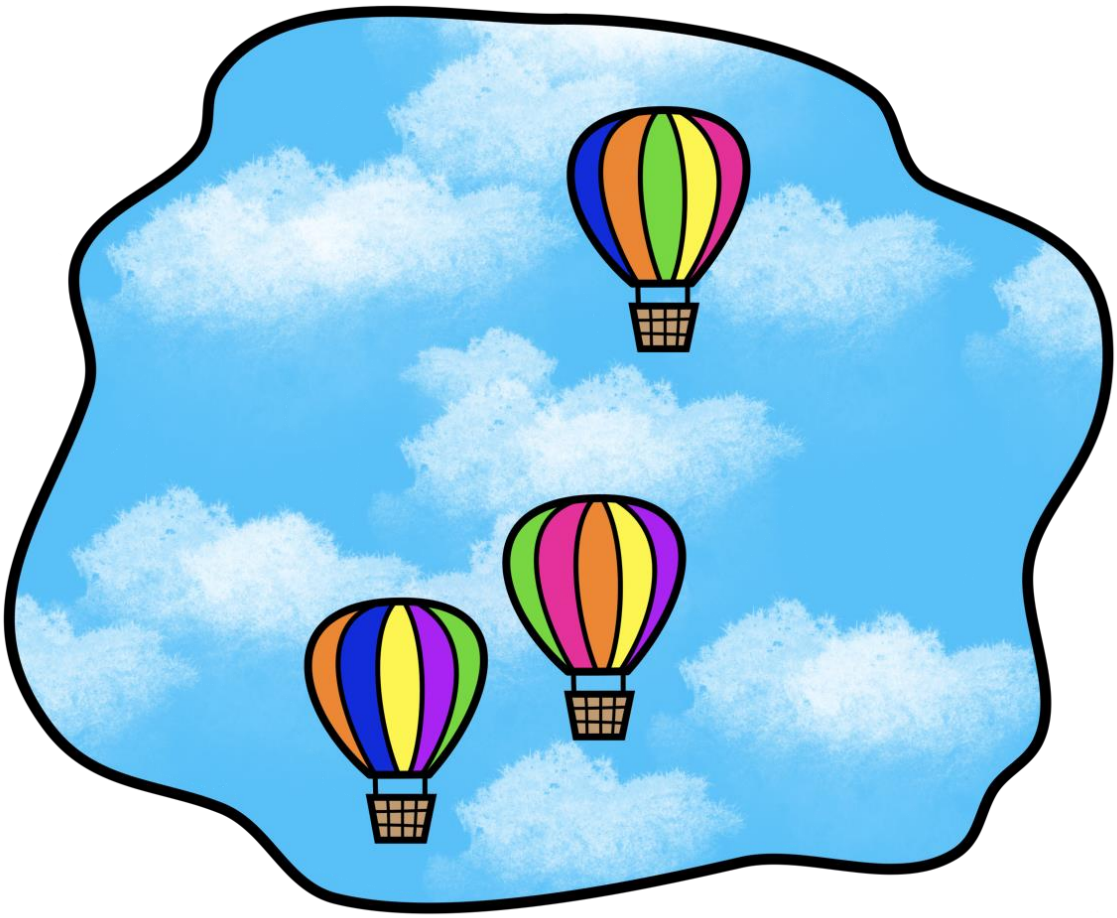

a trí

Seomra Ranga © Seomra Ranga 2020 www.seomraranga.com

Cé mhéad balún?

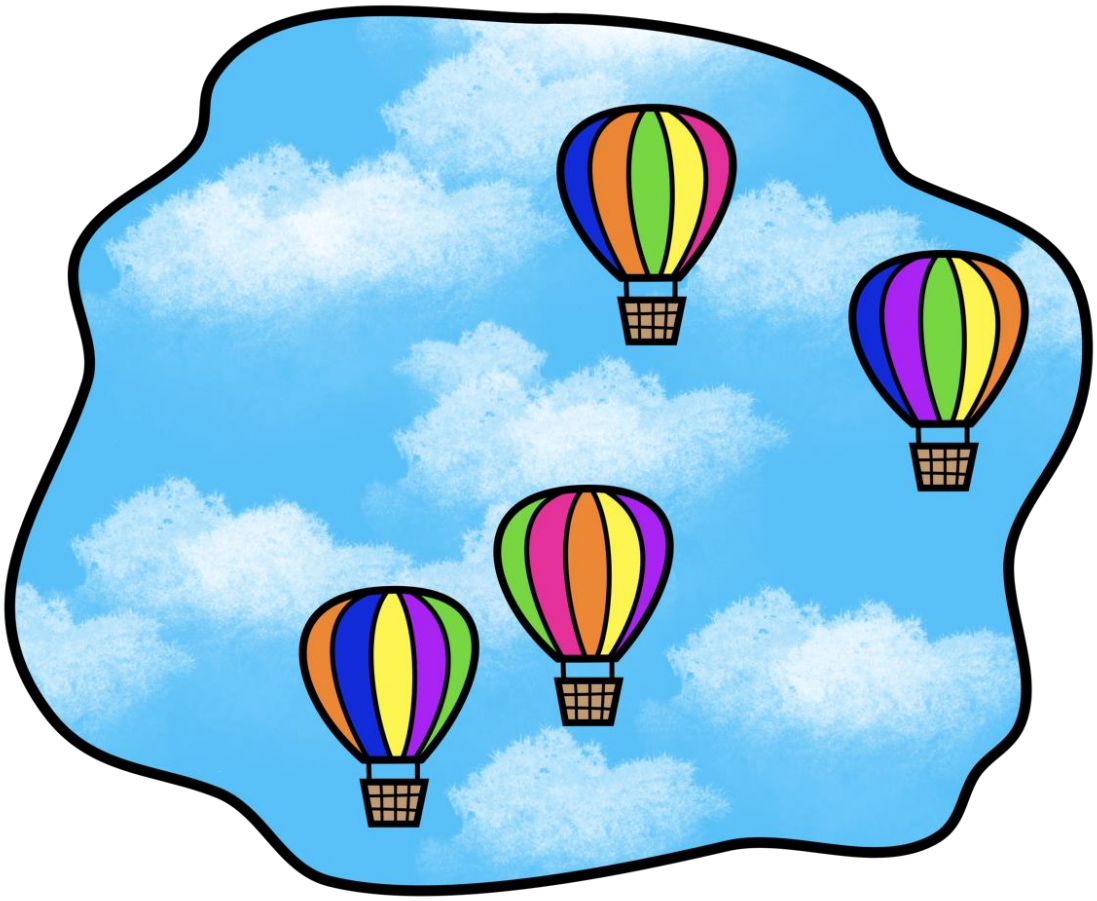

a ceathair

Seomra Ranga © Seomra Ranga 2020 www.seomraranga.com

Cé mhéad balún?

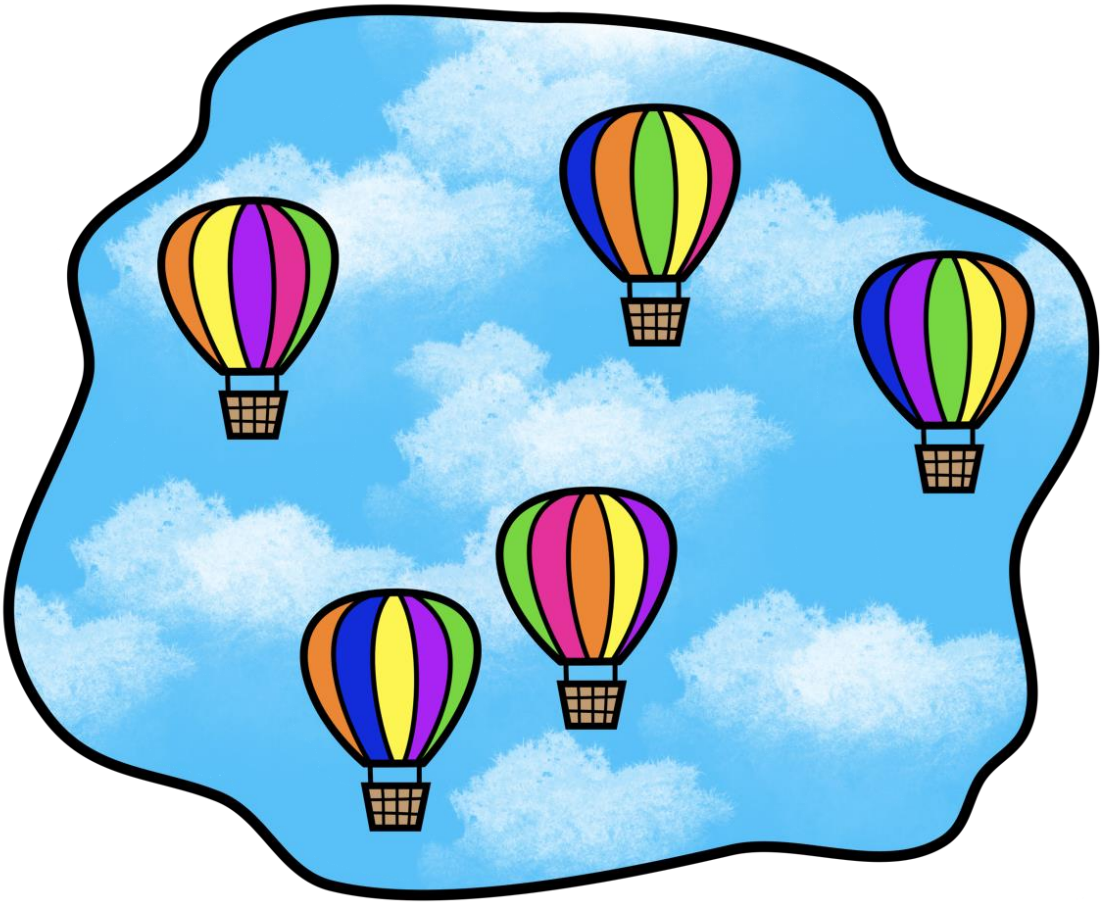

a cúig

Seomra Ranga © Seomra Ranga 2020 www.seomraranga.com

Cé mhéad balún?

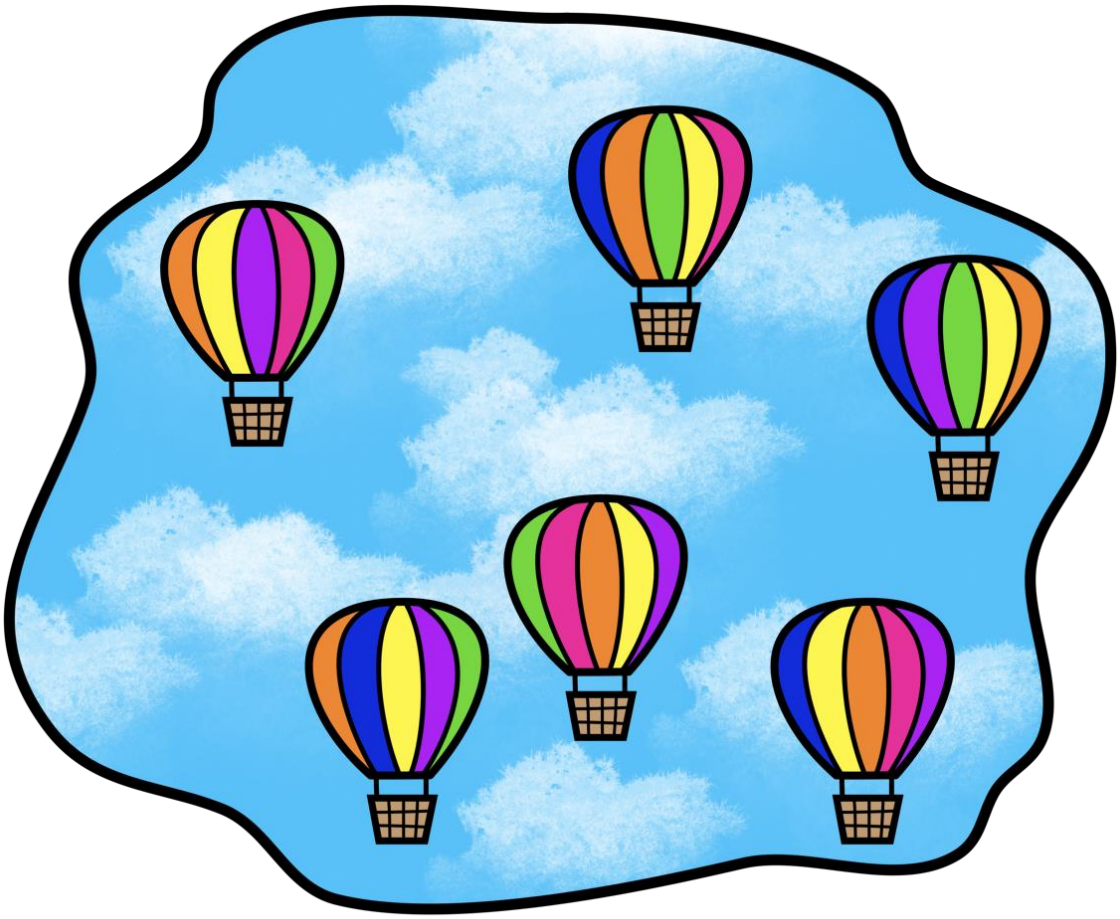

a sé

Seomra Ranga © Seomra Ranga 2020 www.seomraranga.com

Cé mhéad balún?

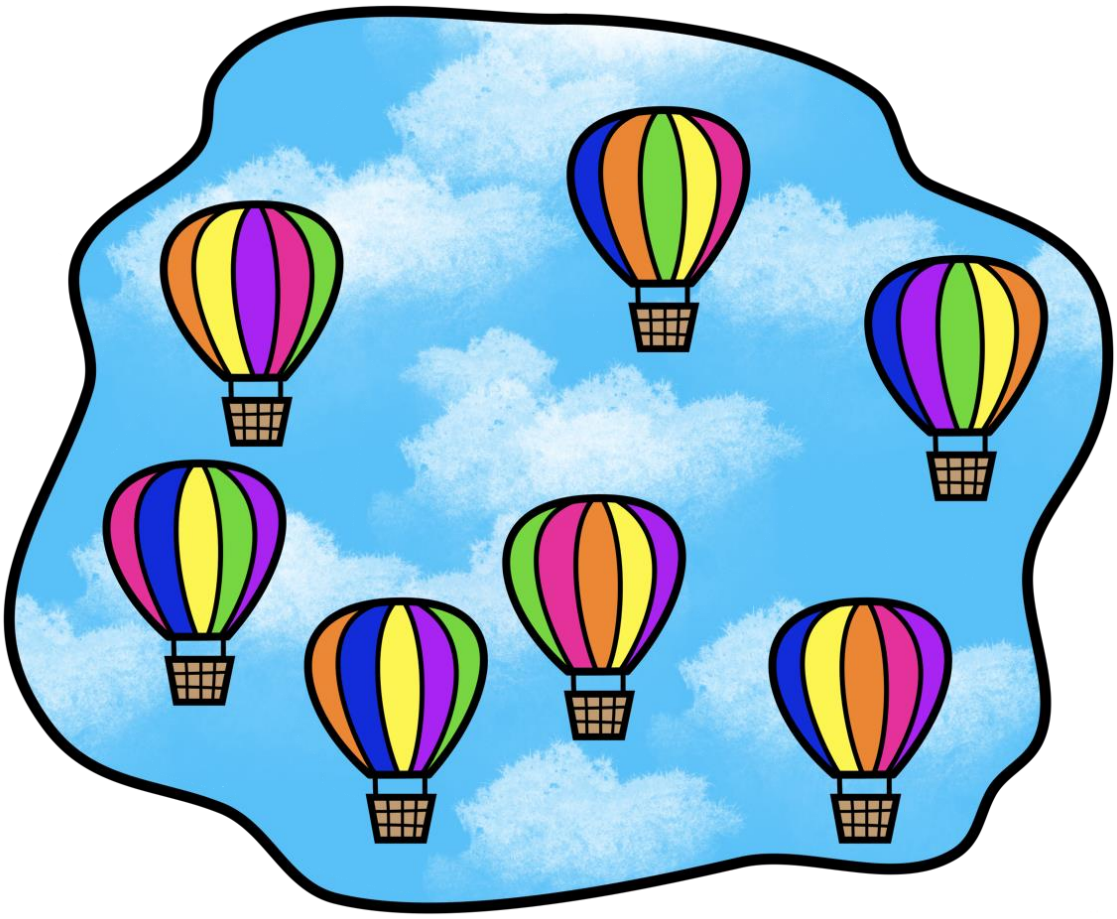

a seacht

Seomra Ranga © Seomra Ranga 2020 www.seomraranga.com

Cé mhéad balún?

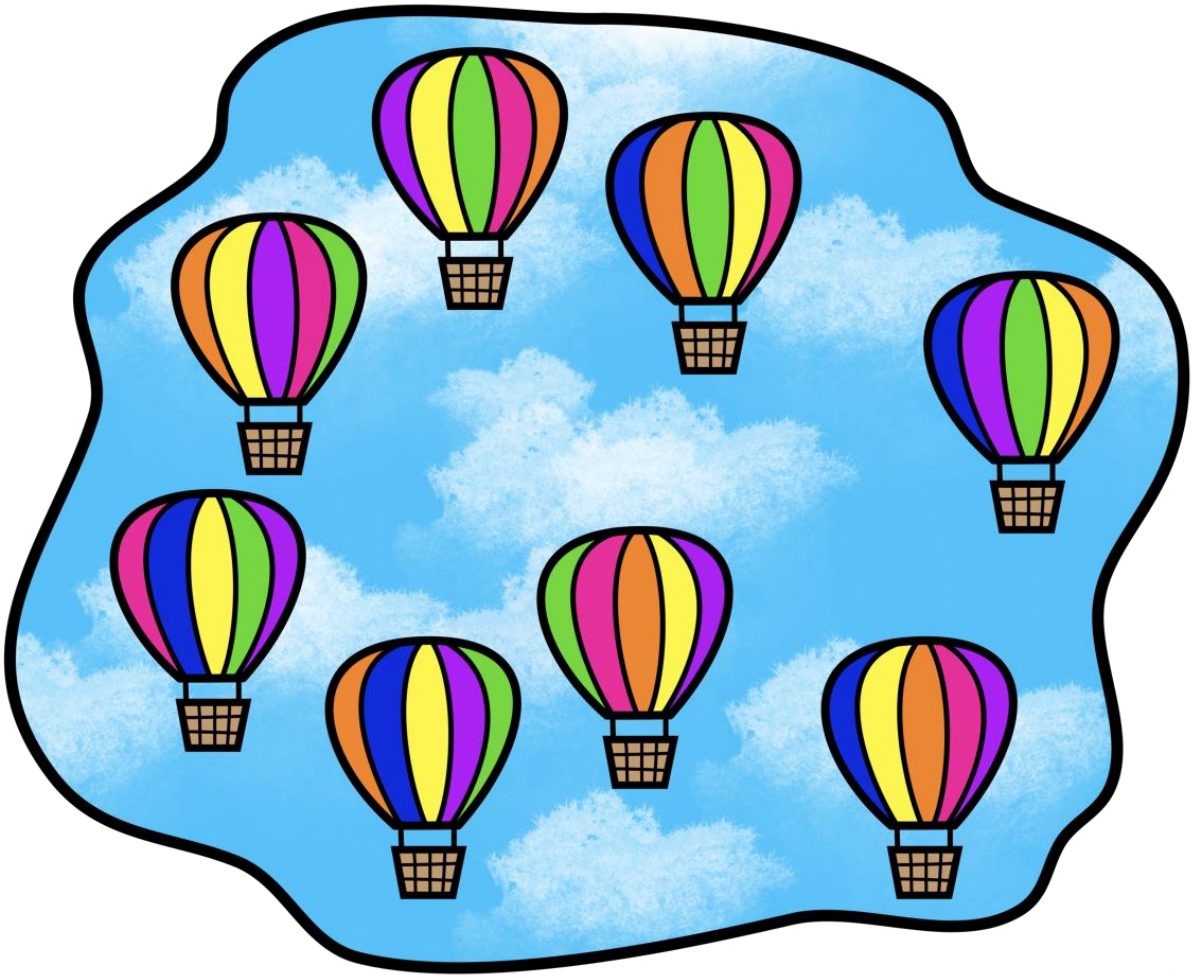

a hocht

Seomra Ranga © Seomra Ranga 2020 www.seomraranga.com

Cé mhéad balún?

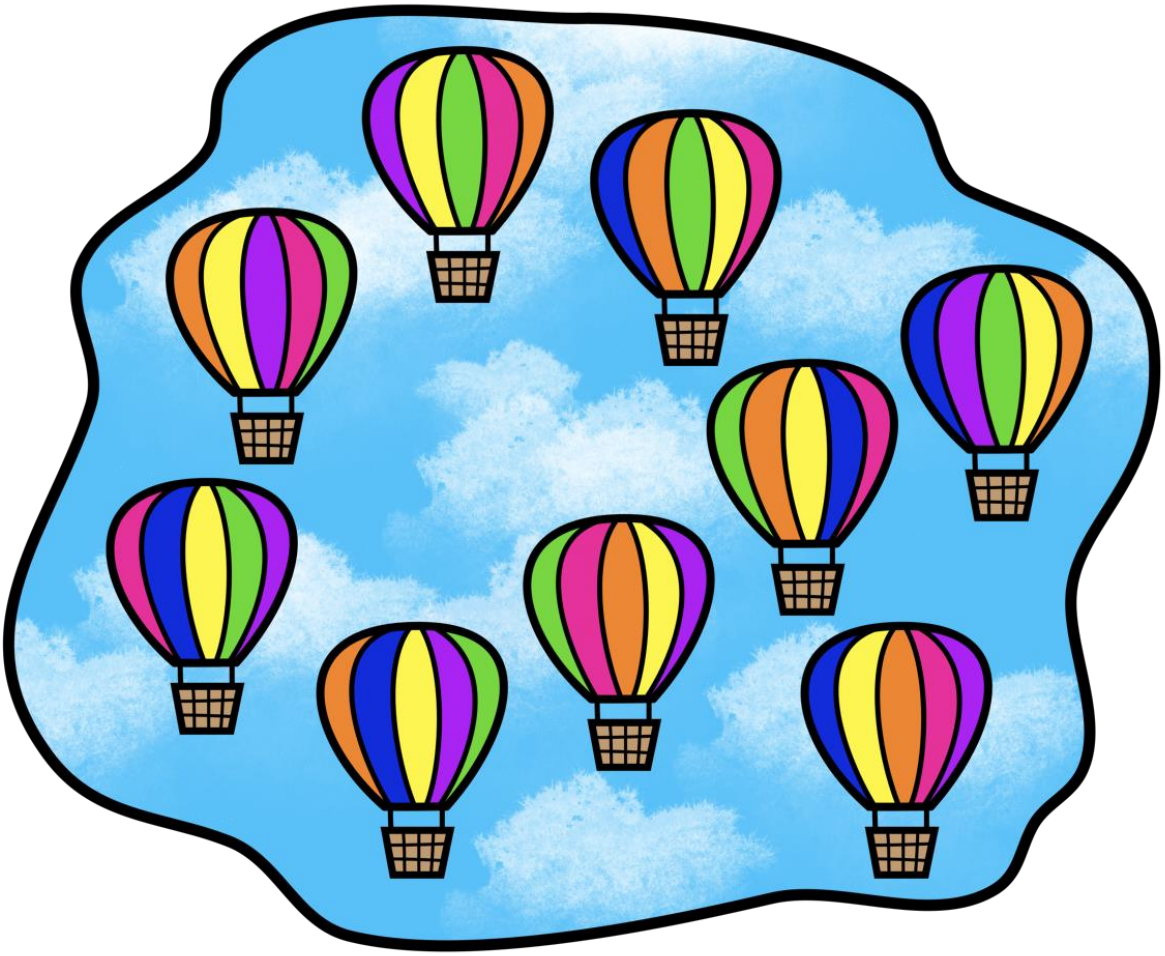

a naoi

Seomra Ranga © Seomra Ranga 2020 www.seomraranga.com

Cé mhéad balún?

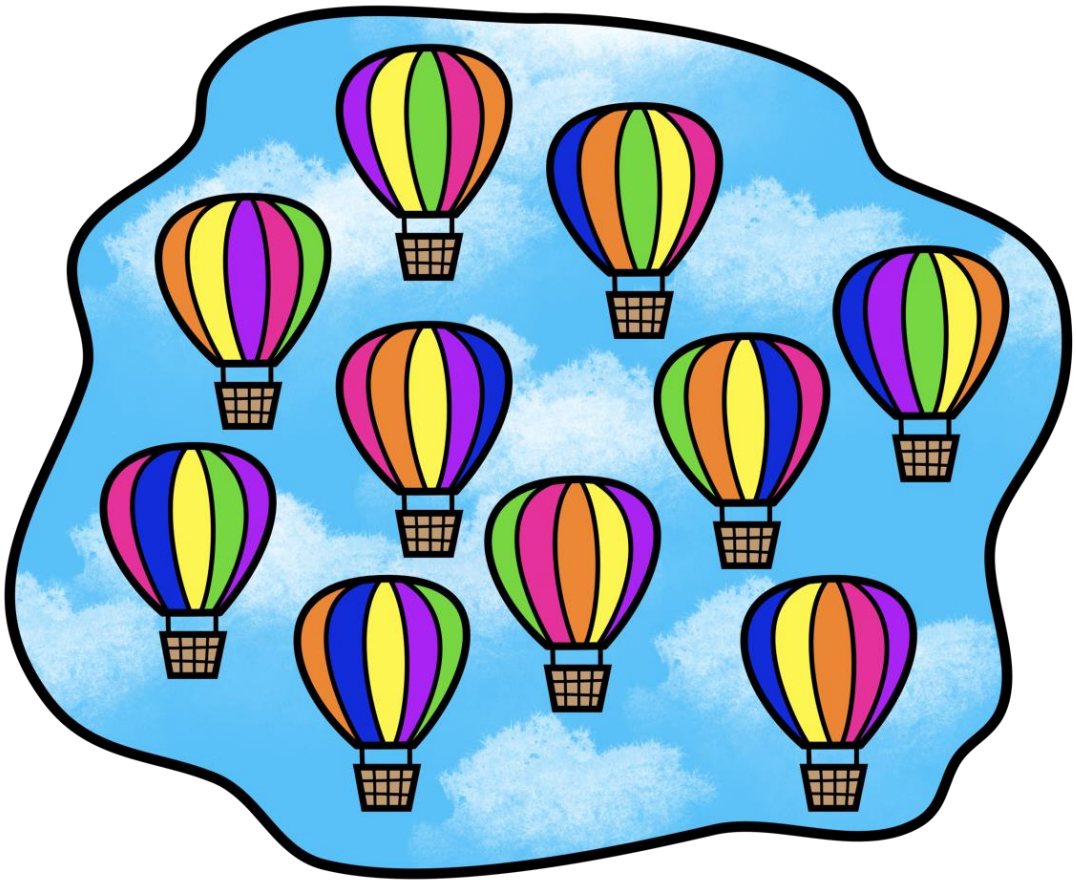

a deich

Seomra Ranga © Seomra Ranga 2020 www.seomraranga.com

Cé mhéad balún?

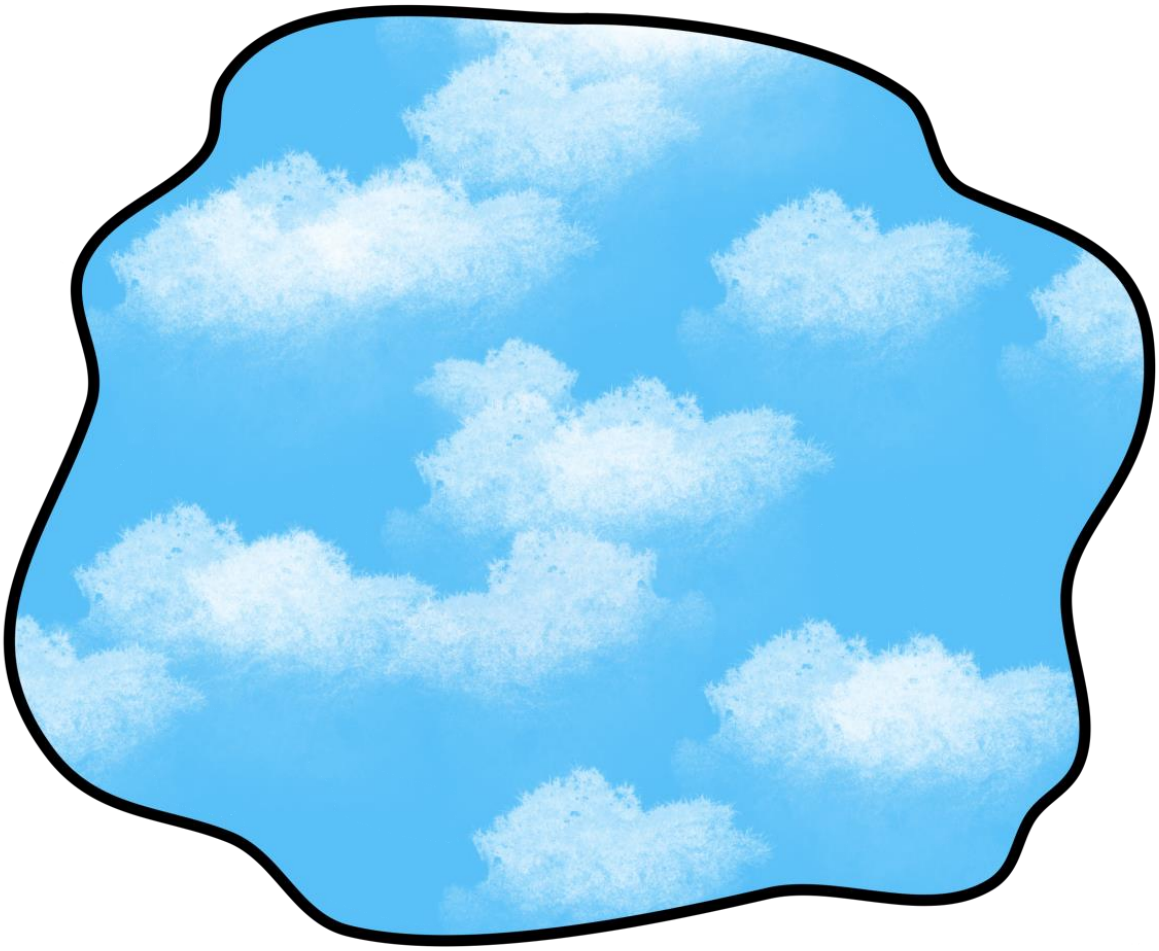

0 (a naid)

Seomra Ranga © Seomra Ranga 2020 www.seomraranga.com

Cé mhéad balún?

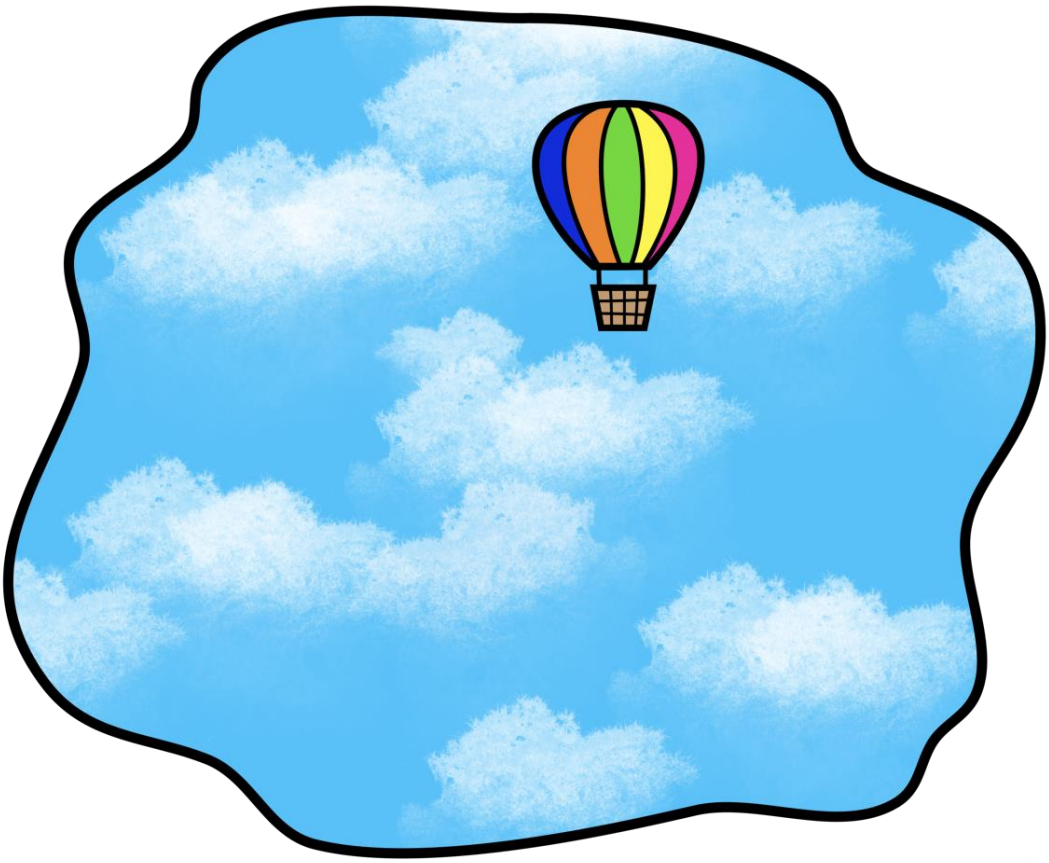

I (a haon)

Seomra Ranga © Seomra Ranga 2020 www.seomraranga.com

Cé mhéad balún?

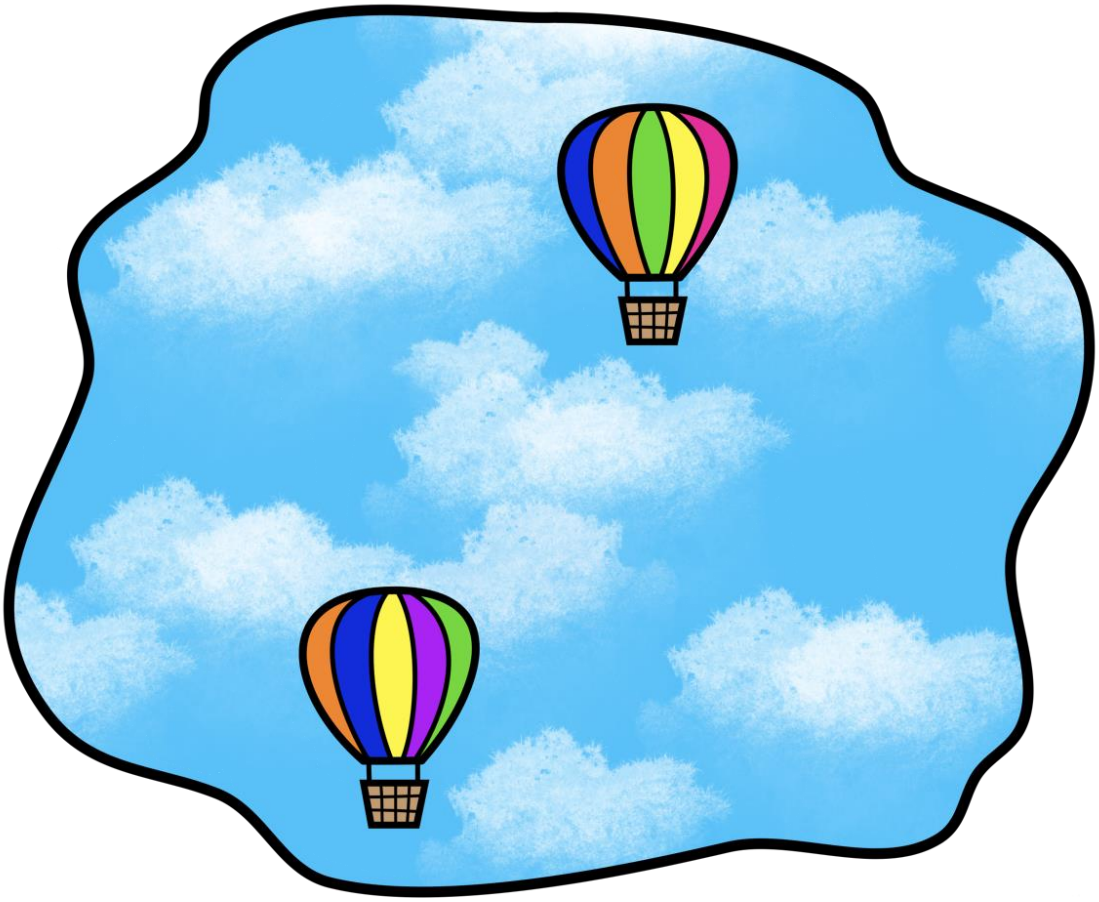

2 (a dó)

Seomra Ranga © Seomra Ranga 2020 www.seomraranga.com

Cé mhéad balún?

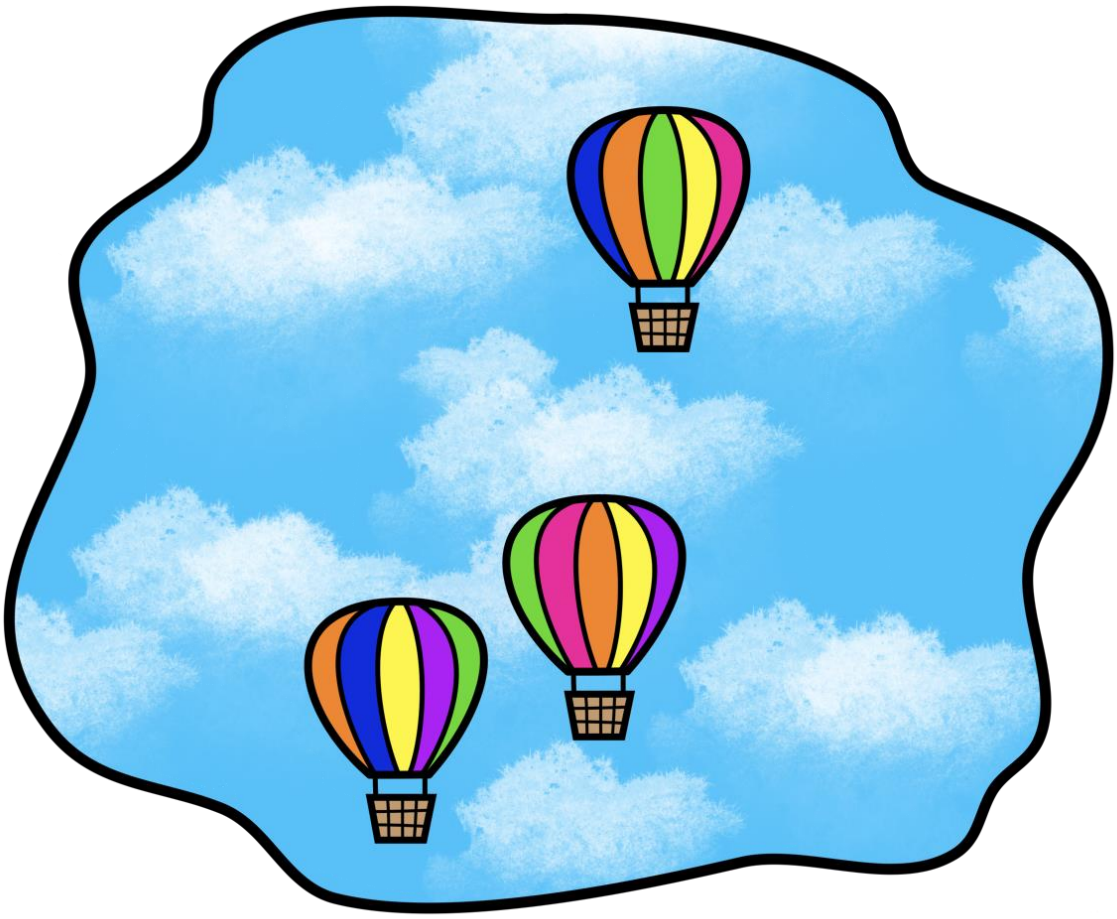

3 (a trí)

Seomra Ranga © Seomra Ranga 2020 www.seomraranga.com

Cé mhéad balún?

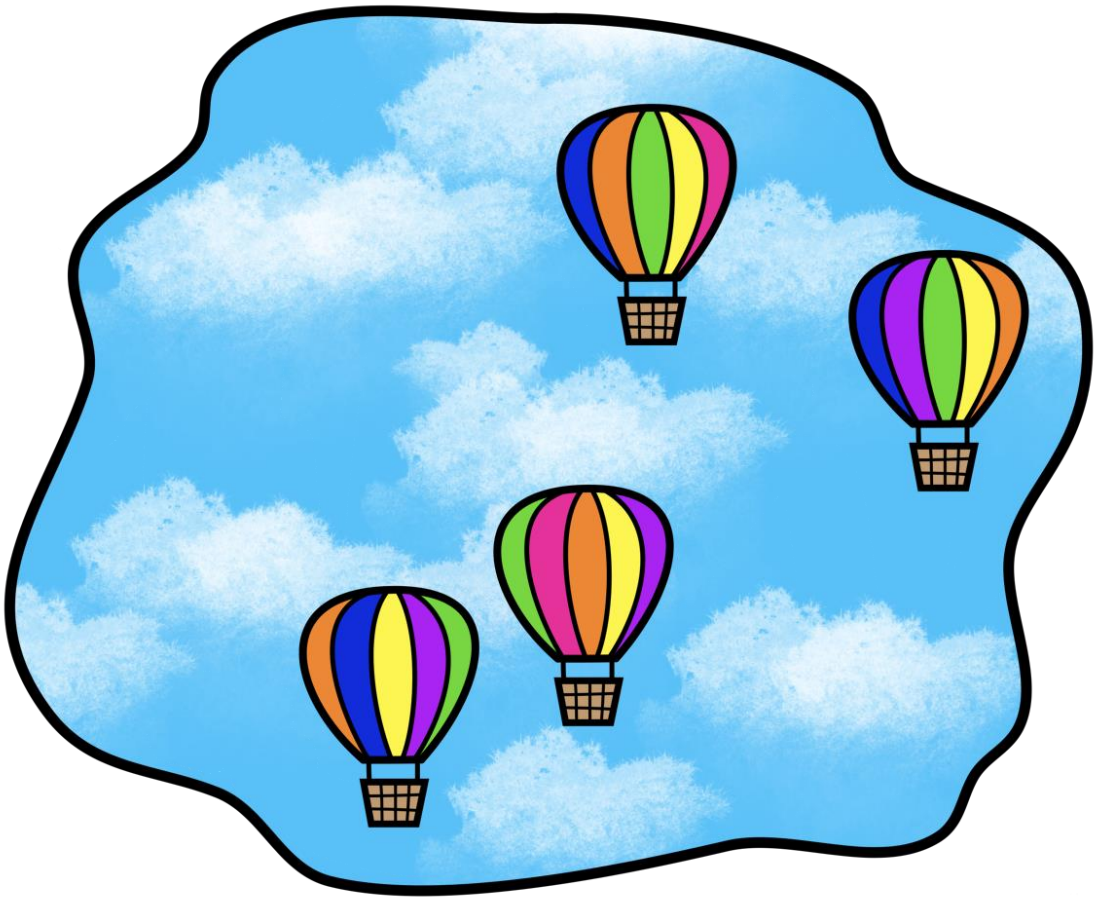

4 (a ceathair)

Seomra Ranga © Seomra Ranga 2020 www.seomraranga.com

Cé mhéad balún?

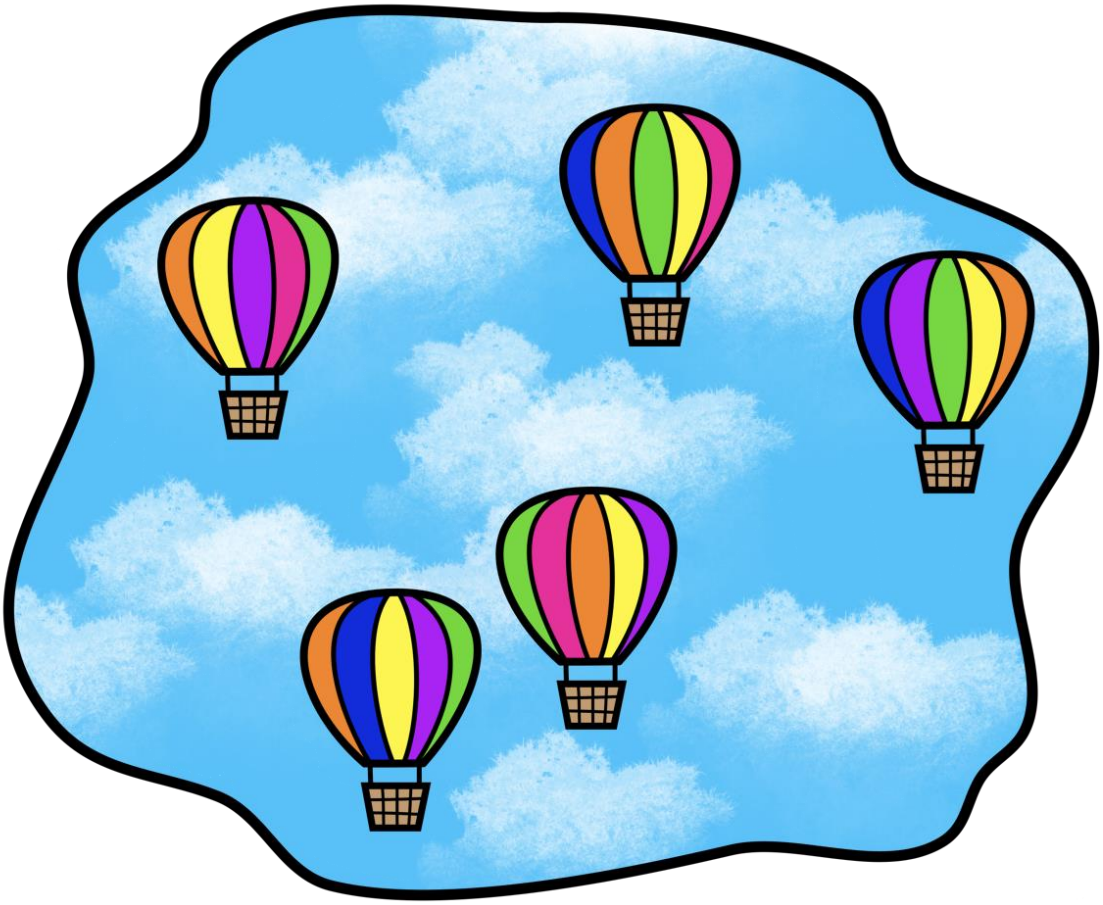

5 (a cúig)

Seomra Ranga © Seomra Ranga 2020 www.seomraranga.com

Cé mhéad balún?

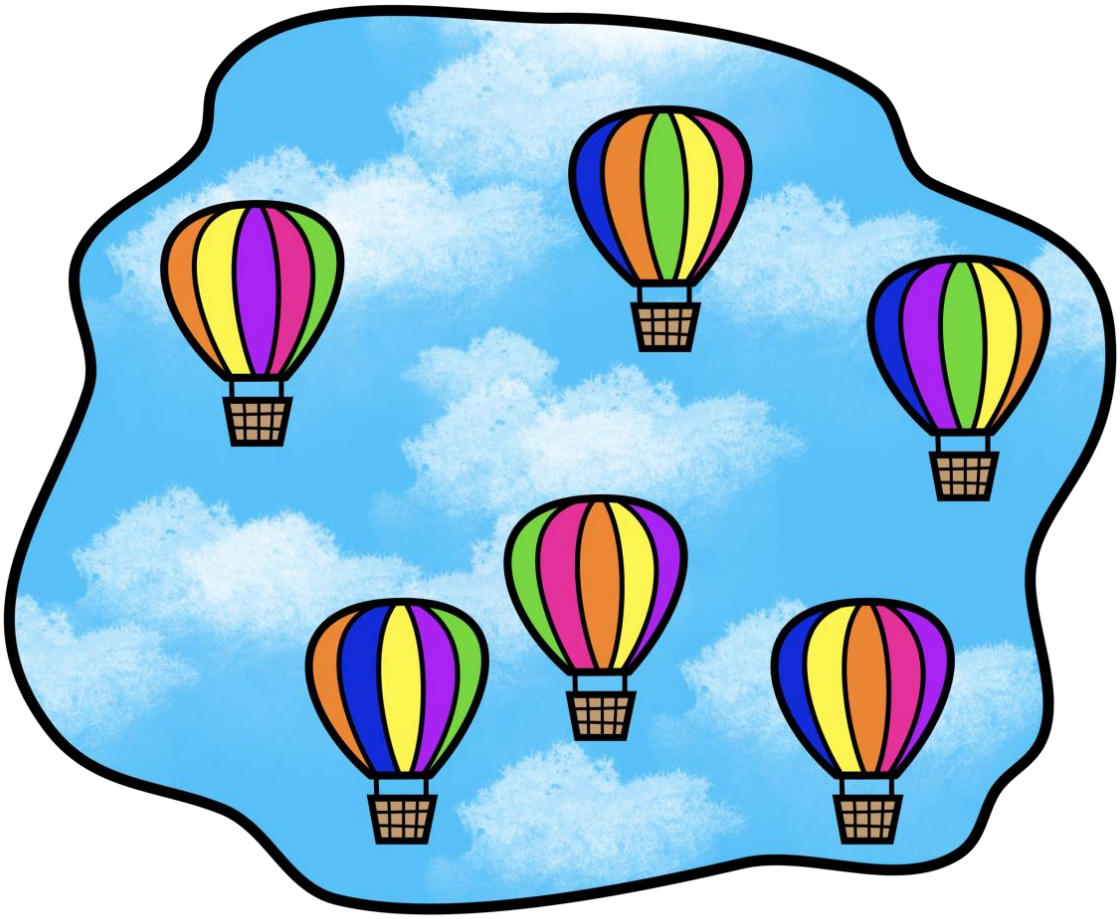

6 (a sé)

Seomra Ranga © Seomra Ranga 2020 www.seomraranga.com

Cé mhéad balún?

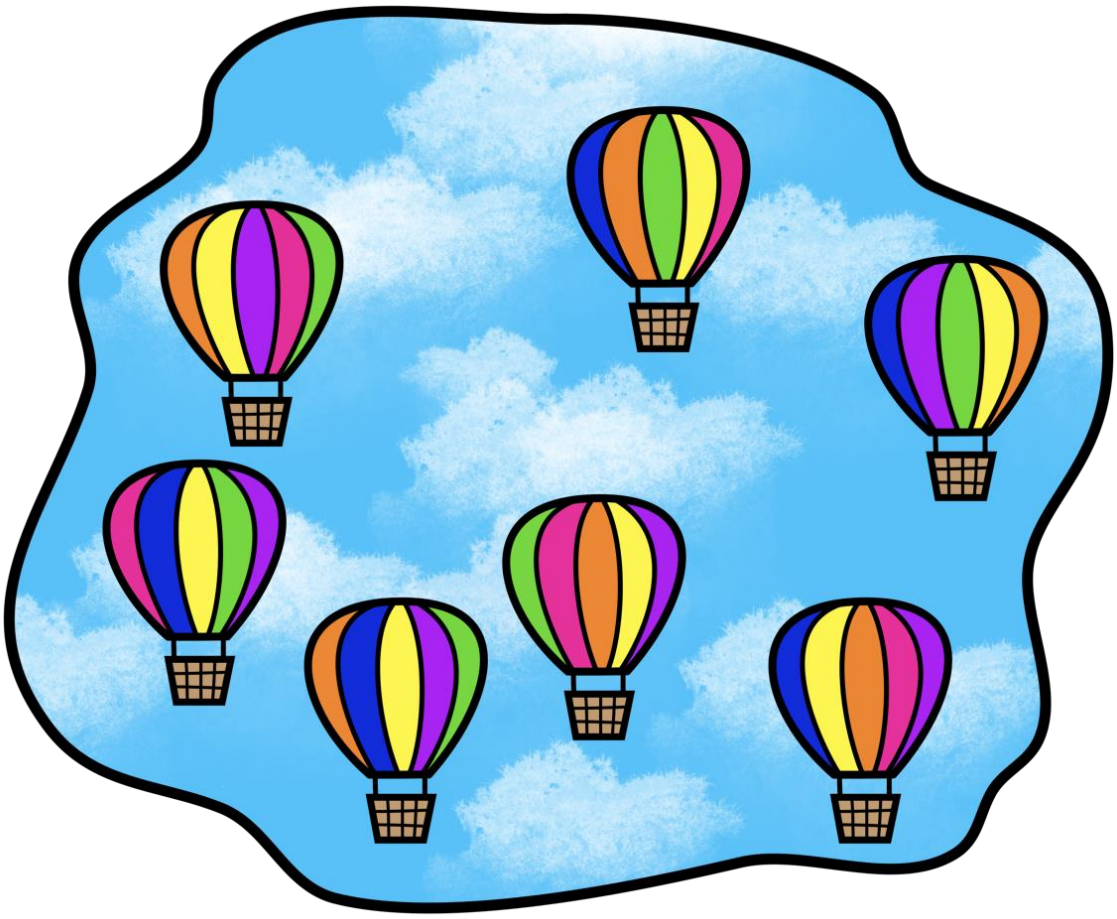

7 (a seacht)

Seomra Ranga © Seomra Ranga 2020 www.seomraranga.com

Cé mhéad balún?

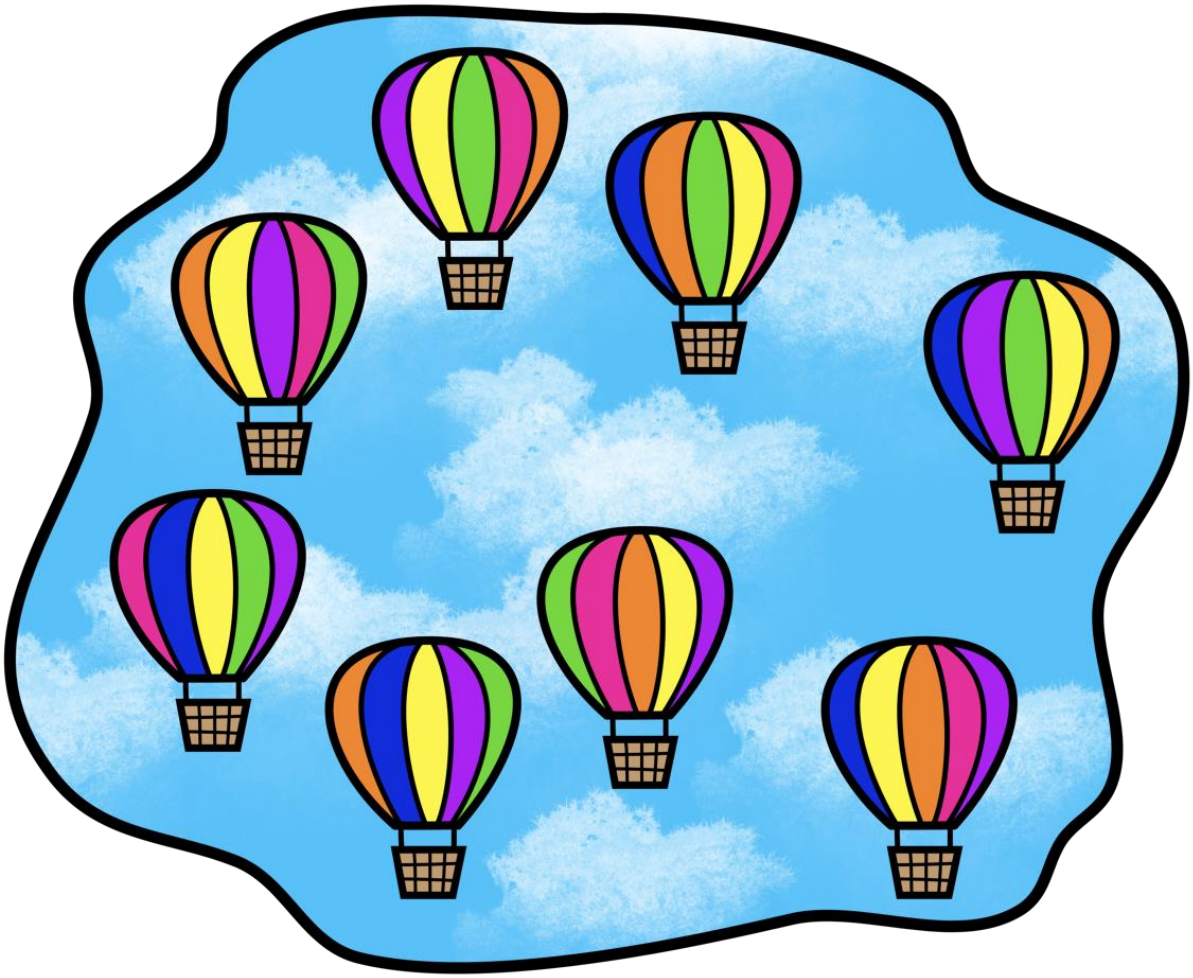

8 (a hocht)

Seomra Ranga © Seomra Ranga 2020 www.seomraranga.com

Cé mhéad balún?

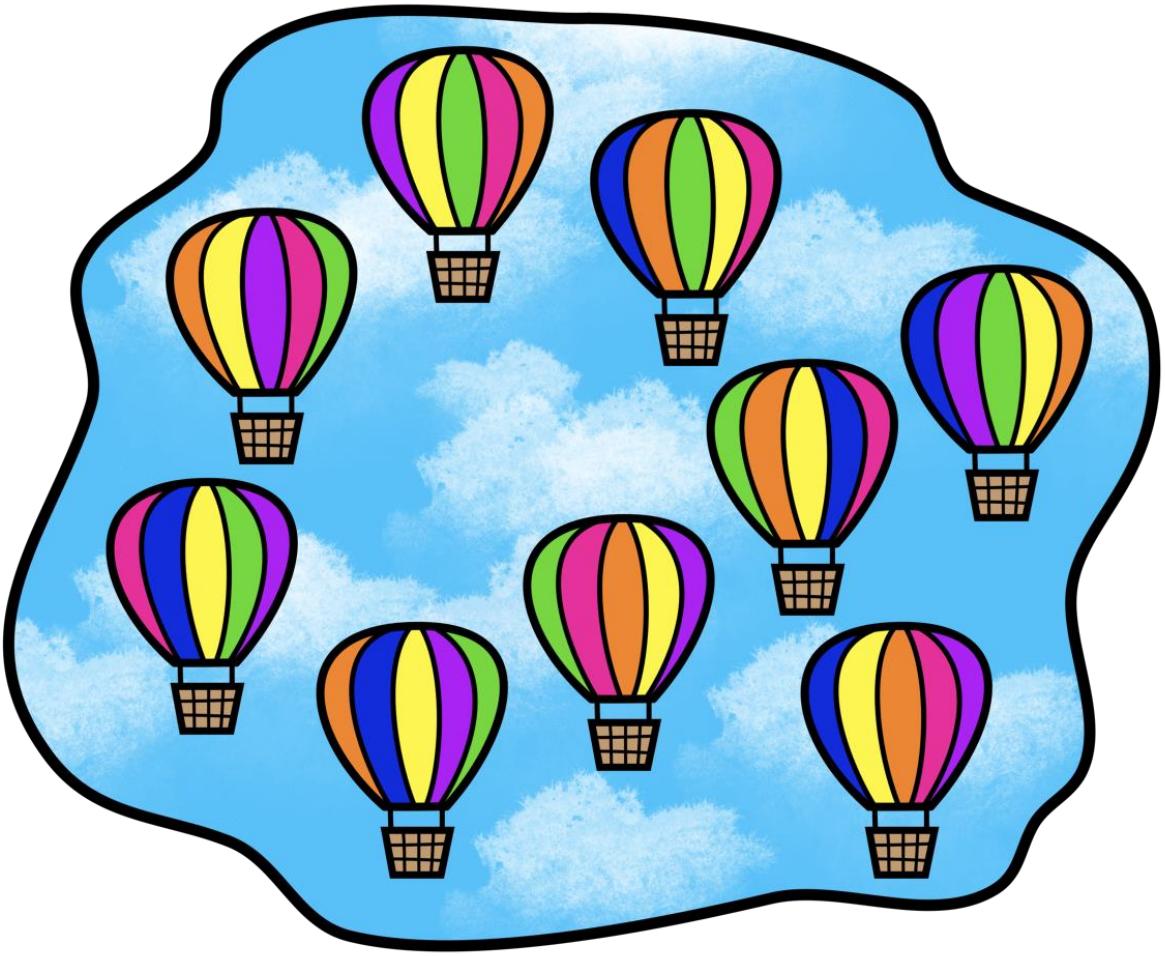

9 (a naoi)

Seomra Ranga © Seomra Ranga 2020 www.seomraranga.com

Cé mhéad balún?

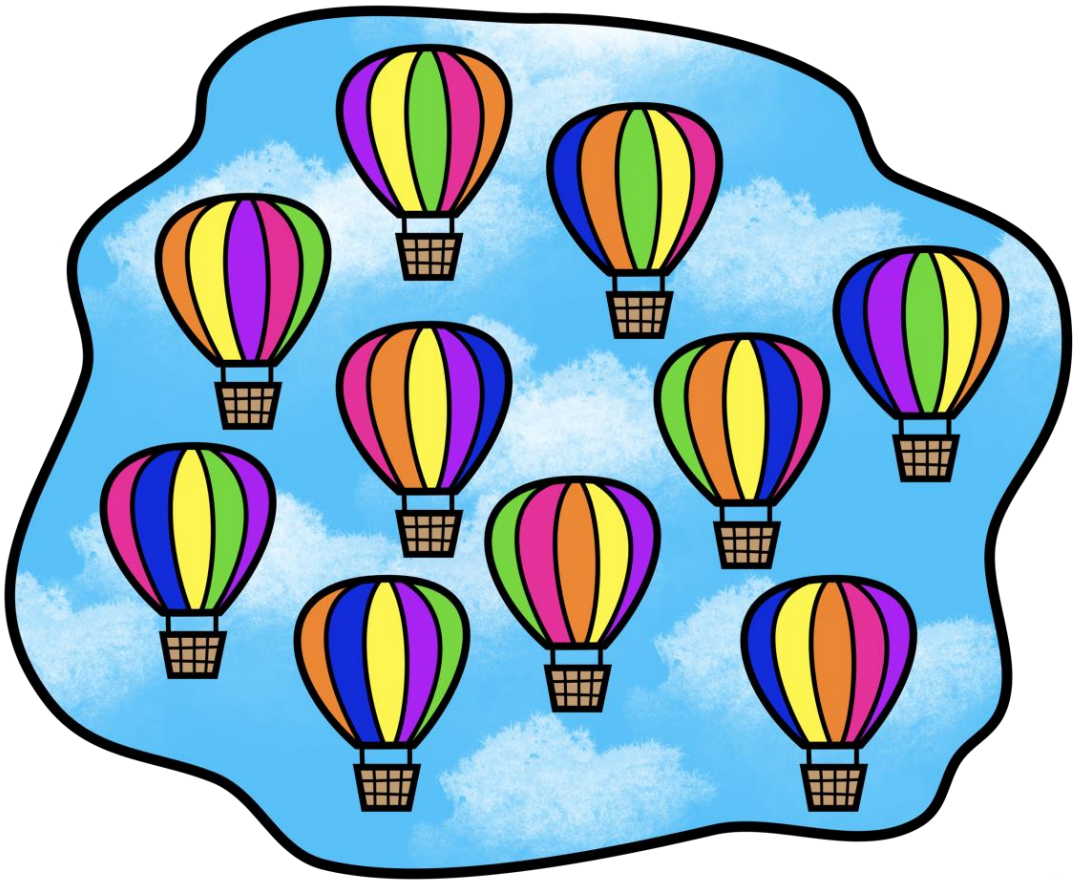

10 (a deich)

Seomra Ranga © Seomra Ranga 2020 www.seomraranga.com

Cé mhéad balún?

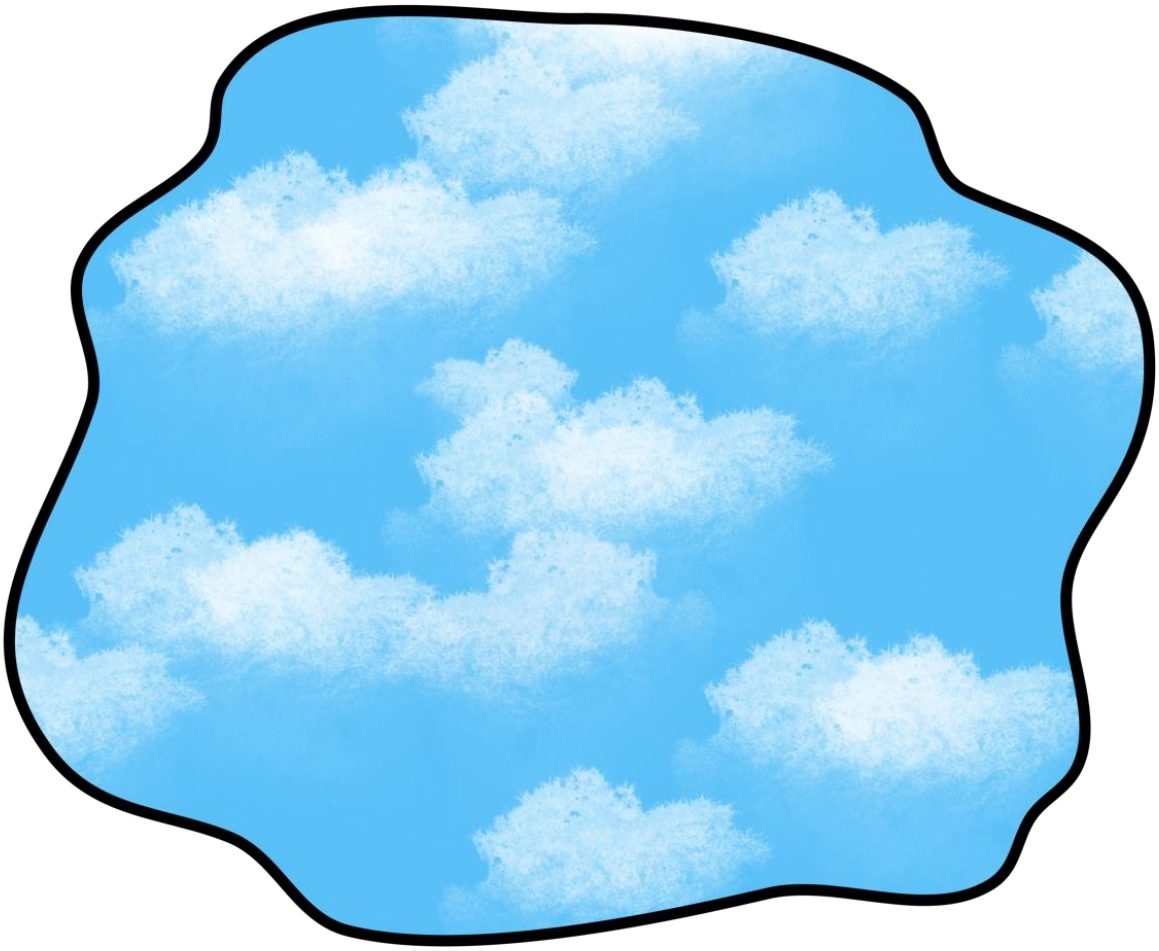

0

Seomra Ranga © Seomra Ranga 2020 www.seomraranga.com

Cé mhéad balún?

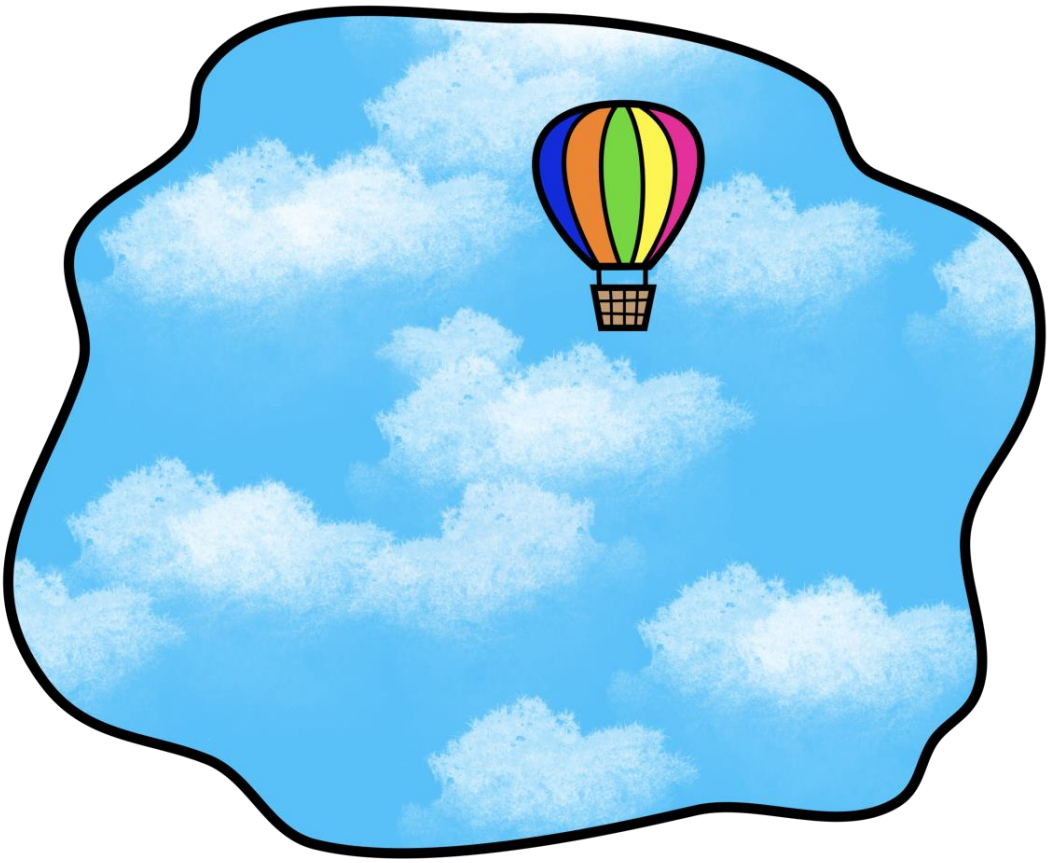

Seomra Ranga © Seomra Ranga 2020 www.seomraranga.com

Cé mhéad balún?

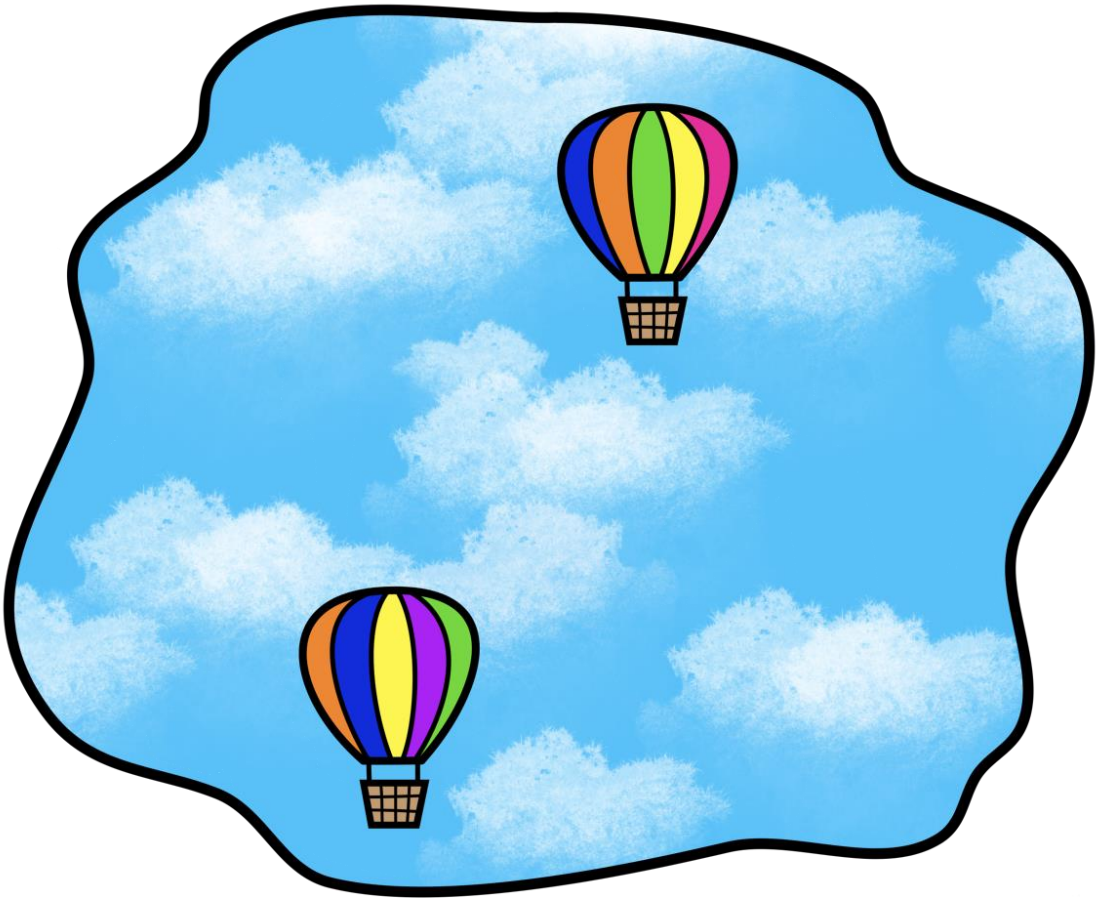

2

Seomra Ranga © Seomra Ranga 2020 www.seomraranga.com

Cé mhéad balún?

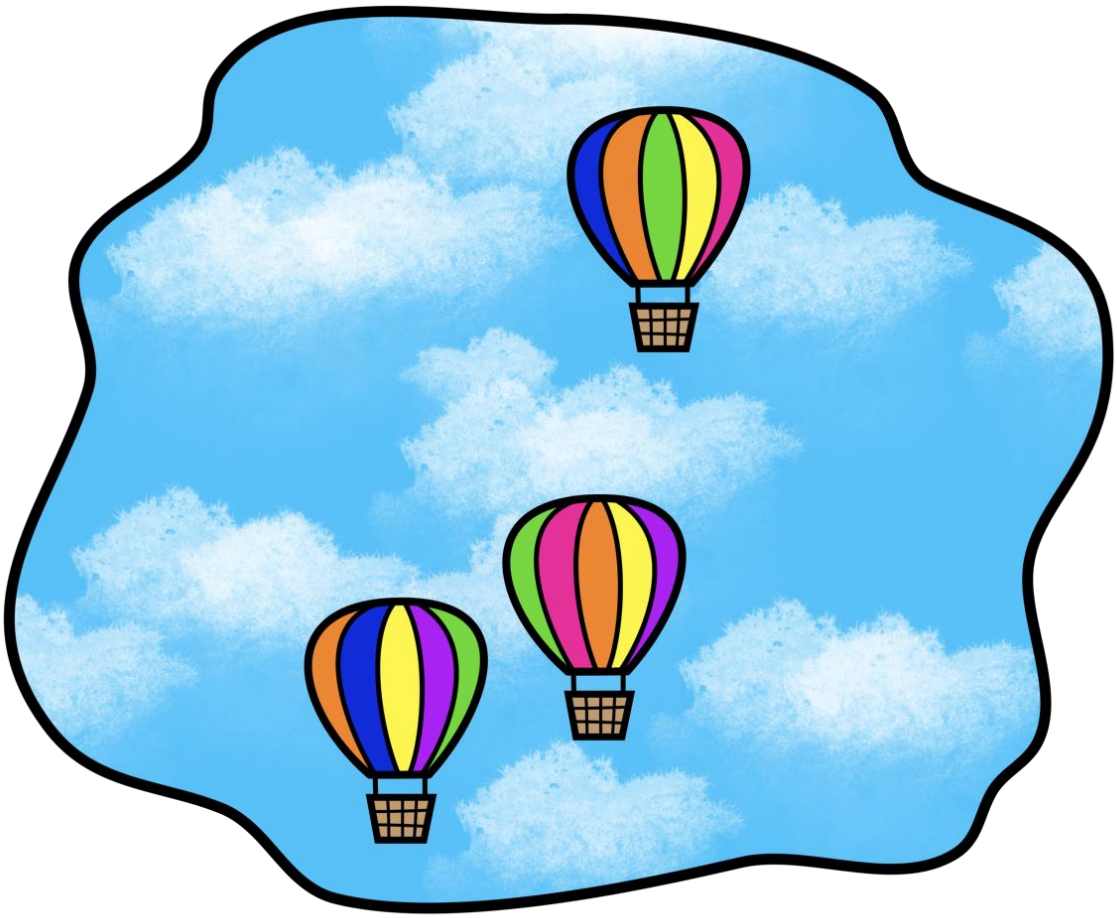

3

Seomra Ranga © Seomra Ranga 2020 www.seomraranga.com

Cé mhéad balún?

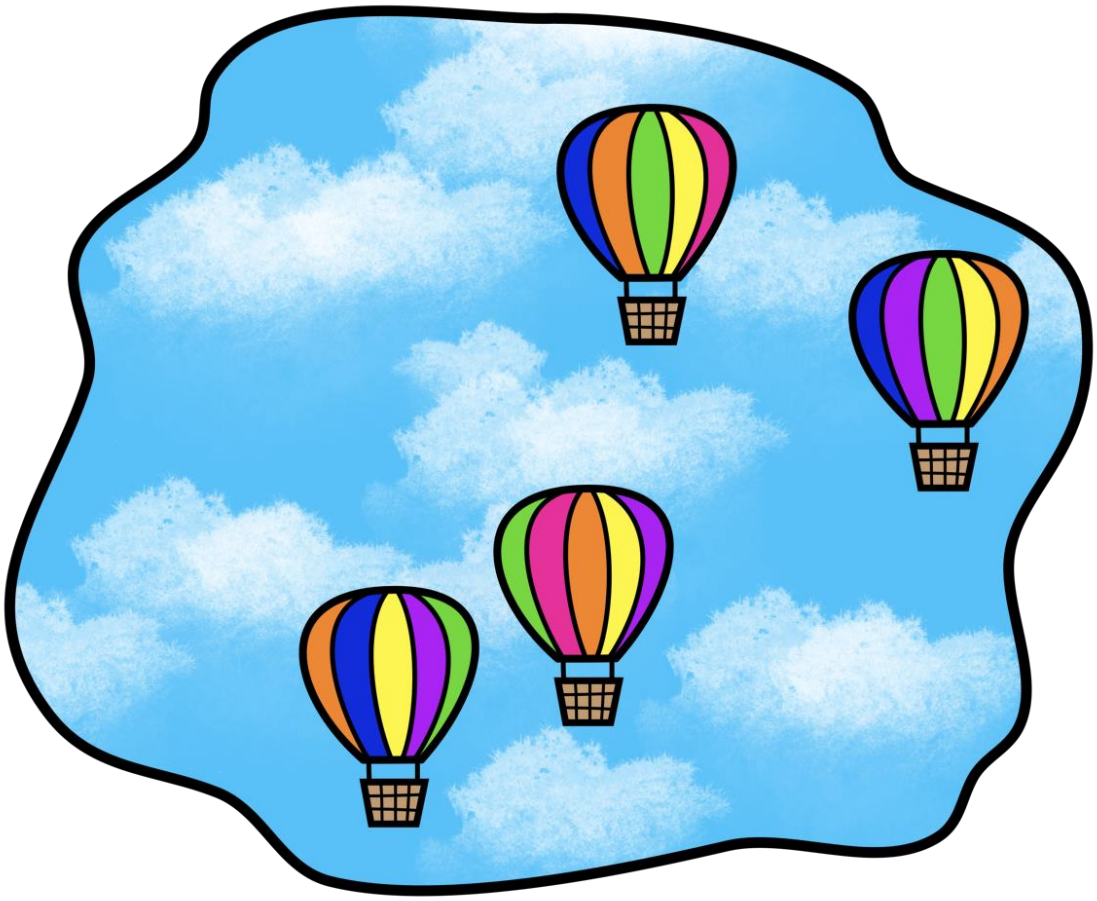

4

Seomra Ranga © Seomra Ranga 2020 www.seomraranga.com

Cé mhéad balún?

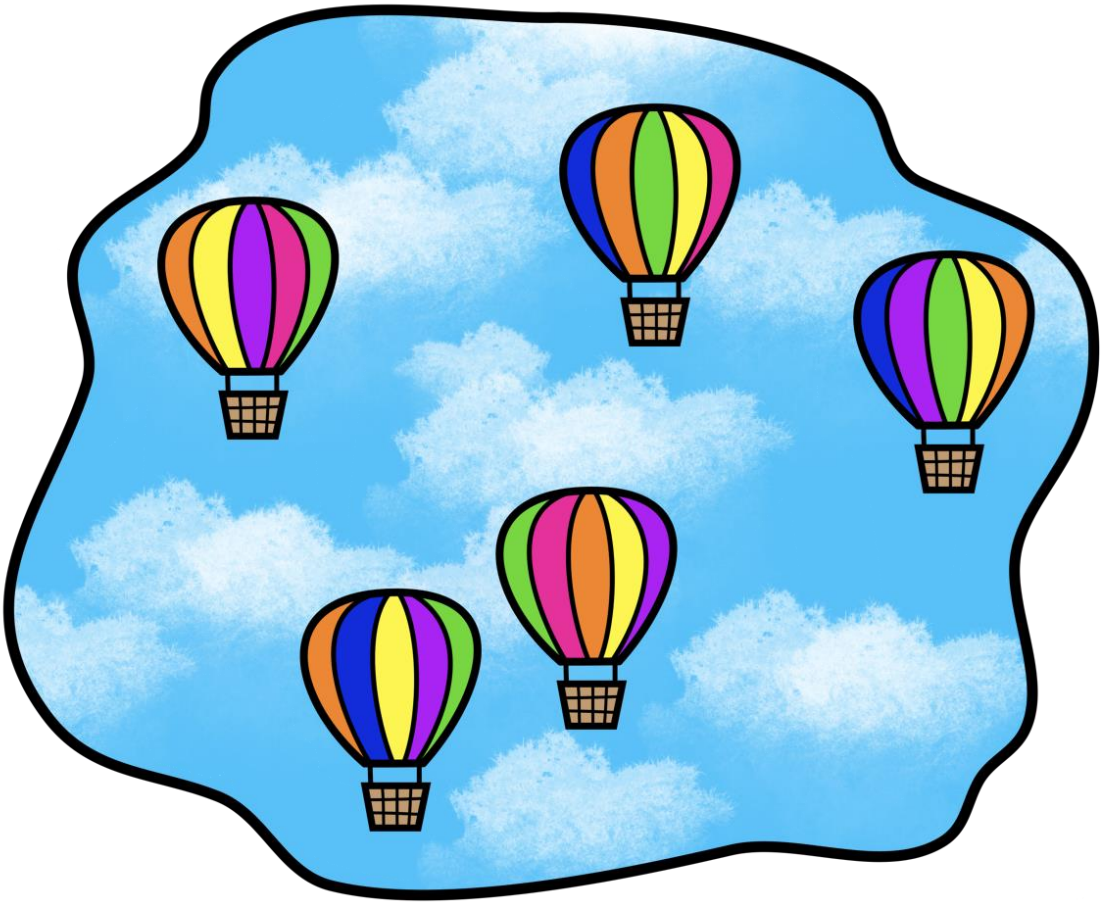

5

Seomra Ranga © Seomra Ranga 2020 www.seomraranga.com

Cé mhéad balún?

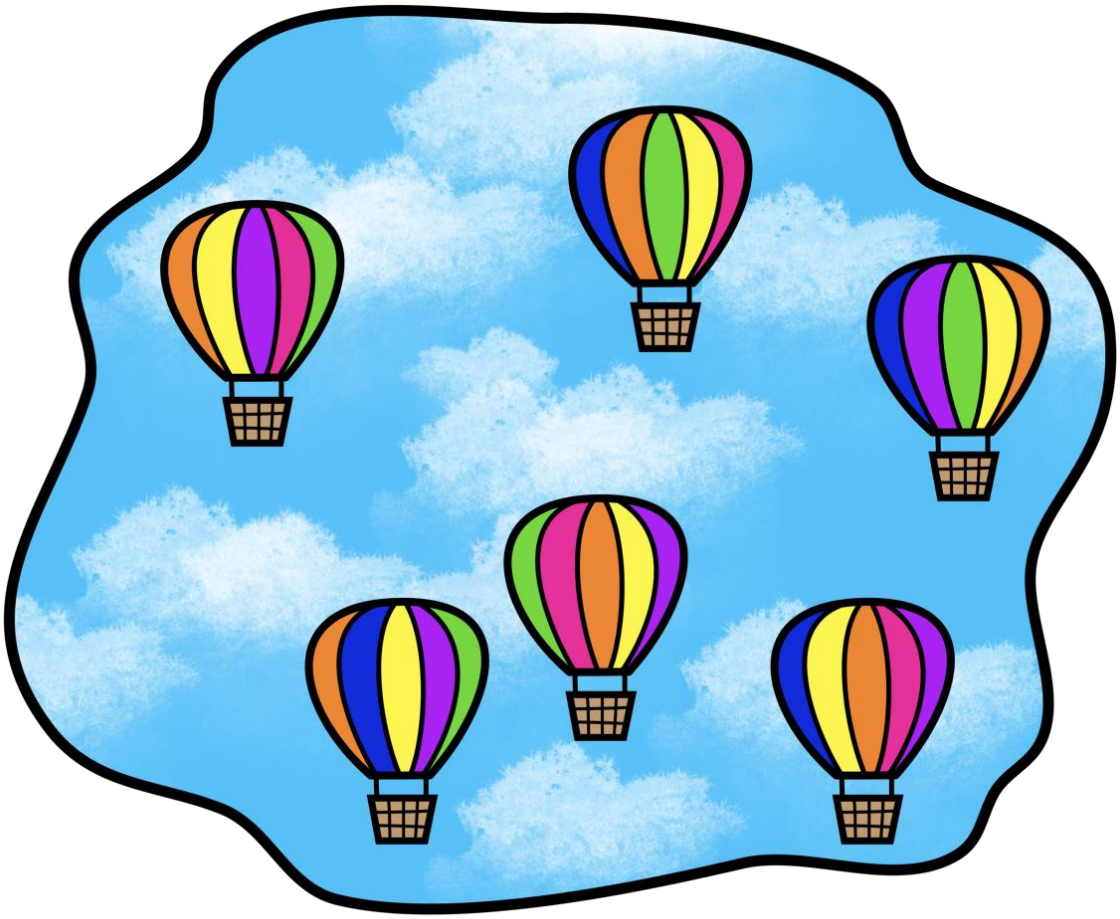

6

Seomra Ranga © Seomra Ranga 2020 www.seomraranga.com

Cé mhéad balún?

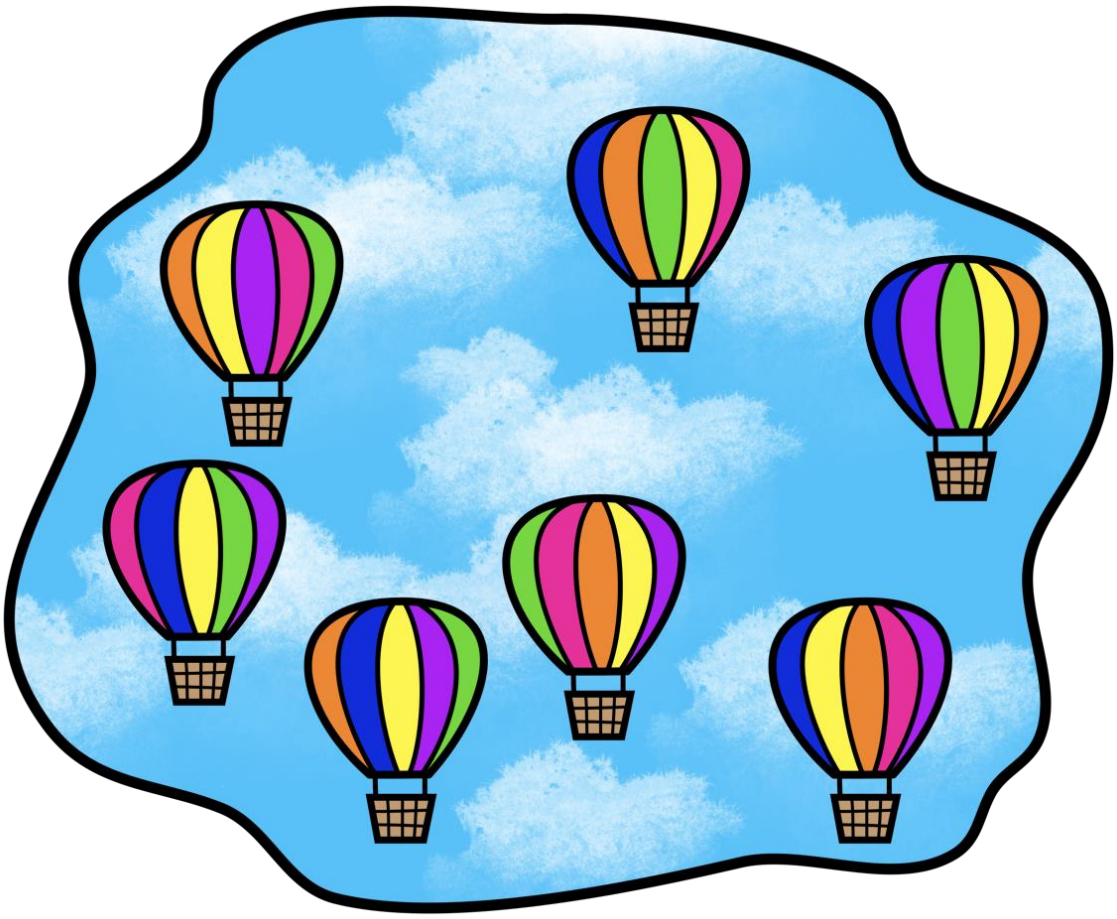

7

Seomra Ranga © Seomra Ranga 2020 www.seomraranga.com

Cé mhéad balún?

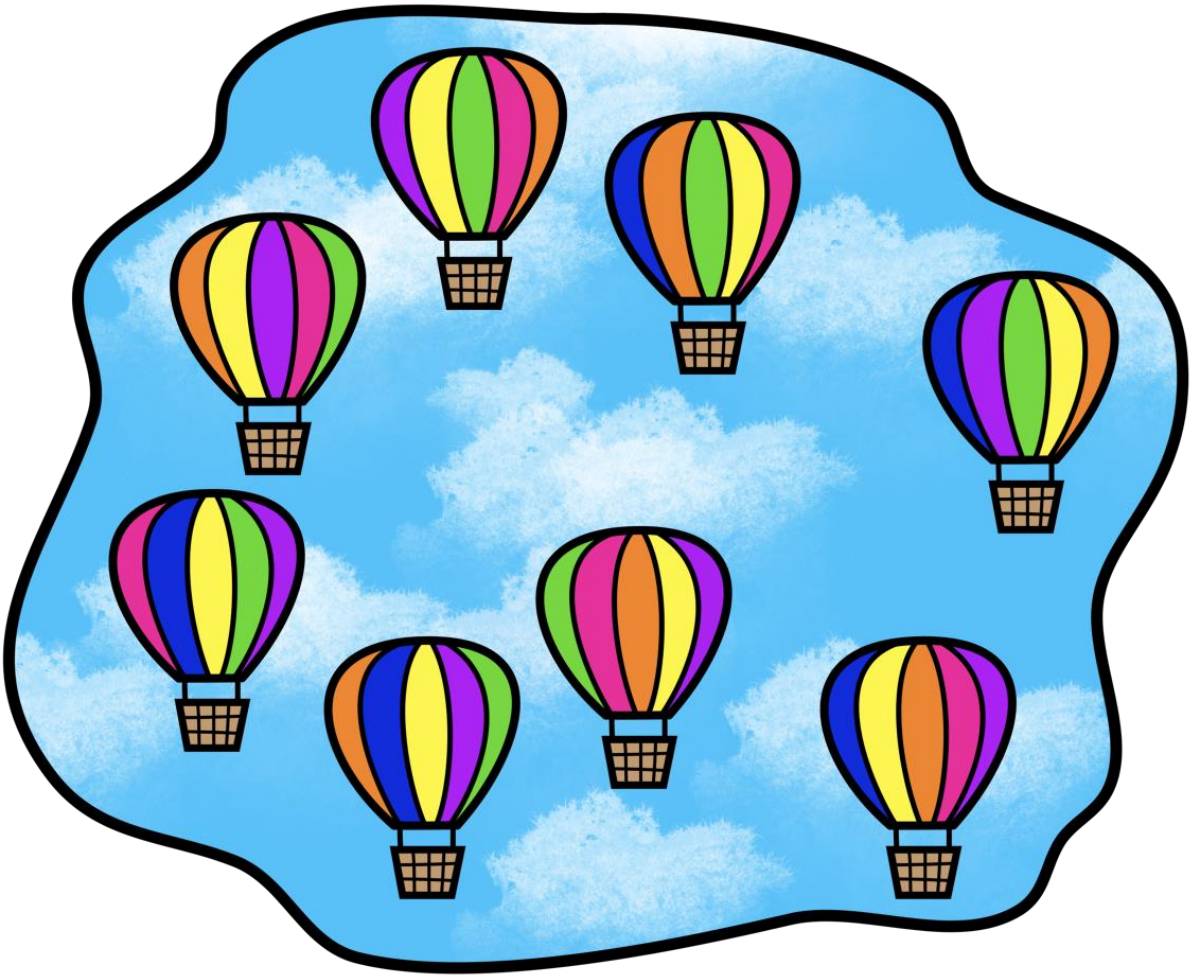

8

Seomra Ranga © Seomra Ranga 2020 www.seomraranga.com

Cé mhéad balún?

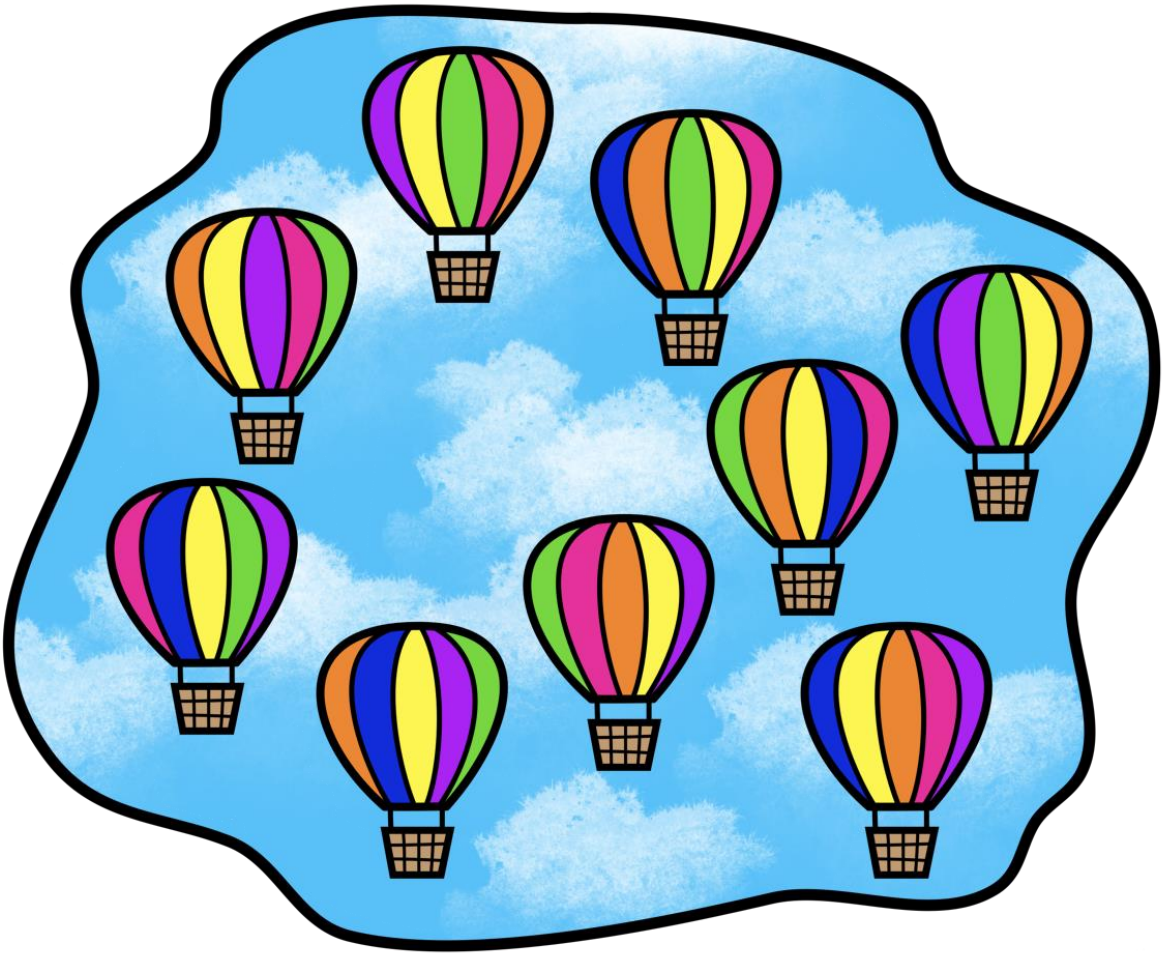

9

Seomra Ranga © Seomra Ranga 2020 www.seomraranga.com

Cé mhéad balún?

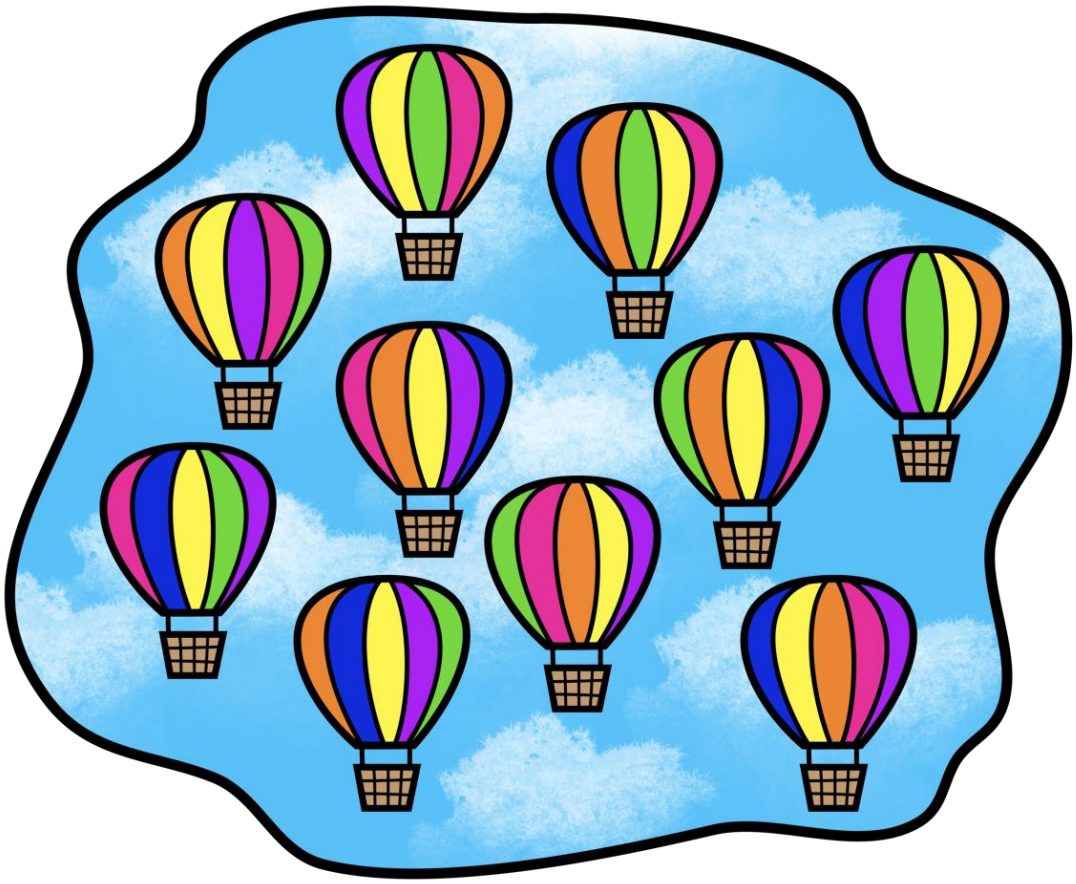

10

Seomra Ranga © Seomra Ranga 2020 www.seomraranga.com

Cé mhéad balún?

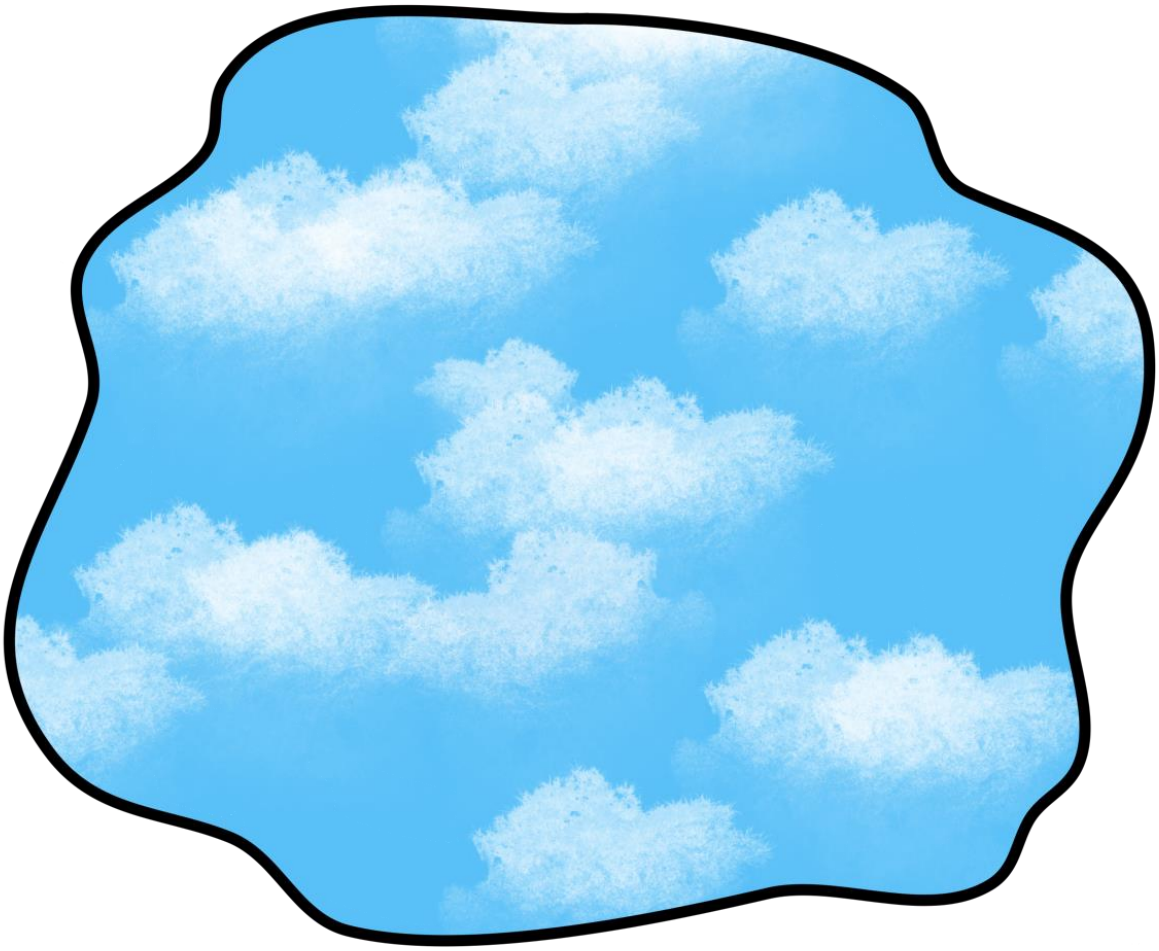

Seomra Ranga © Seomra Ranga 2020 www.seomraranga.com

Cé mhéad balún?

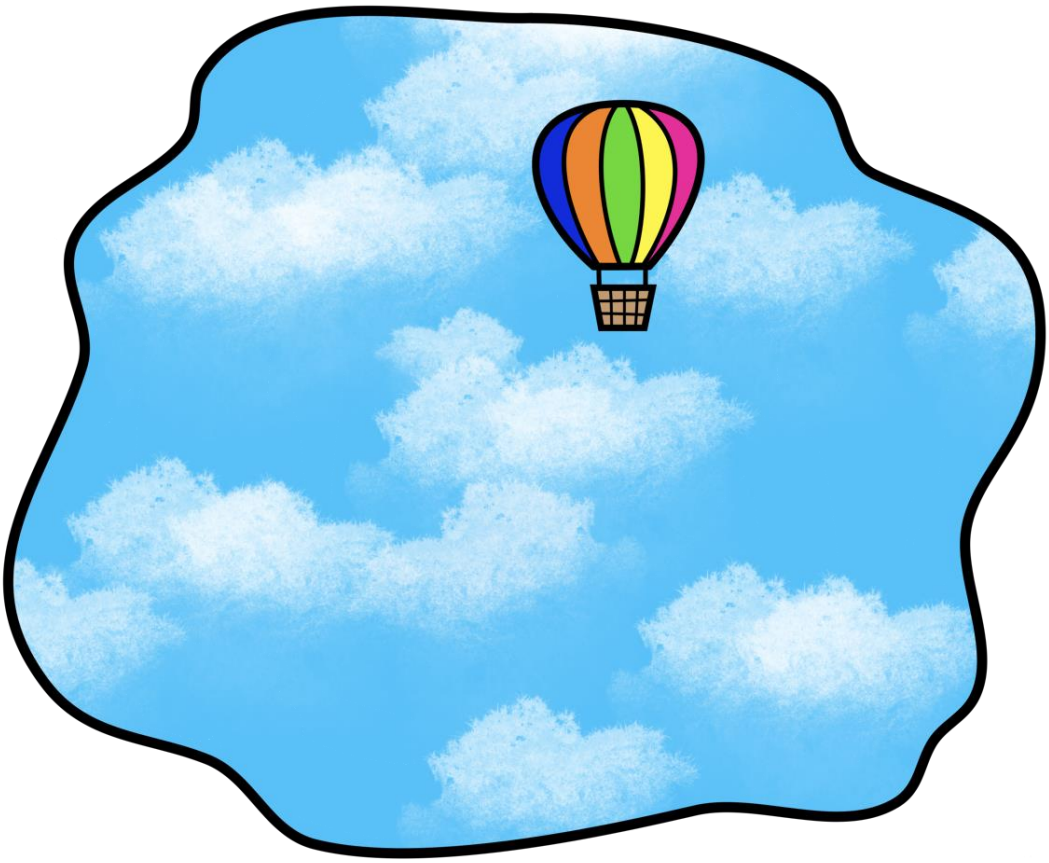

Seomra Ranga © Seomra Ranga 2020 www.seomraranga.com

Cé mhéad balún?

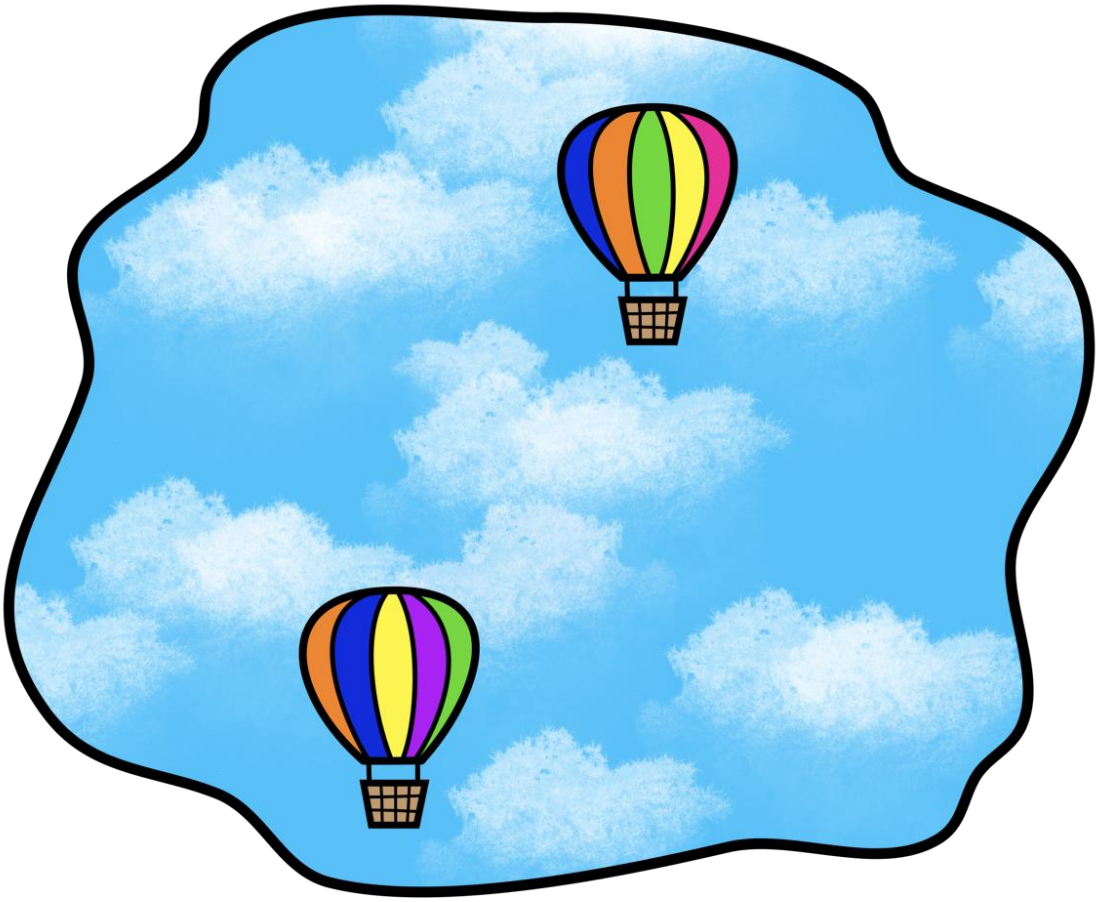

Seomra Ranga © Seomra Ranga 2020 www.seomraranga.com

Cé mhéad balún?

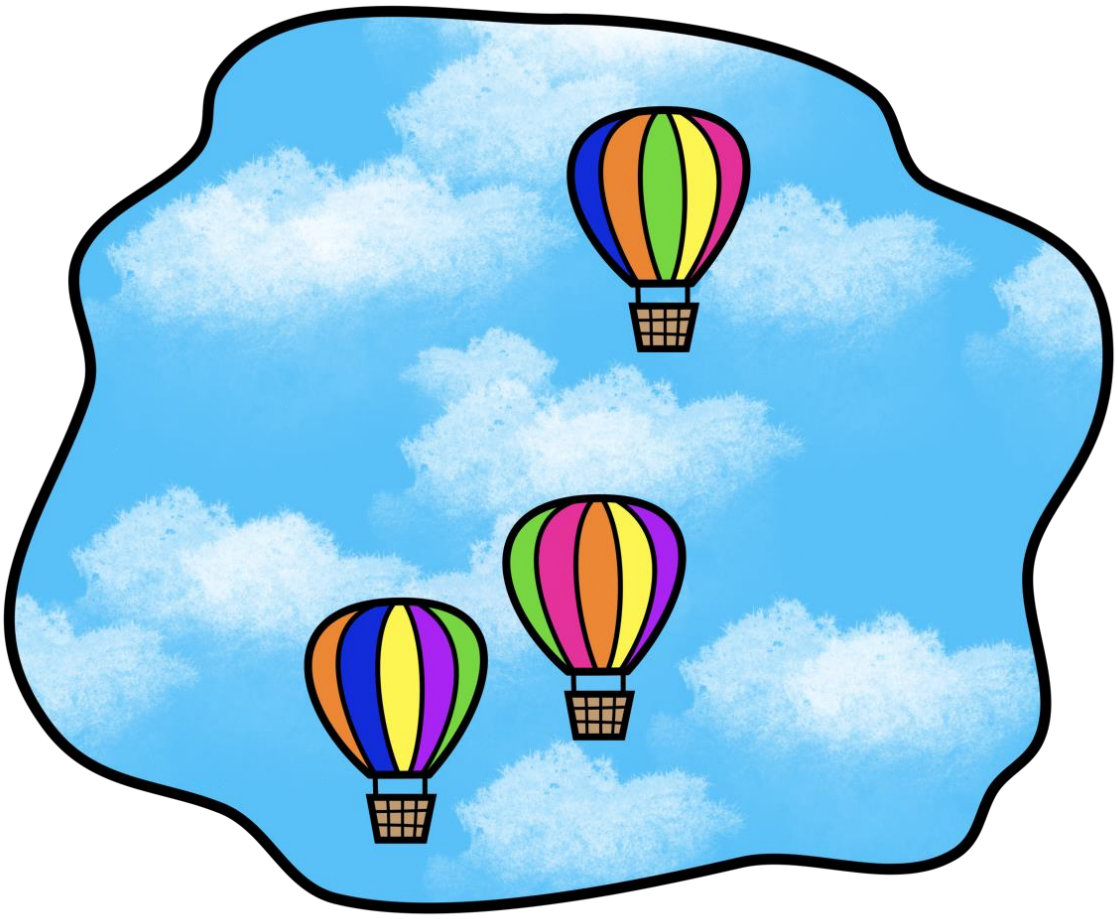

Seomra Ranga © Seomra Ranga 2020 www.seomraranga.com

Cé mhéad balún?

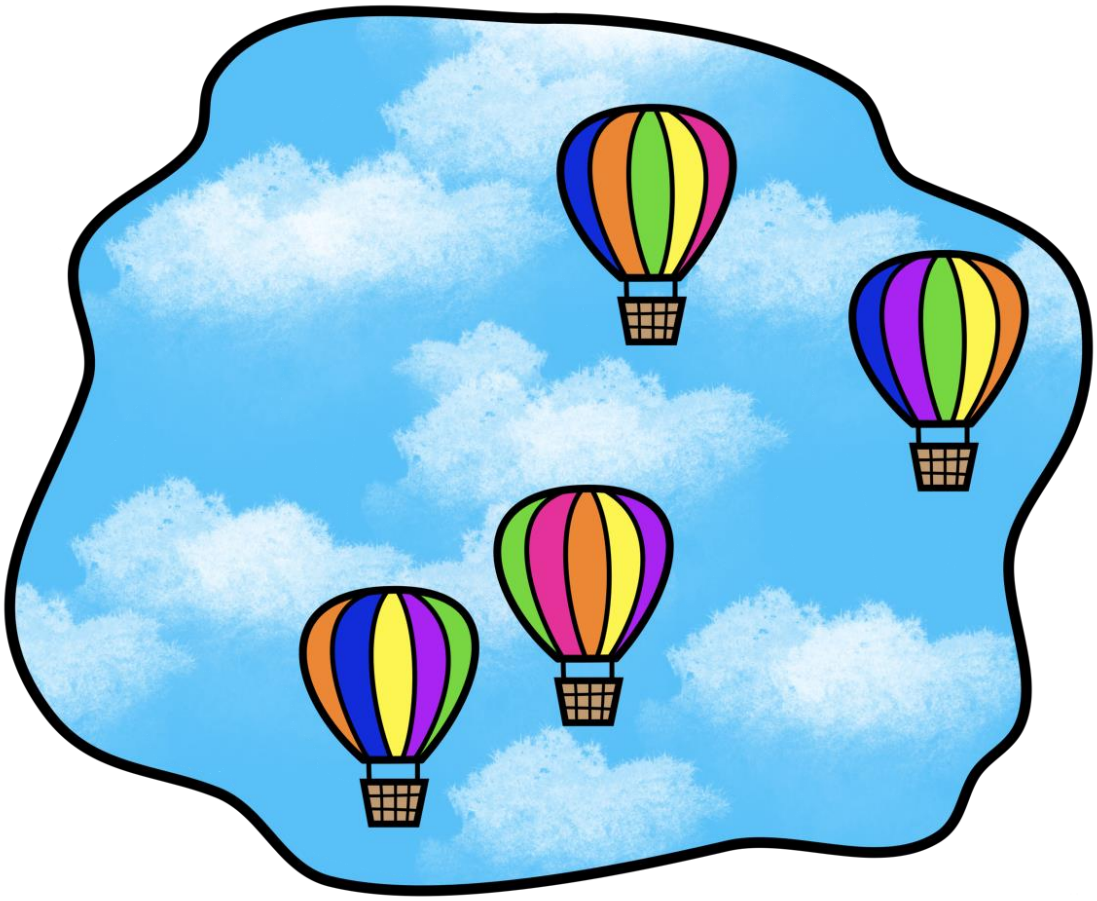

Seomra Ranga © Seomra Ranga 2020 www.seomraranga.com

Cé mhéad balún?

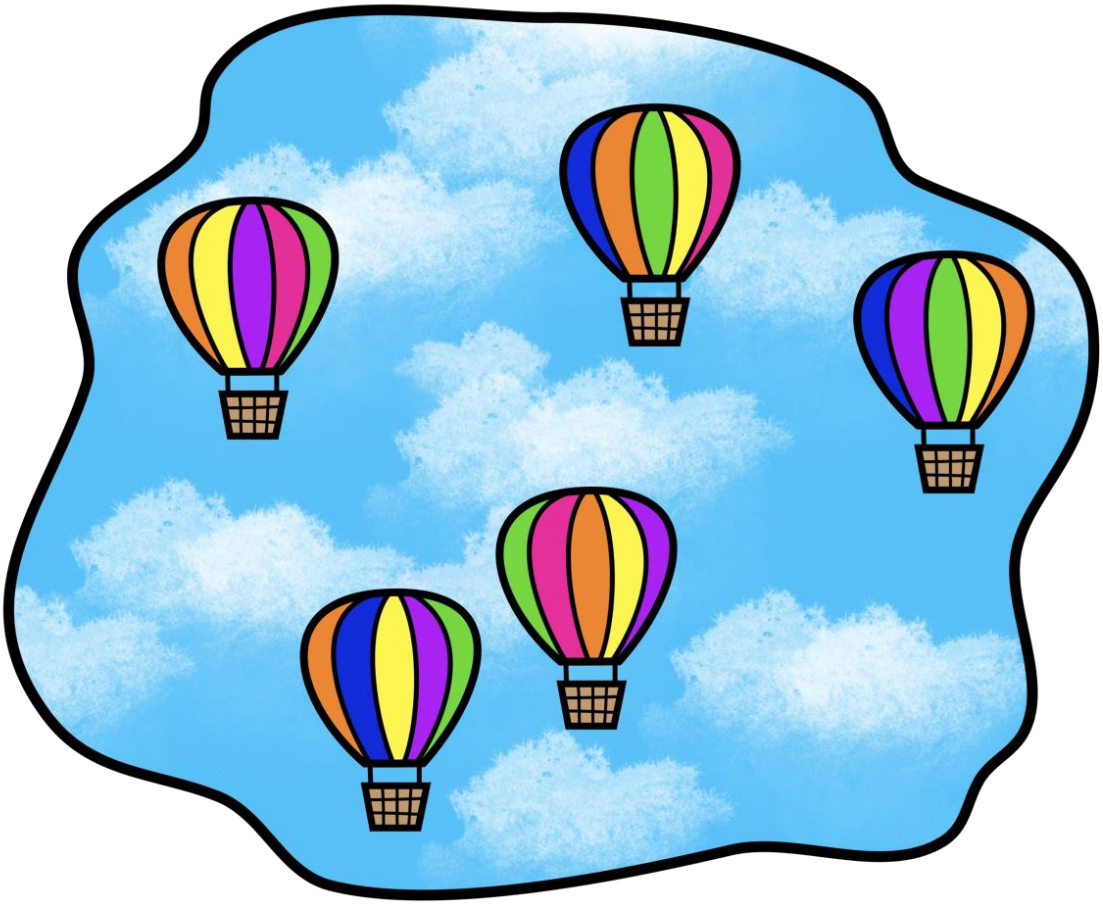

Seomra Ranga © Seomra Ranga 2020 www.seomraranga.com

Cé mhéad balún?

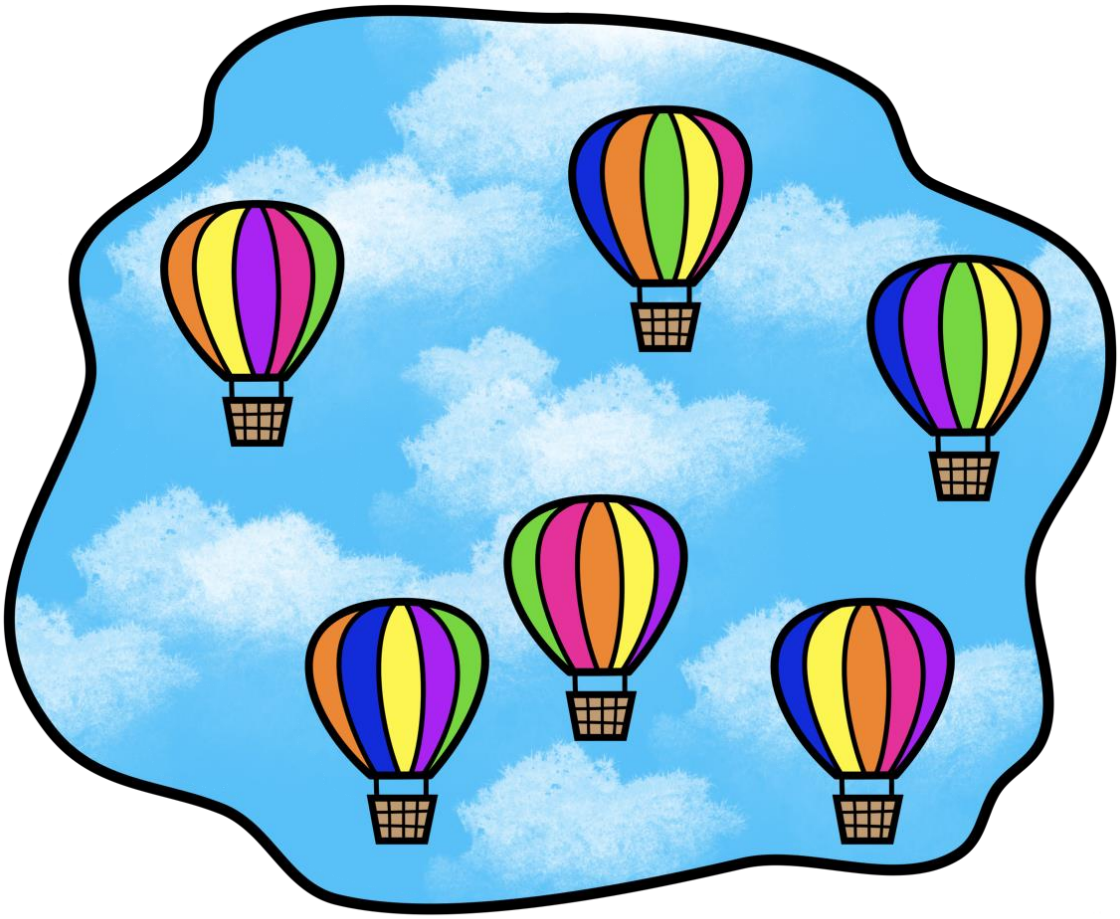

Seomra Ranga © Seomra Ranga 2020 www.seomraranga.com

Cé mhéad balún?

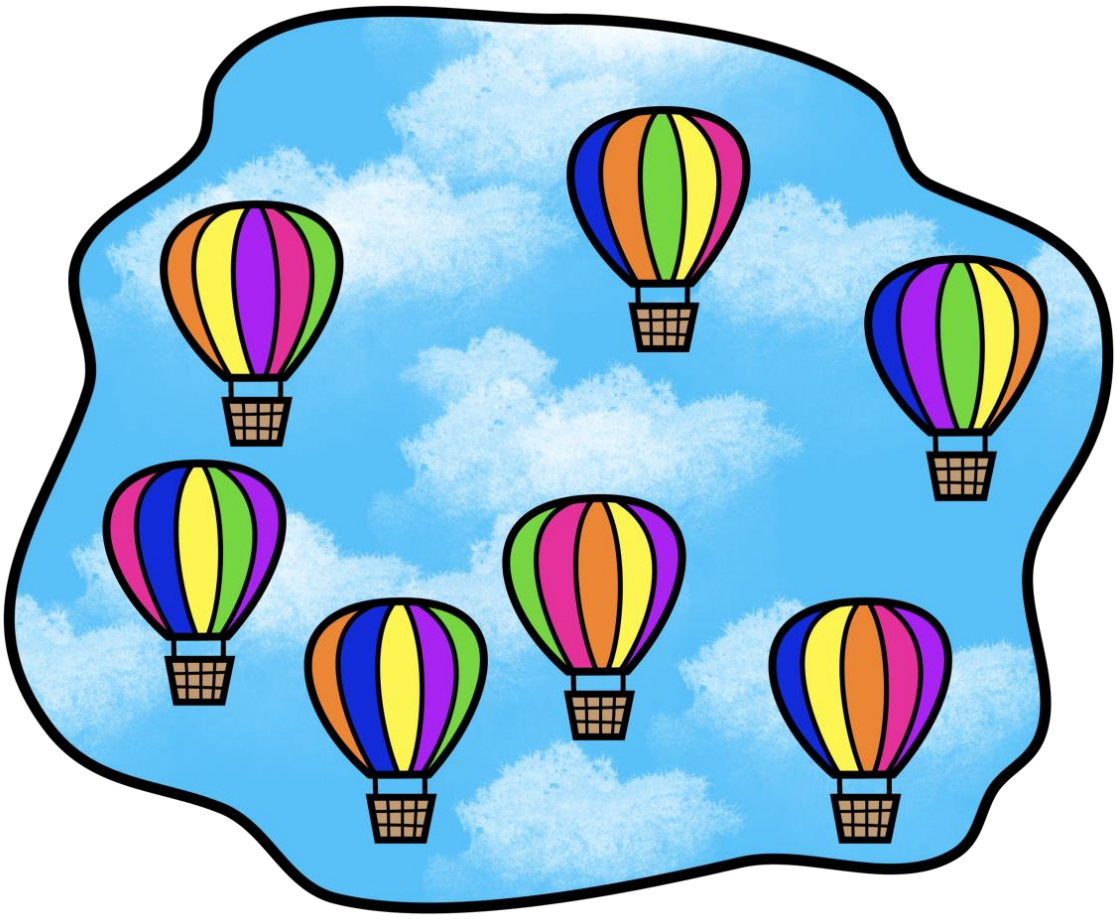

Seomra Ranga © Seomra Ranga 2020 www.seomraranga.com

Cé mhéad balún?

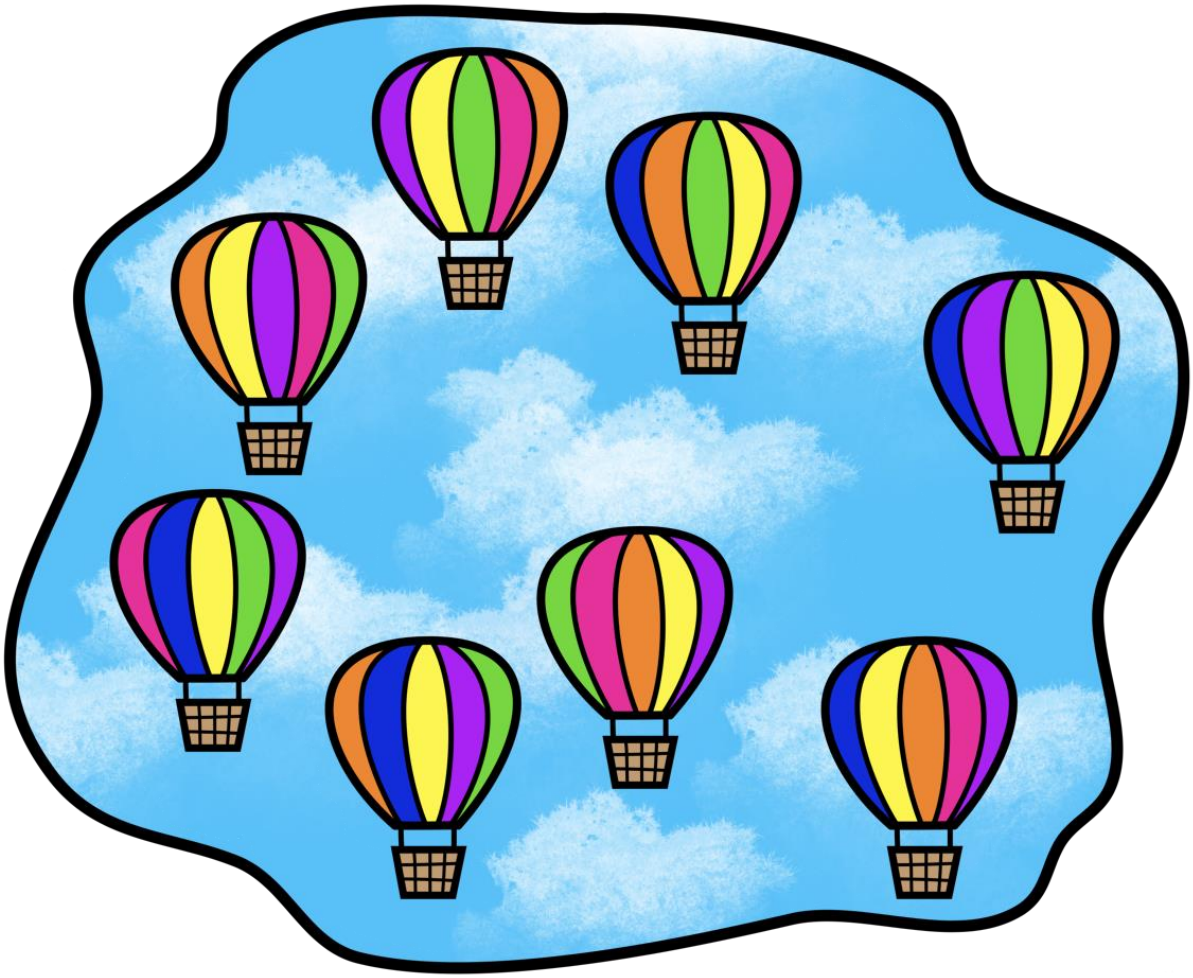

Seomra Ranga © Seomra Ranga 2020 www.seomraranga.com

Cé mhéad balún?

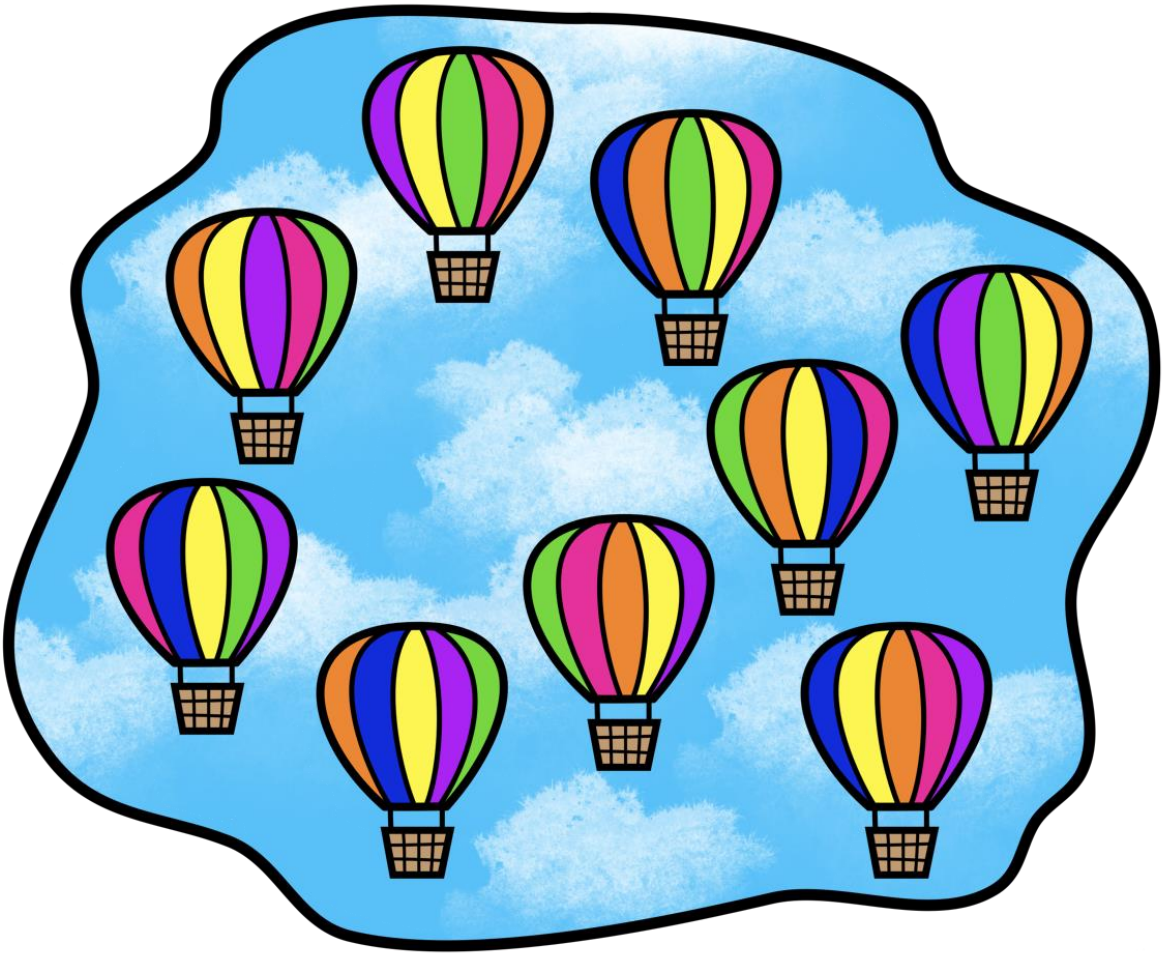

Seomra Ranga © Seomra Ranga 2020 www.seomraranga.com

Cé mhéad balún?

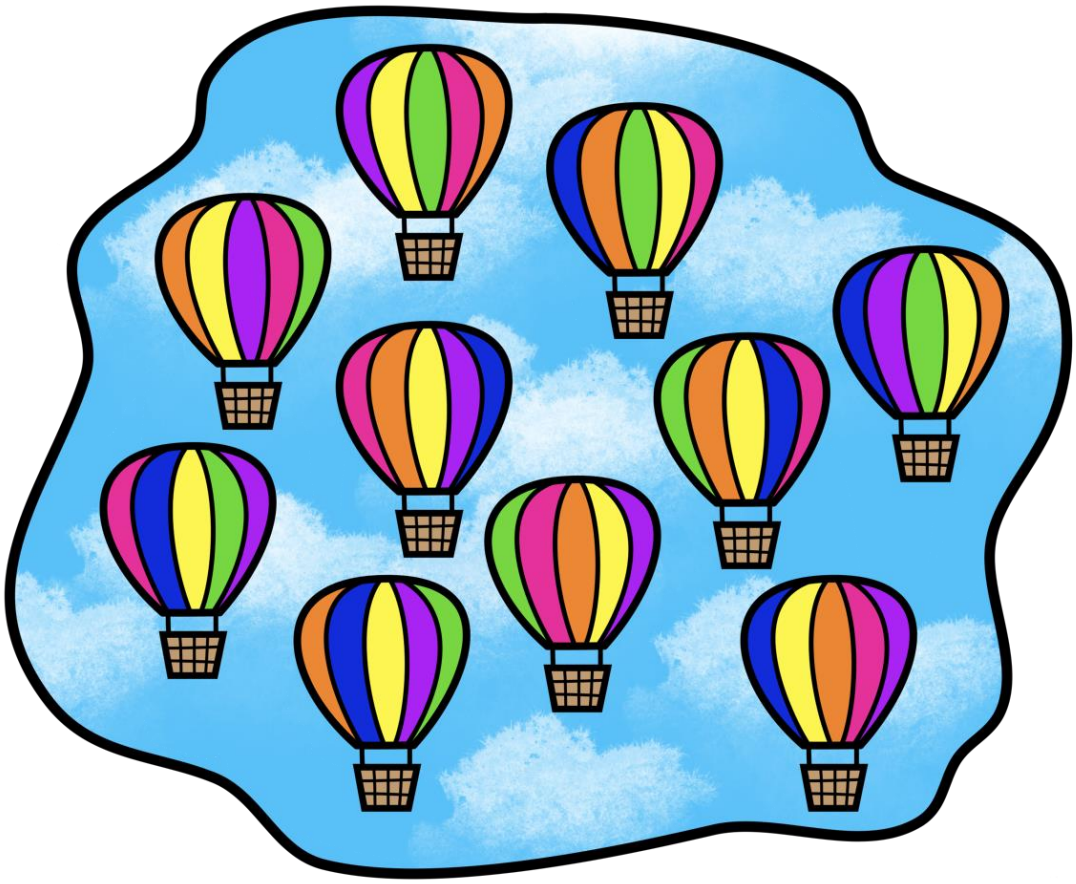

Seomra Ranga © Seomra Ranga 2020 www.seomraranga.com

a haon

a dó

a trí

a ceathair

a cúig

a sé

a seacht

a hocht

a naoi

a deich

a naid

1

2

3

4

5

6

7

8

9

10

0 (a naid)

1 (a haon)

2 (a dó)

3 (a trí)

4 (a ceathair)

5 (a cúig)

6 (a sé)

7 (a seacht)

8 (a hocht)

9 (a naoi)

10 (a deich)

0 + 0

0 + 1

1 + 0

2 + 0

0 + 2

1 + 1

3 + 0

0 + 3

2 + 1

1 + 2

4 + 0

0 + 4

3 + 1

1 + 3

2 + 2

5 + 0

0 + 5

4 + 1

1 + 4

3 + 2

2 + 3

0 + 6

6 + 0

1 + 5

5 + 1

4 + 2

2 + 4

3 + 3

7 + 0

0 + 7

6 + 1

1 + 6

2 + 5

5 + 2

3 + 4

4 + 3

8 + 0

0 + 8

1 + 7

7 + 1

2 + 6

6 + 2

3 + 5

5 + 3

4 + 4

9 + 0

0 + 9

1 + 8

8 + 1

2 + 7

7 + 2

3 + 6

6 + 3

4 + 5

5 + 4

10 + 0

0 + 10

1 + 9

9 + 1

2 + 8

8 + 2

3 + 7

7 + 3

4 + 6

$6 + 4$

$5 + 5$

0 - 0

1 - 0

2 - 1

3 - 2

4 - 3

5 - 4

6 - 5

7 - 6

8 - 7

9 - 8

10 - 9

2 - 0

3 - 1

4 - 2

5 - 3

6 - 4

7 - 5

8 - 6

9 - 7

10 - 8

3 - 0

4 - 1

5 - 2

6 - 3

7 - 4

8 - 5

9 - 6

10 - 7

4 - 0

5 - 1

6 - 2

7 - 3

8 - 4

9 - 5

10 - 6

5 - 0

6 - 1

7 - 2

8 - 3

9 - 4

10 - 5

6 - 0

7 - 1

8 - 2

9 - 3

10 - 4

7 - 0

8 - 1

9 - 2

10 - 3

8 - 0

9 - 1

10 - 2

9 - 0

10 - 1

10 - 0

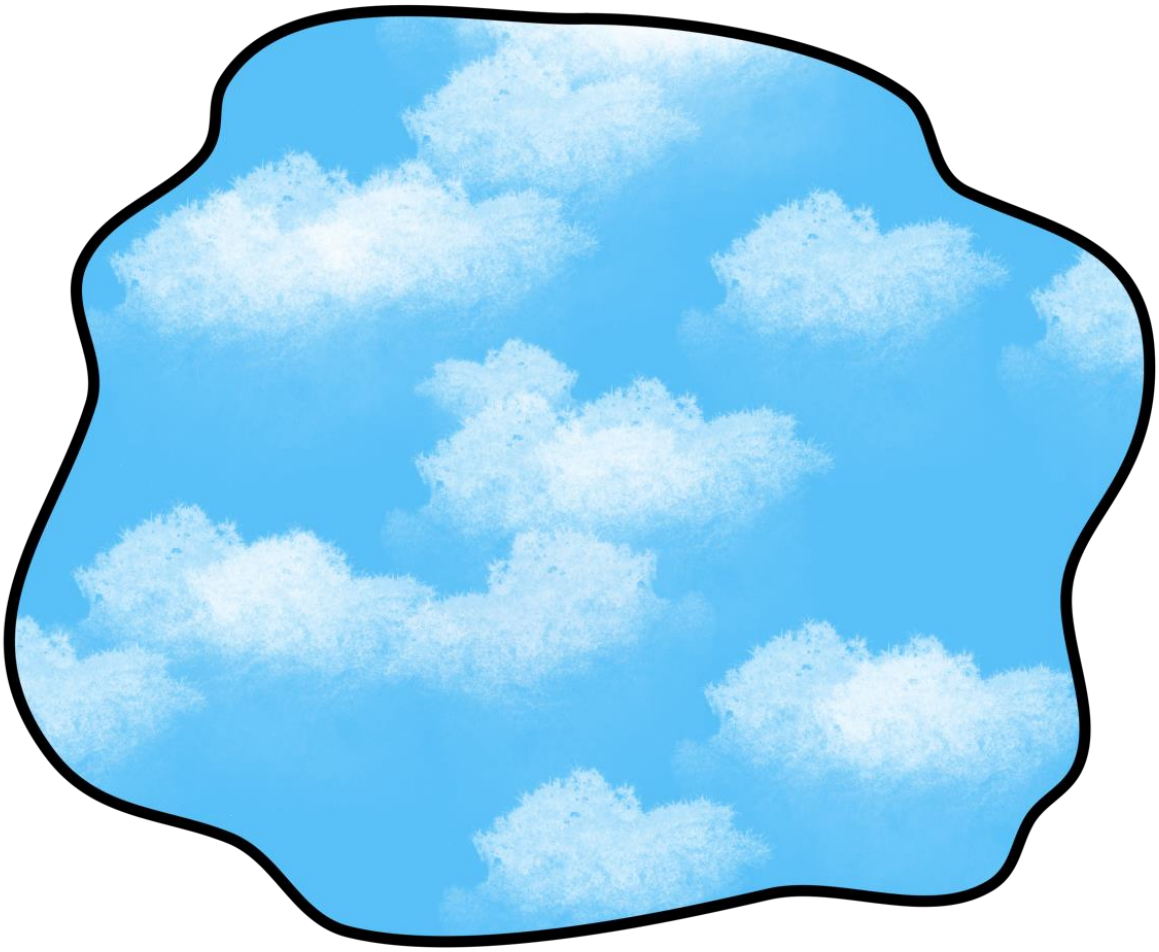

Cé mhéad balún?

a naid

Seomra Ranga © Seomra Ranga 2020 www.seomraranga.com

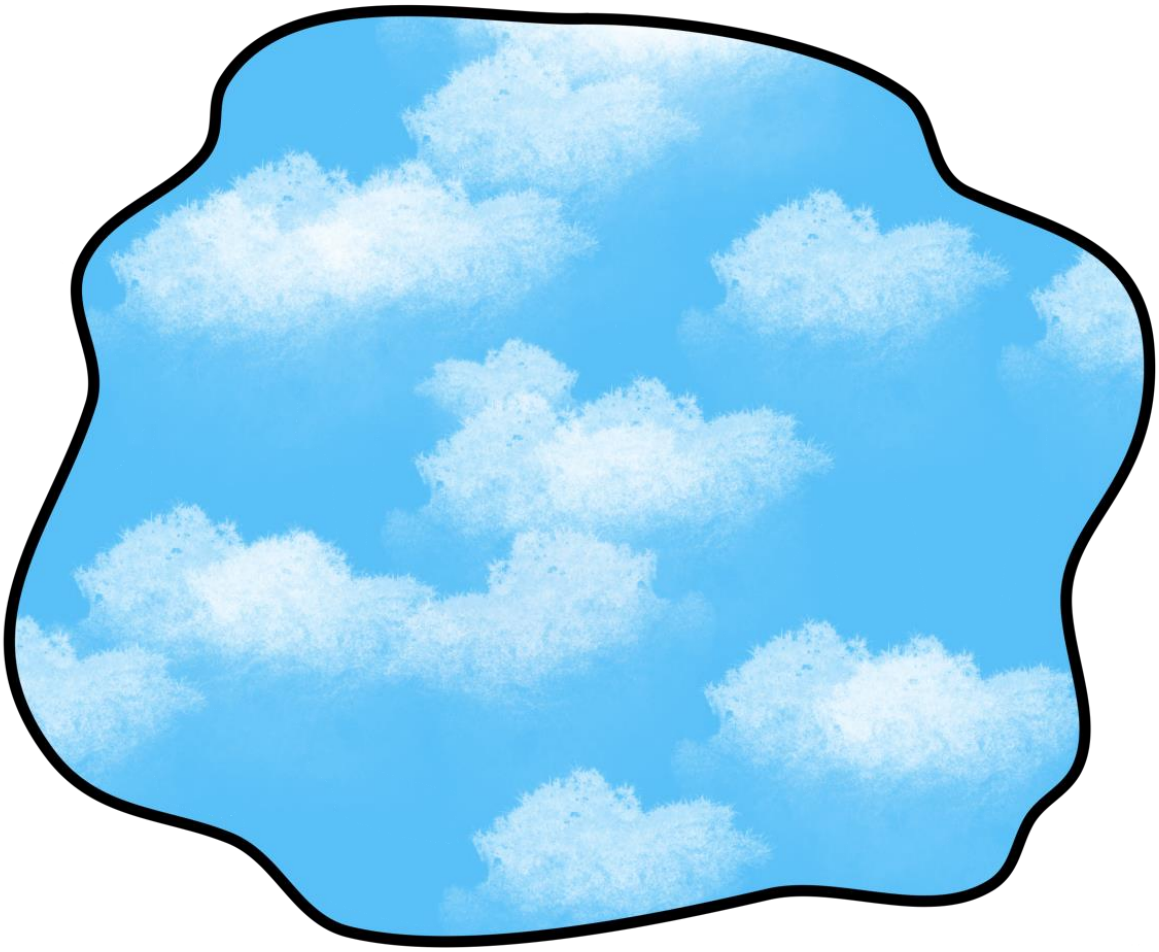

Cé mhéad balún?

a haon

Seomra Ranga © Seomra Ranga 2020 www.seomraranga.com

Cé mhéad balún?

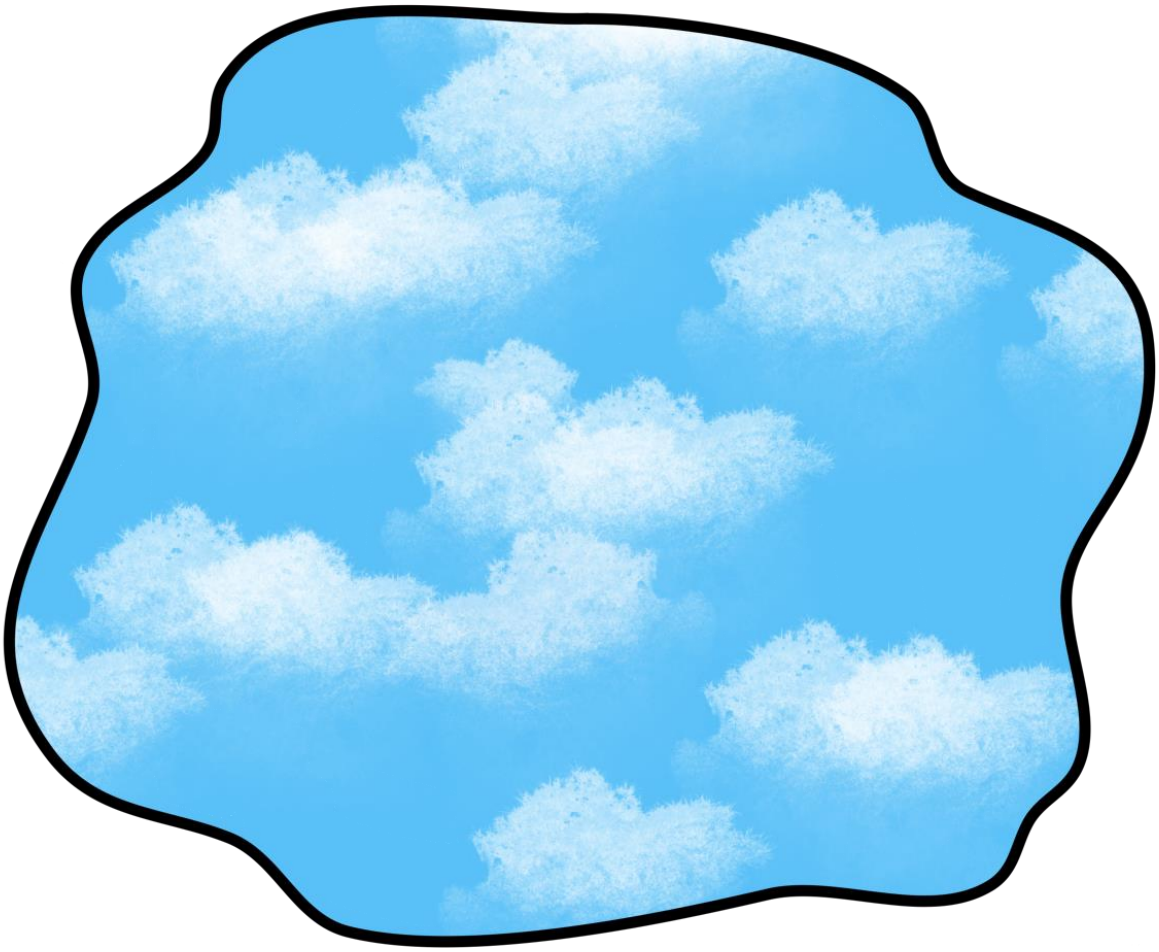

a dó

Seomra Ranga © Seomra Ranga 2020 www.seomraranga.com

Cé mhéad balún?

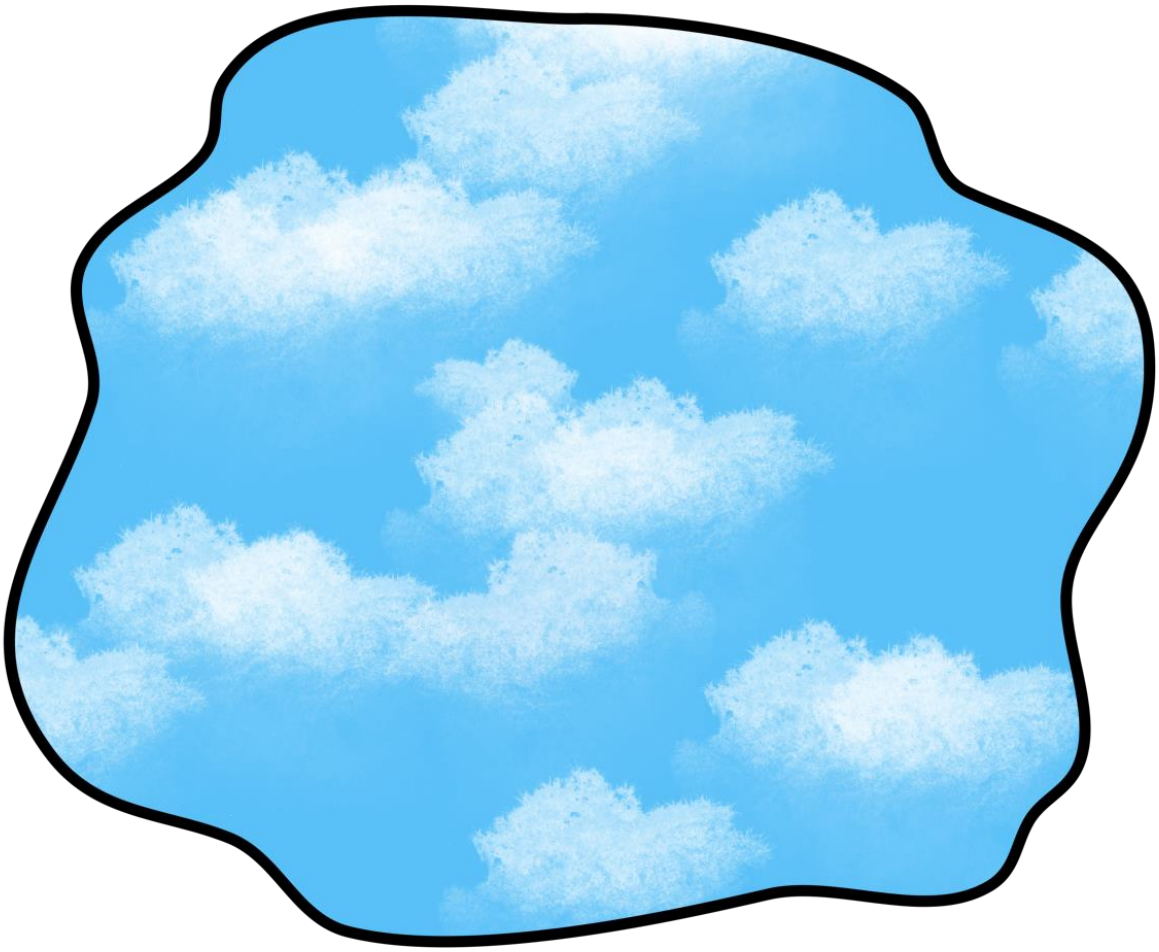

a trí

Seomra Ranga © Seomra Ranga 2020 www.seomraranga.com

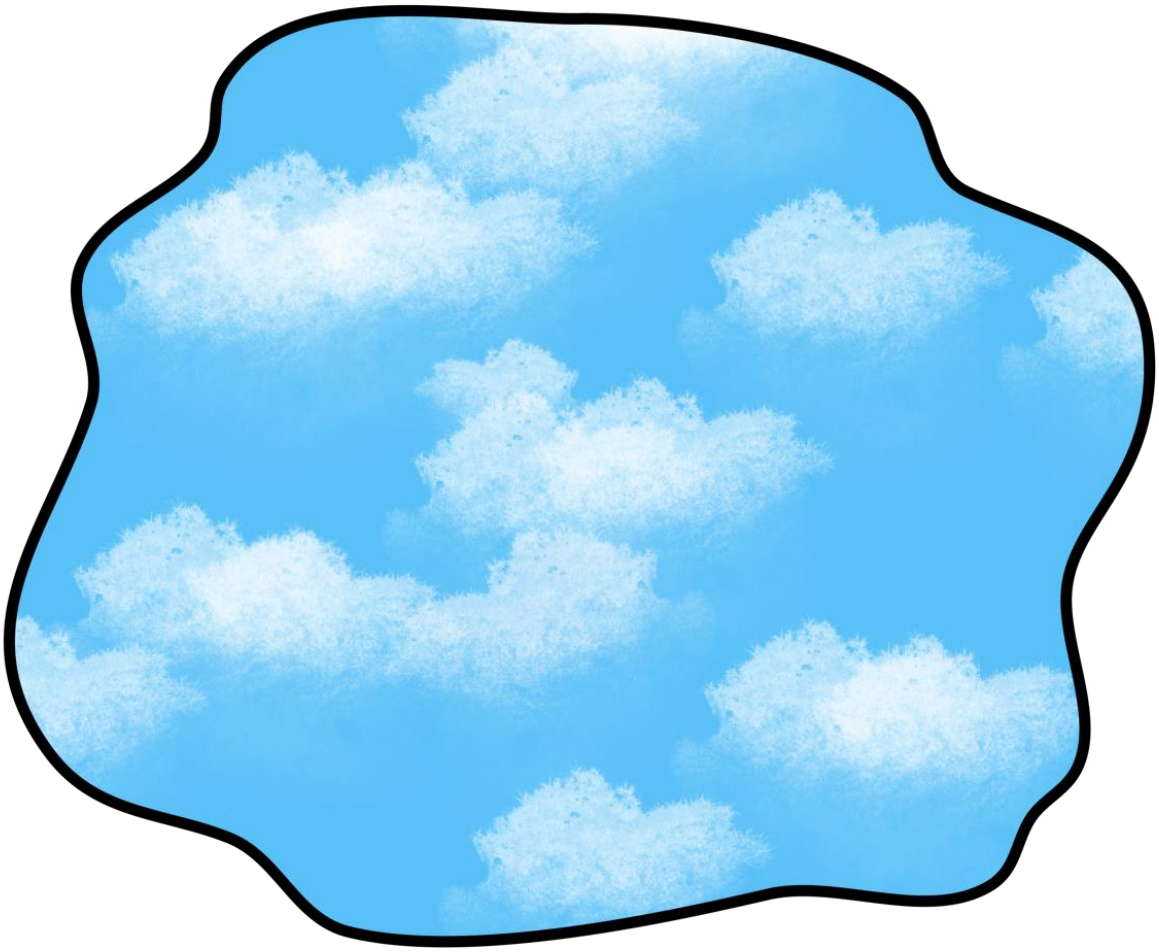

Cé mhéad balún?

a ceathair

Seomra Ranga © Seomra Ranga 2020 www.seomraranga.com

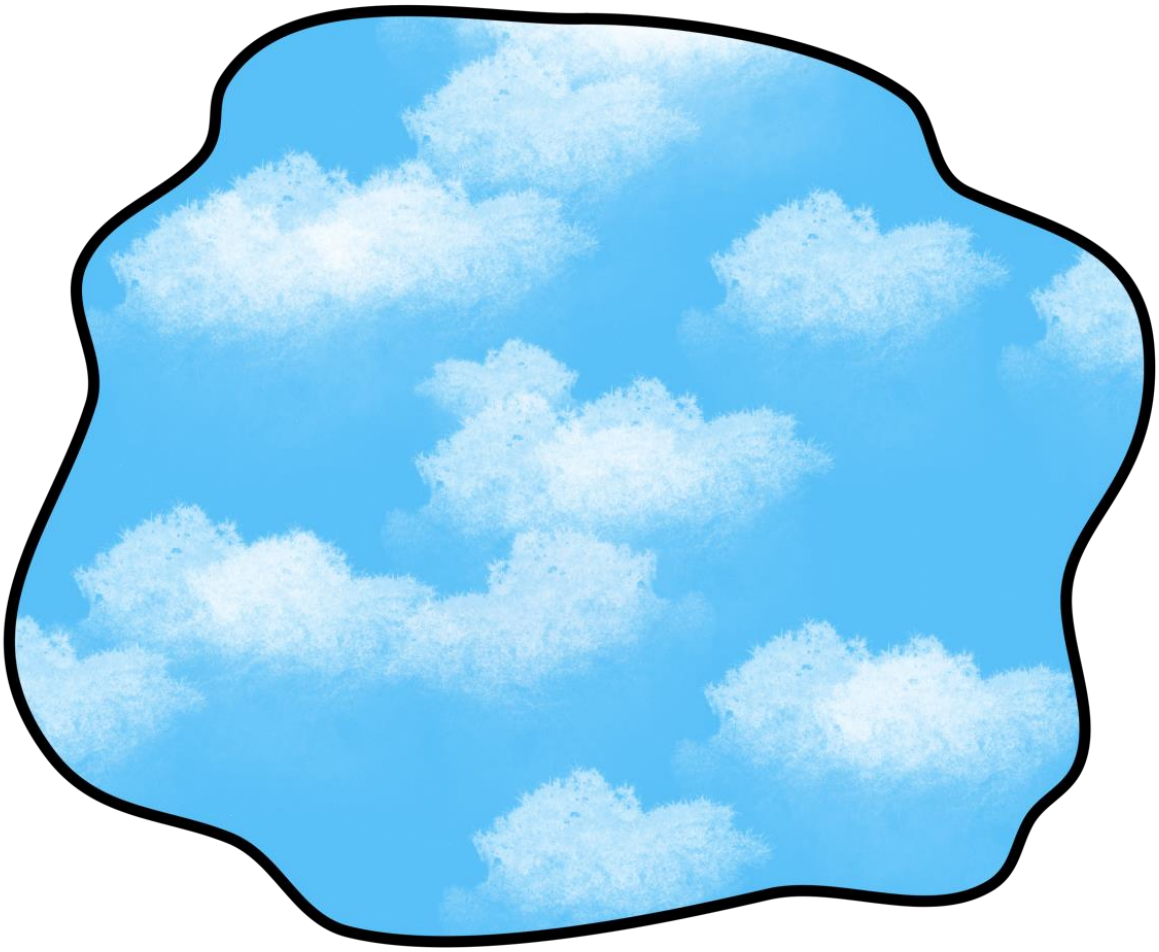

Cé mhéad balún?

a cúig

Seomra Ranga © Seomra Ranga 2020 www.seomraranga.com

Cé mhéad balún?

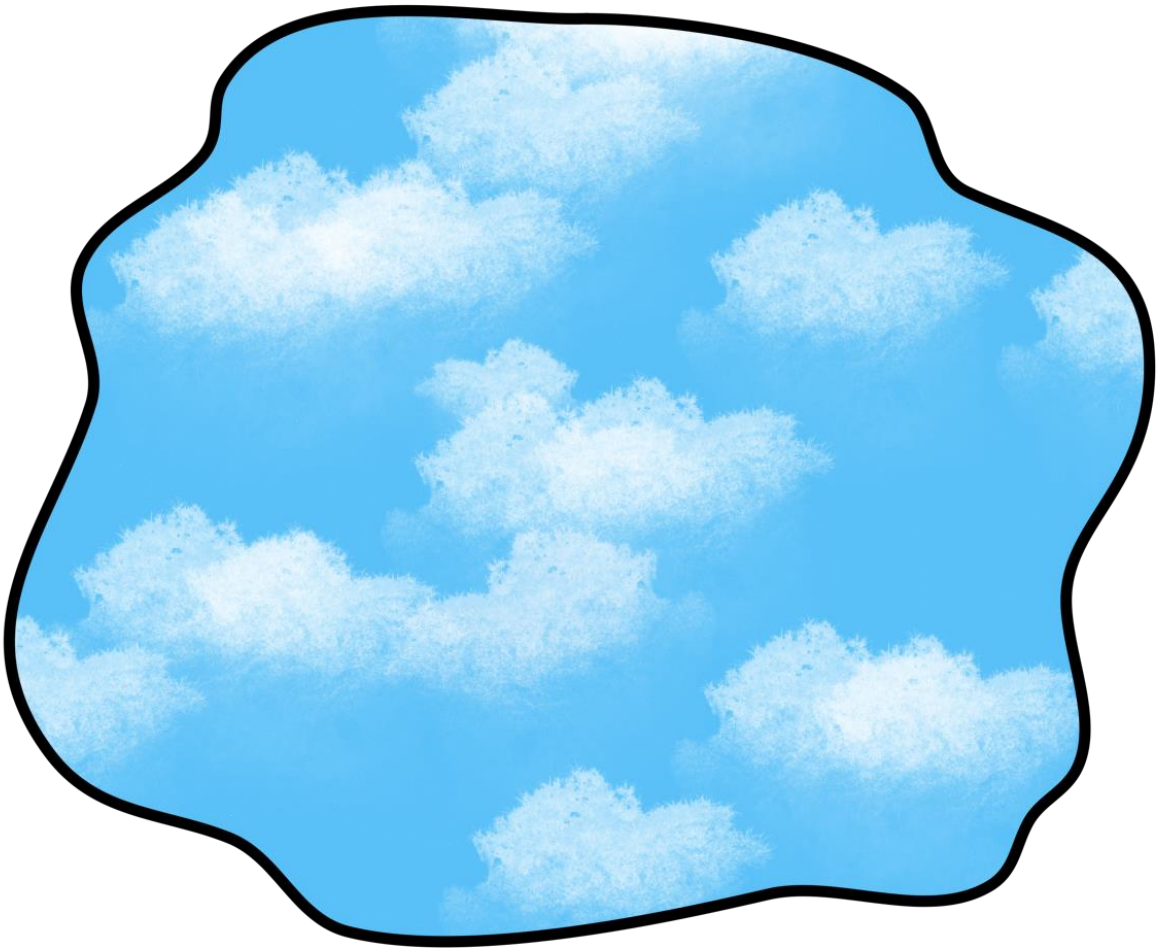

a sé

Seomra Ranga © Seomra Ranga 2020 www.seomraranga.com

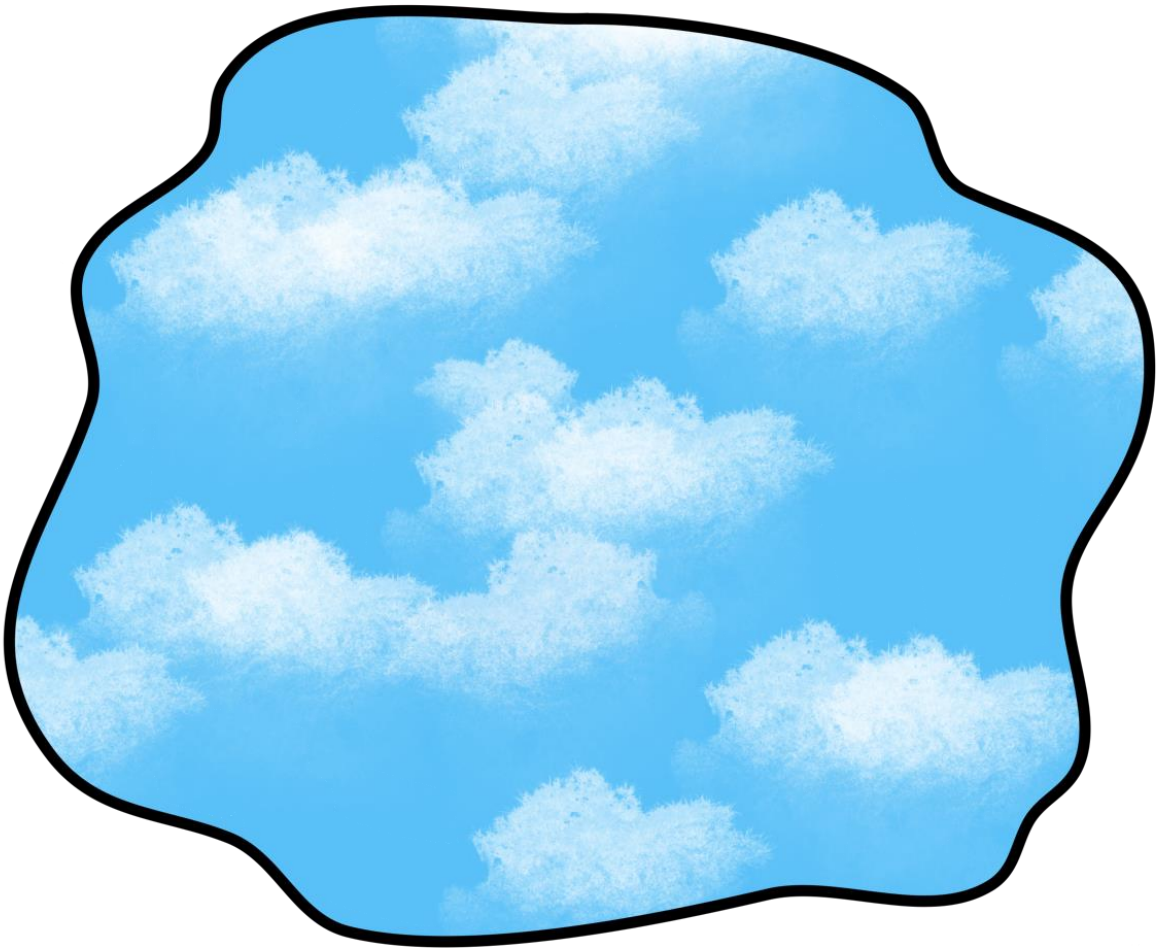

Cé mhéad balún?

a seacht

Seomra Ranga © Seomra Ranga 2020 www.seomraranga.com

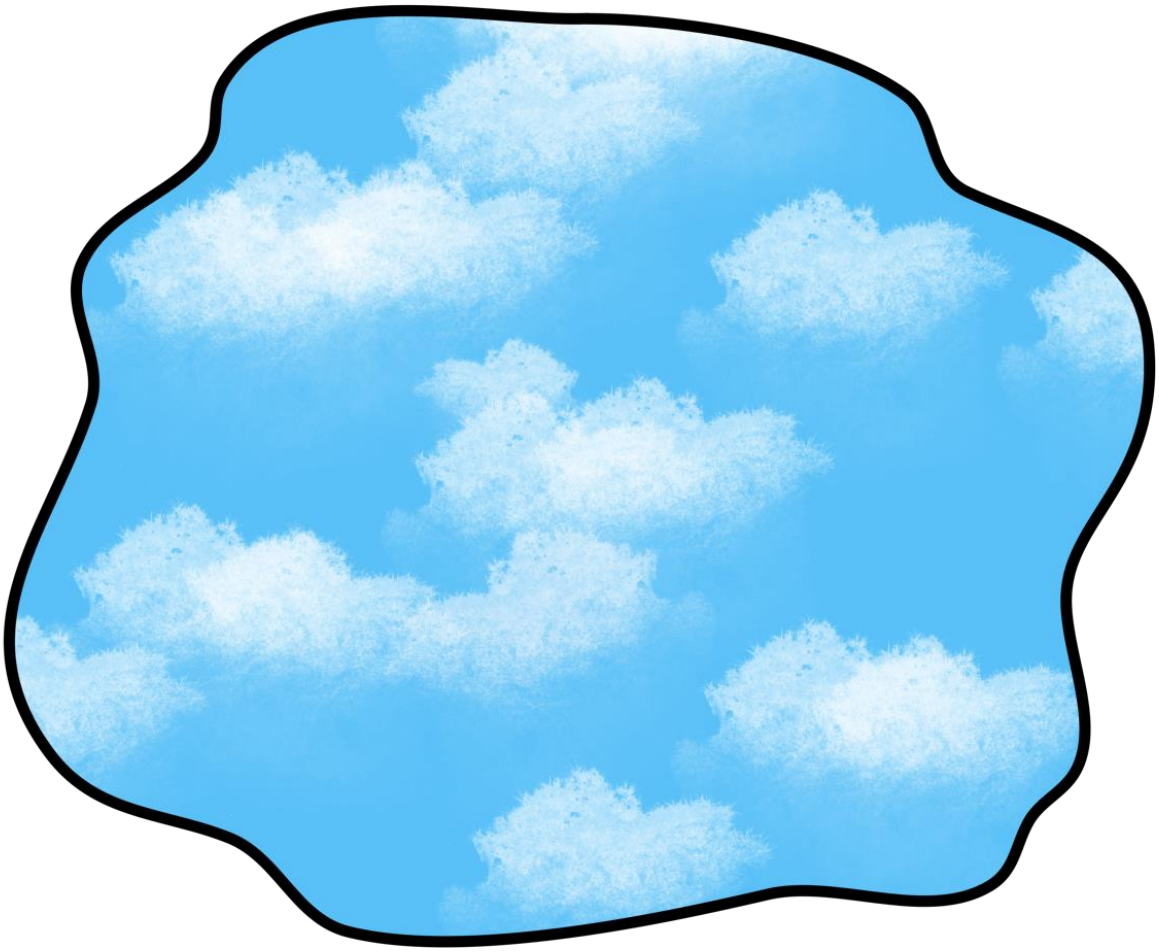

Cé mhéad balún?

a hocht

Seomra Ranga © Seomra Ranga 2020 www.seomraranga.com

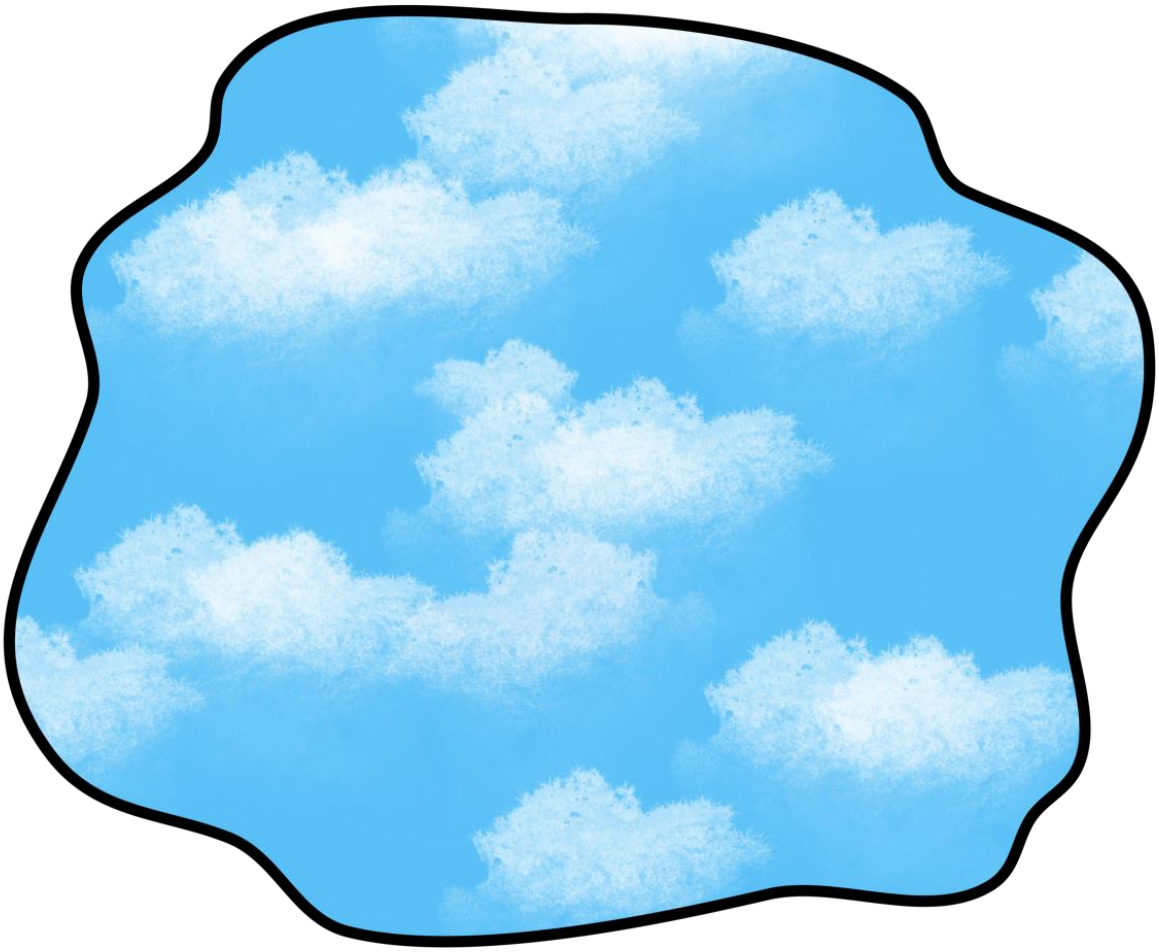

Cé mhéad balún?

a naoi

Seomra Ranga © Seomra Ranga 2020 www.seomraranga.com

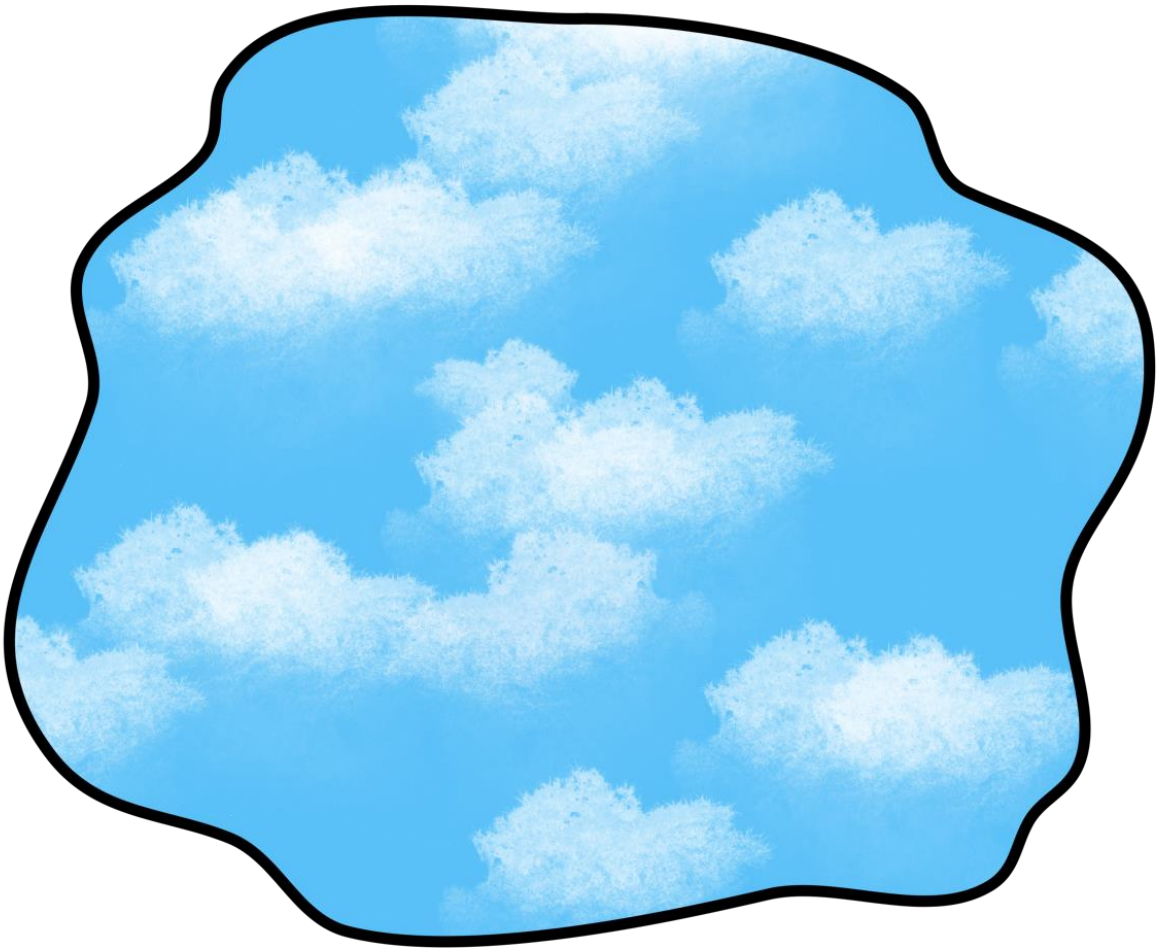

Cé mhéad balún?

a deich

Seomra Ranga © Seomra Ranga 2020 www.seomraranga.com

Cé mhéad balún?

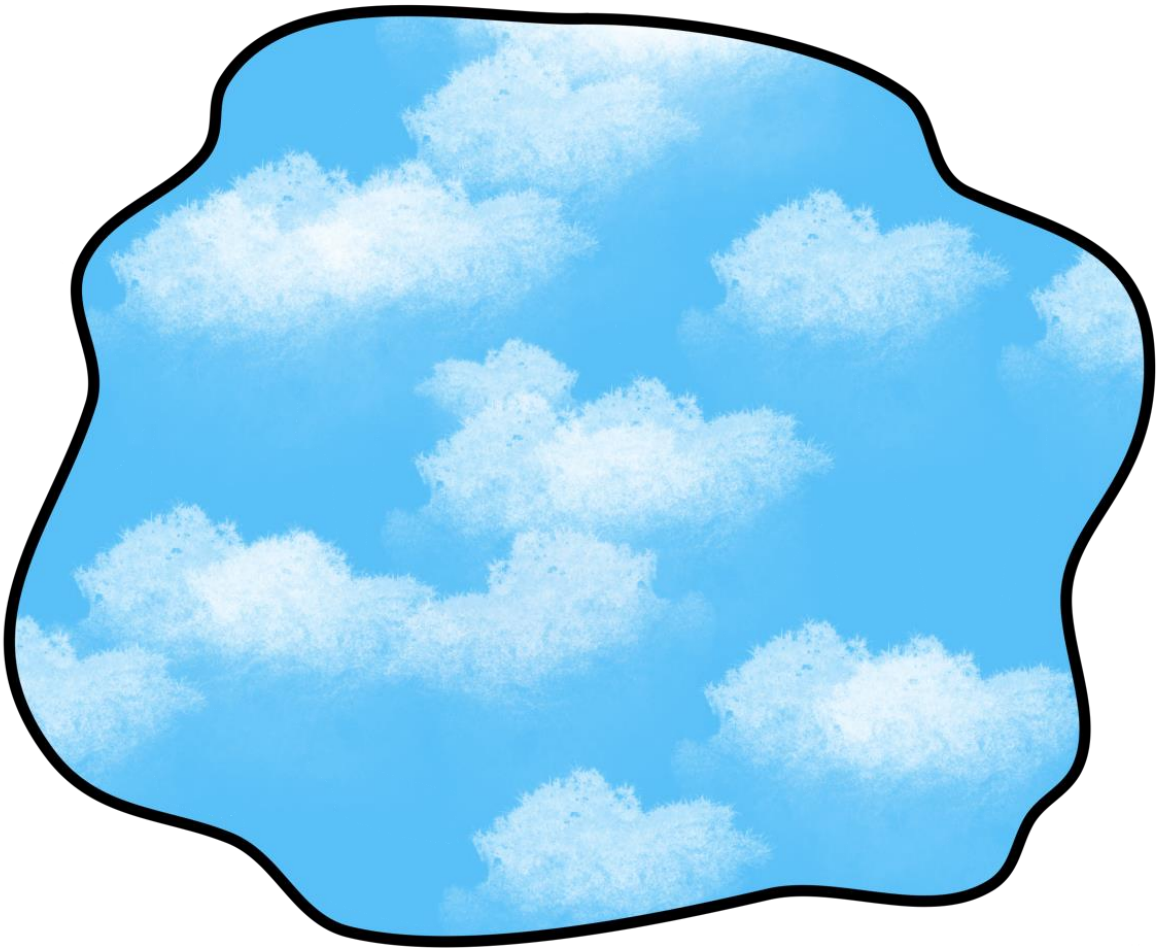

0

Seomra Ranga © Seomra Ranga 2020 www.seomraranga.com

Cé mhéad balún?

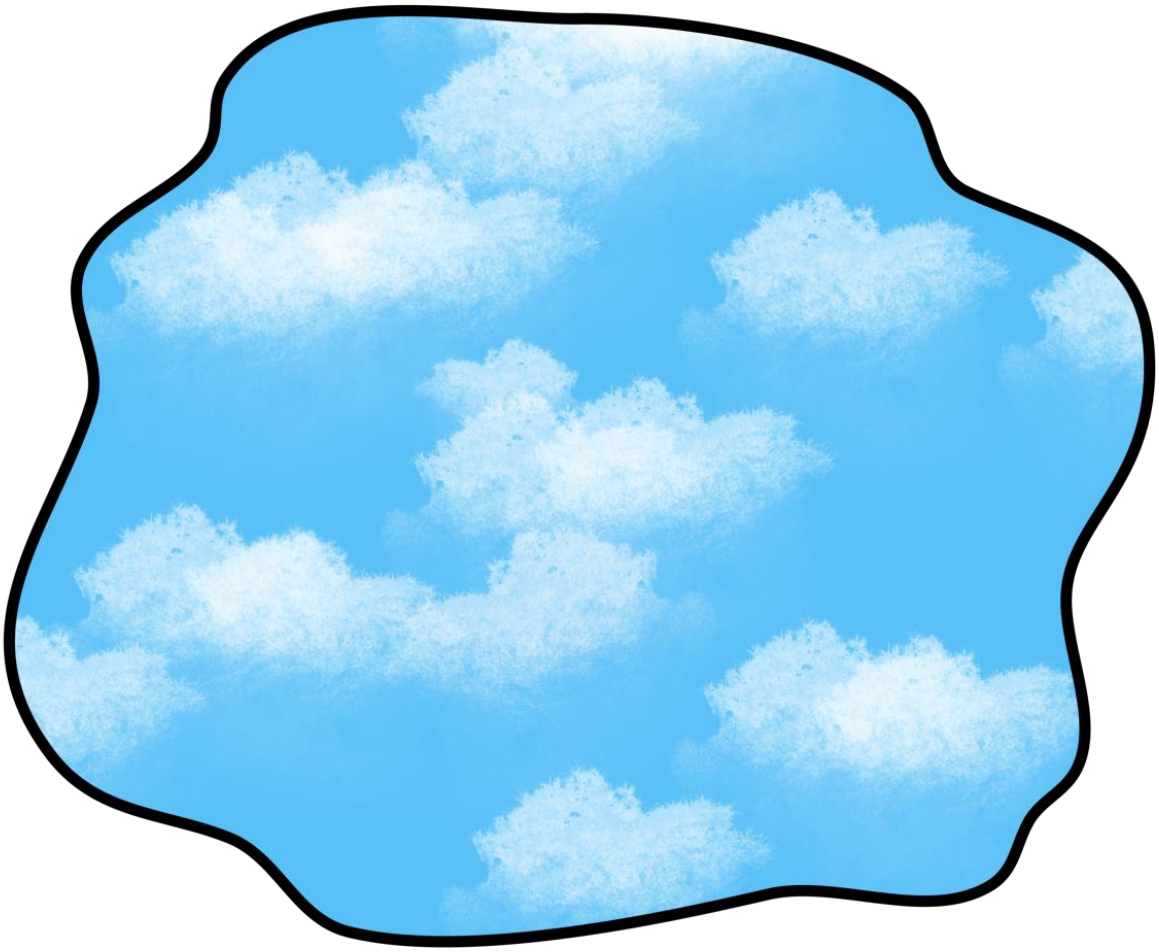

Seomra Ranga © Seomra Ranga 2020 www.seomraranga.com

Cé mhéad balún?

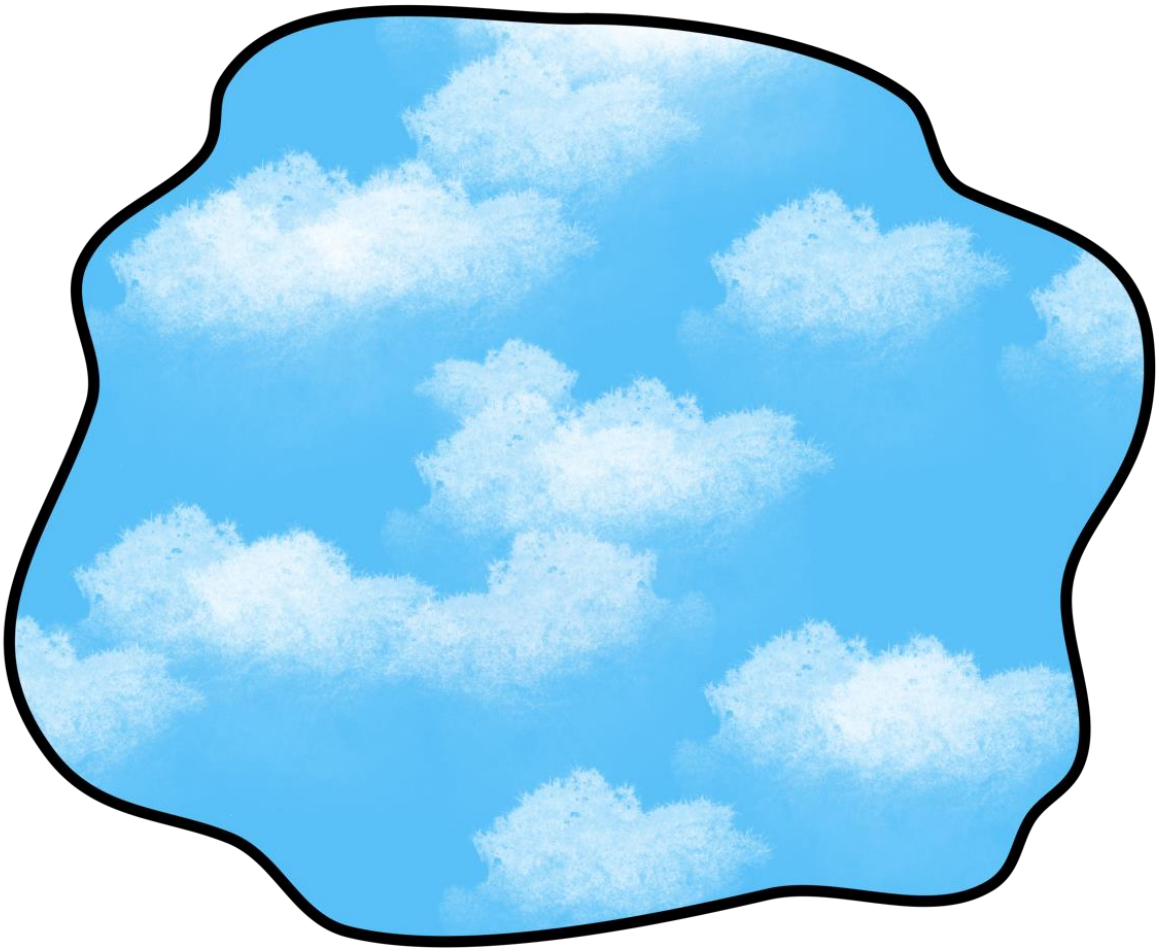

2

Seomra Ranga © Seomra Ranga 2020 www.seomraranga.com

Cé mhéad balún?

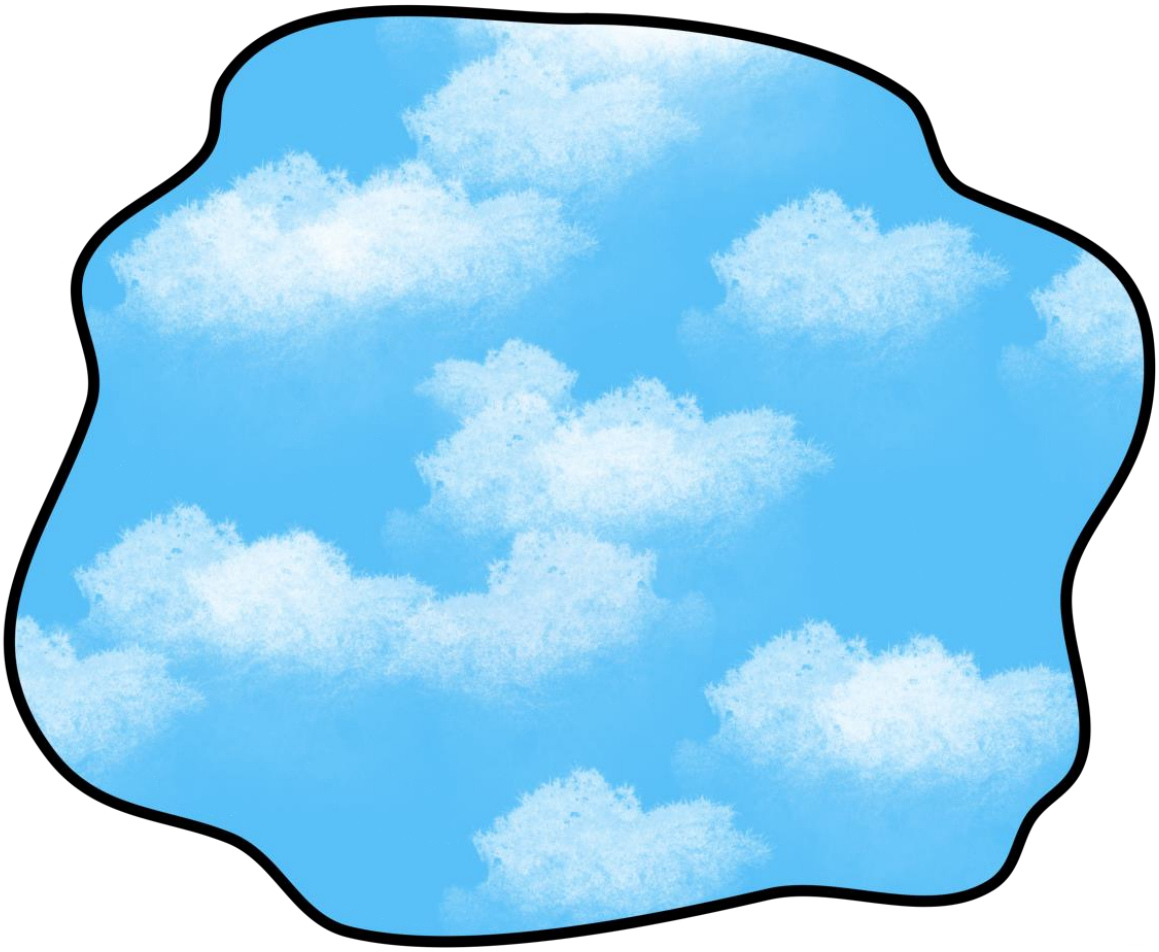

3

Seomra Ranga © Seomra Ranga 2020 www.seomraranga.com

Cé mhéad balún?

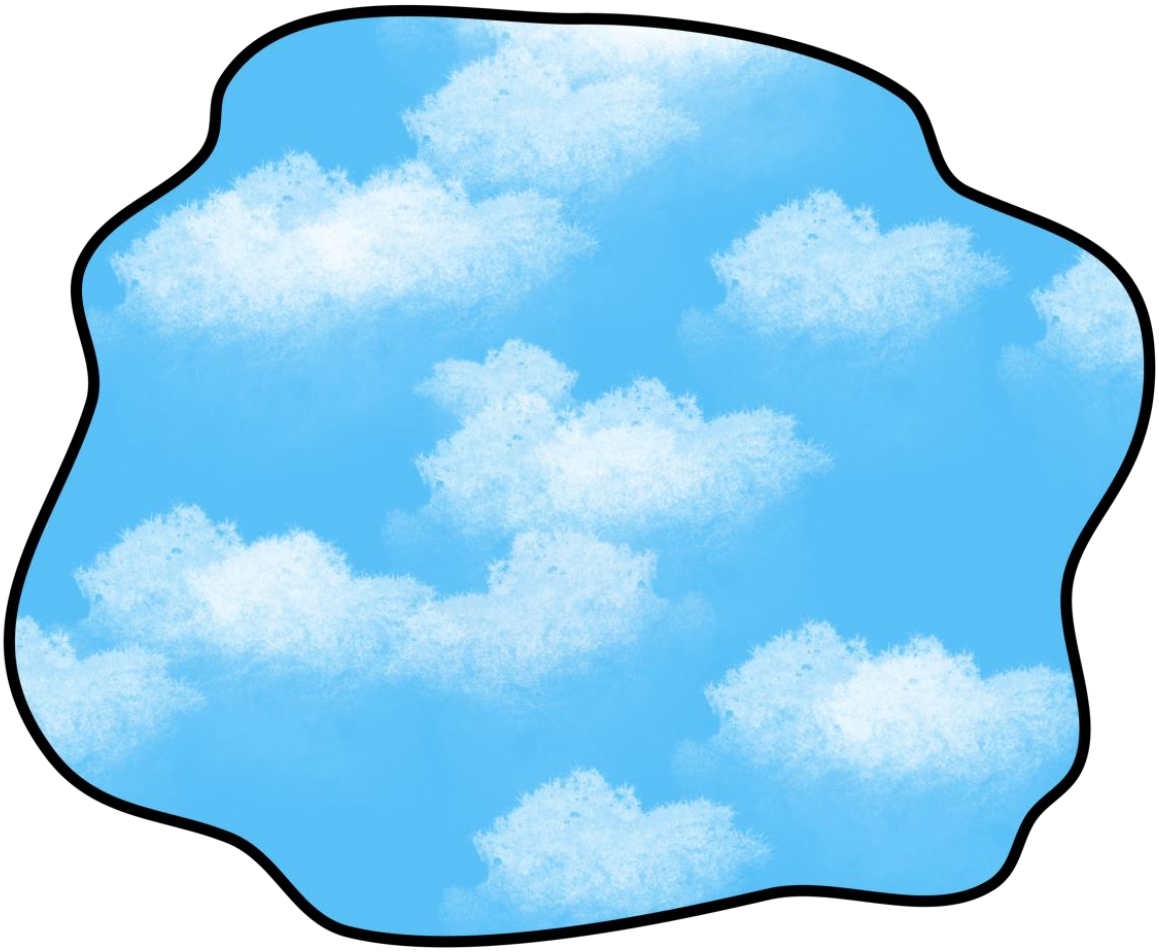

4

Seomra Ranga © Seomra Ranga 2020 www.seomraranga.com

Cé mhéad balún?

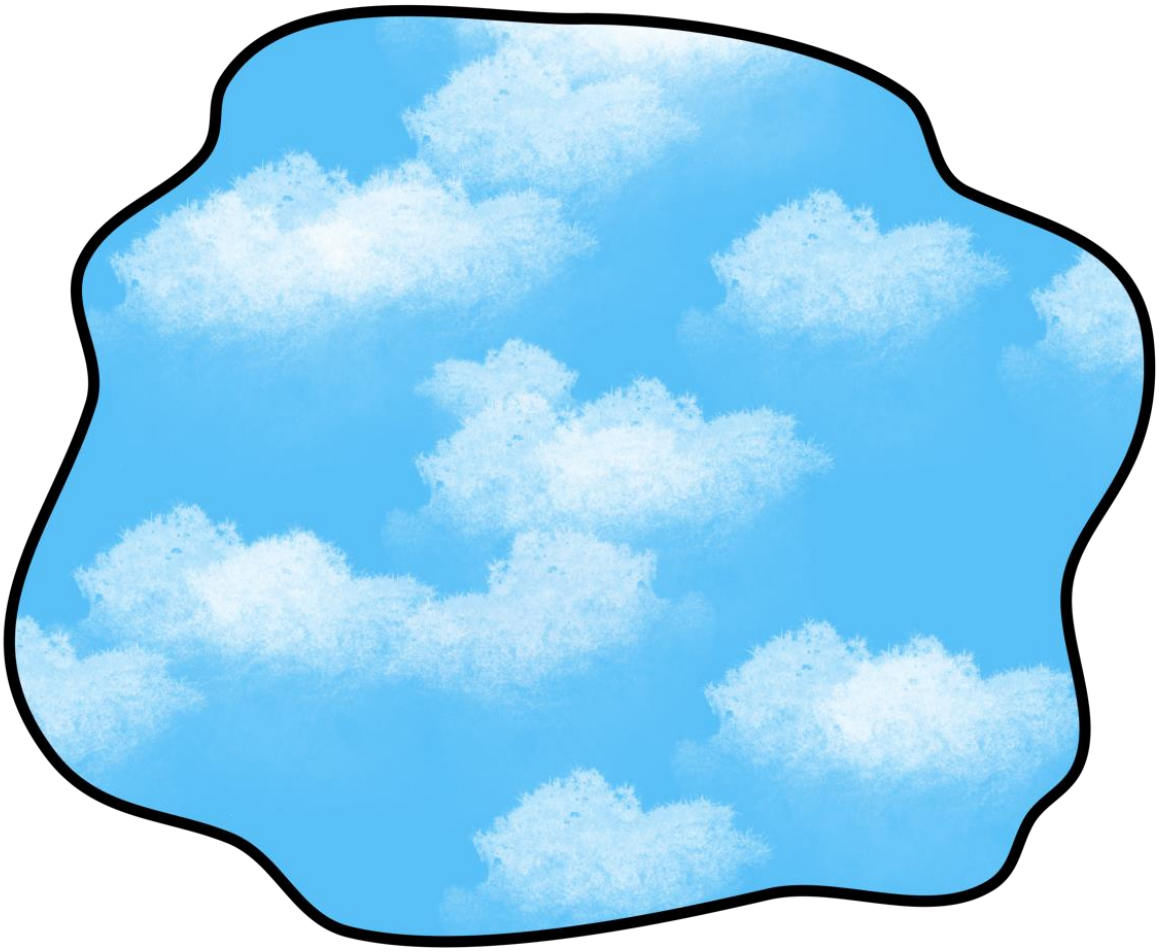

5

Seomra Ranga © Seomra Ranga 2020 www.seomraranga.com

Cé mhéad balún?

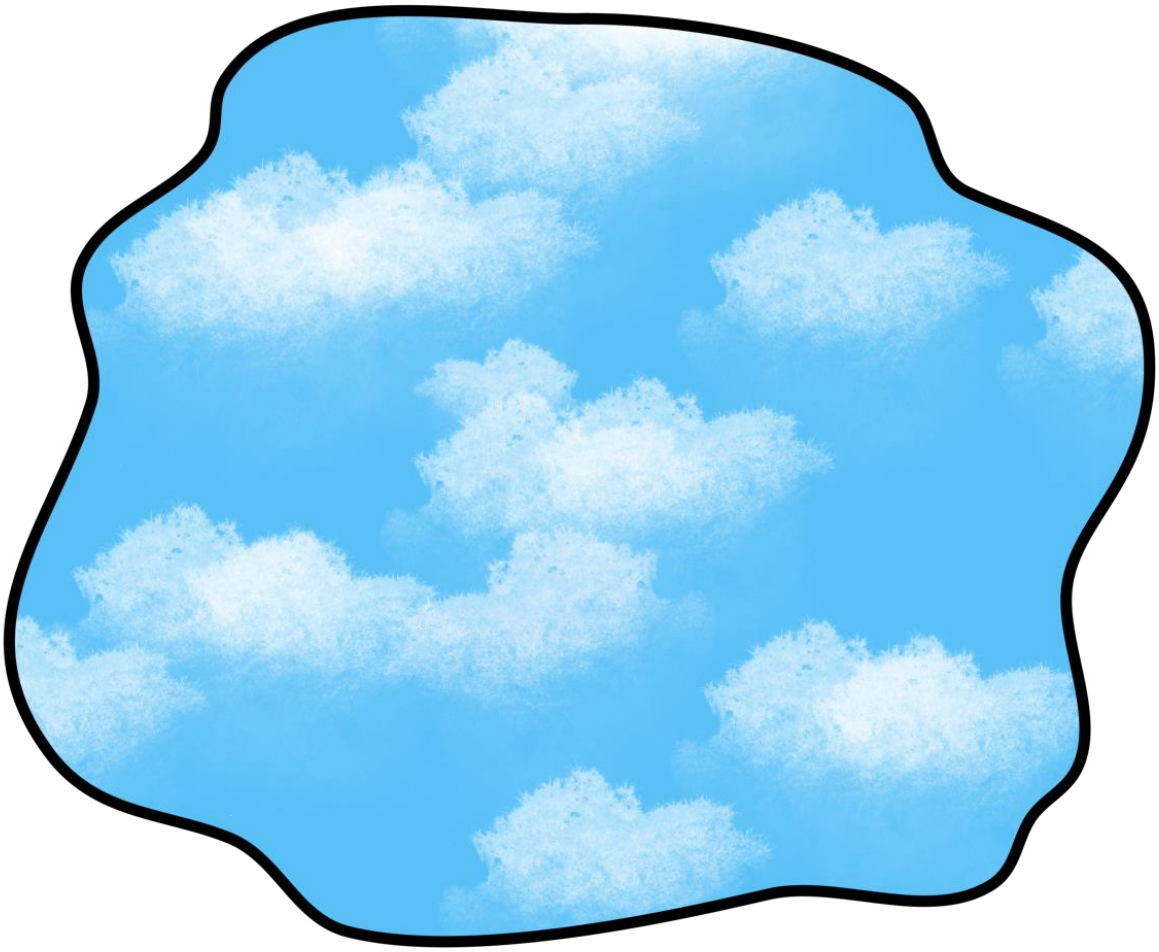

6

Seomra Ranga © Seomra Ranga 2020 www.seomraranga.com

Cé mhéad balún?

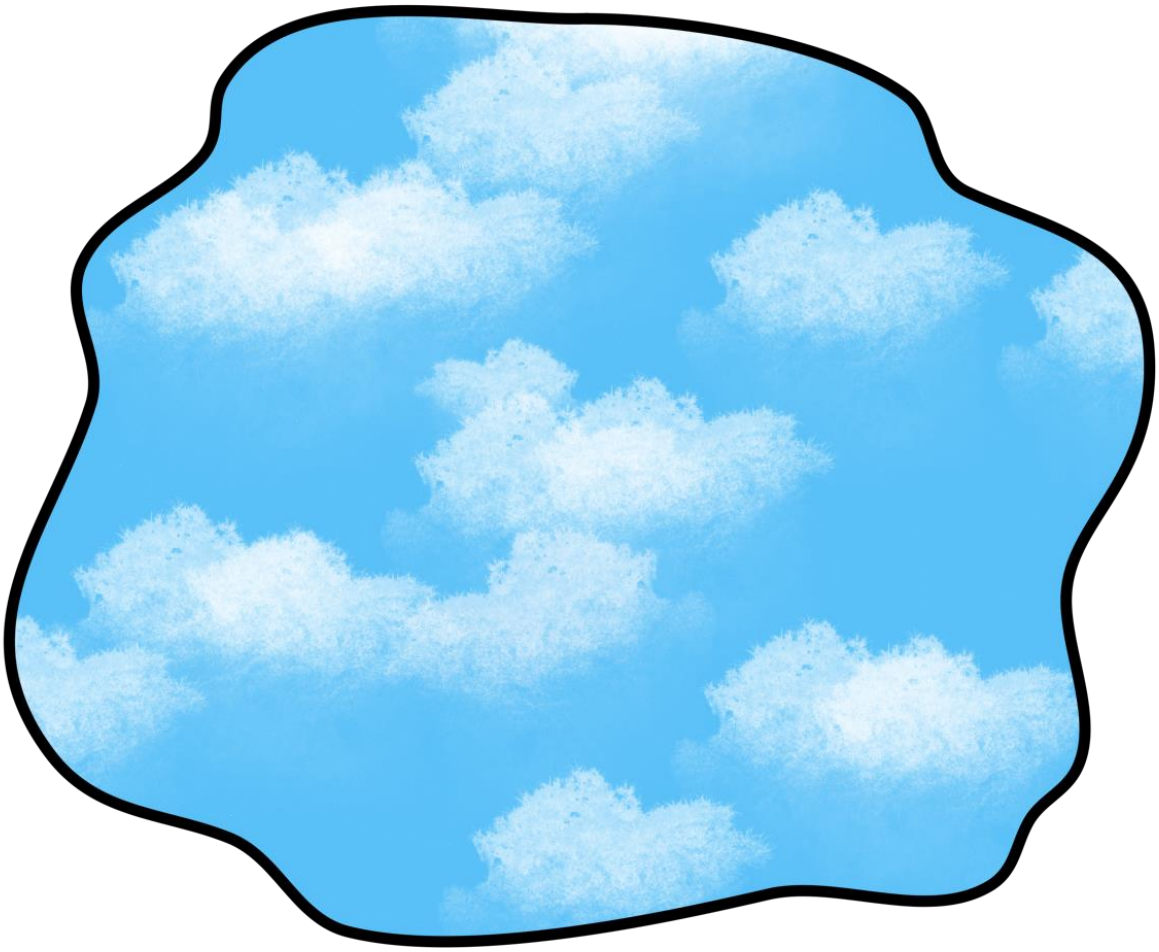

7

Seomra Ranga © Seomra Ranga 2020 www.seomraranga.com

Cé mhéad balún?

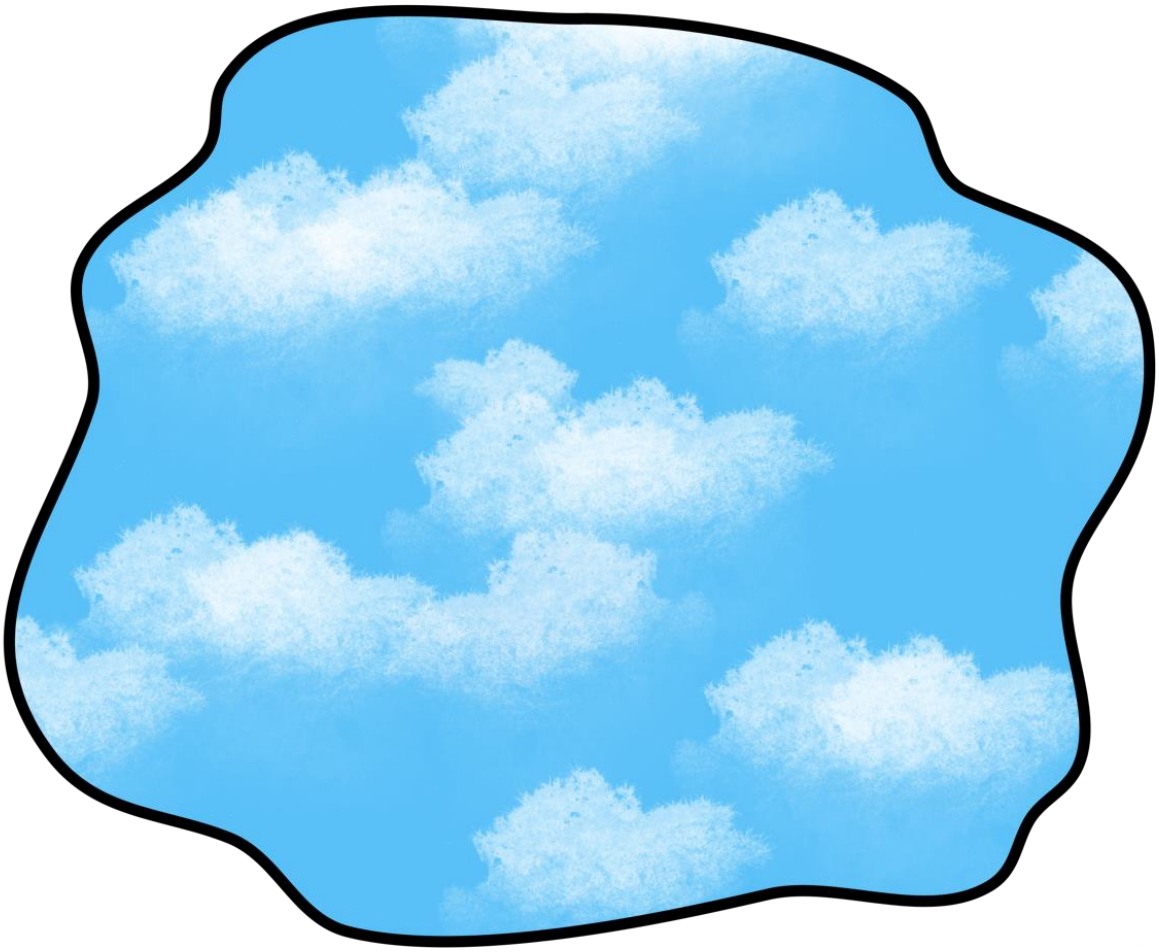

8

Seomra Ranga © Seomra Ranga 2020 www.seomraranga.com

Cé mhéad balún?

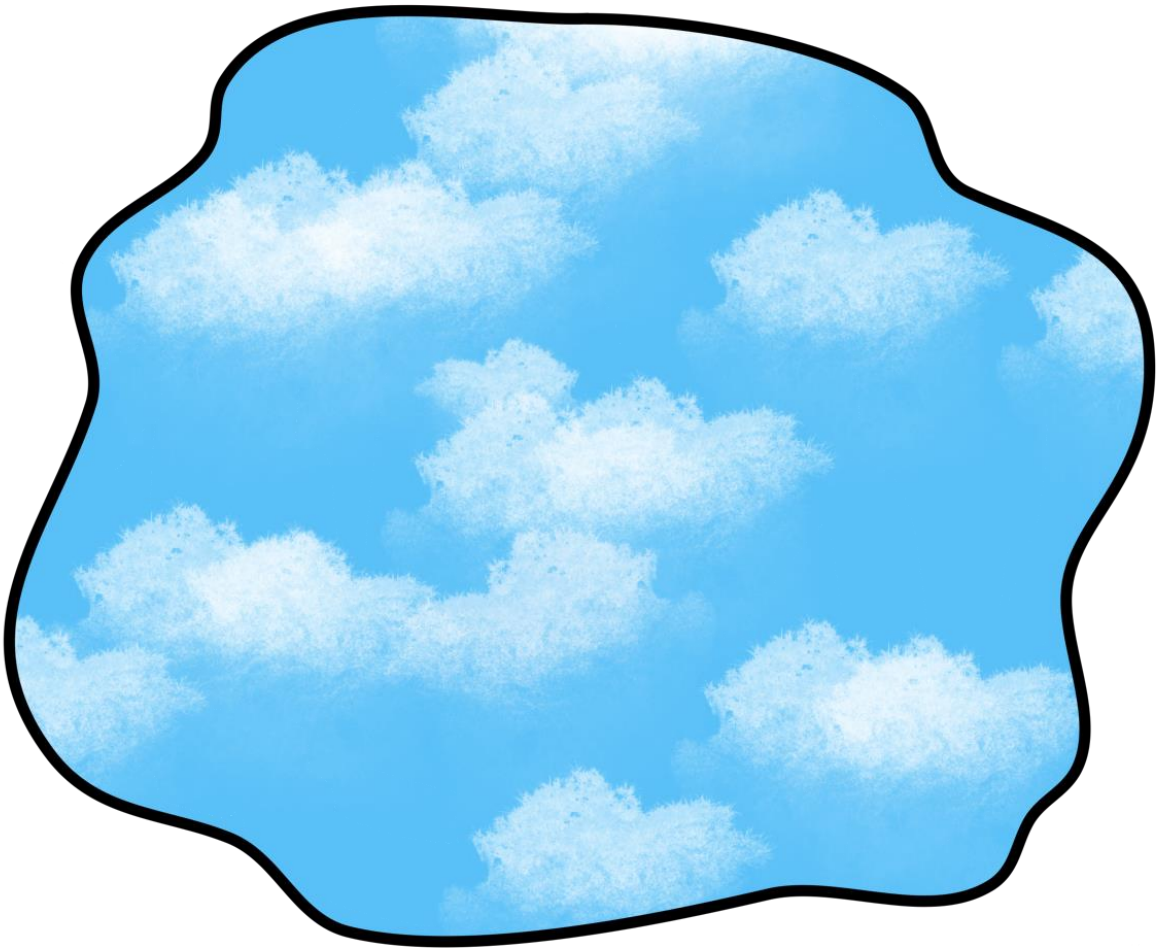

9

Seomra Ranga © Seomra Ranga 2020 www.seomraranga.com

Cé mhéad balún?

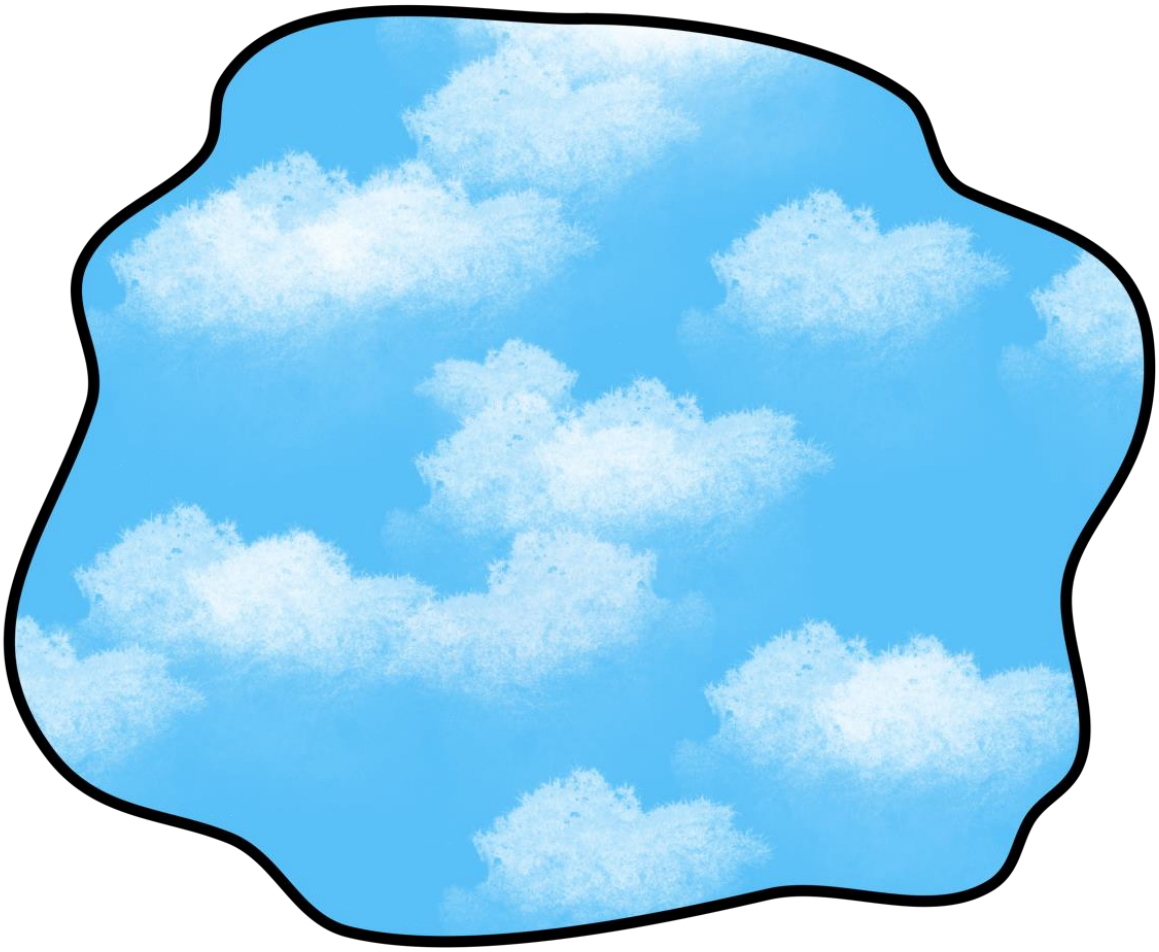

10

Seomra Ranga © Seomra Ranga 2020 www.seomraranga.com

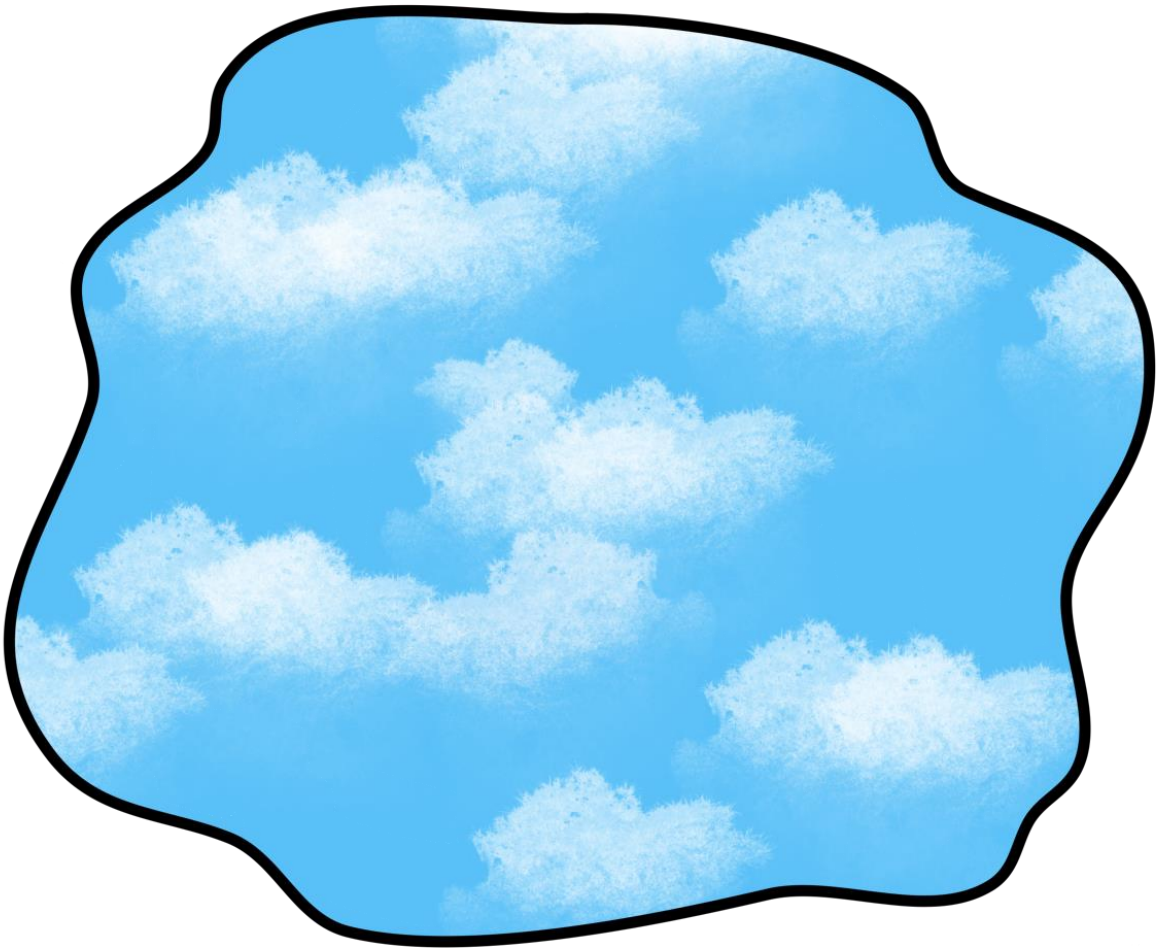

Cé mhéad balún?

0 (a naid)

Seomra Ranga © Seomra Ranga 2020 www.seomraranga.com

Cé mhéad balún?

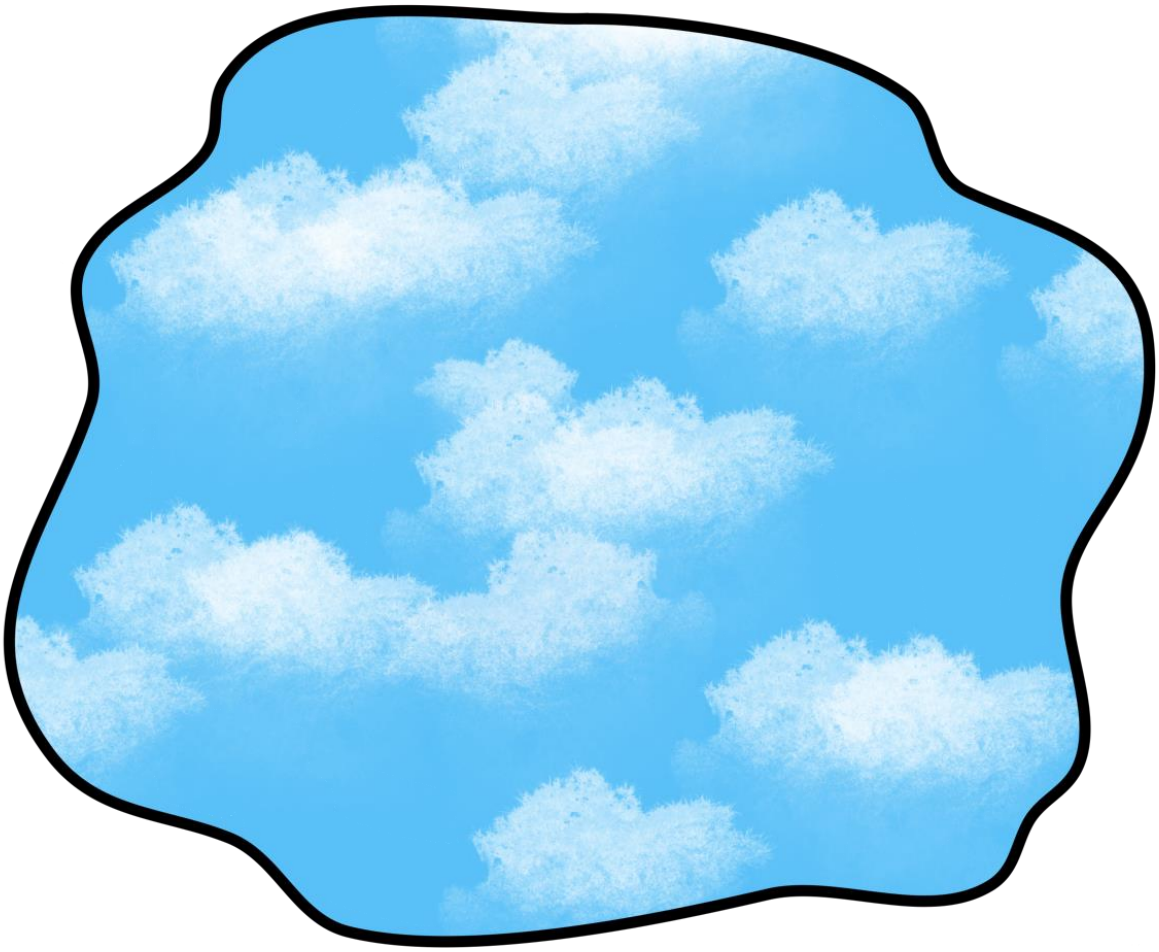

1 (a haon)

Seomra Ranga © Seomra Ranga 2020 www.seomraranga.com

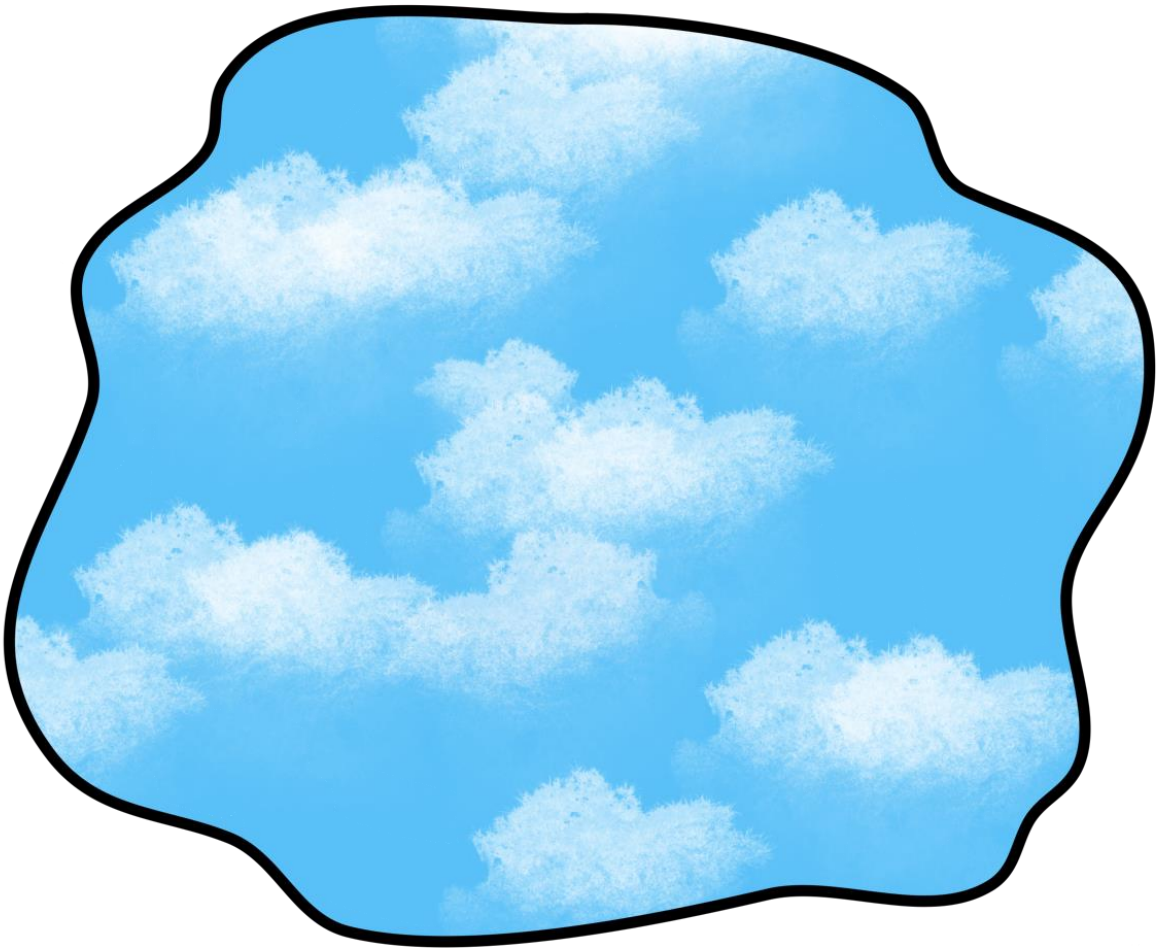

Cé mhéad balún?

2 (a dó)

Seomra Ranga © Seomra Ranga 2020 www.seomraranga.com

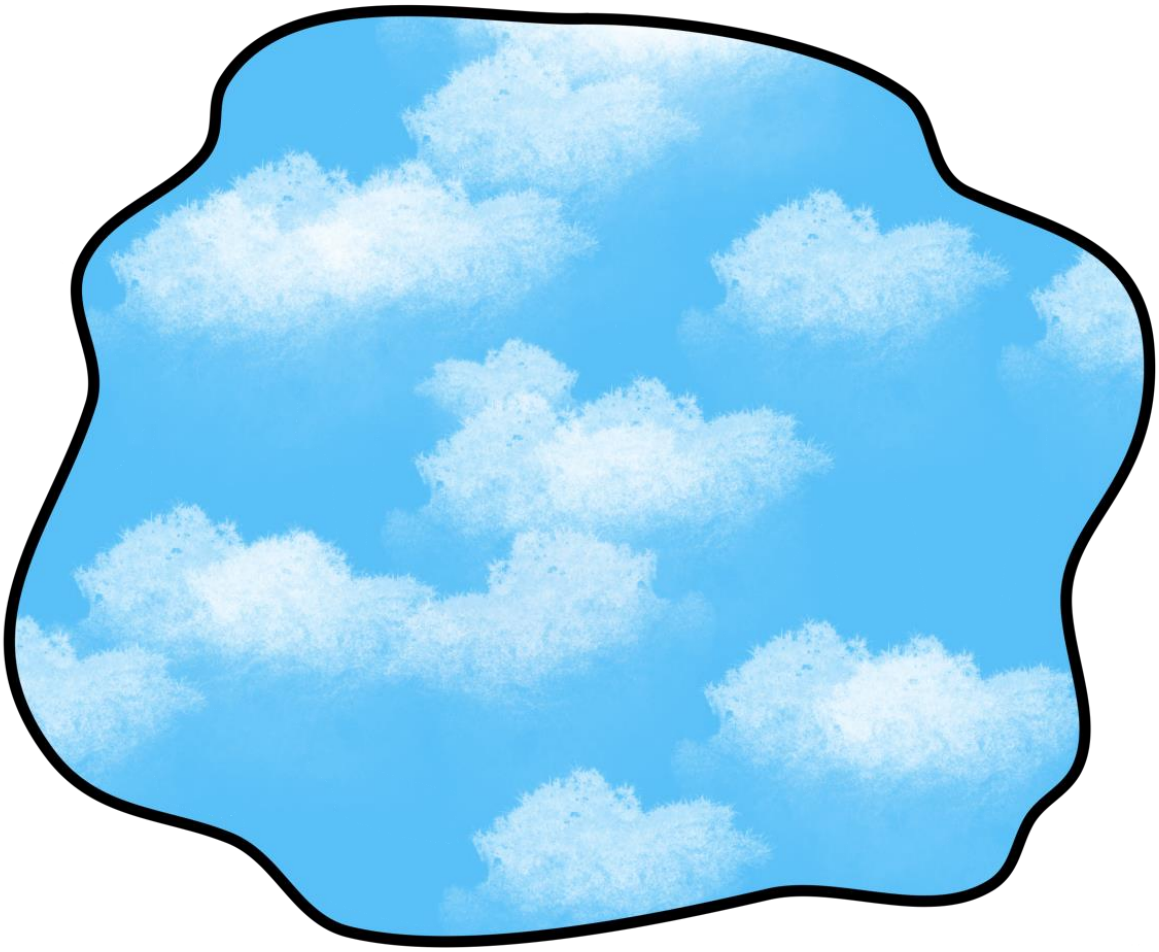

Cé mhéad balún?

3 (a trí)

Seomra Ranga © Seomra Ranga 2020 www.seomraranga.com

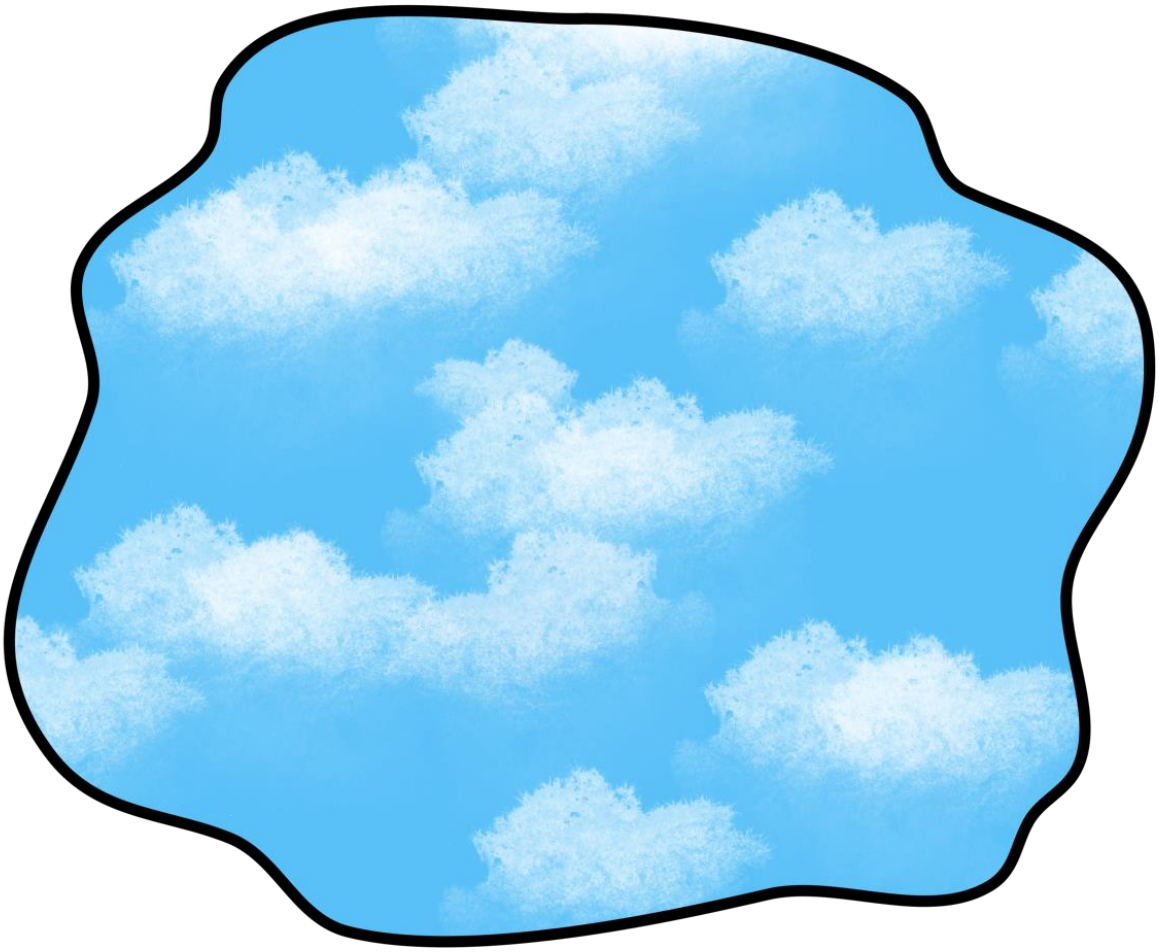

Cé mhéad balún?

4 (a ceathair)

Seomra Ranga © Seomra Ranga 2020 www.seomraranga.com

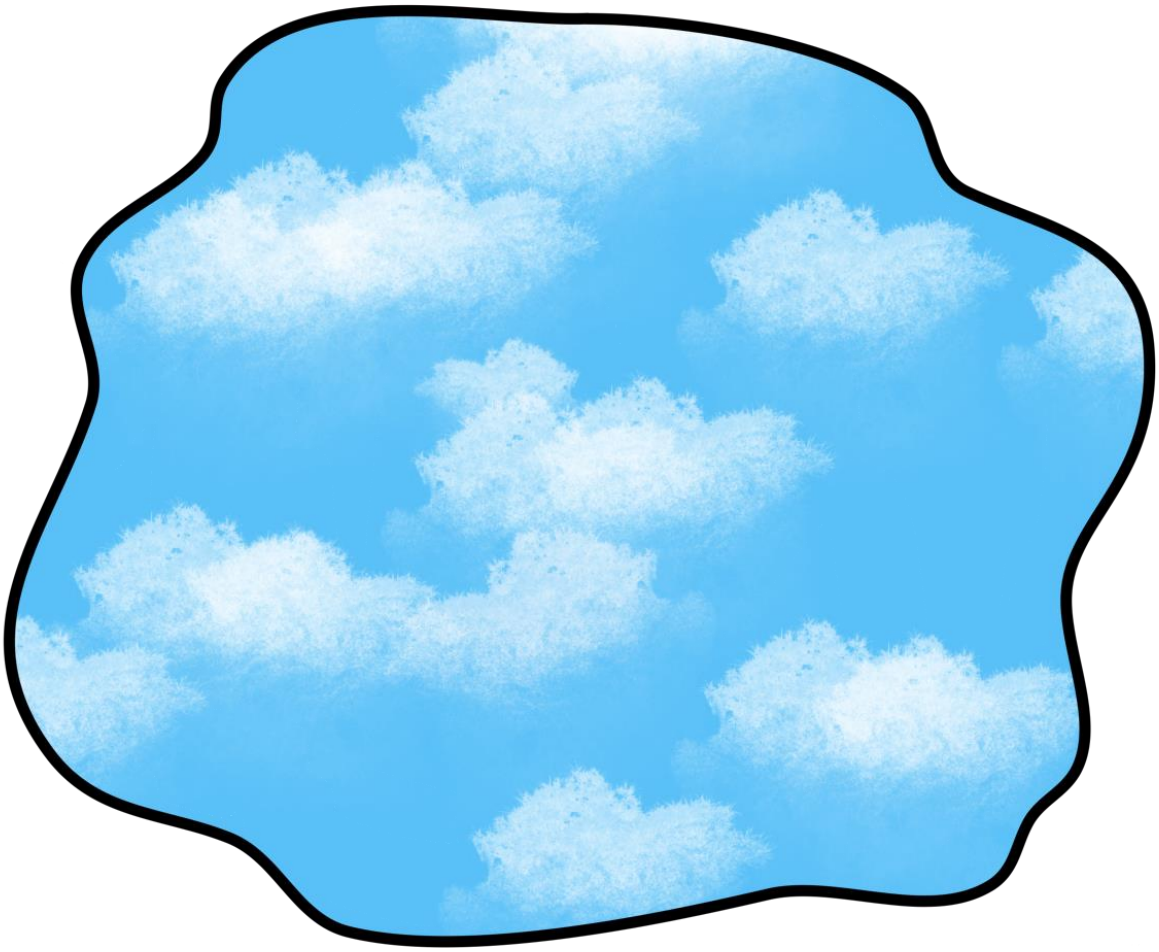

Cé mhéad balún?

5 (a cúig)

Seomra Ranga © Seomra Ranga 2020 www.seomraranga.com

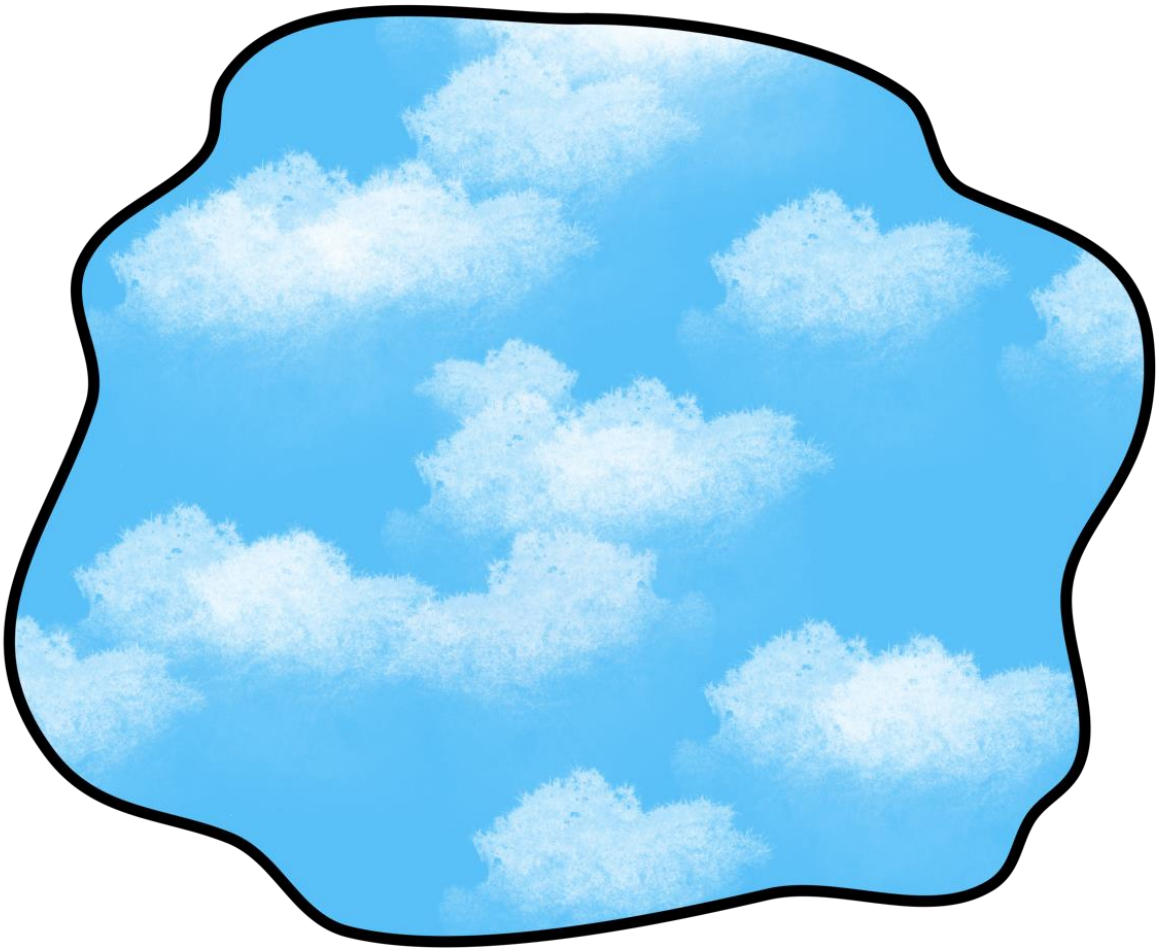

Cé mhéad balún?

6 (a sé)

Seomra Ranga © Seomra Ranga 2020 www.seomraranga.com

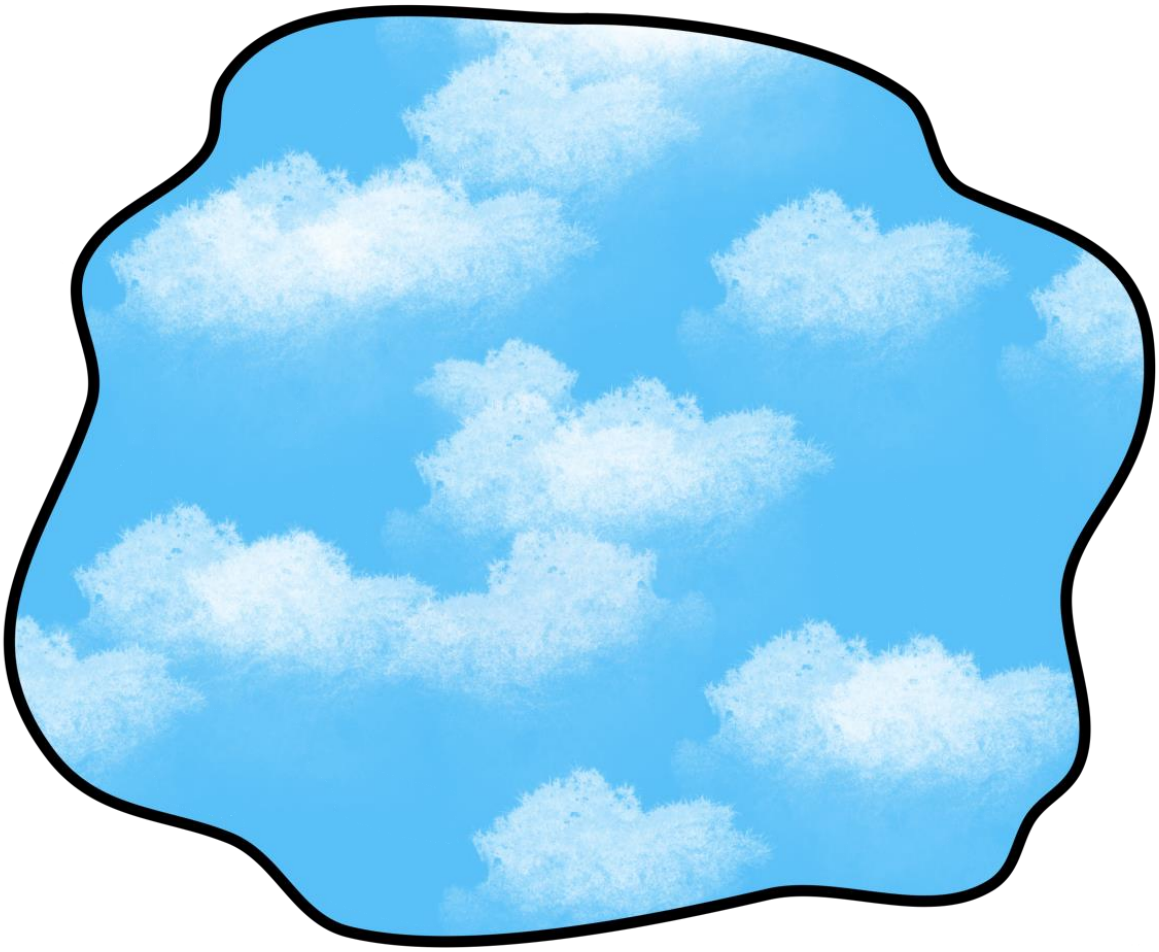

Cé mhéad balún?

7 (a seacht)

Seomra Ranga © Seomra Ranga 2020 www.seomraranga.com

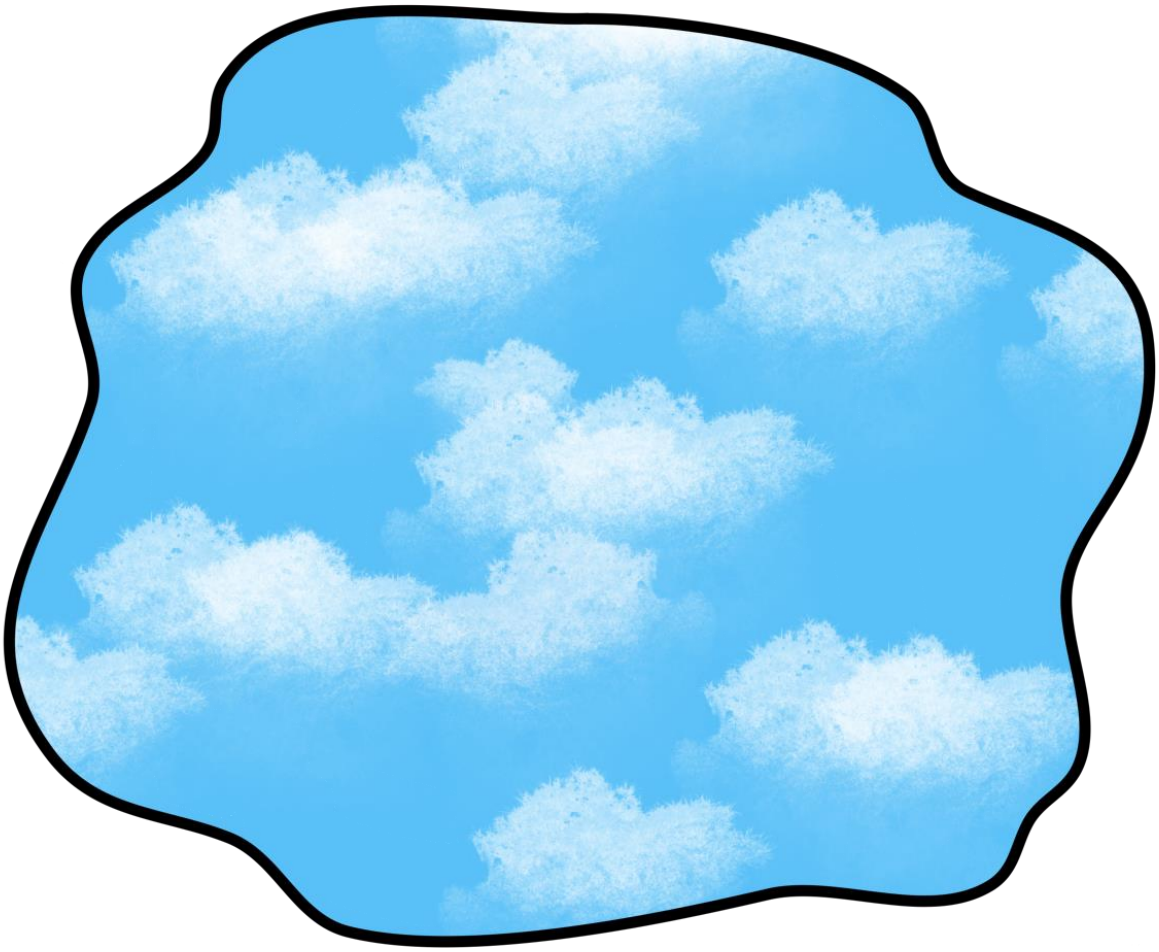

Cé mhéad balún?

8 (a hocht)

Seomra Ranga © Seomra Ranga 2020 www.seomraranga.com

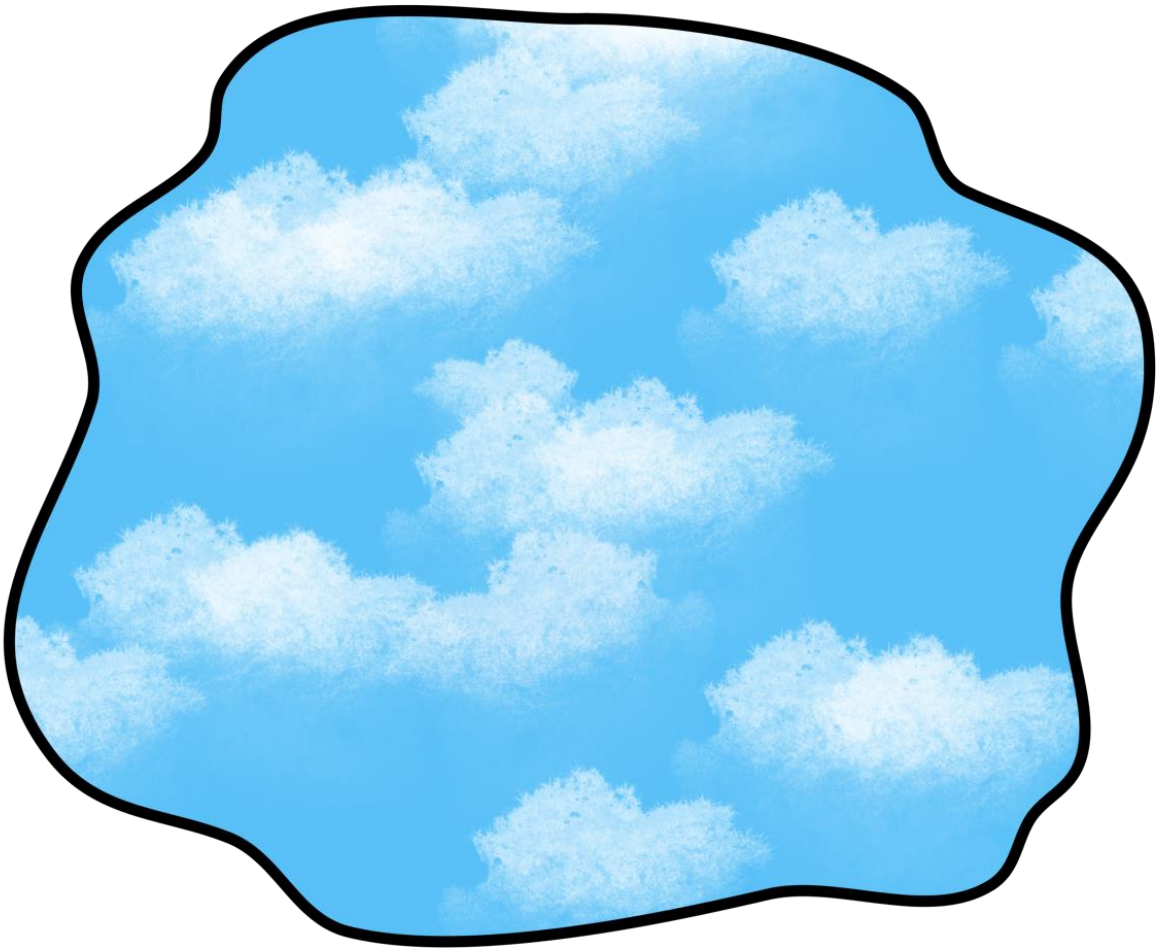

Cé mhéad balún?

9 (a naoi)

Seomra Ranga © Seomra Ranga 2020 www.seomraranga.com

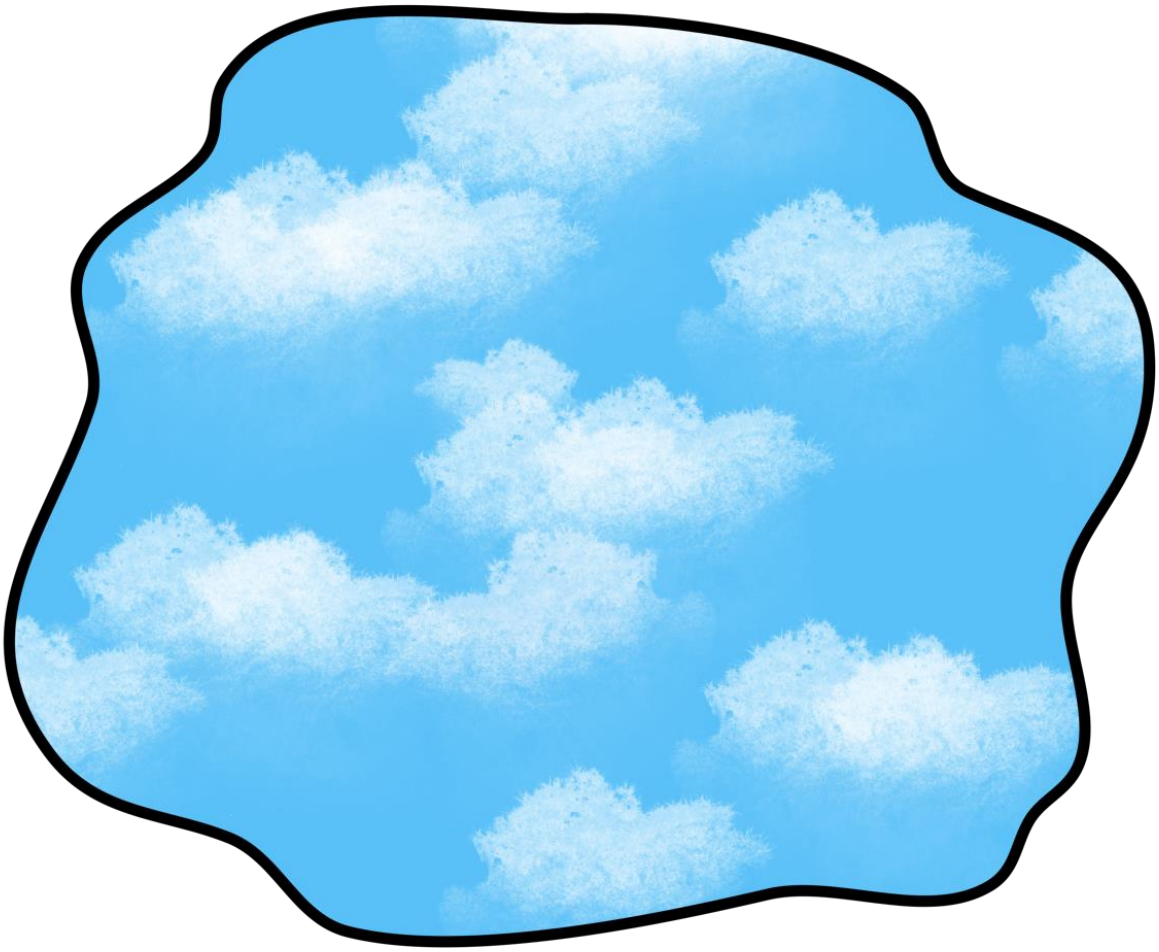

Cé mhéad balún?

10 (a deich)

Seomra Ranga © Seomra Ranga 2020 www.seomraranga.com

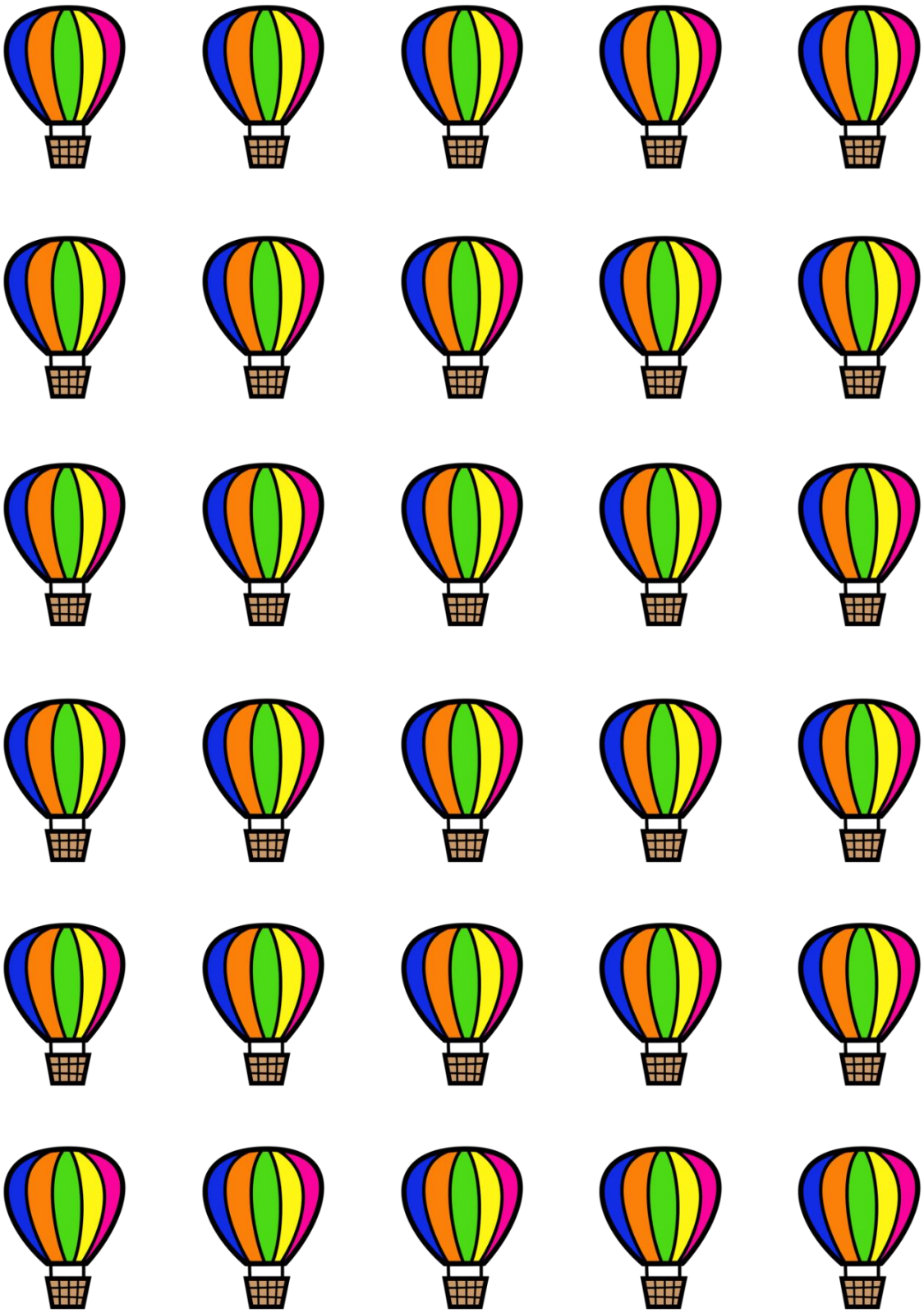

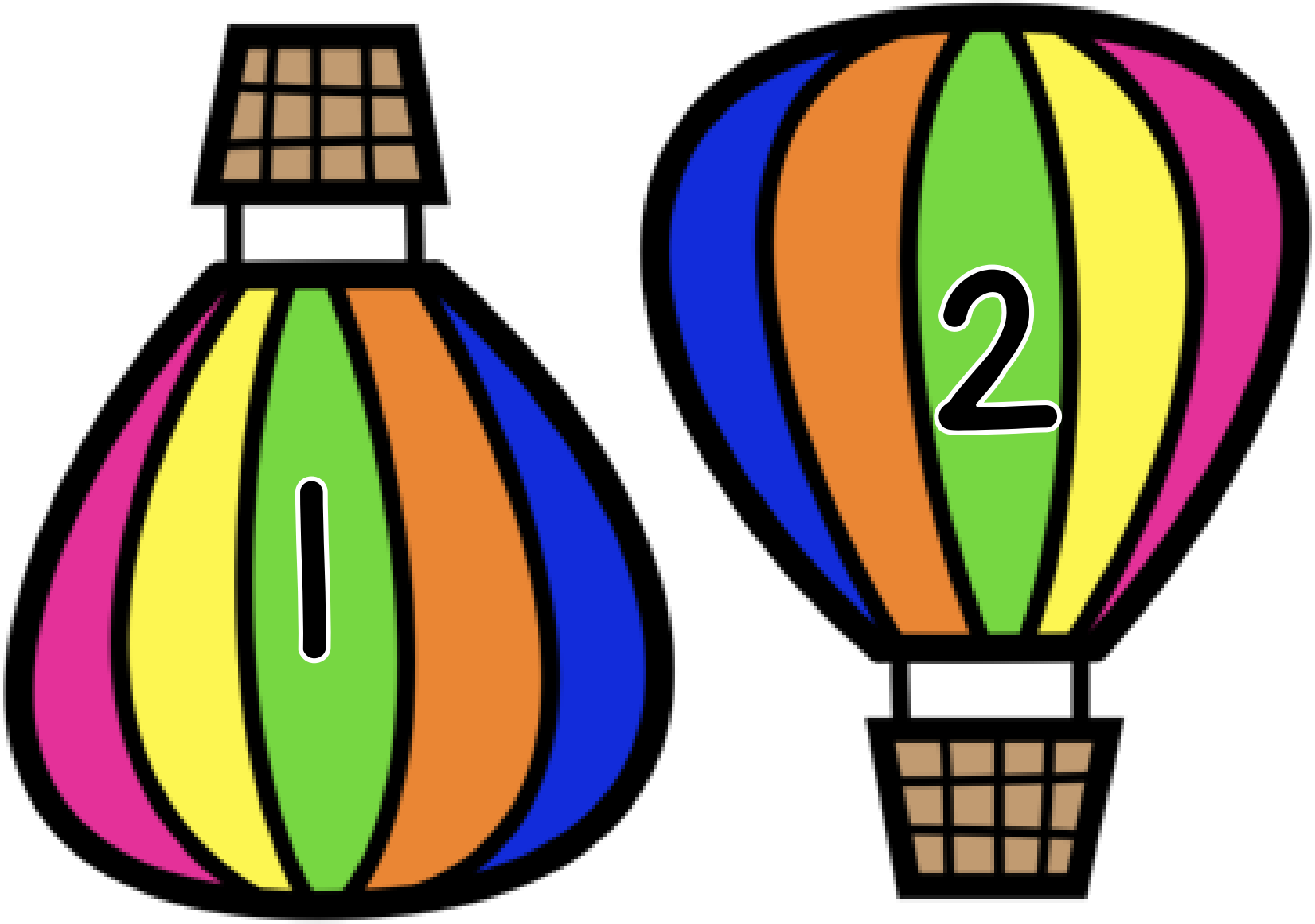
1
2

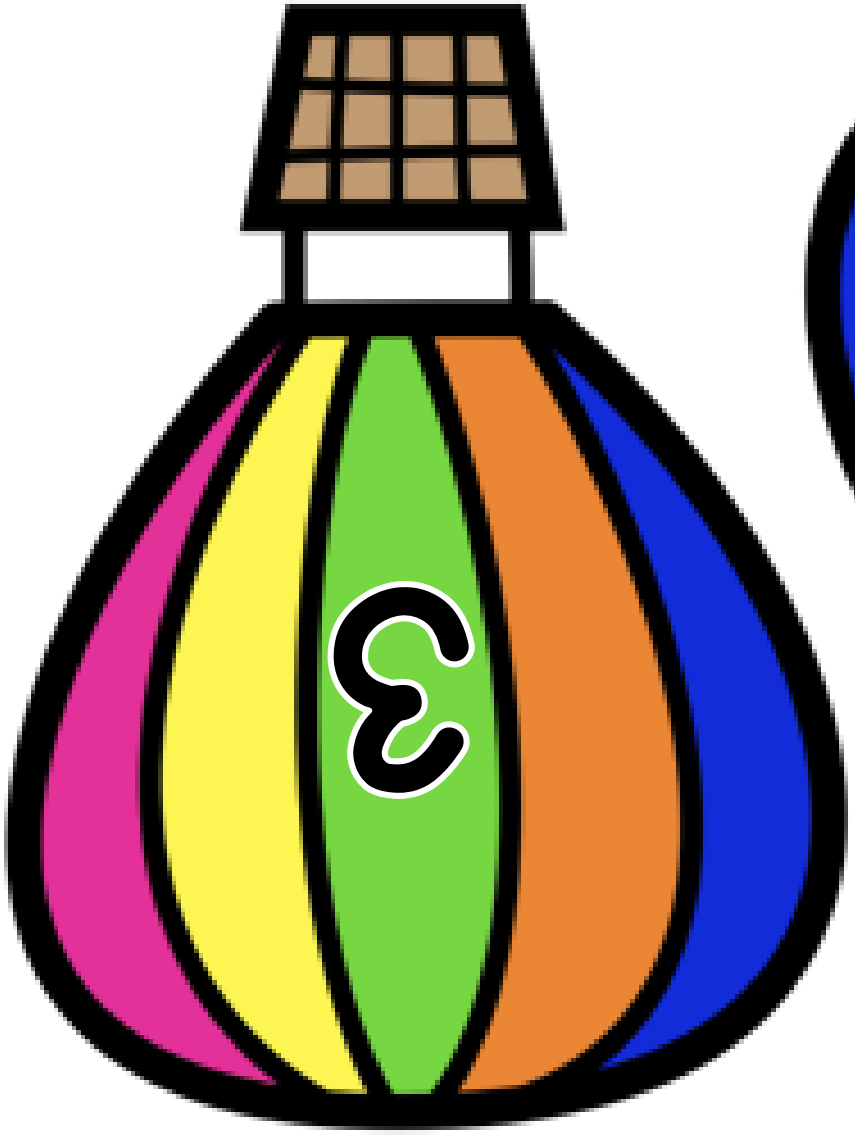
٤

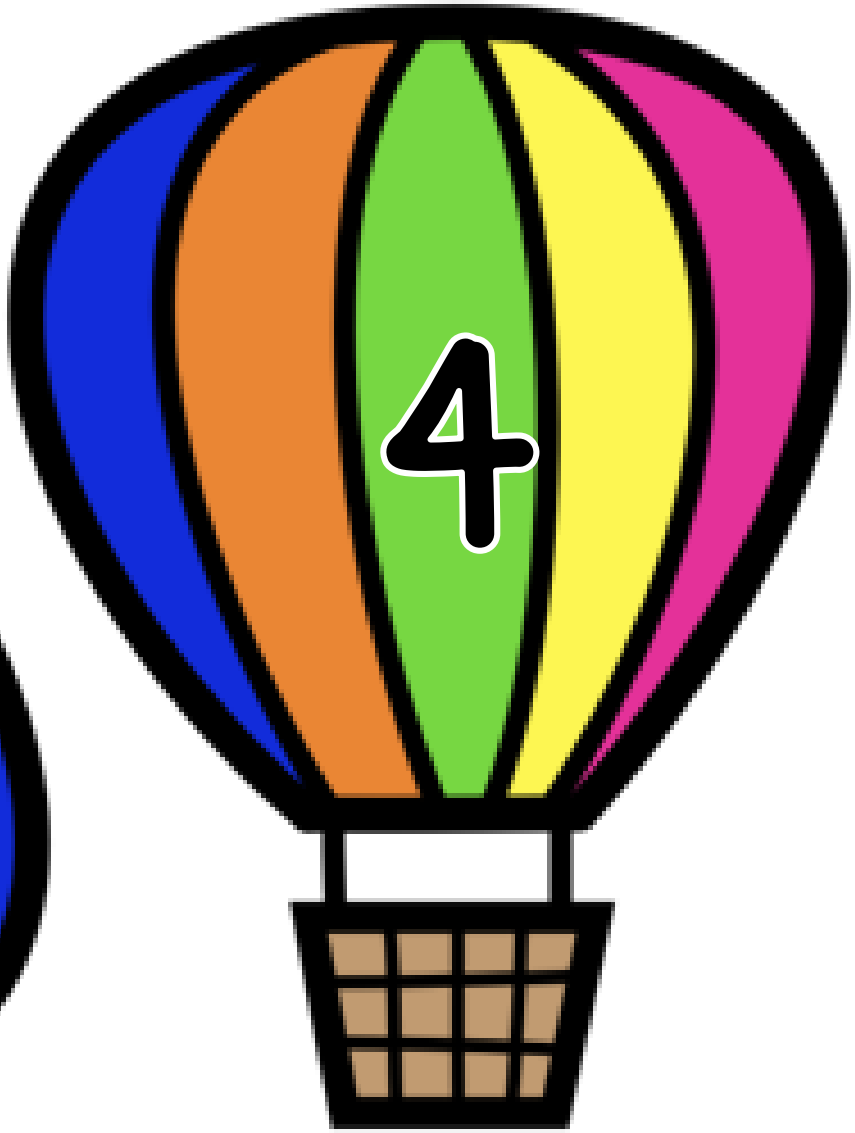
4

5

5

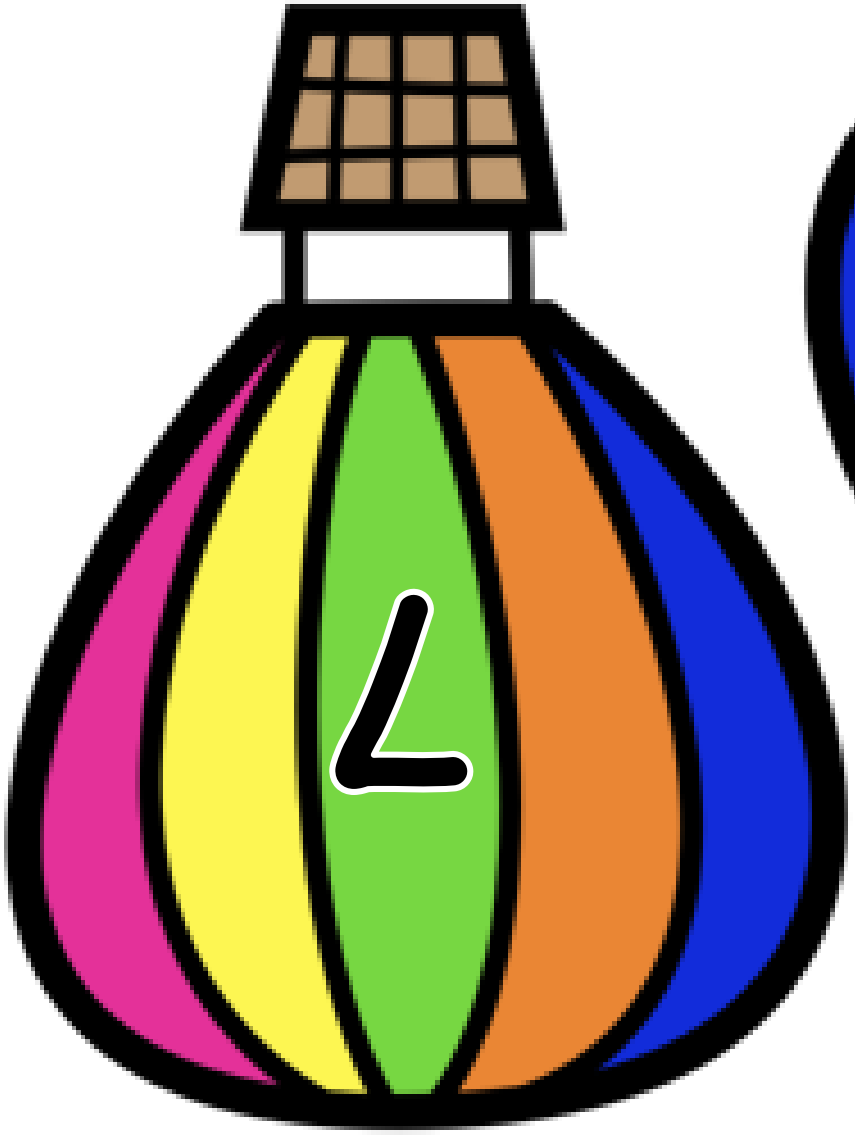
7

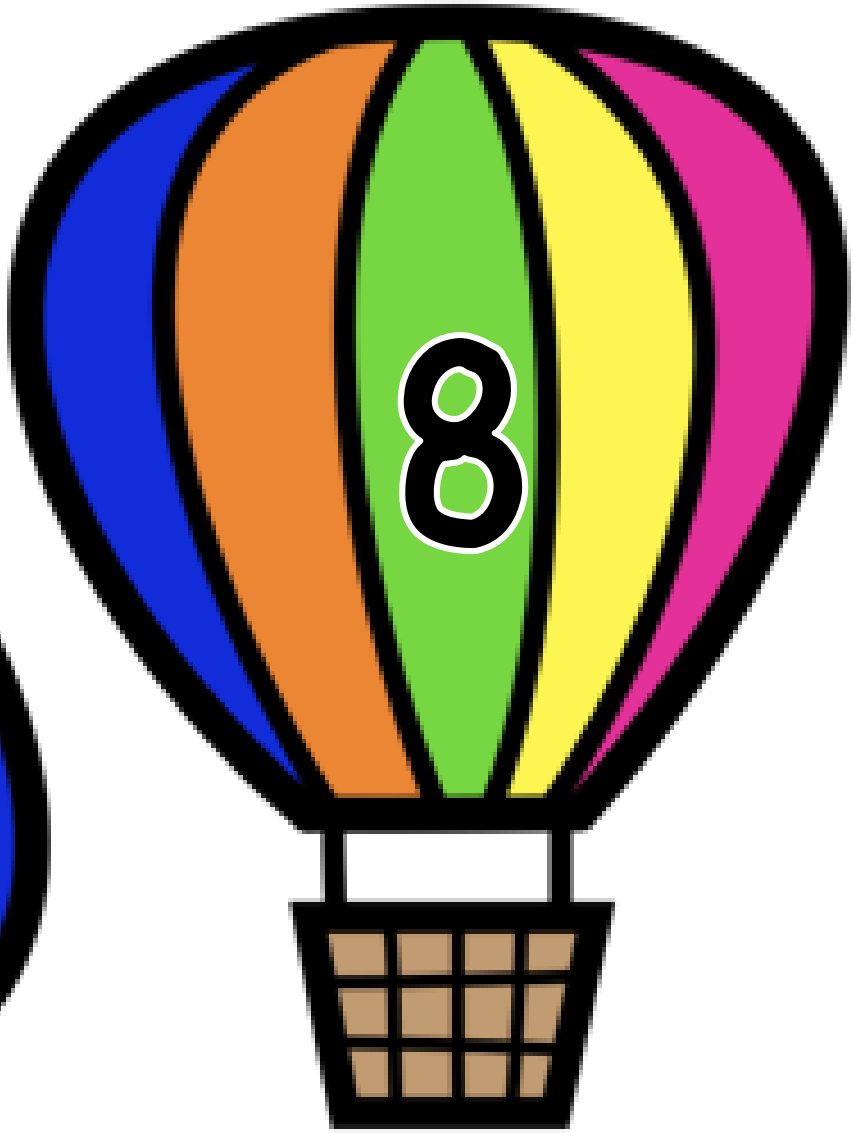
8

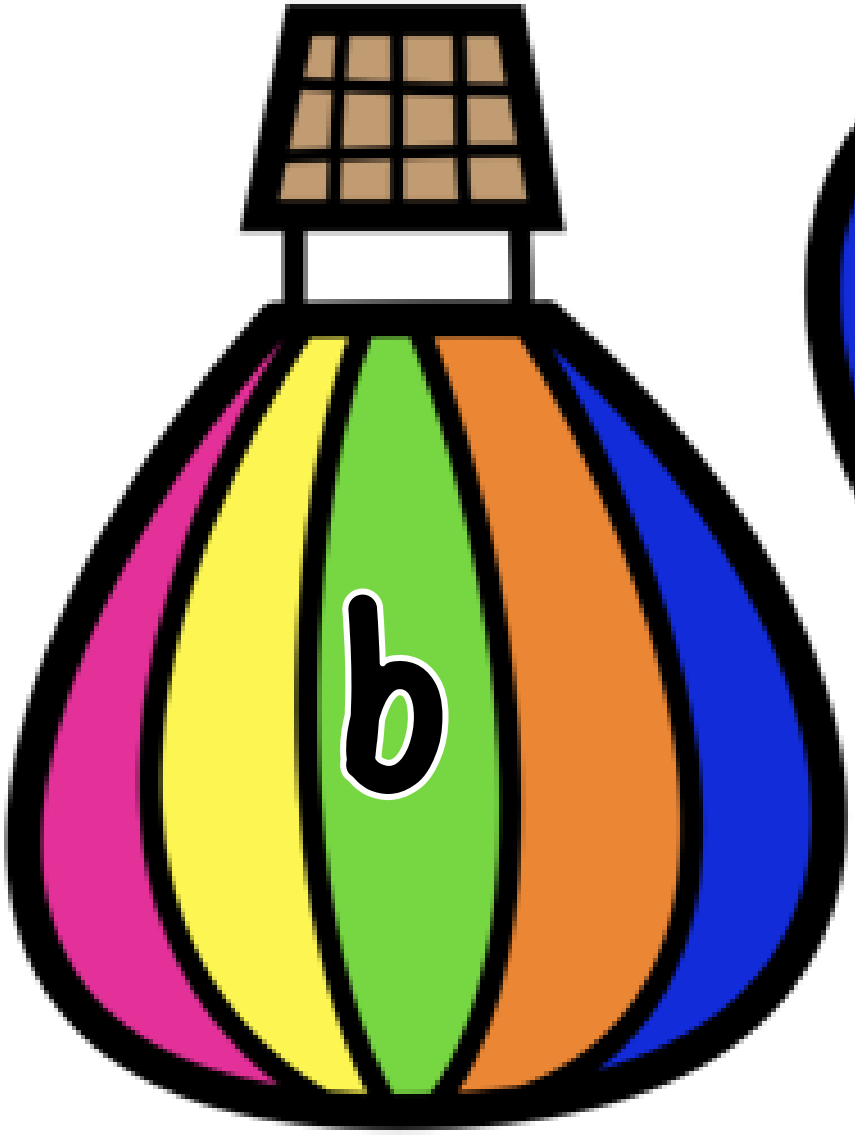
b

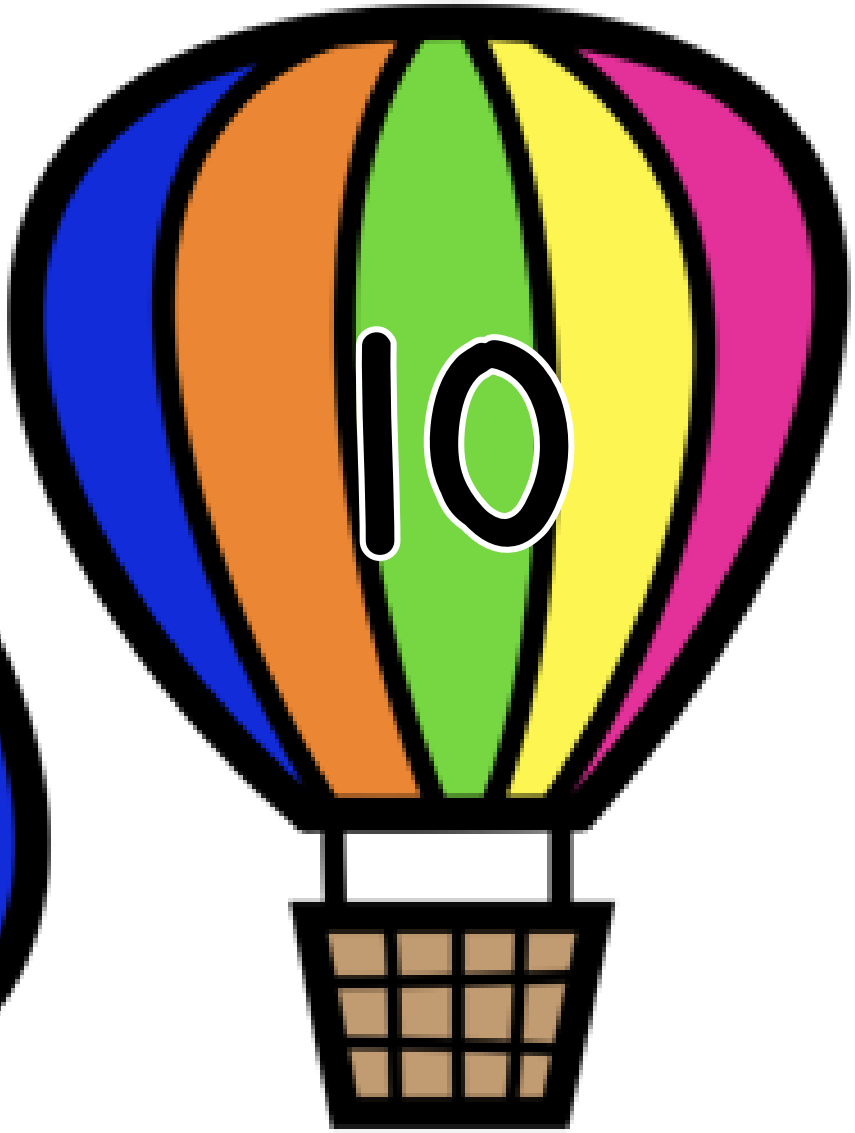
10

Resources used in this file from:

https://www.teacherspayteachers.com/Store/Krista-Wallden-Creative-Clips

https://www.teacherspayteachers.com/Store/Jax-And-Jake

https://www.teacherspayteachers.com/Store/Hello-Literacy