How many roses?

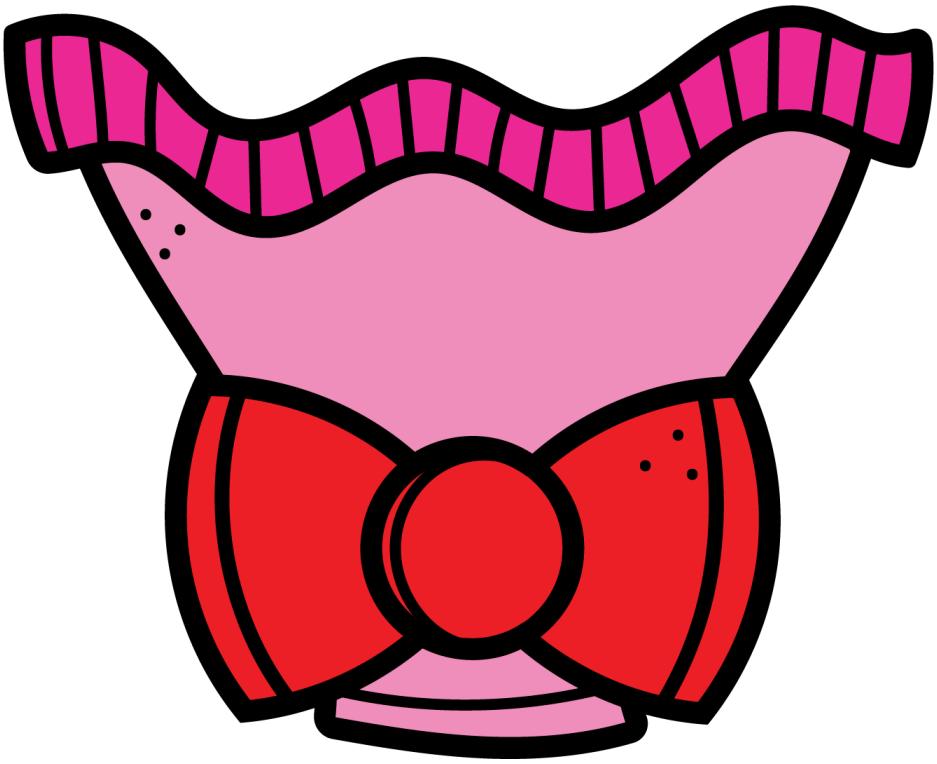

zero

Seomra Ranga © Seomra Ranga 2020 www.seomraranga.com

How many roses?

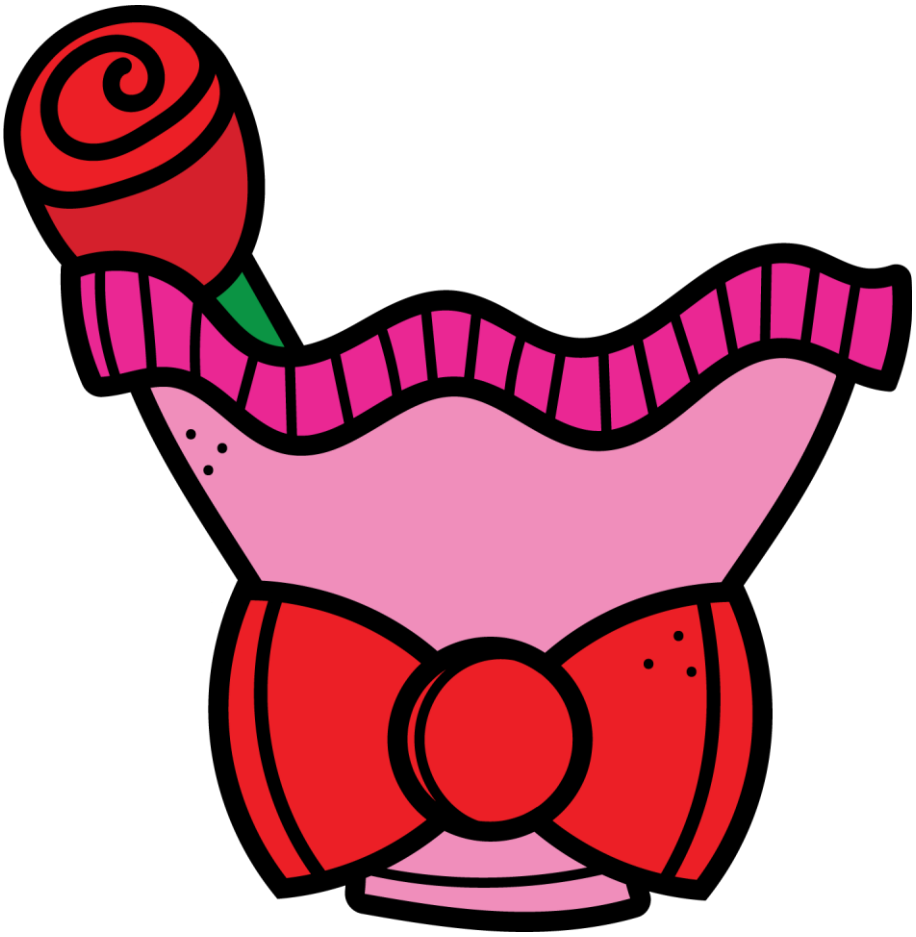

one

Seomra Ranga © Seomra Ranga 2020 www.seomraranga.com

How many roses?

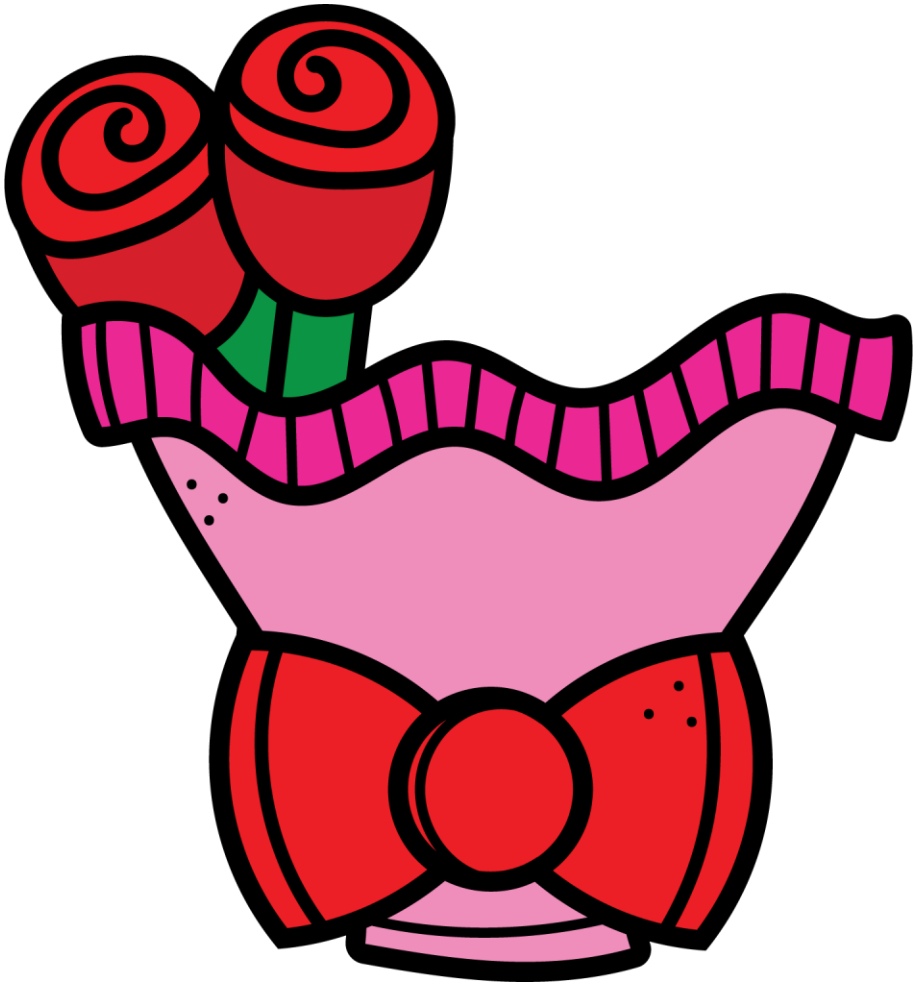

two

Seomra Ranga © Seomra Ranga 2020 www.seomraranga.com

How many roses?

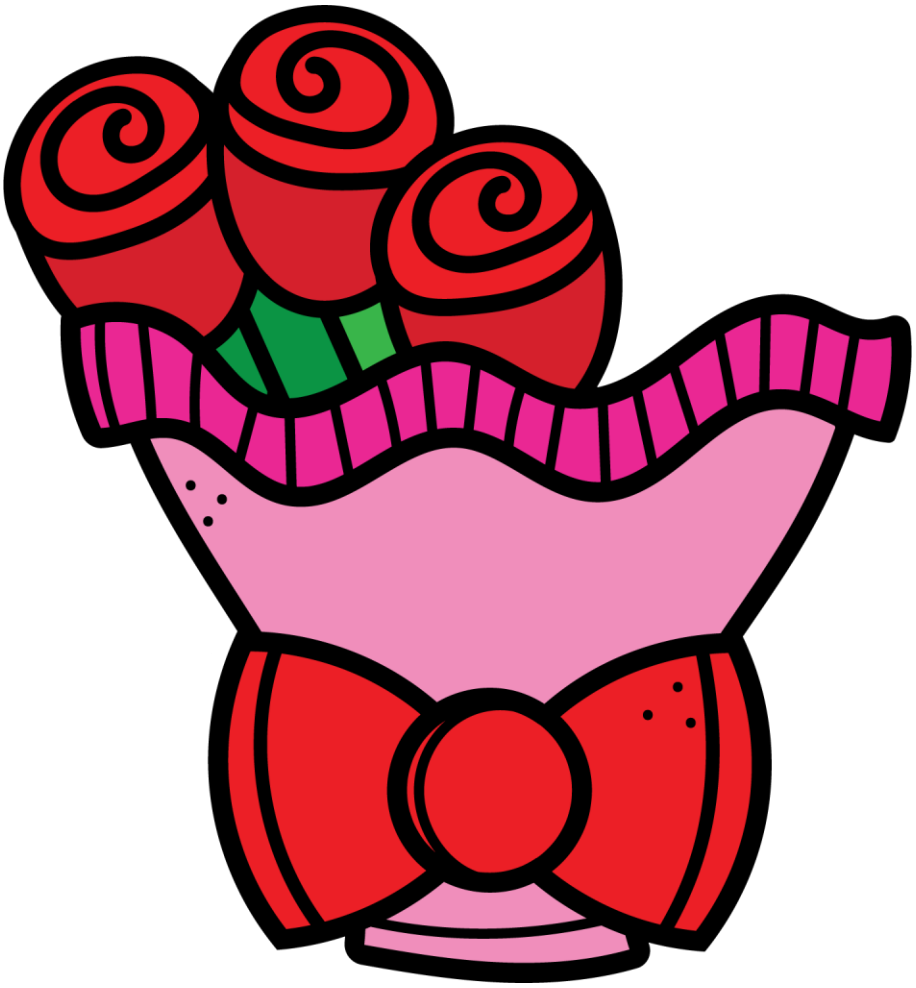

three

Seomra Ranga © Seomra Ranga 2020 www.seomraranga.com

How many roses?

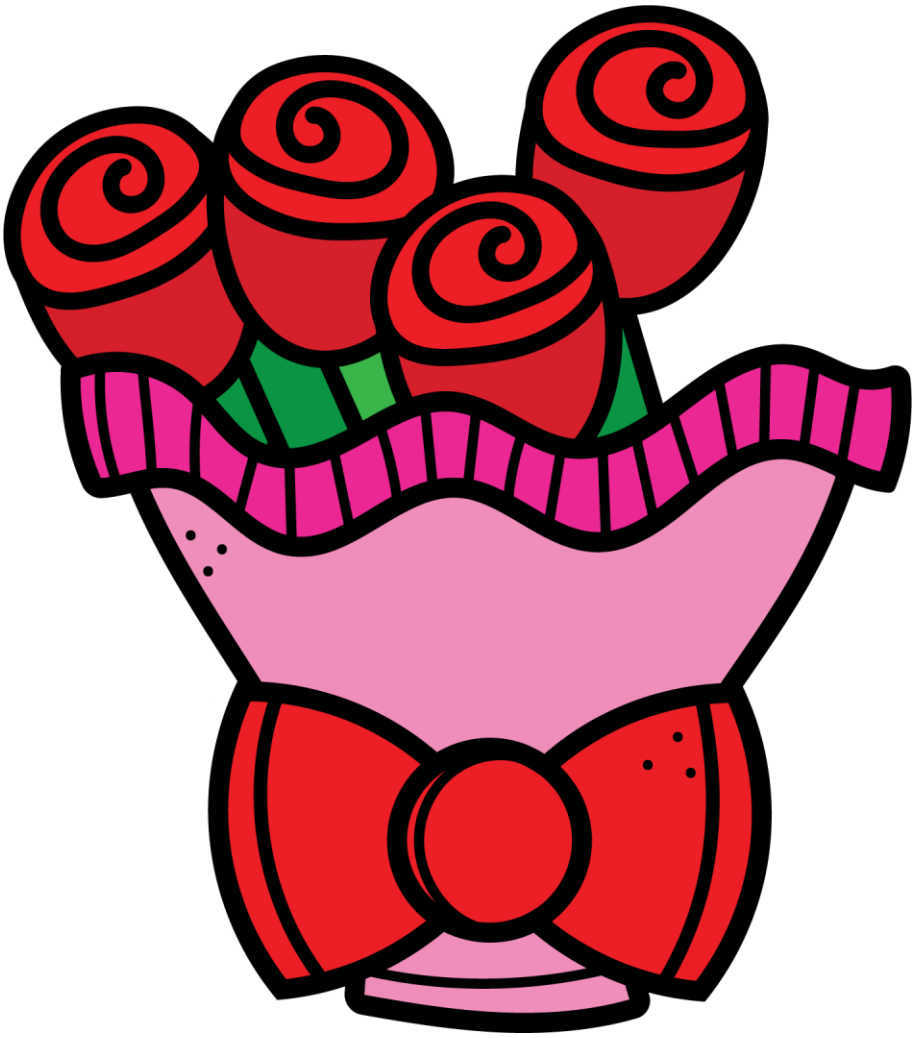

four

Seomra Ranga © Seomra Ranga 2020 www.seomraranga.com

How many roses?

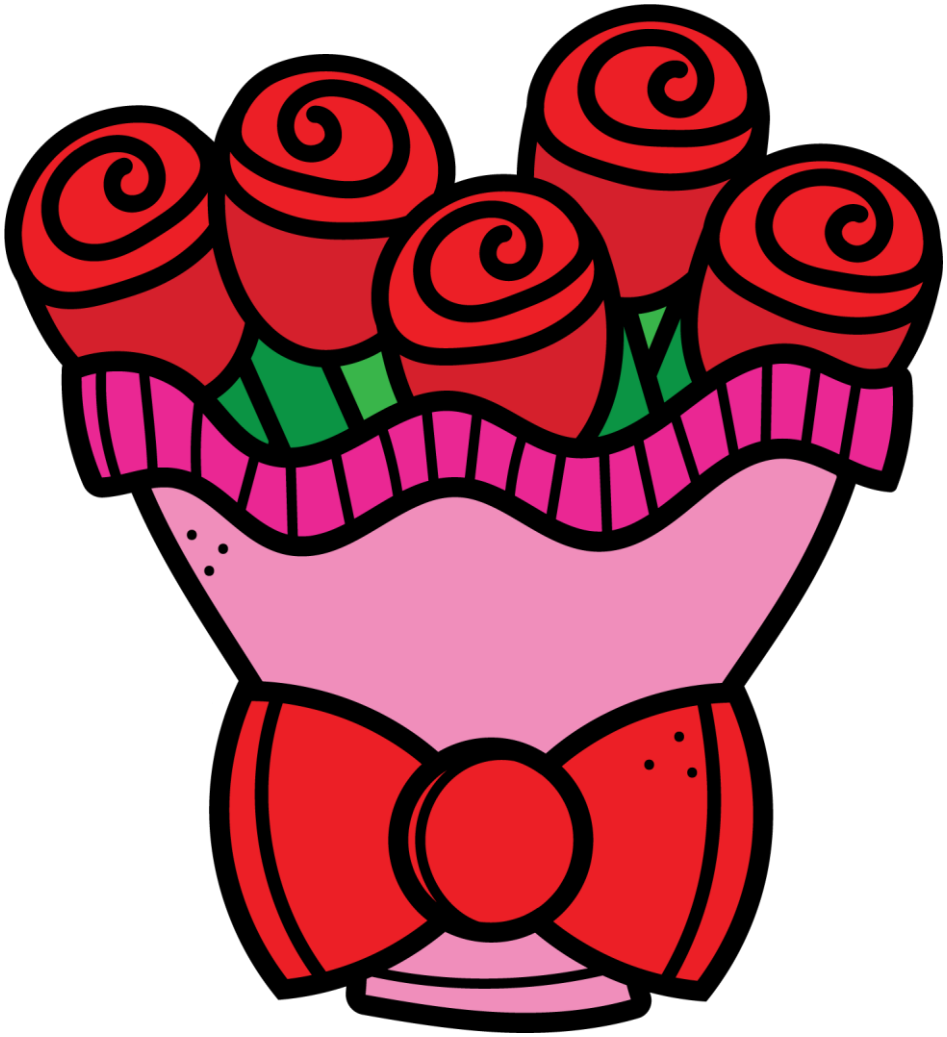

five

Seomra Ranga © Seomra Ranga 2020 www.seomraranga.com

How many roses?

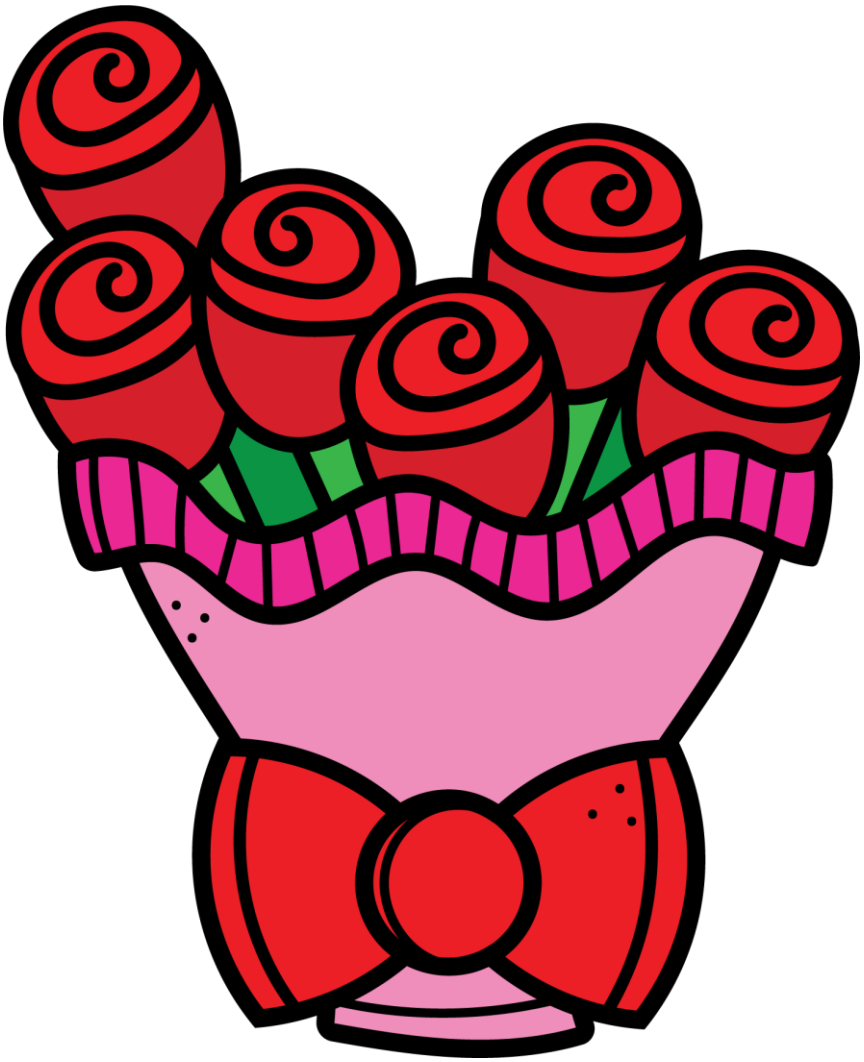

Six

Seomra Ranga © Seomra Ranga 2020 www.seomraranga.com

How many roses?

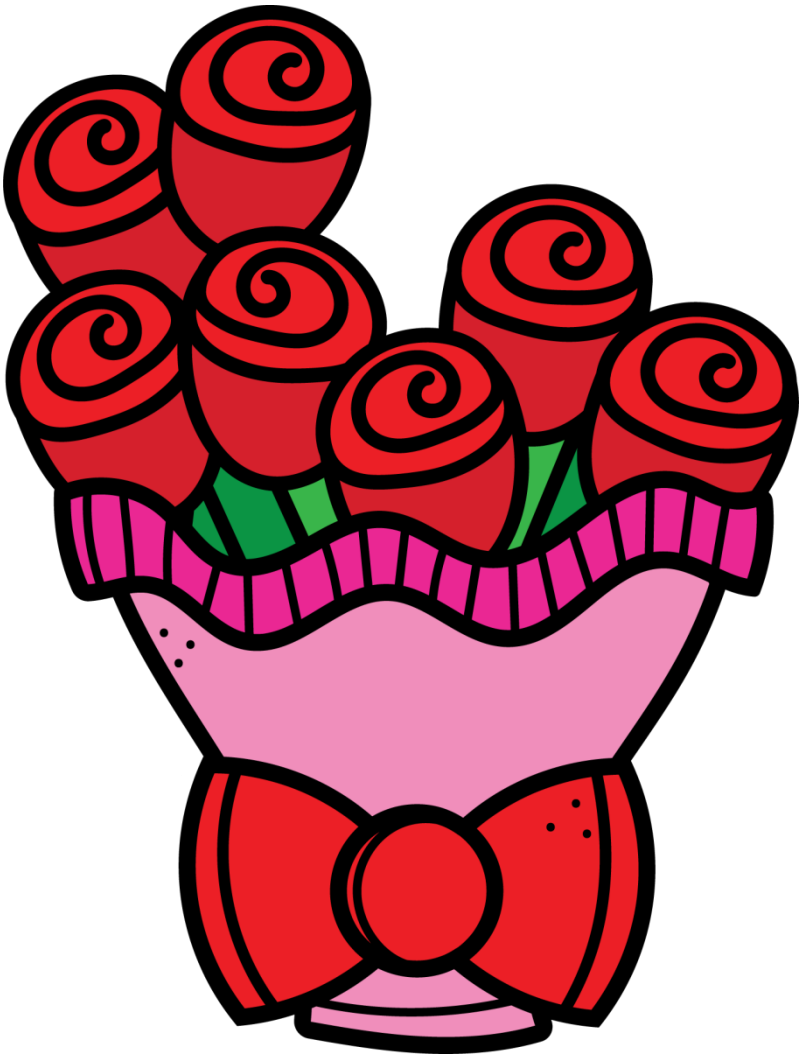

Seven

Seomra Ranga © Seomra Ranga 2020 www.seomraranga.com

How many roses?

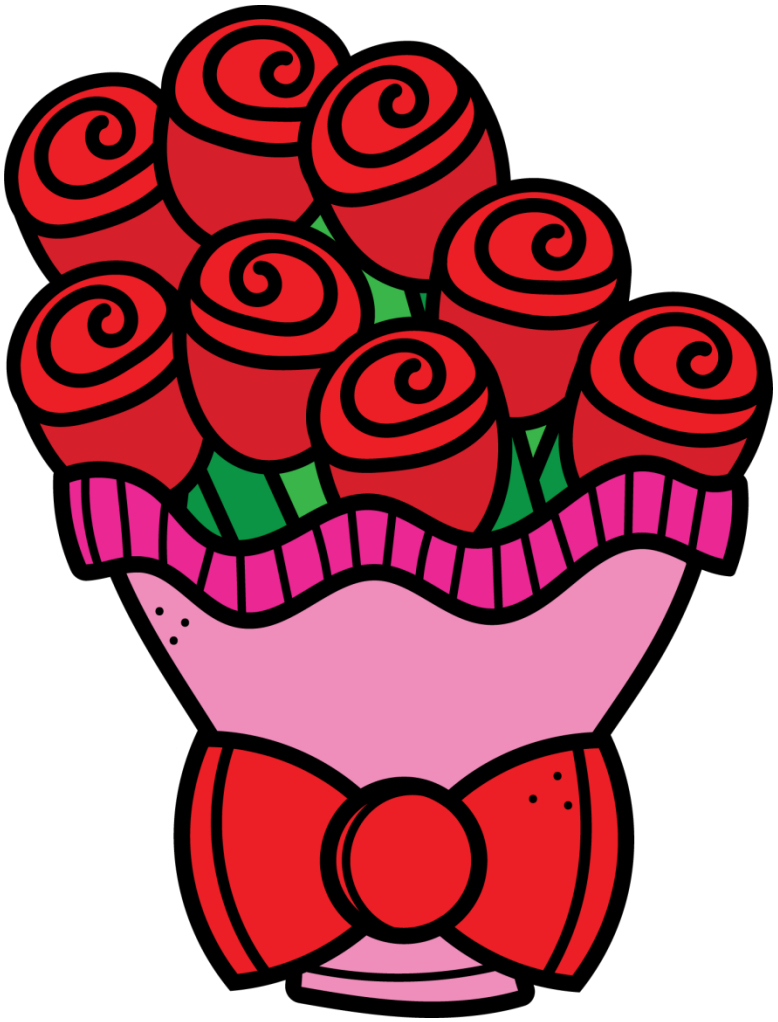

eight

Seomra Ranga © Seomra Ranga 2020 www.seomraranga.com

How many roses?

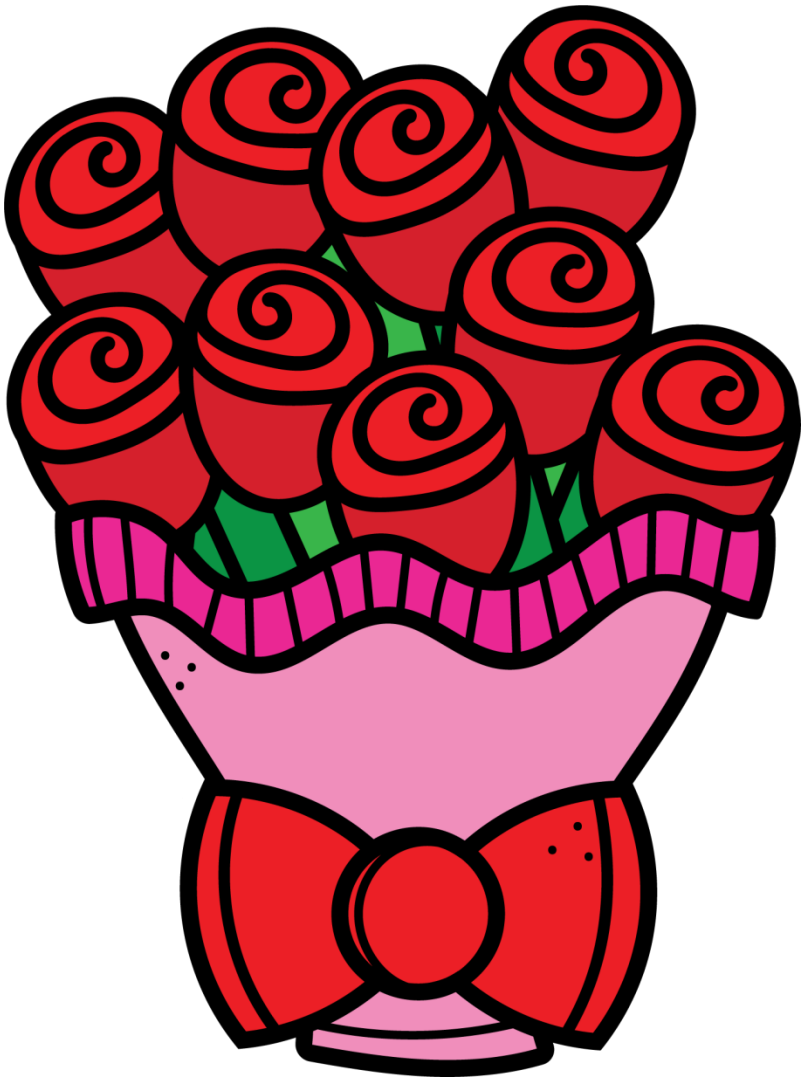

nine

Seomra Ranga © Seomra Ranga 2020 www.seomraranga.com

How many roses?

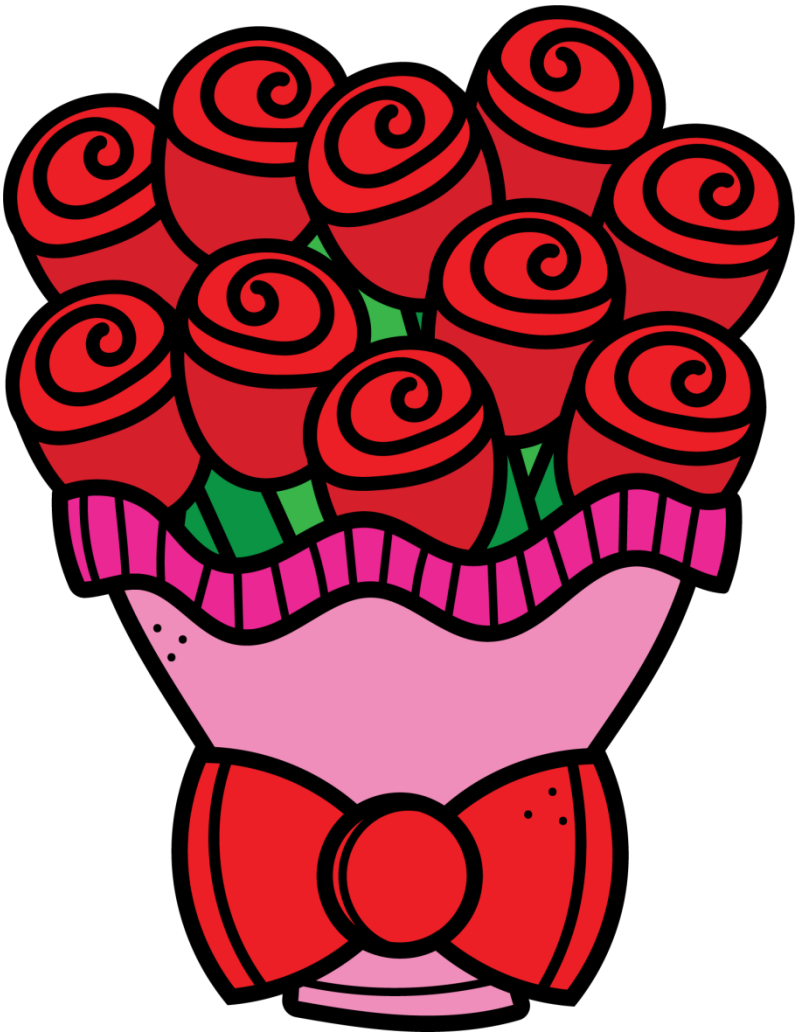

ten

Seomra Ranga © Seomra Ranga 2020 www.seomraranga.com

How many roses?

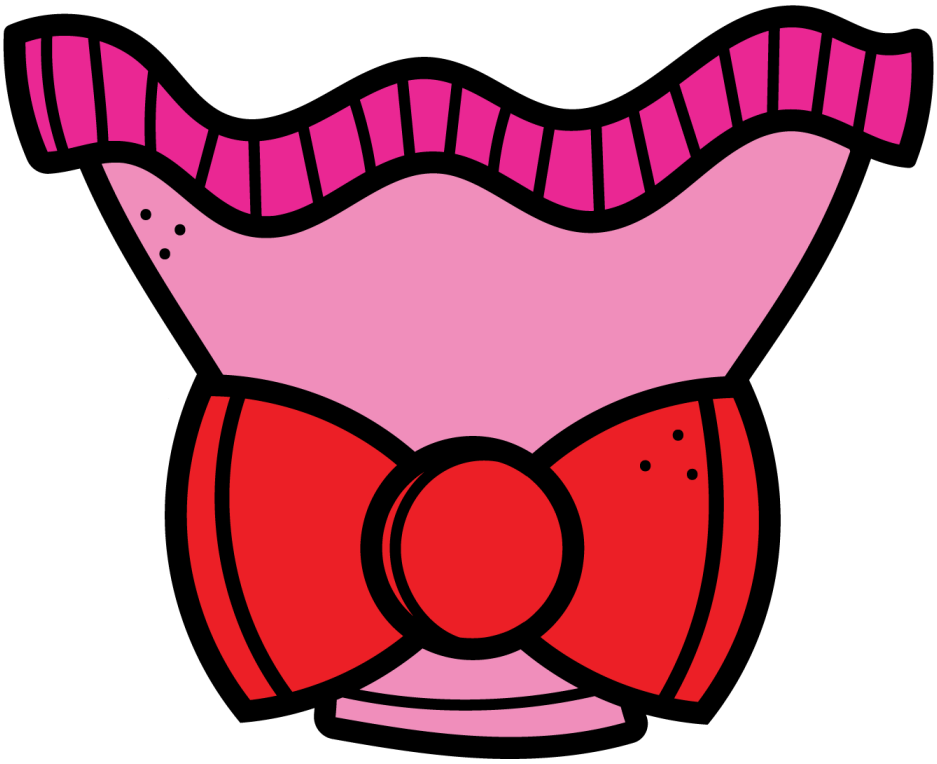

0

Seomra Ranga © Seomra Ranga 2020 www.seomraranga.com

How many roses?

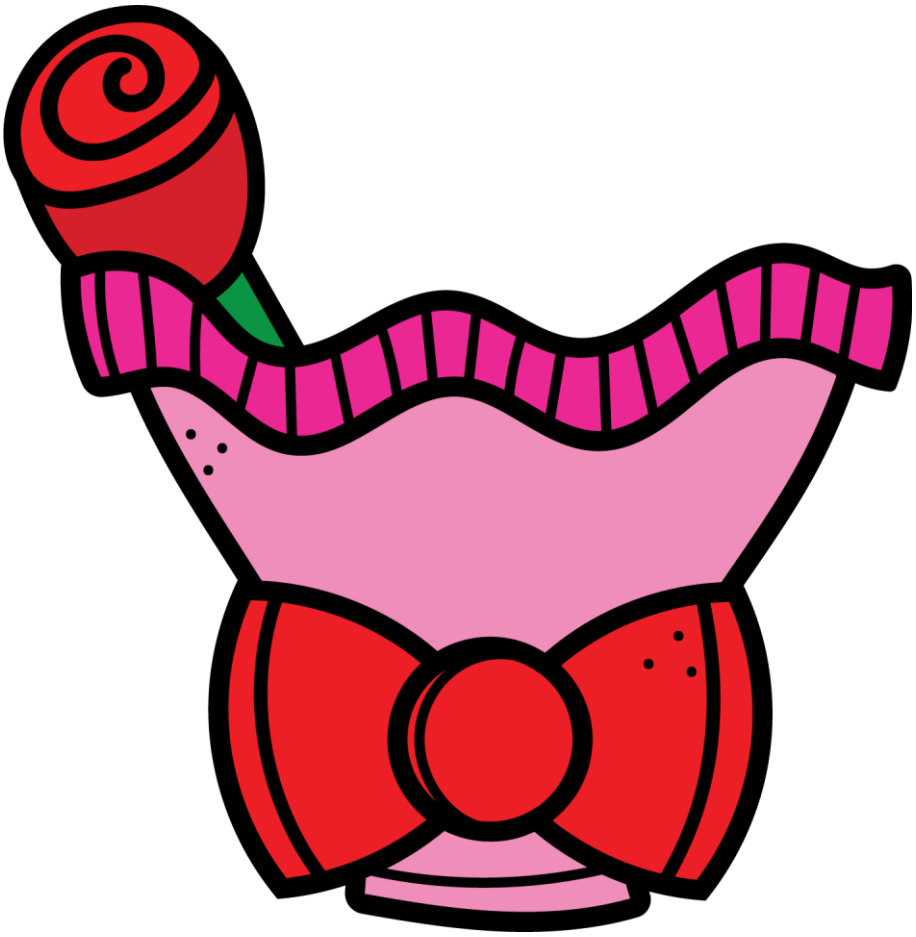

1

Seomra Ranga © Seomra Ranga 2020 www.seomraranga.com

How many roses?

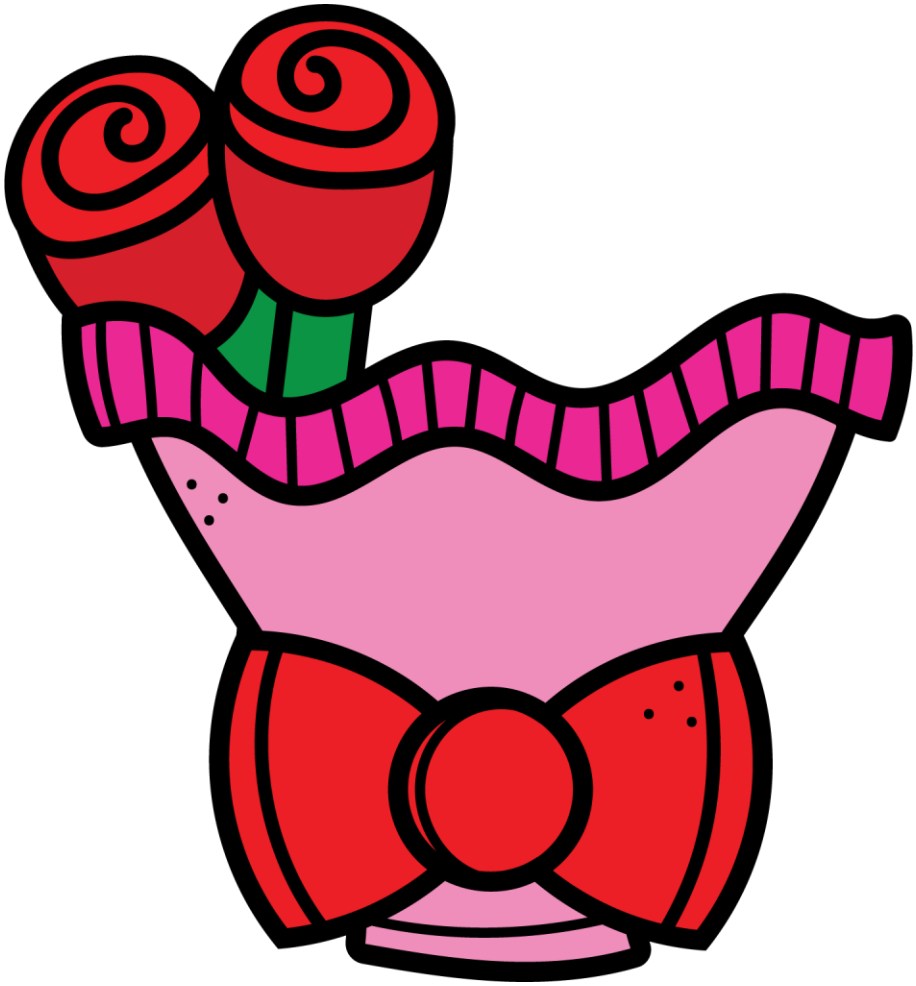

2

Seomra Ranga © Seomra Ranga 2020 www.seomraranga.com

How many roses?

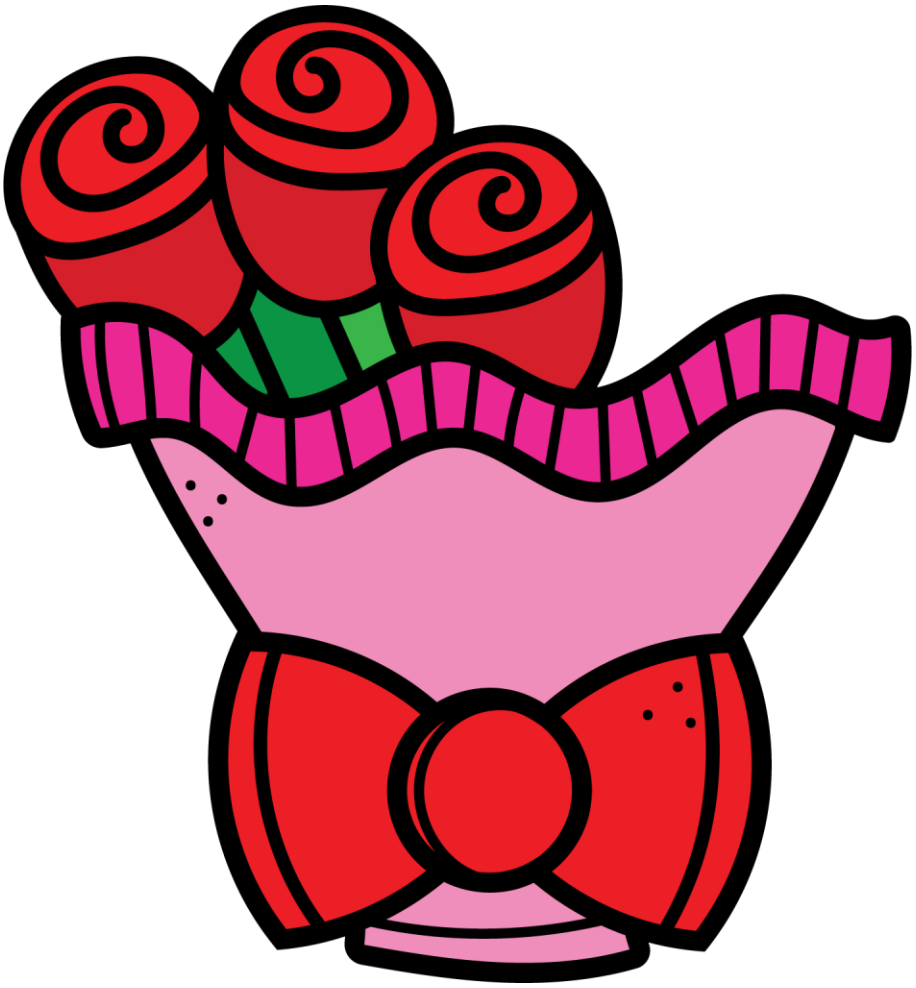

3

Seomra Ranga © Seomra Ranga 2020 www.seomraranga.com

How many roses?

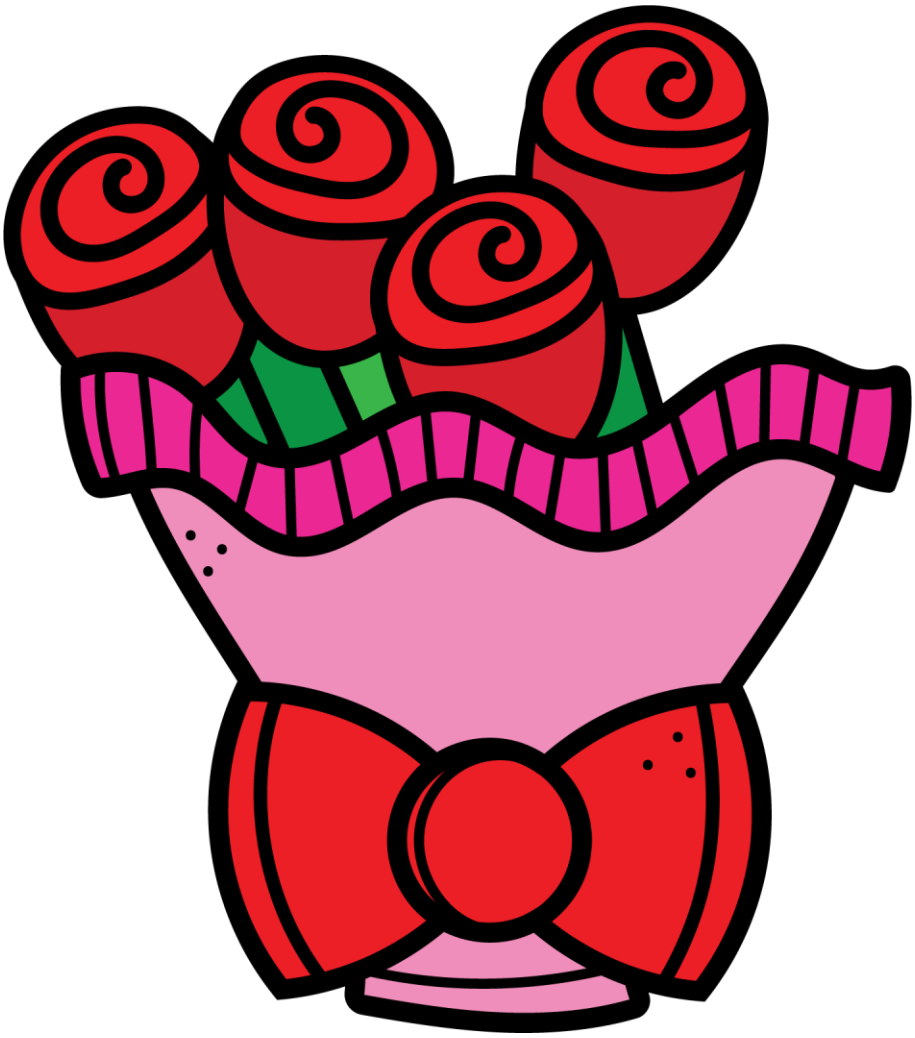

4

Seomra Ranga © Seomra Ranga 2020 www.seomraranga.com

How many roses?

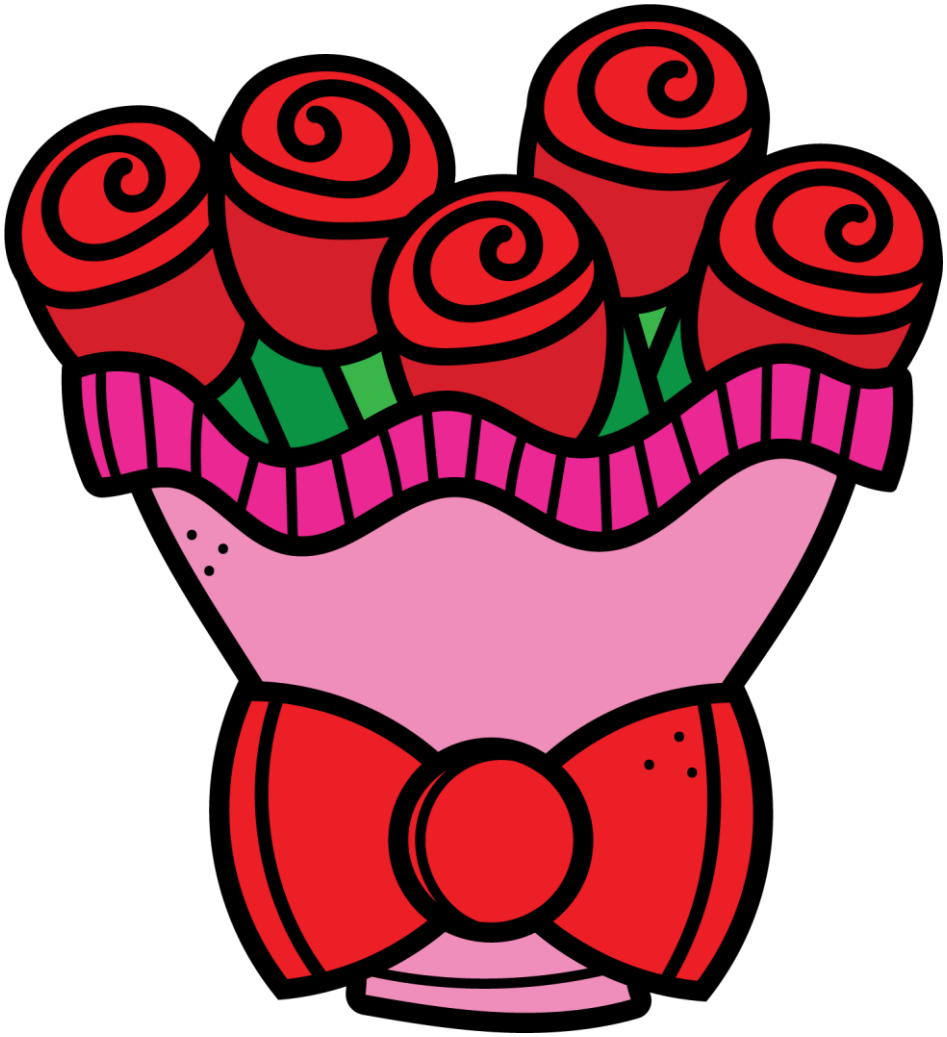

5

Seomra Ranga © Seomra Ranga 2020 www.seomraranga.com

How many roses?

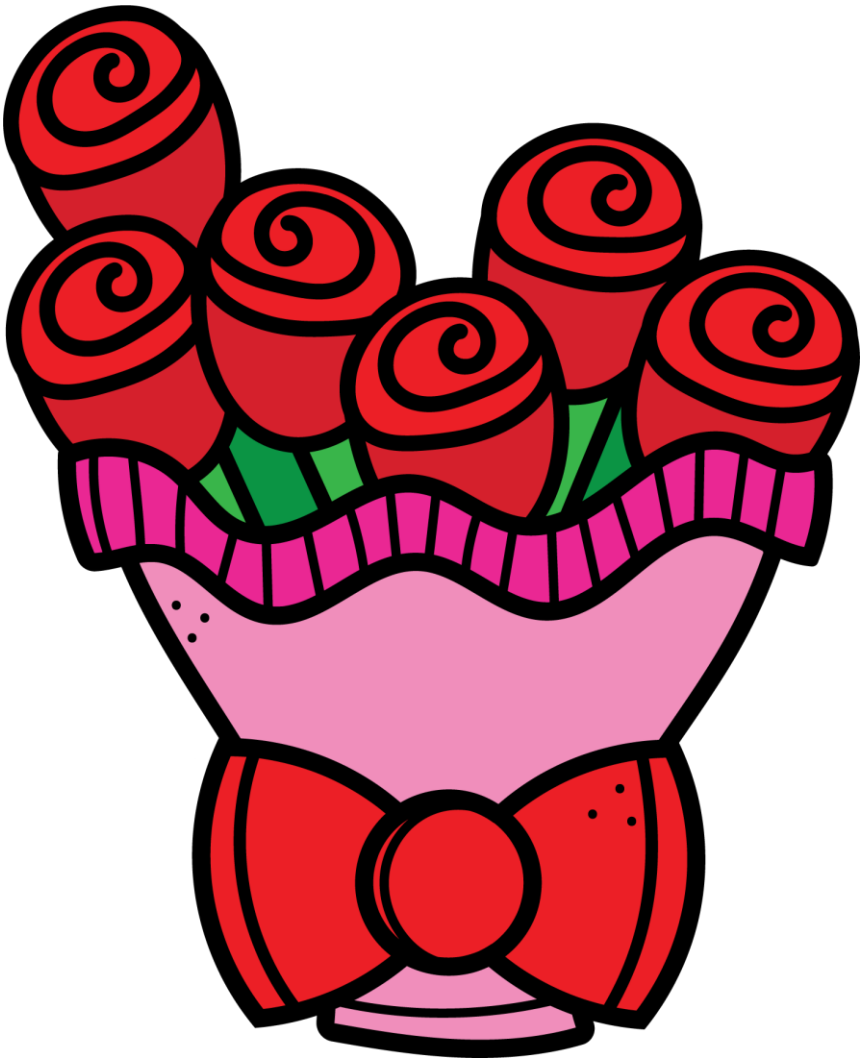

6

Seomra Ranga © Seomra Ranga 2020 www.seomraranga.com

How many roses?

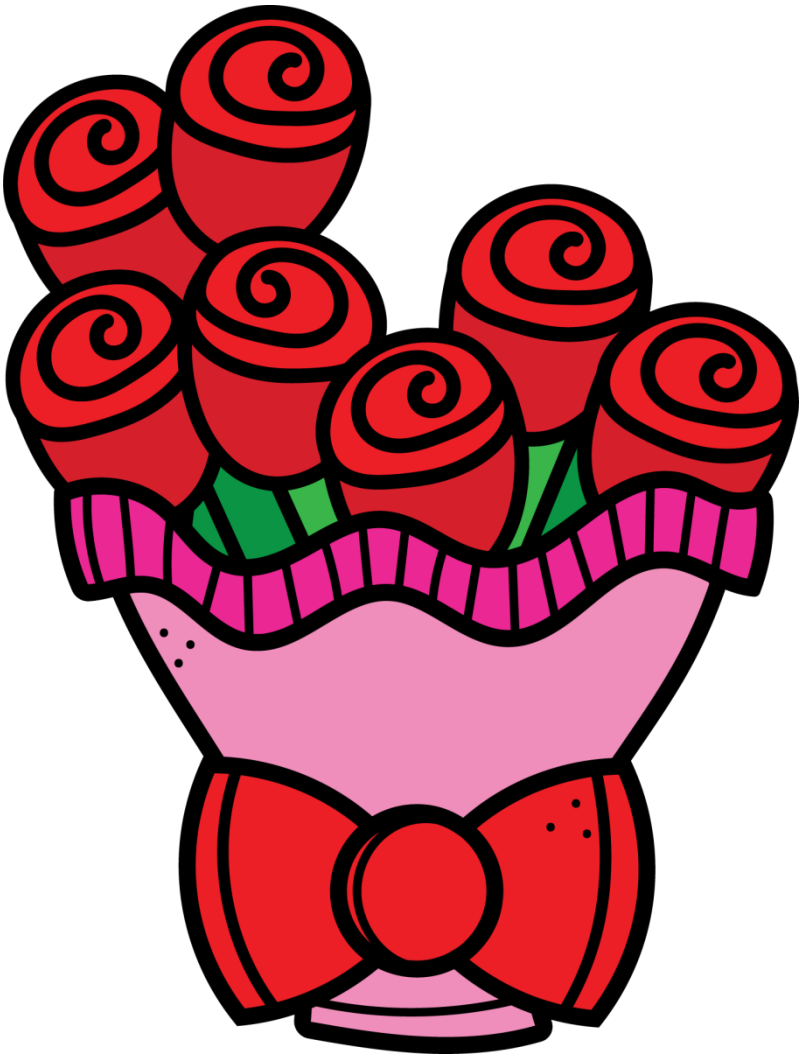

7

Seomra Ranga © Seomra Ranga 2020 www.seomraranga.com

How many roses?

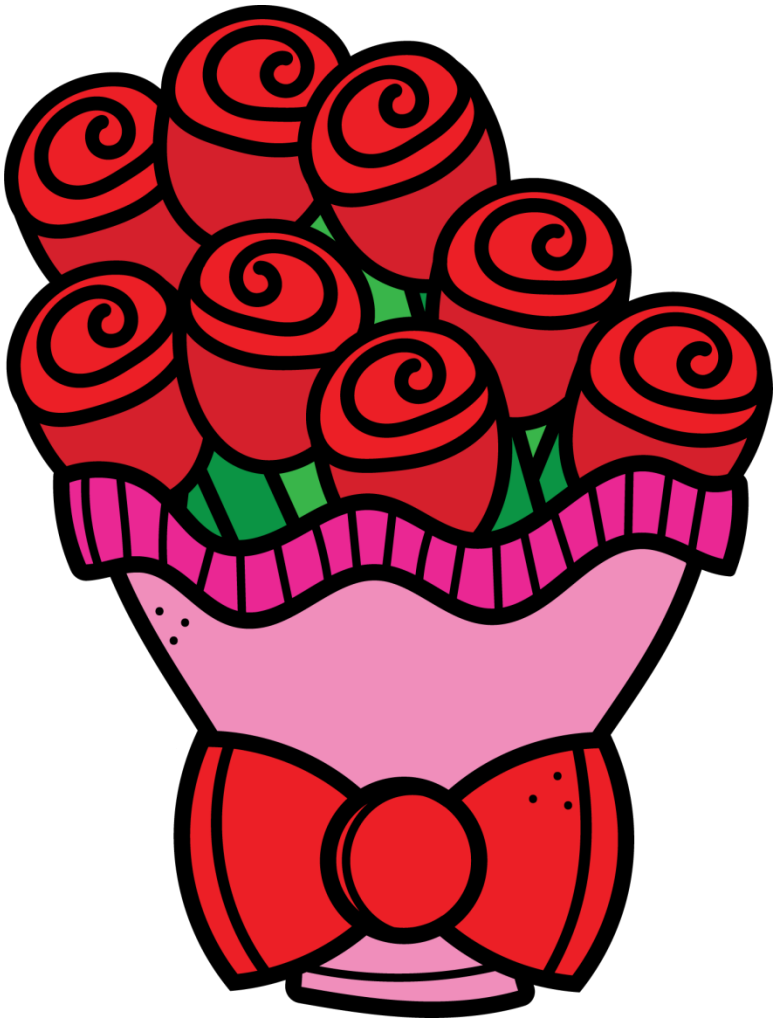

8

Seomra Ranga © Seomra Ranga 2020 www.seomraranga.com

How many roses?

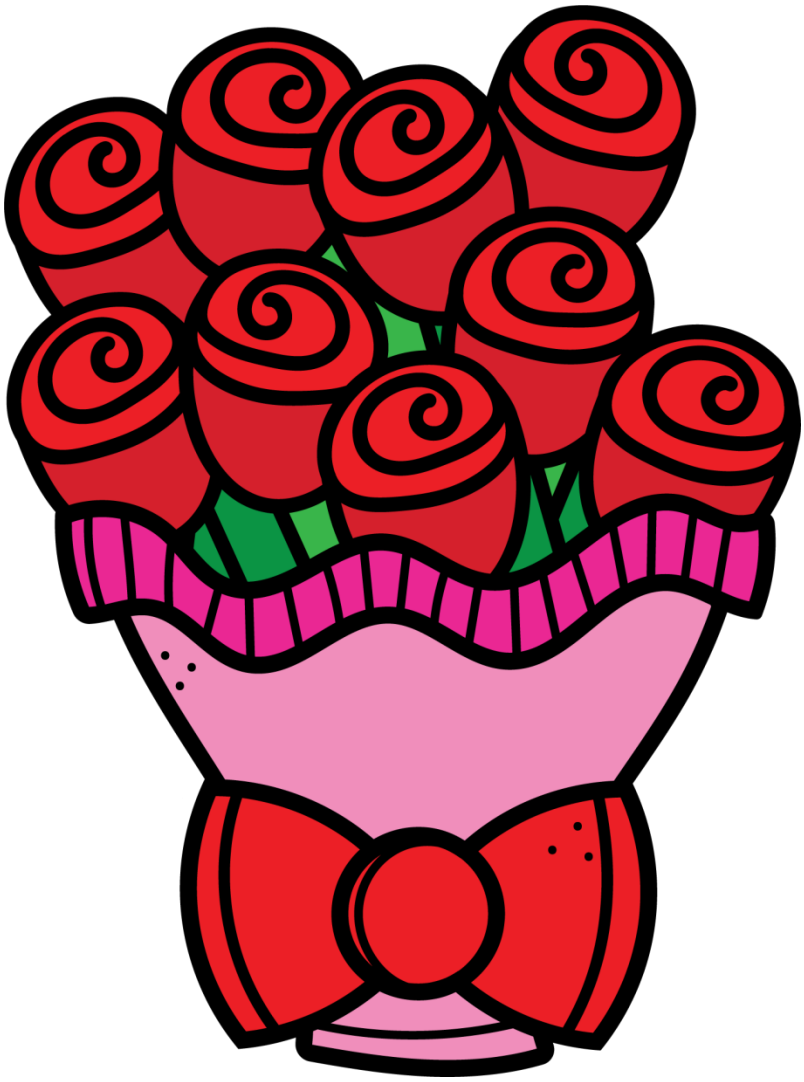

9

Seomra Ranga © Seomra Ranga 2020 www.seomraranga.com

How many roses?

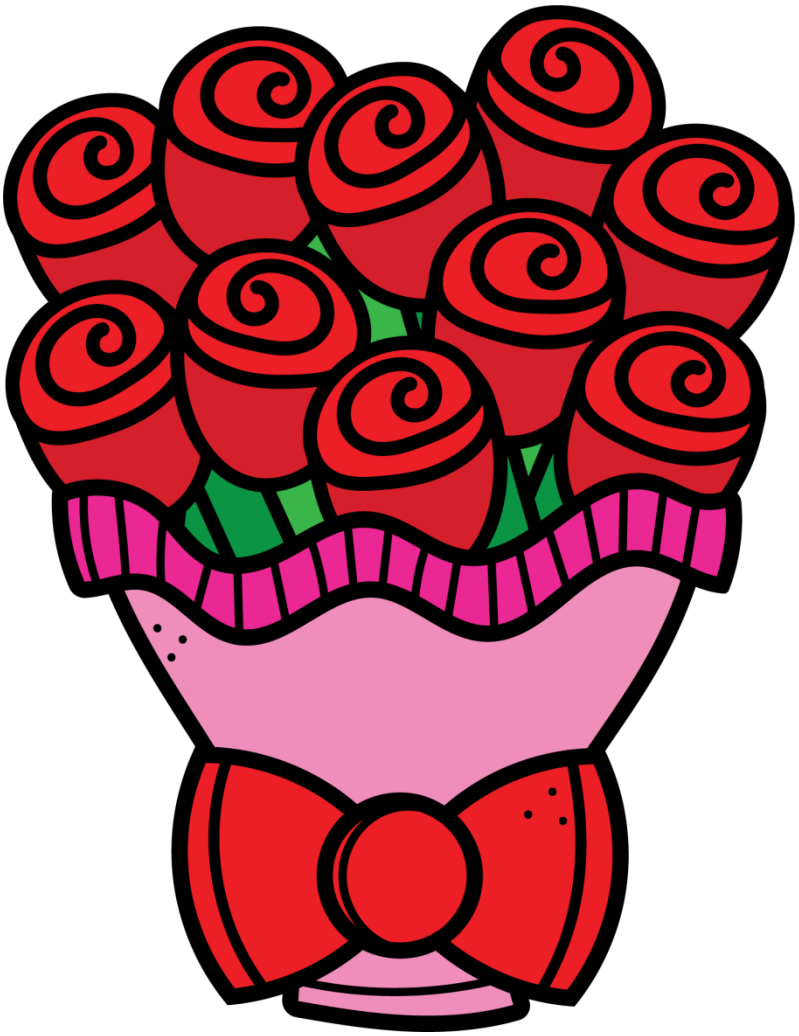

10

Seomra Ranga © Seomra Ranga 2020 www.seomraranga.com

How many roses?

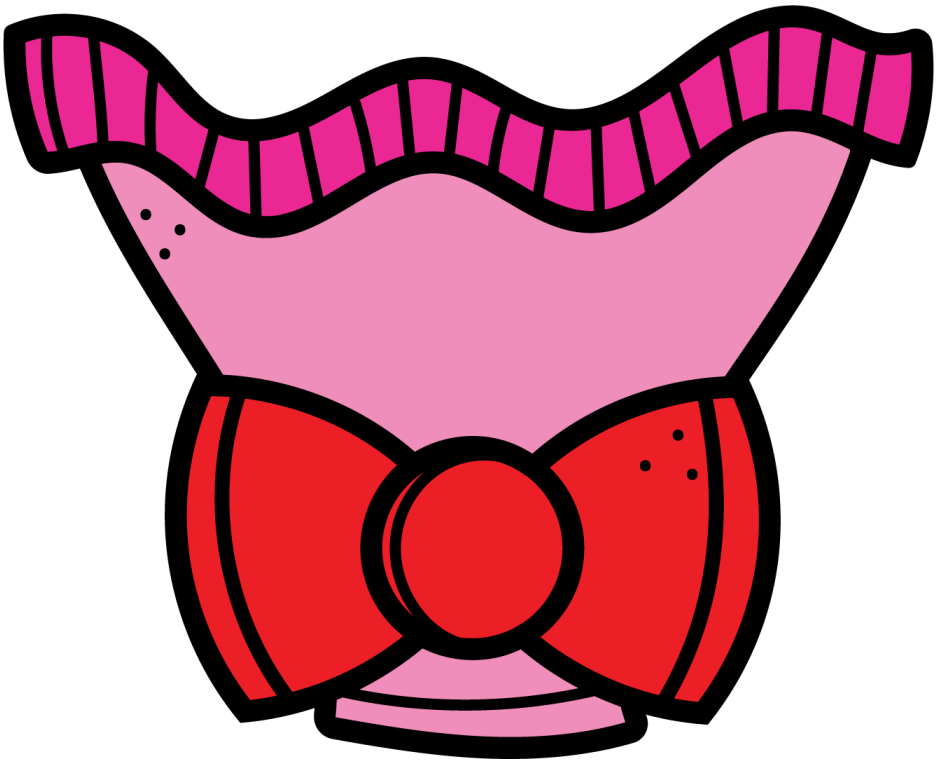

0 (zero)

Seomra Ranga © Seomra Ranga 2020 www.seomraranga.com

How many roses?

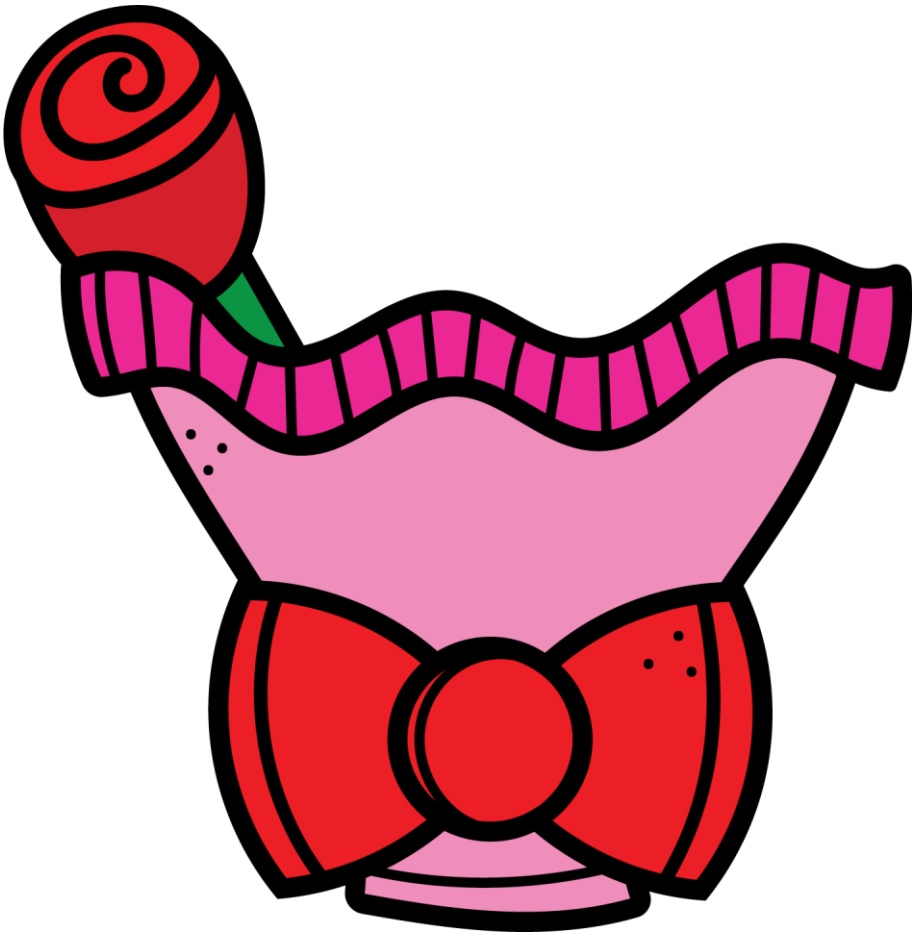

1 (one)

Seomra Ranga © Seomra Ranga 2020 www.seomraranga.com

How many roses?

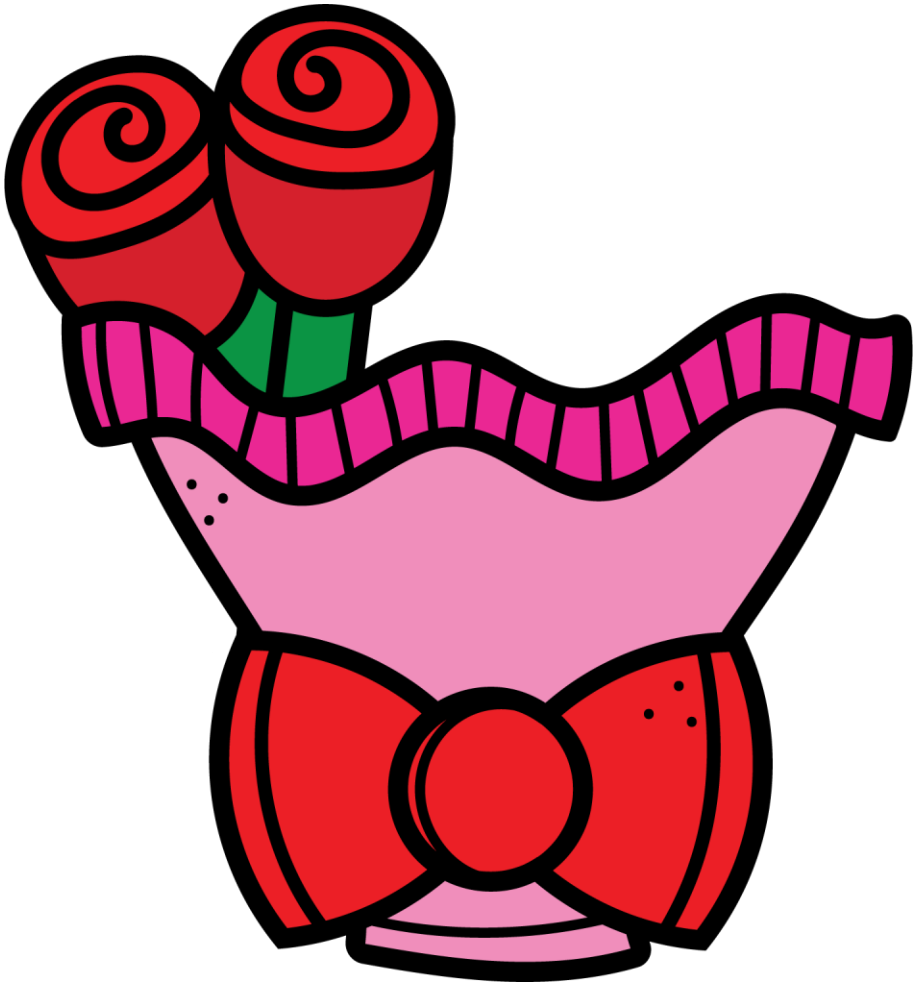

2 (two)

Seomra Ranga © Seomra Ranga 2020 www.seomraranga.com

How many roses?

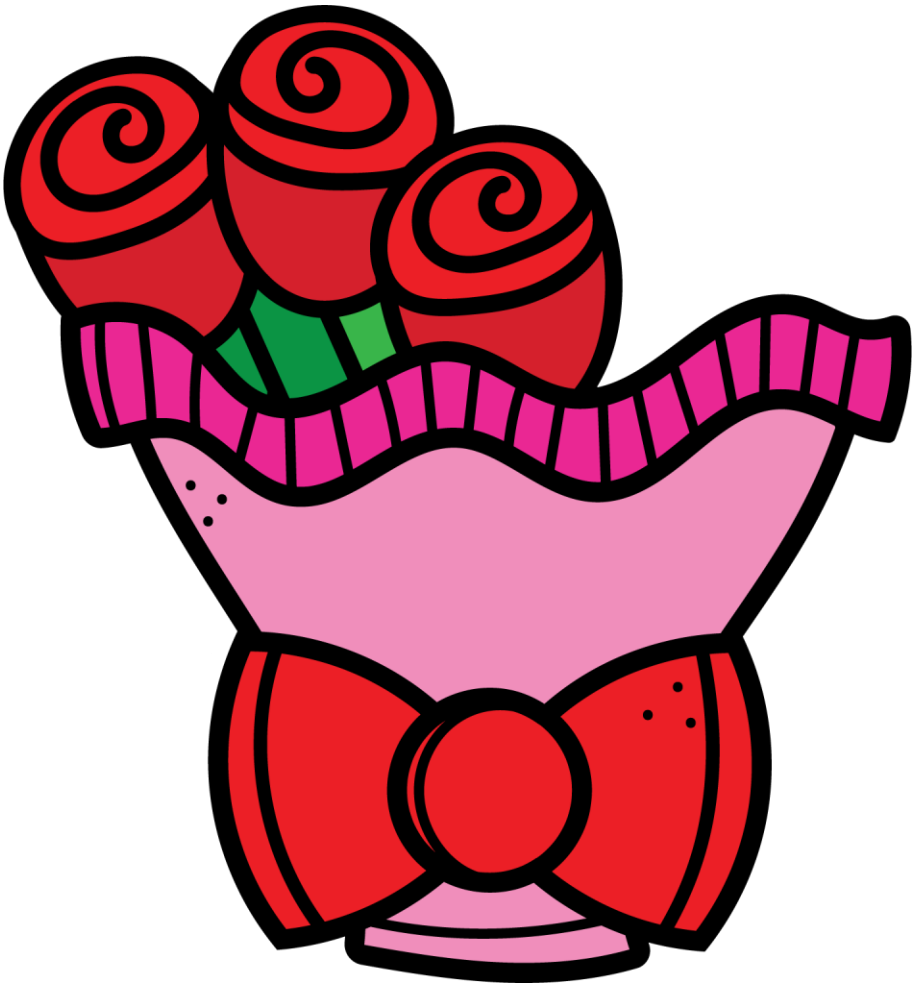

3 (three)

Seomra Ranga © Seomra Ranga 2020 www.seomraranga.com

How many roses?

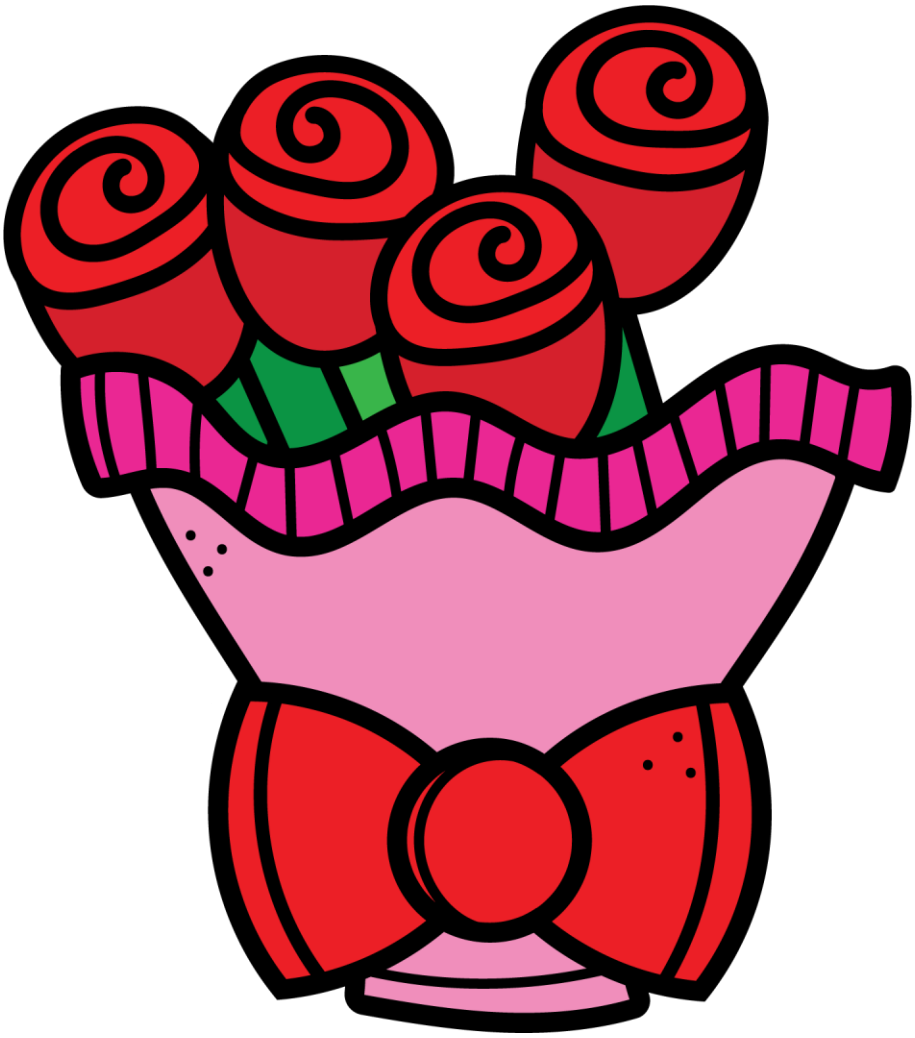

4 (four)

Seomra Ranga © Seomra Ranga 2020 www.seomraranga.com

How many roses?

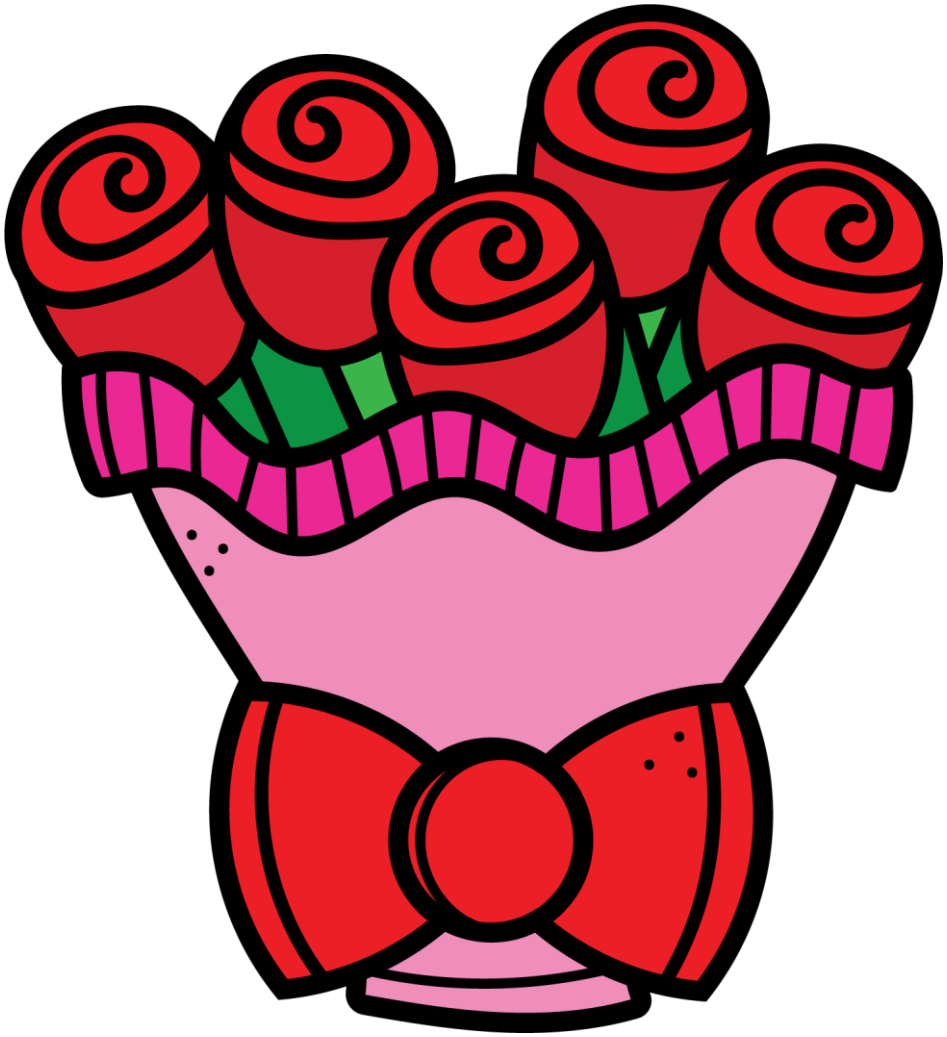

5 (five)

Seomra Ranga © Seomra Ranga 2020 www.seomraranga.com

How many roses?

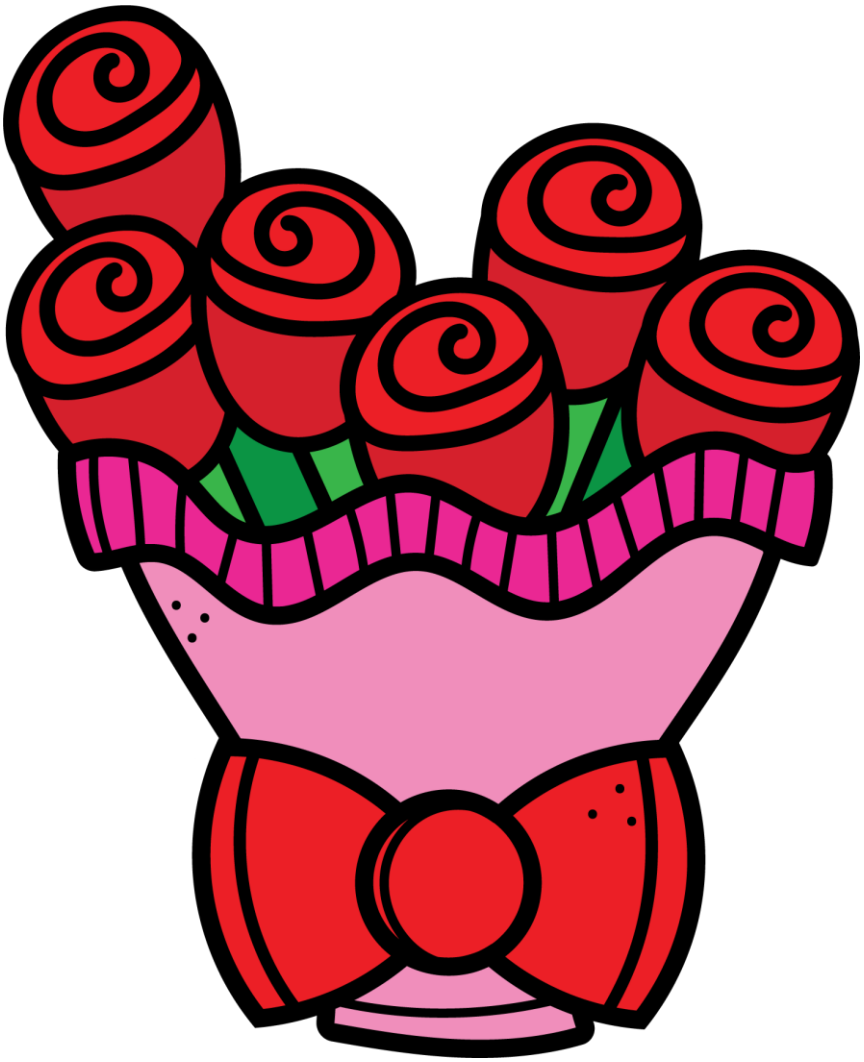

6 (Six)

Seomra Ranga © Seomra Ranga 2020 www.seomraranga.com

How many roses?

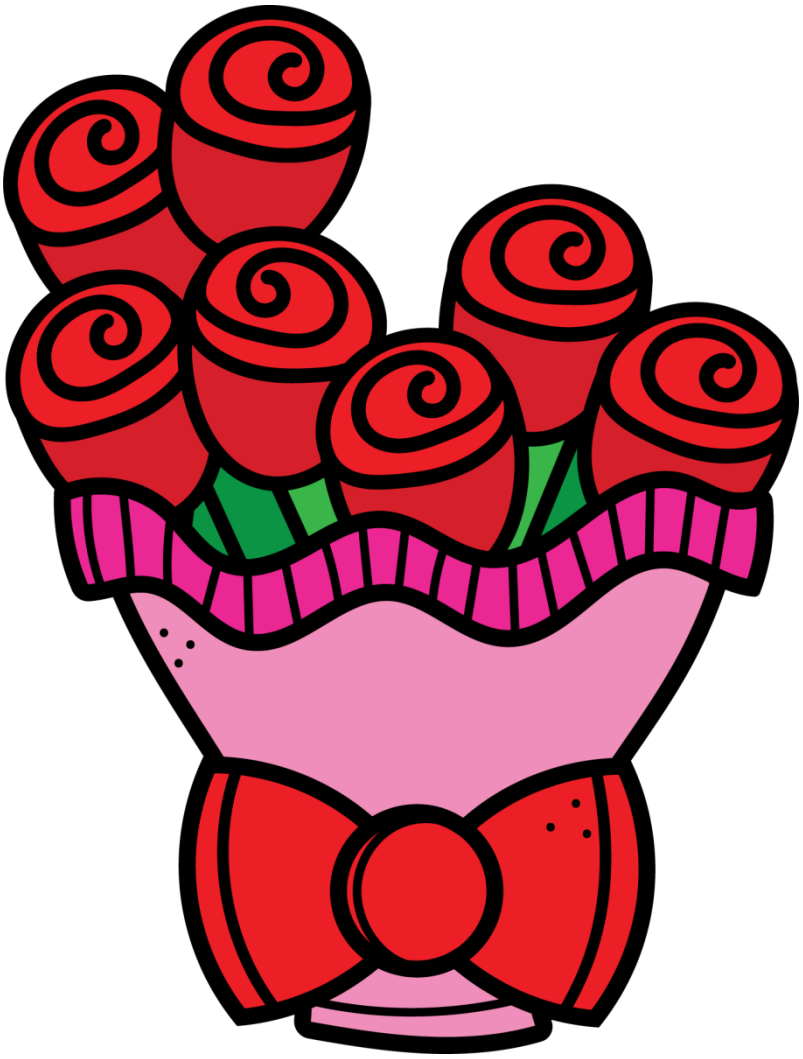

7 (Seven)

Seomra Ranga © Seomra Ranga 2020 www.seomraranga.com

How many roses?

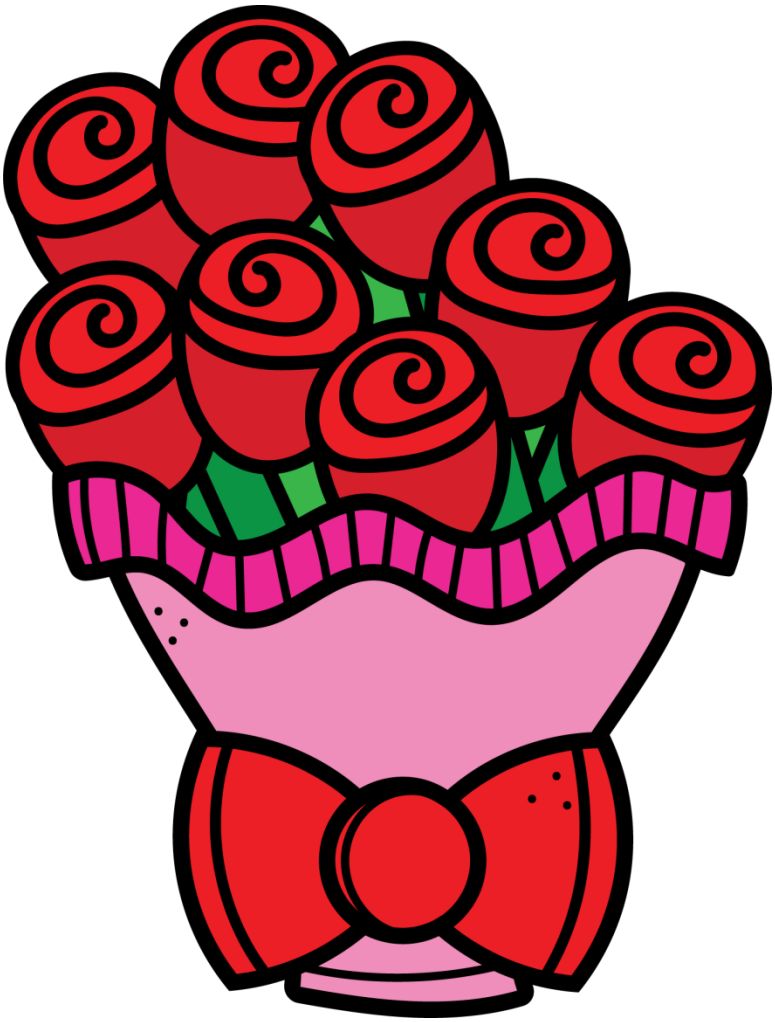

8 (eight)

Seomra Ranga © Seomra Ranga 2020 www.seomraranga.com

How many roses?

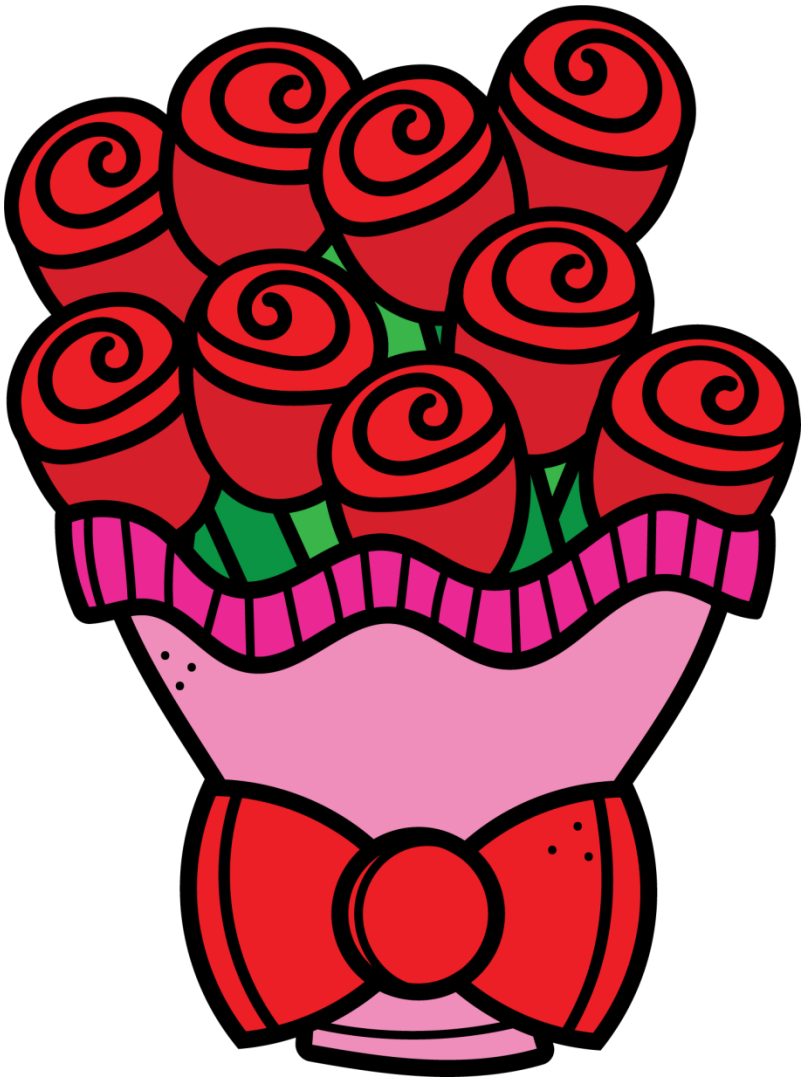

9 (nine)

Seomra Ranga © Seomra Ranga 2020 www.seomraranga.com

How many roses?

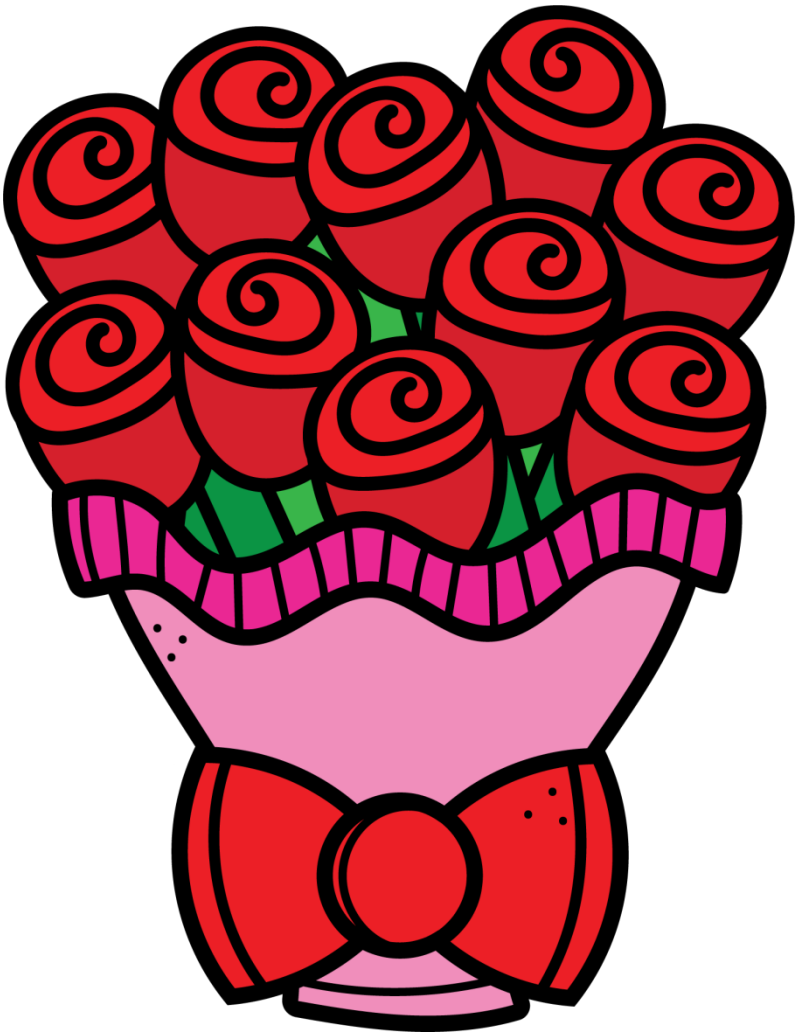

10 (ten)

Seomra Ranga © Seomra Ranga 2020 www.seomraranga.com

How many roses?

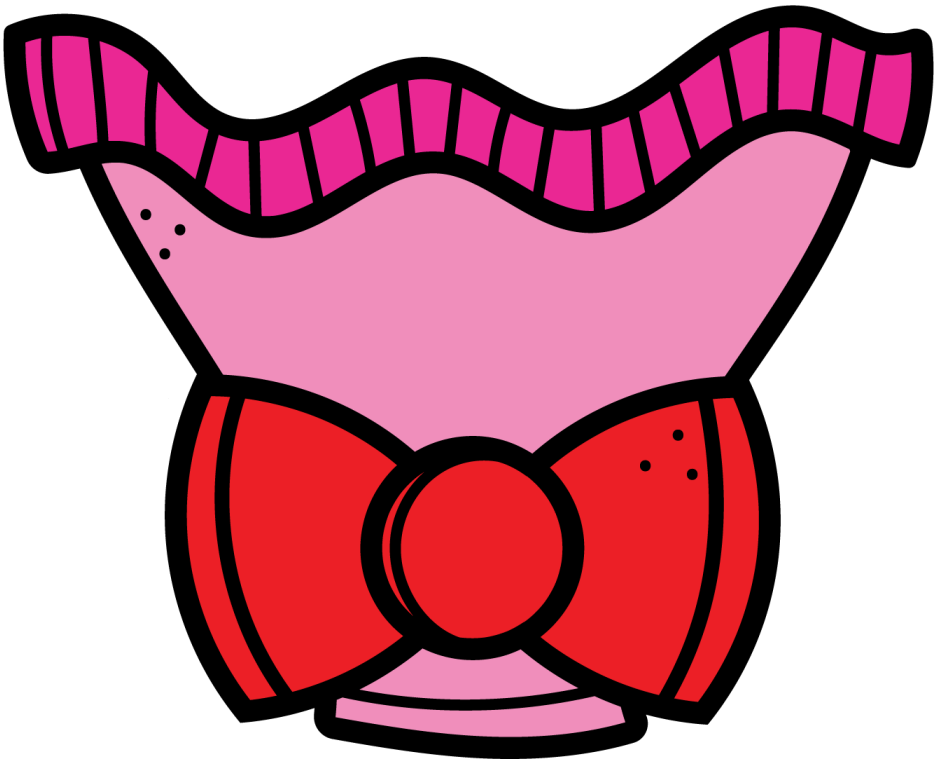

Seomra Ranga © Seomra Ranga 2020 www.seomraranga.com

How many roses?

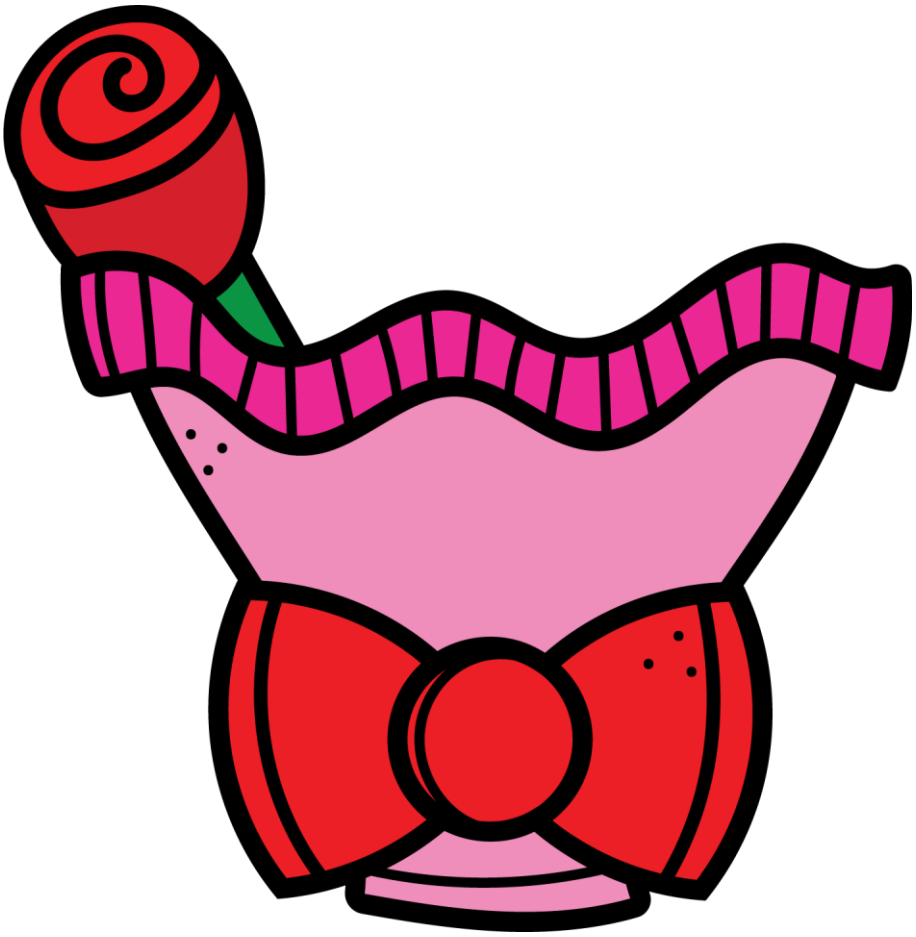

Seomra Ranga © Seomra Ranga 2020 www.seomraranga.com

How many roses?

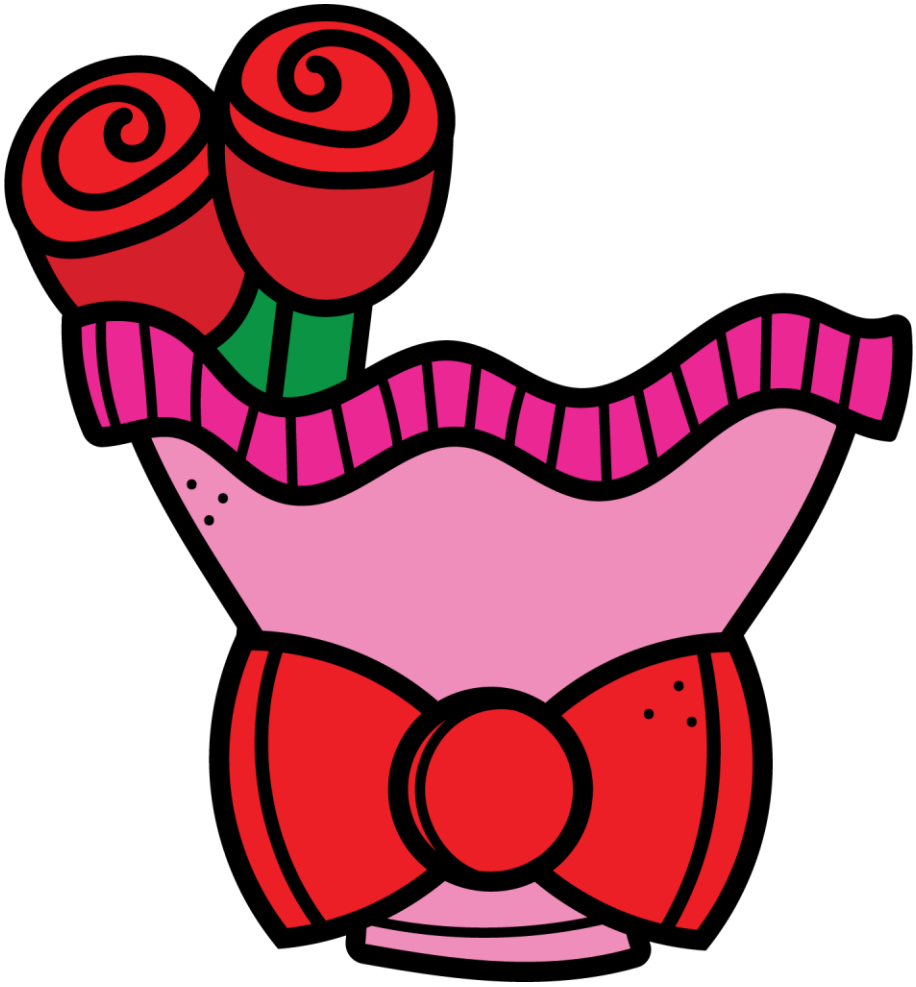

Seomra Ranga © Seomra Ranga 2020 www.seomraranga.com

How many roses?

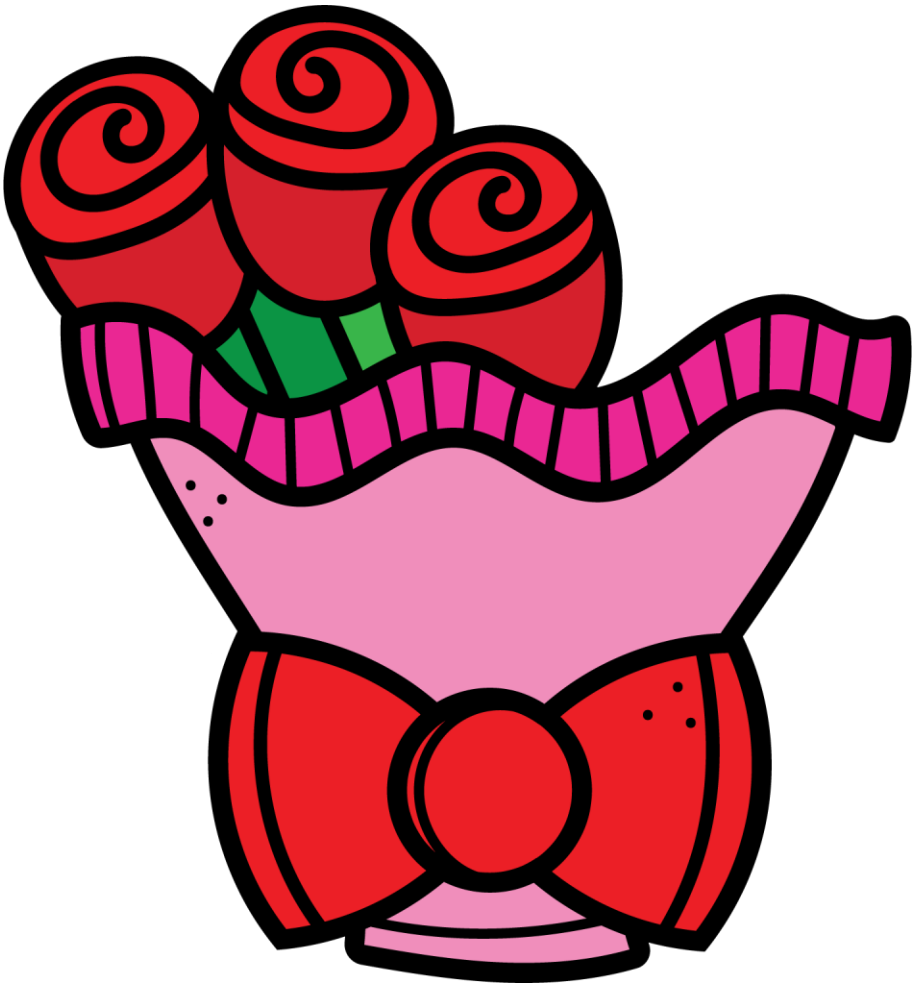

Seomra Ranga © Seomra Ranga 2020 www.seomraranga.com

How many roses?

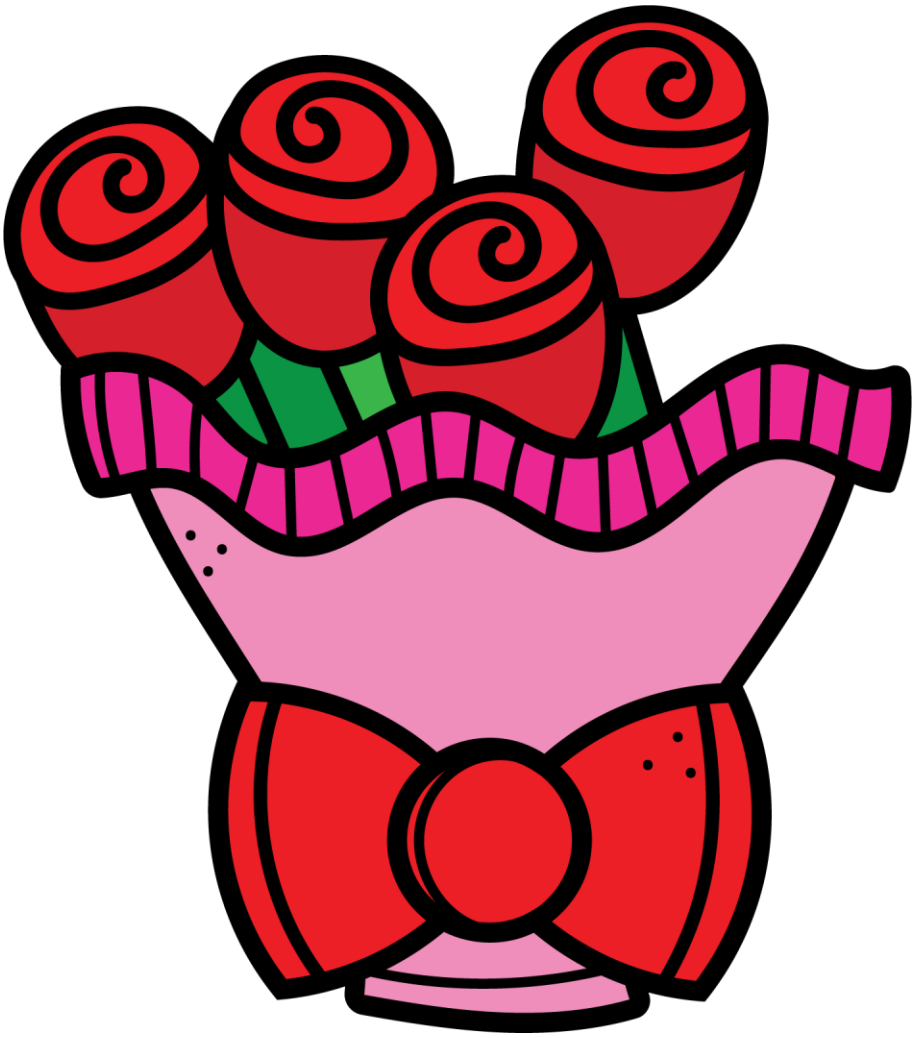

Seomra Ranga © Seomra Ranga 2020 www.seomraranga.com

How many roses?

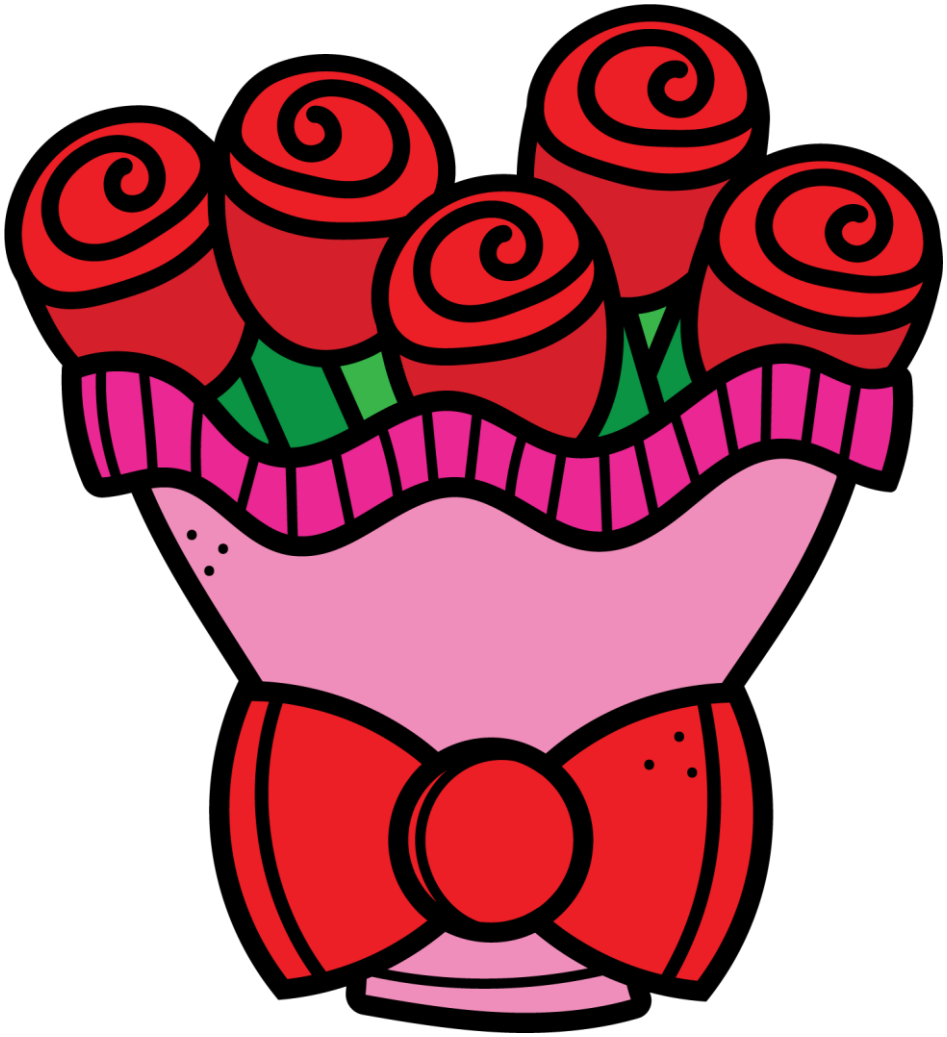

Seomra Ranga © Seomra Ranga 2020 www.seomraranga.com

How many roses?

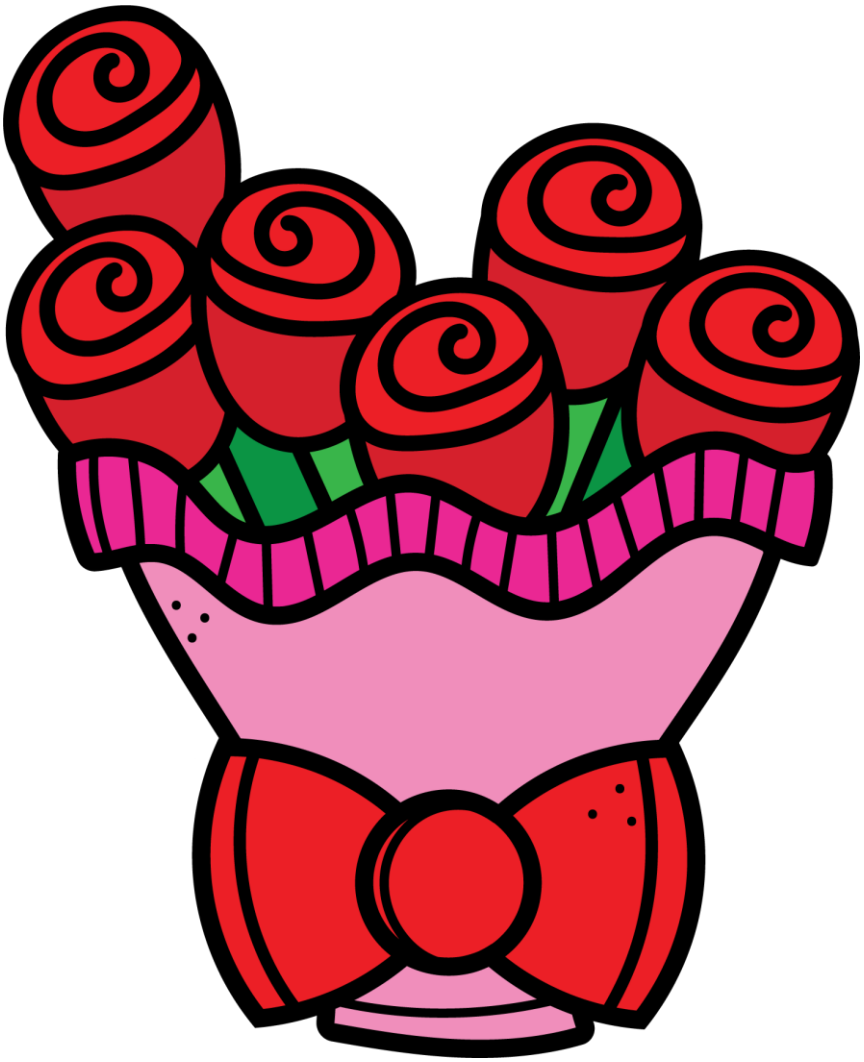

Seomra Ranga © Seomra Ranga 2020 www.seomraranga.com

How many roses?

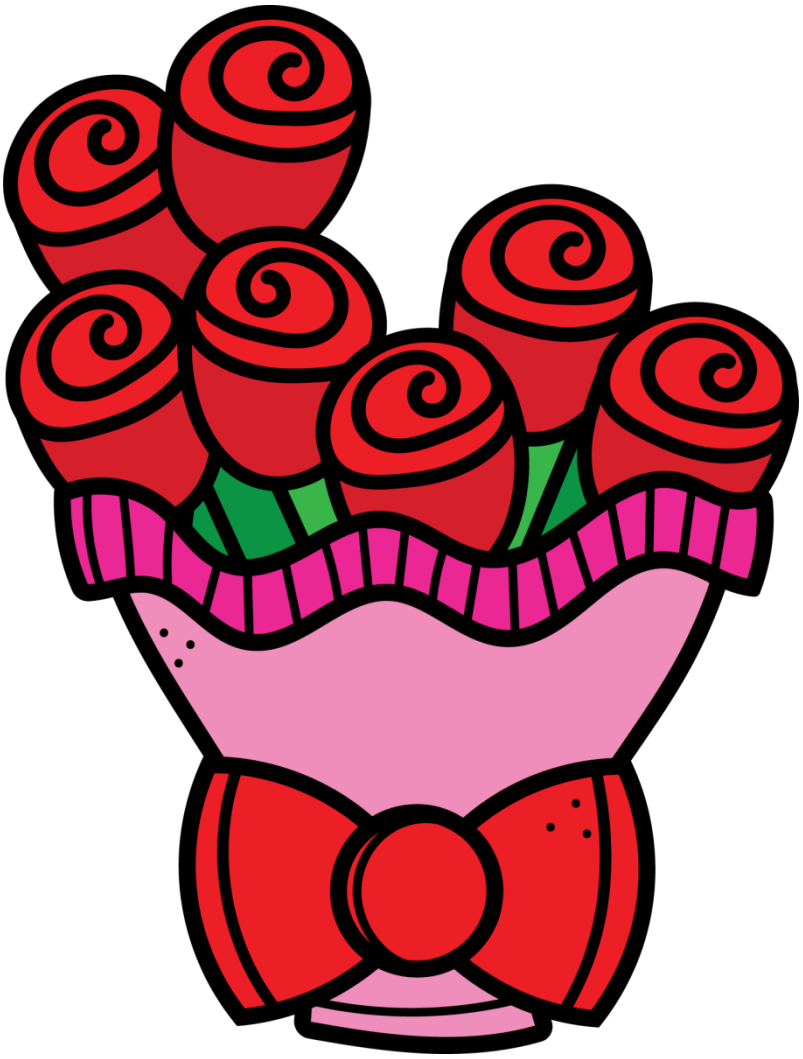

Seomra Ranga © Seomra Ranga 2020 www.seomraranga.com

How many roses?

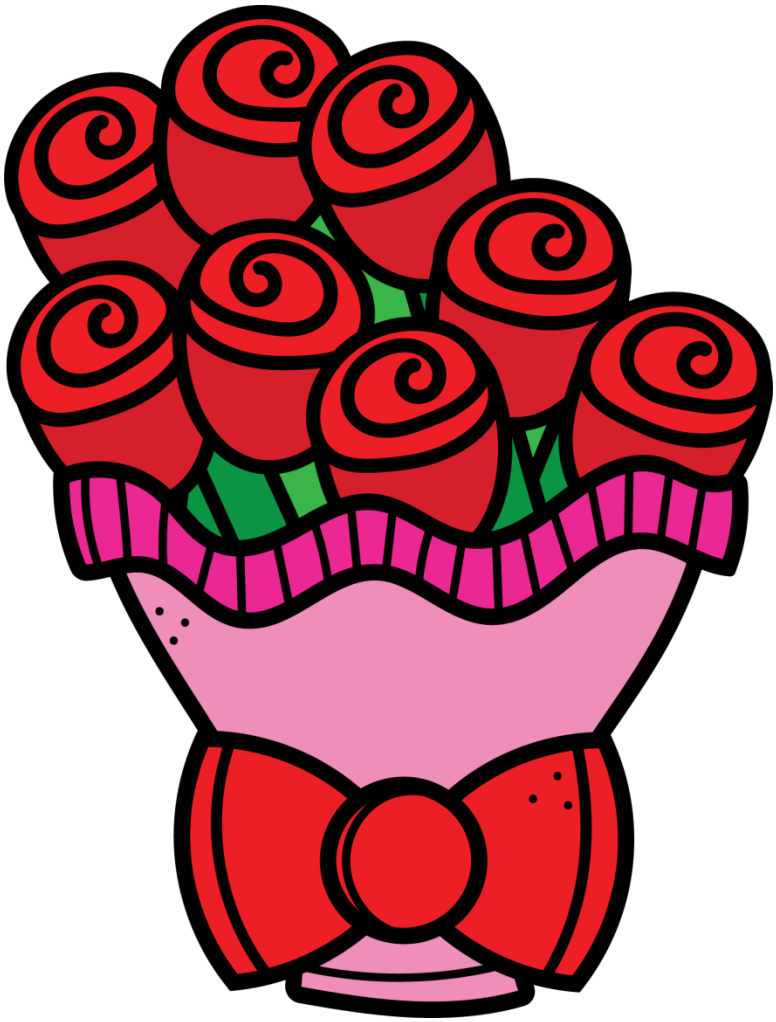

Seomra Ranga © Seomra Ranga 2020 www.seomraranga.com

How many roses?

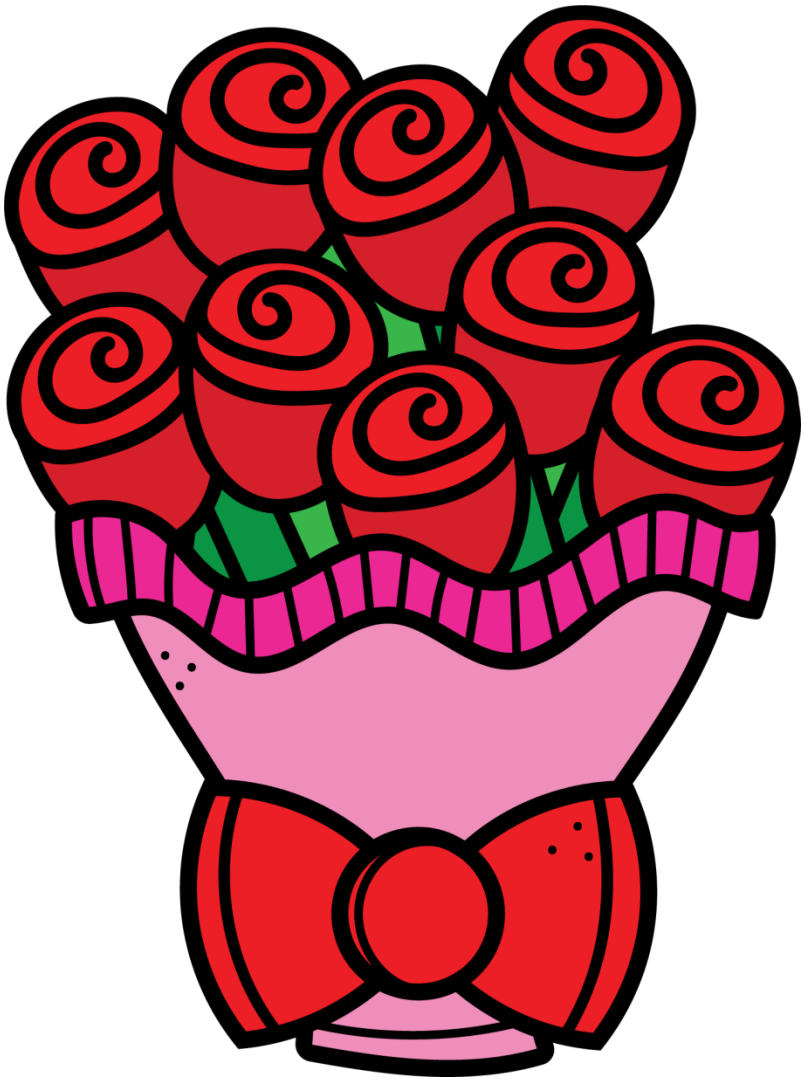

Seomra Ranga © Seomra Ranga 2020 www.seomraranga.com

How many roses?

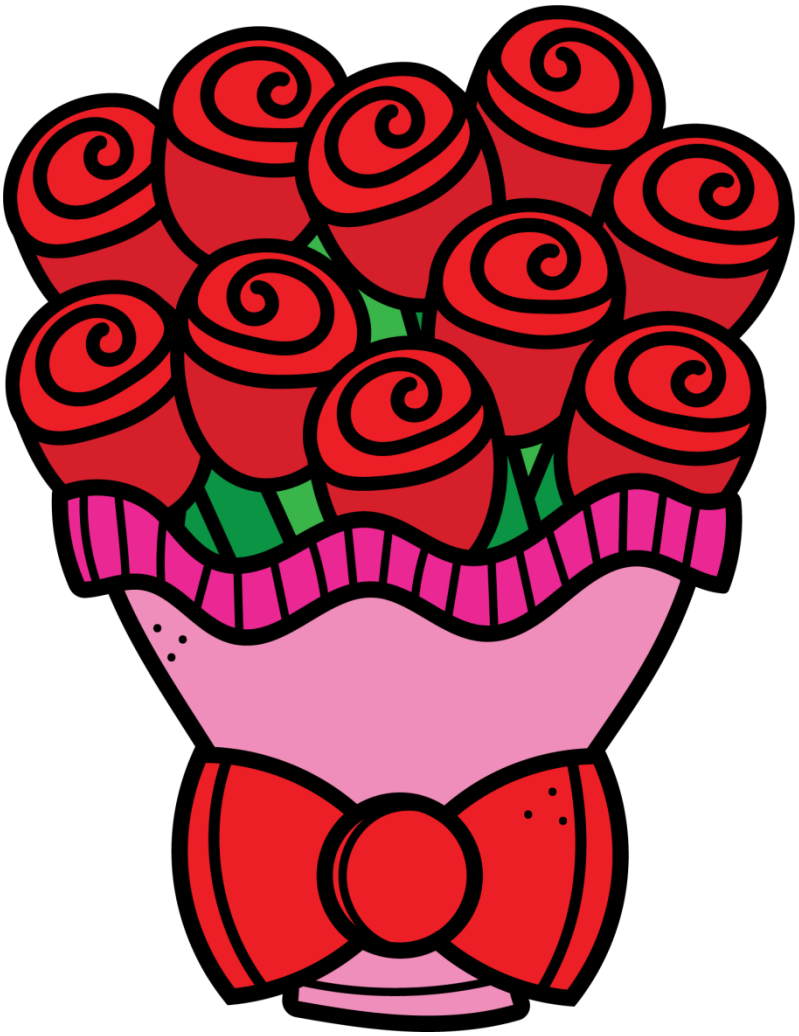

Seomra Ranga © Seomra Ranga 2020 www.seomraranga.com

one

two

three

four

five

Six

Seven

eight

nine

ten

zero

1

2

3

4

5

6

7

8

9

10

one (1)

two (2)

three (3)

four (4)

five (5)

six (6)

seven (7)

eight (8)

nine (9)

ten (10)

0 + 0

0 + 1

1 + 0

2 + 0

0 + 2

1 + 1

3 + 0

0 + 3

2 + 1

1 + 2

4 + 0

0 + 4

3 + 1

1 + 3

2 + 2

5 + 0

0 + 5

4 + 1

1 + 4

3 + 2

2 + 3

0 + 6

6 + 0

1 + 5

5 + 1

4 + 2

2 + 4

3 + 3

7 + 0

0 + 7

6 + 1

1 + 6

2 + 5

5 + 2

3 + 4

4 + 3

8 + 0

0 + 8

1 + 7

7 + 1

2 + 6

6 + 2

3 + 5

5 + 3

4 + 4

9 + 0

0 + 9

1 + 8

8 + 1

2 + 7

7 + 2

3 + 6

6 + 3

4 + 5

5 + 4

10 + 0

0 + 10

1 + 9

9 + 1

2 + 8

8 + 2

3 + 7

7 + 3

4 + 6

$6 + 4$

$5 + 5$

0 - 0

1 - 0

2 - 1

3 - 2

4 - 3

5 - 4

6 - 5

7 - 6

8 - 7

9 - 8

10 - 9

2 - 0

3 - 1

4 - 2

5 - 3

6 - 4

7 - 5

8 - 6

9 - 7

10 - 8

3 - 0

4 - 1

5 - 2

6 - 3

7 - 4

8 - 5

9 - 6

10 - 7

4 - 0

5 - 1

6 - 2

7 - 3

8 - 4

9 - 5

10 - 6

5 - 0

6 - 1

7 - 2

8 - 3

9 - 4

10 - 5

6 - 0

7 - 1

8 - 2

9 - 3

10 - 4

7 - 0

8 - 1

9 - 2

10 - 3

8 - 0

9 - 1

10 - 2

9 - 0

10 - 1

10 - 0

I bought one rose on Monday, one on Tuesday and one on Wednesday

I put three roses into the bouquet, then I put in two more

The lady placed five roses in the bouquet and then five more

The florist put just one single rose into the bouquet

There are six lovely red roses in the bouquet altogether

I had two roses and then I added two more roses

I had bought three roses and then I bought four more roses

I received two roses and then I received six more roses

The florist had no roses at all to put into the bouquet

I asked the florist for five roses and then I asked for four more

I received one rose on Saturday and another one on Sunday

The man put six roses into the bouquet but then took two out

There were nine roses in the bouquet but eight died

The lady placed five roses in the bouquet but then took two out

The florist put just one single rose into the bouquet but it died

There were ten roses in the bouquet and no-one took away any

The man asked for ten roses but didn't have money for two of them

There were nine roses in the bouquet but two withered

The lady placed five roses in the bouquet but then took three out

The florist put ten roses into the bouquet but then threw one away

There were seven roses in the bouquet but one withered

The man asked for ten roses but the florist only had five

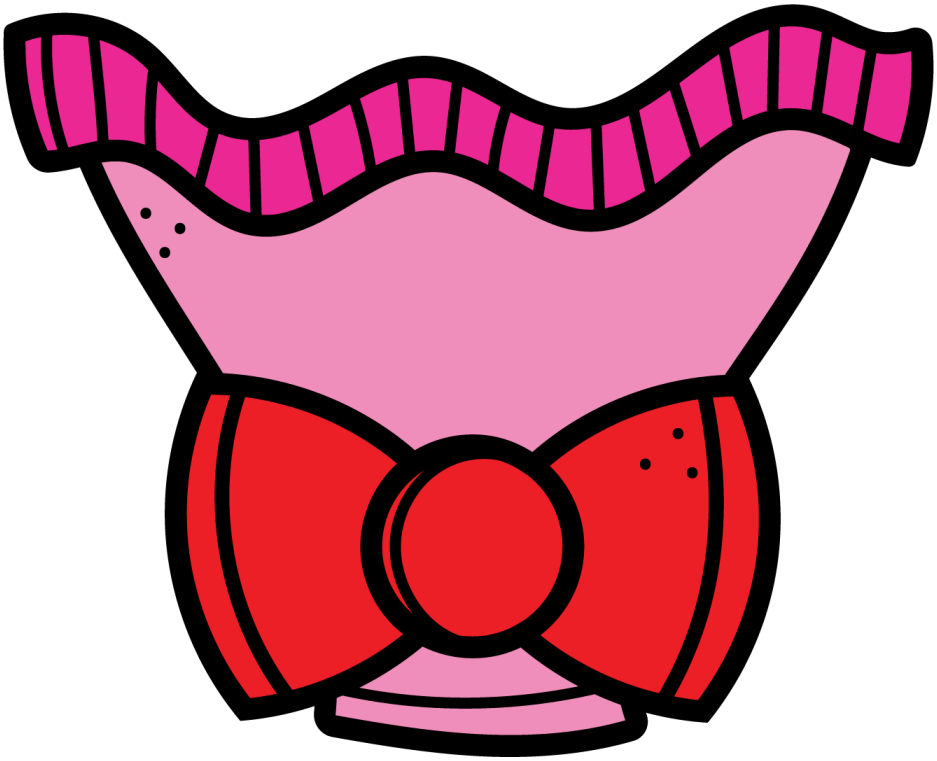

Put the correct number of roses in the bouquet

zero

Seomra Ranga © Seomra Ranga 2020 www.seomraranga.com

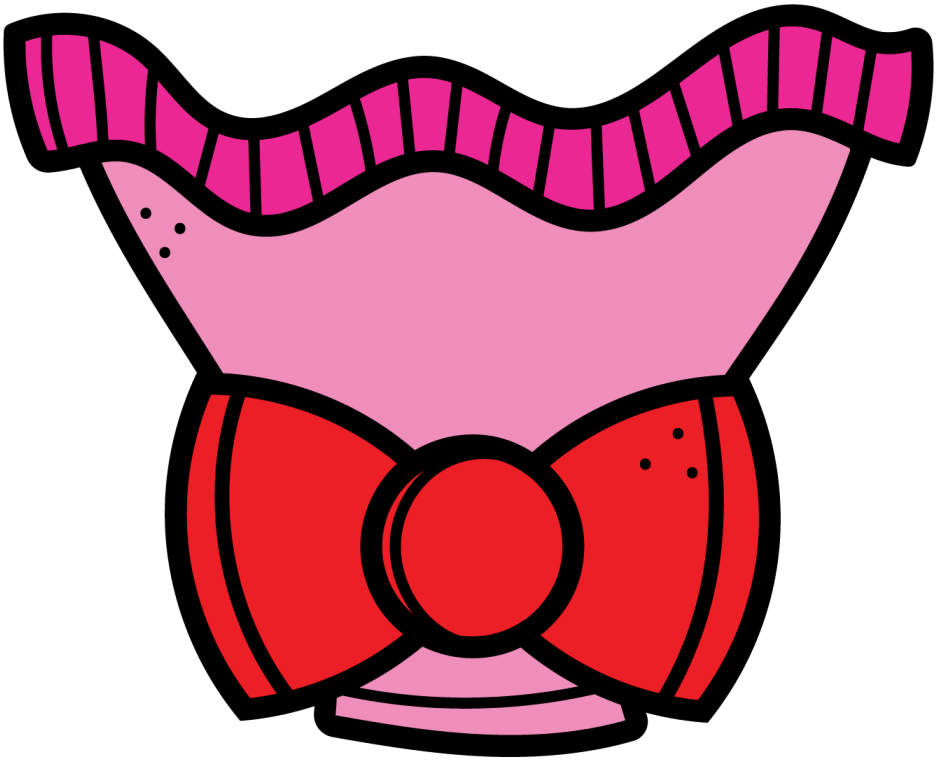

Put the correct number of roses in the bouquet

one

Seomra Ranga © Seomra Ranga 2020 www.seomraranga.com

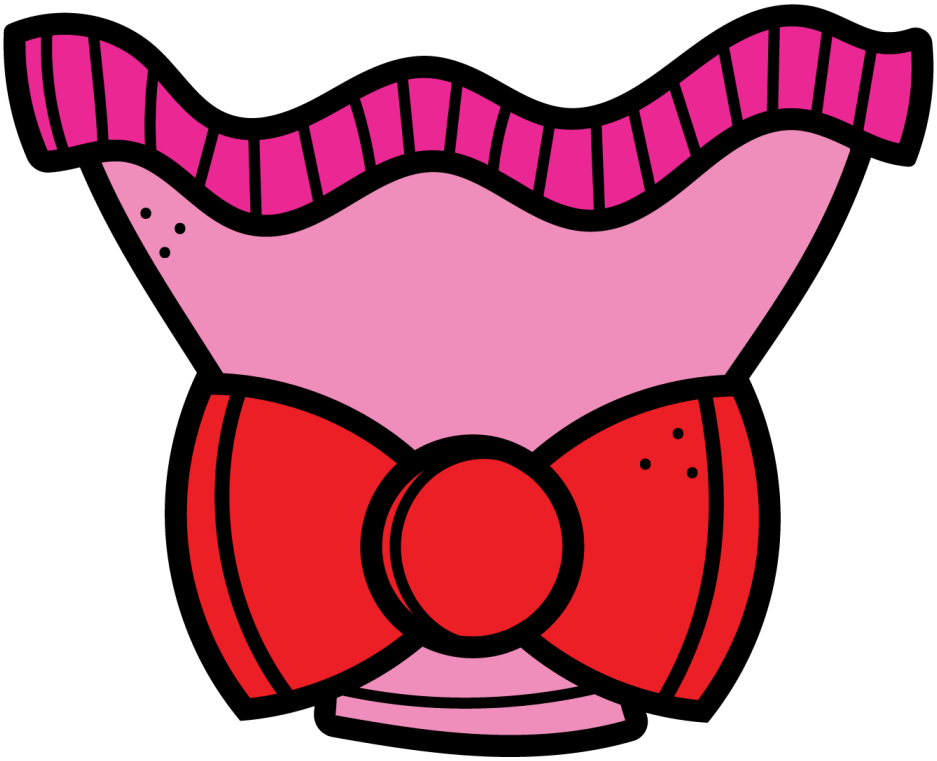

Put the correct number of roses in the bouquet

two

Seomra Ranga © Seomra Ranga 2020 www.seomraranga.com

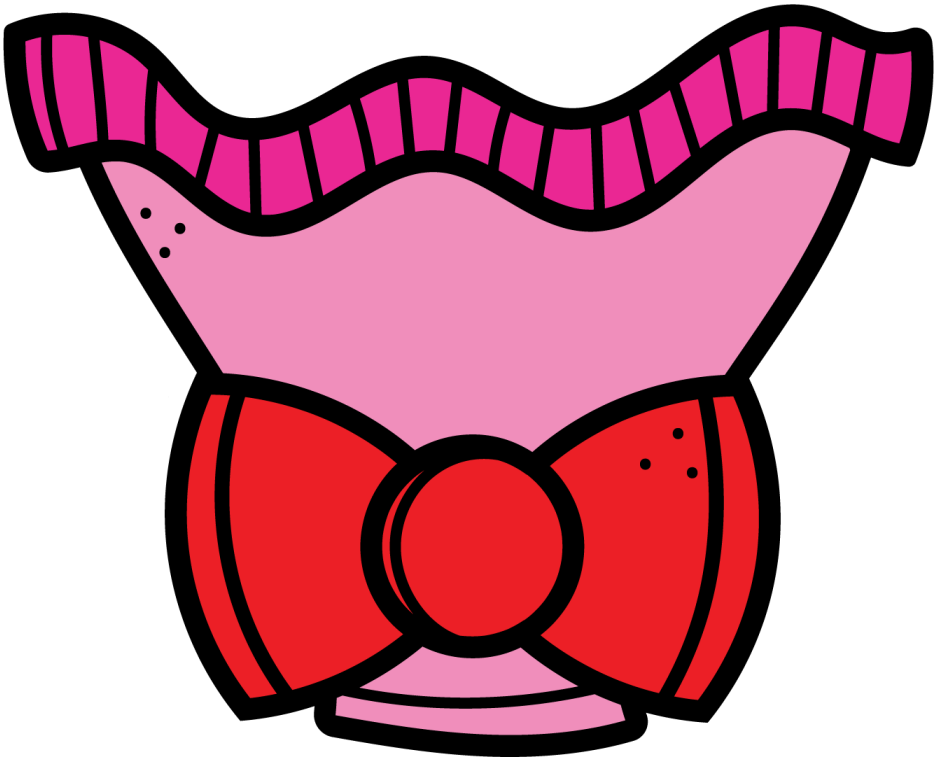

Put the correct number of roses in the bouquet

three

Seomra Ranga © Seomra Ranga 2020 www.seomraranga.com

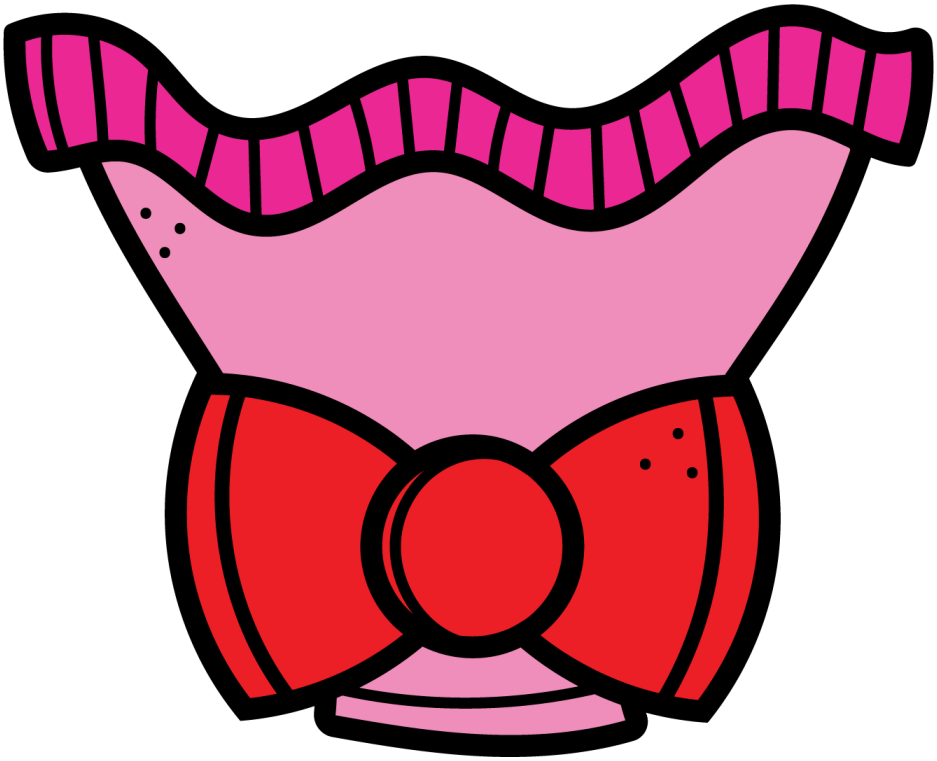

Put the correct number of roses in the bouquet

four

Seomra Ranga © Seomra Ranga 2020 www.seomraranga.com

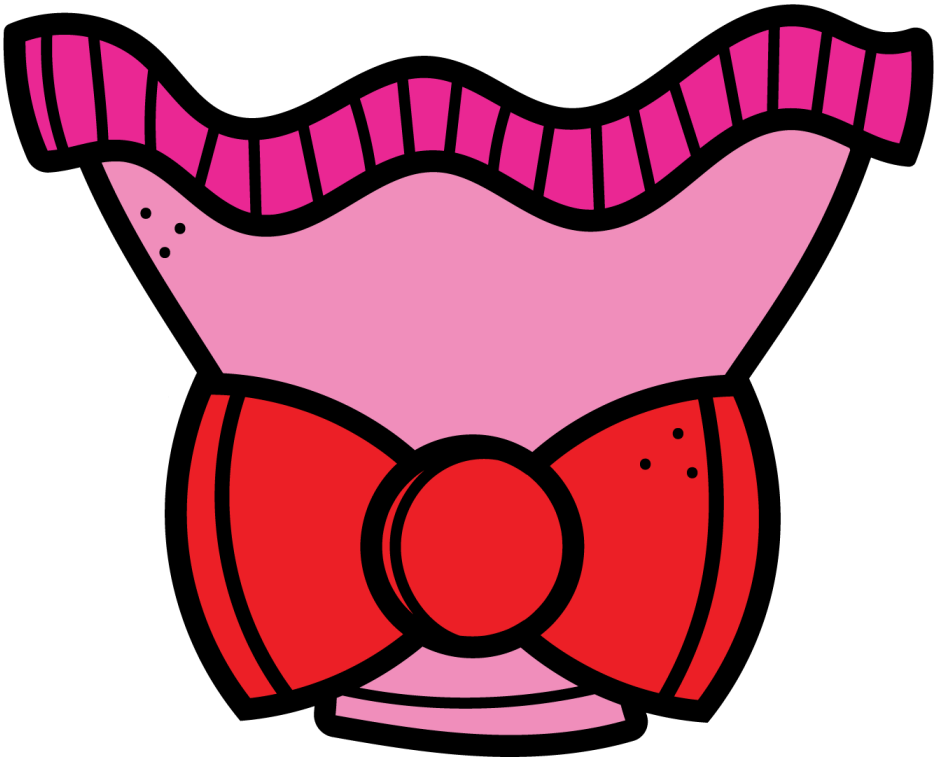

Put the correct number of roses in the bouquet

five

Seomra Ranga © Seomra Ranga 2020 www.seomraranga.com

Put the correct number of roses in the bouquet

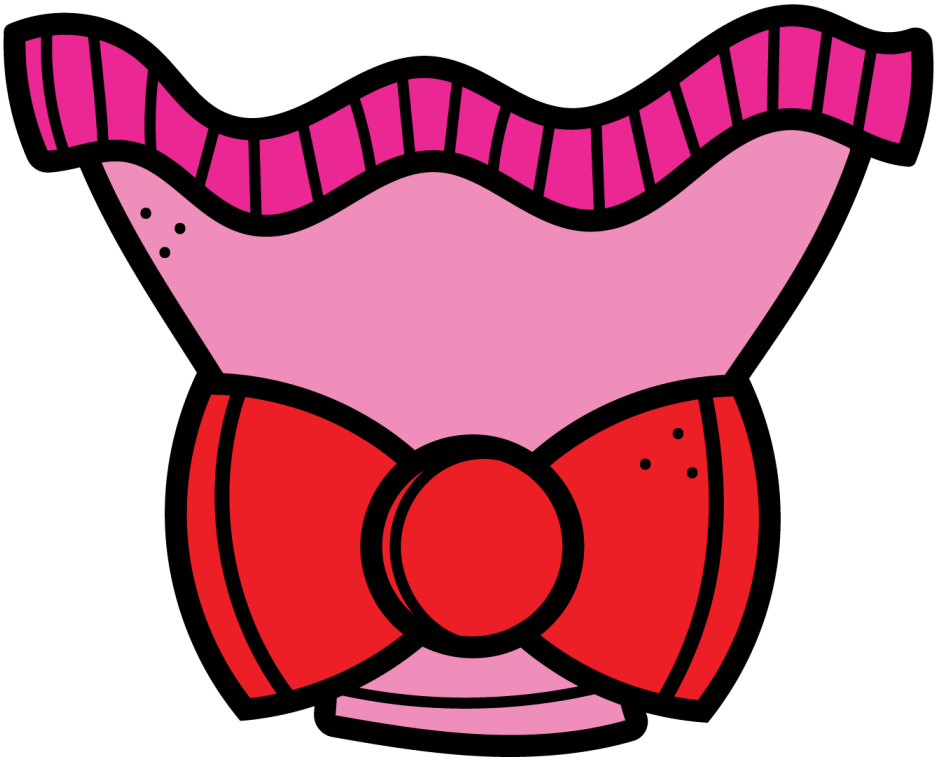

Six

Seomra Ranga © Seomra Ranga 2020 www.seomraranga.com

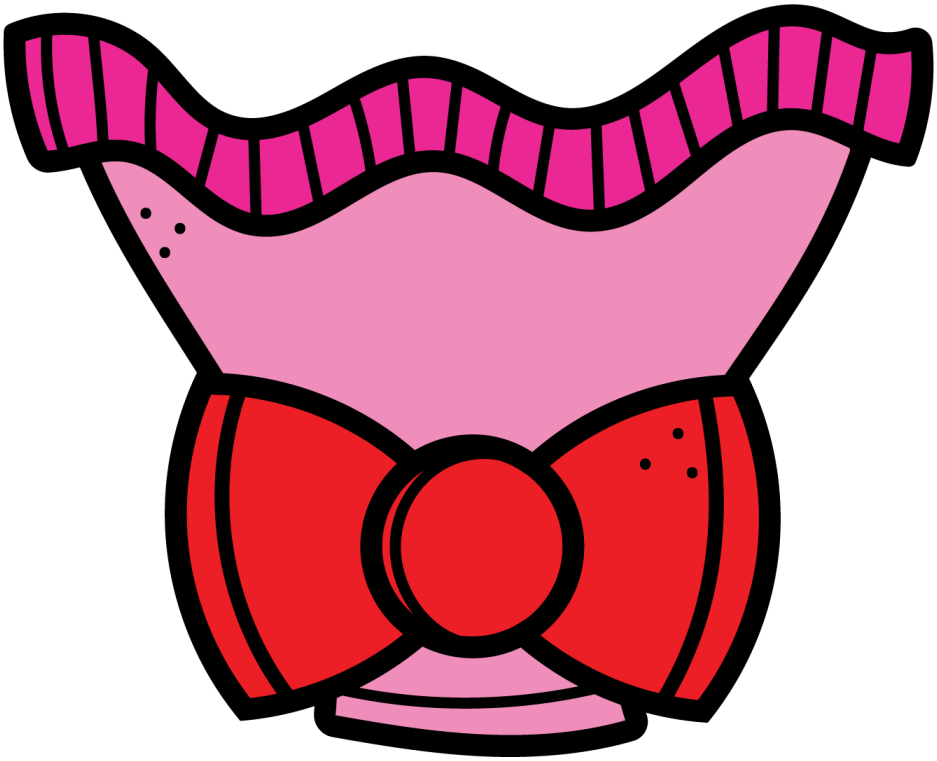

Put the correct number of roses in the bouquet

Seven

Seomra Ranga © Seomra Ranga 2020 www.seomraranga.com

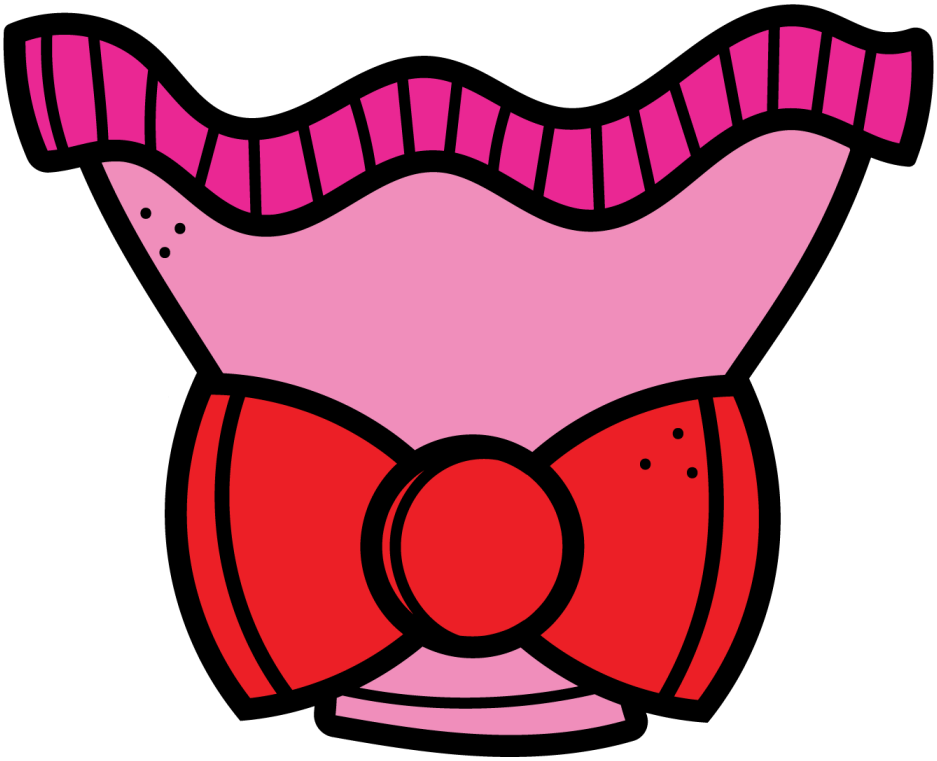

Put the correct number of roses in the bouquet

eight

Seomra Ranga © Seomra Ranga 2020 www.seomraranga.com

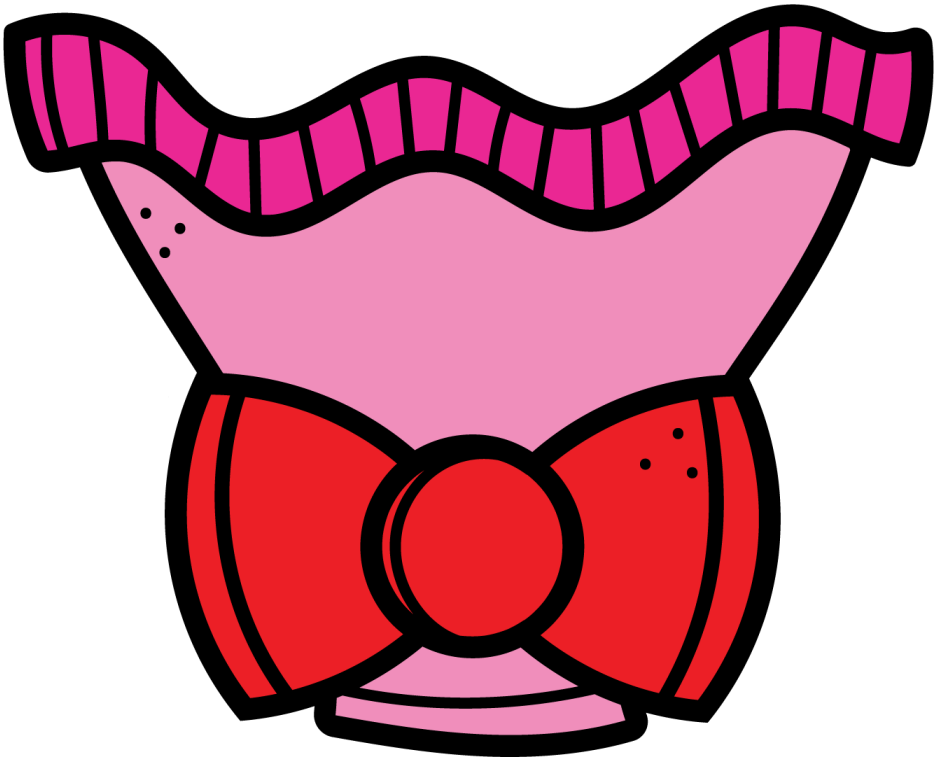

Put the correct number of roses in the bouquet

nine

Seomra Ranga © Seomra Ranga 2020 www.seomraranga.com

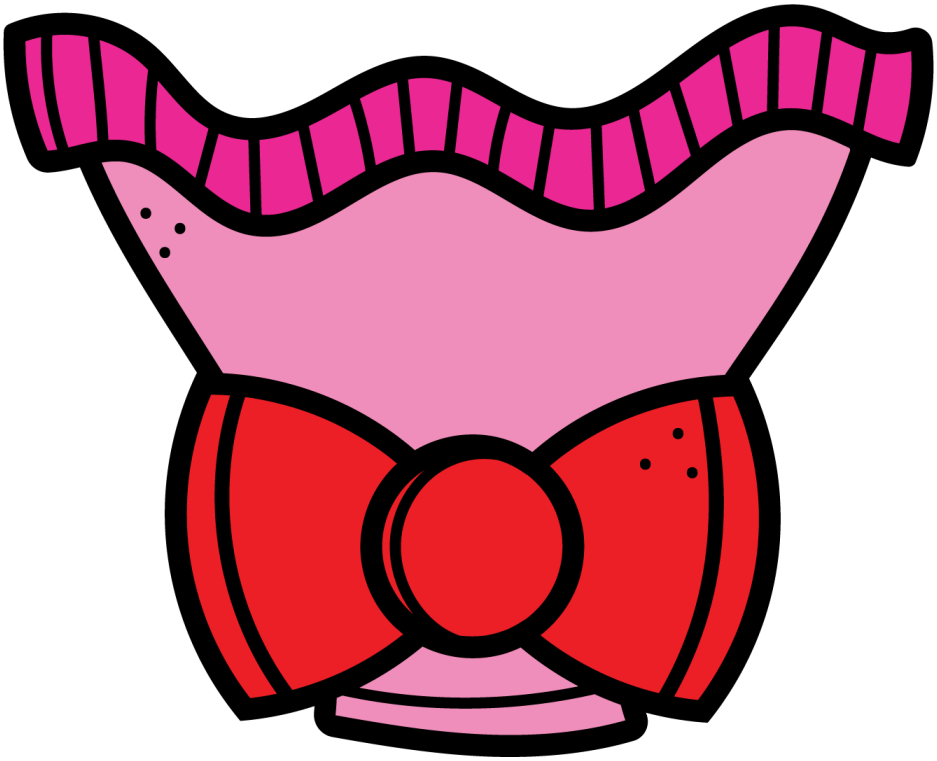

Put the correct number of roses in the bouquet

ten

Seomra Ranga © Seomra Ranga 2020 www.seomraranga.com

Put the correct number of roses in the bouquet

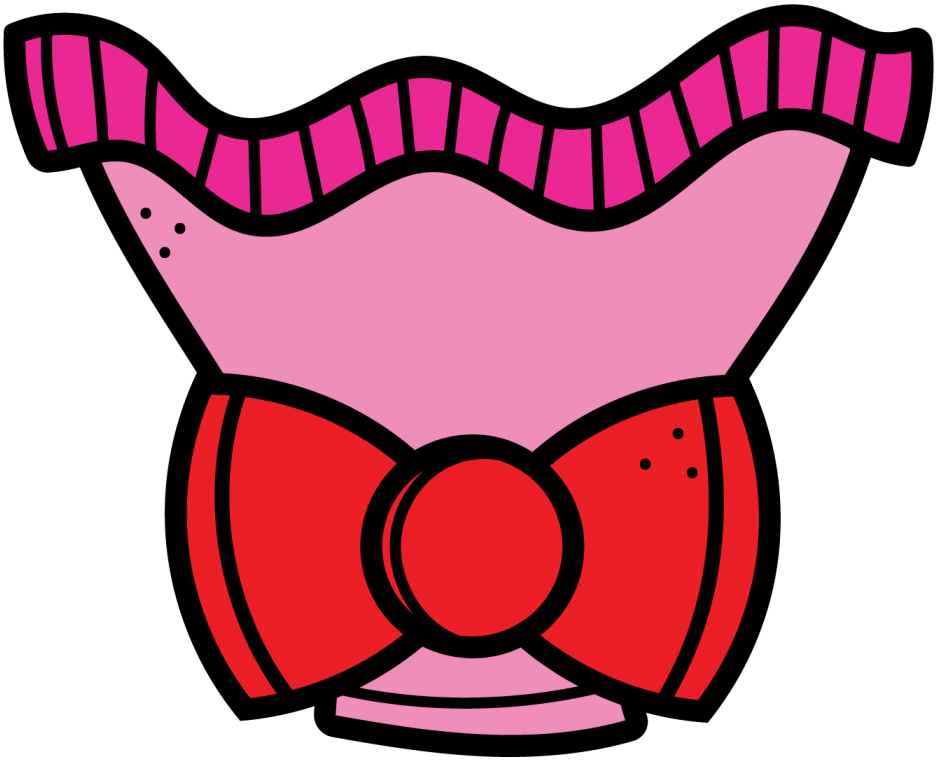

0

Seomra Ranga © Seomra Ranga 2020 www.seomraranga.com

Put the correct number of roses in the bouquet

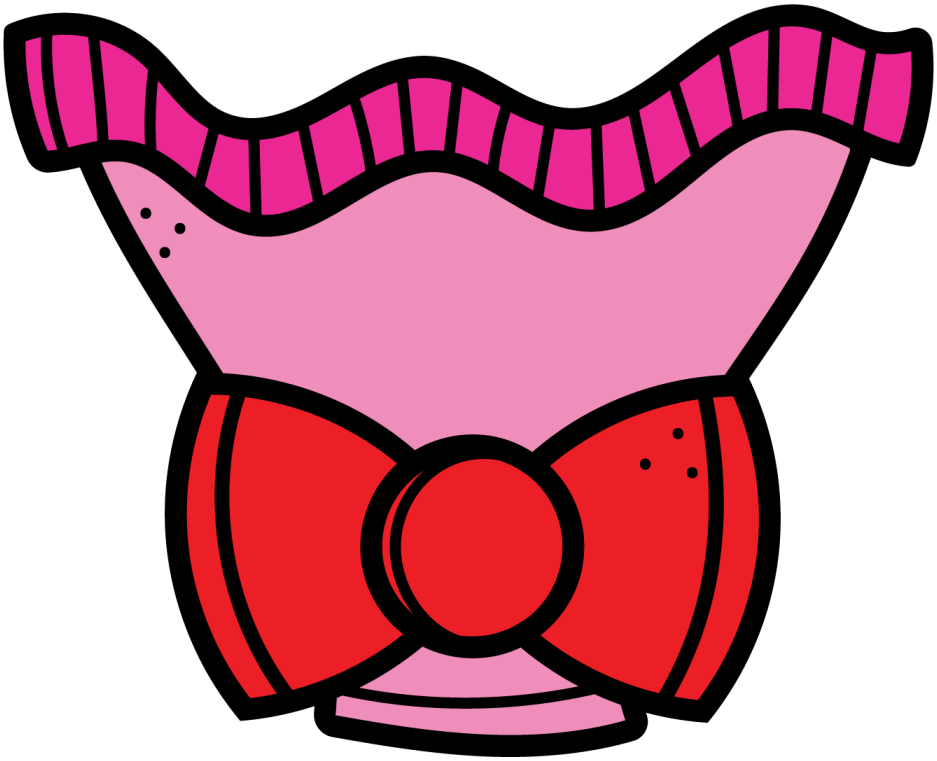

Seomra Ranga © Seomra Ranga 2020 www.seomraranga.com

Put the correct number of roses in the bouquet

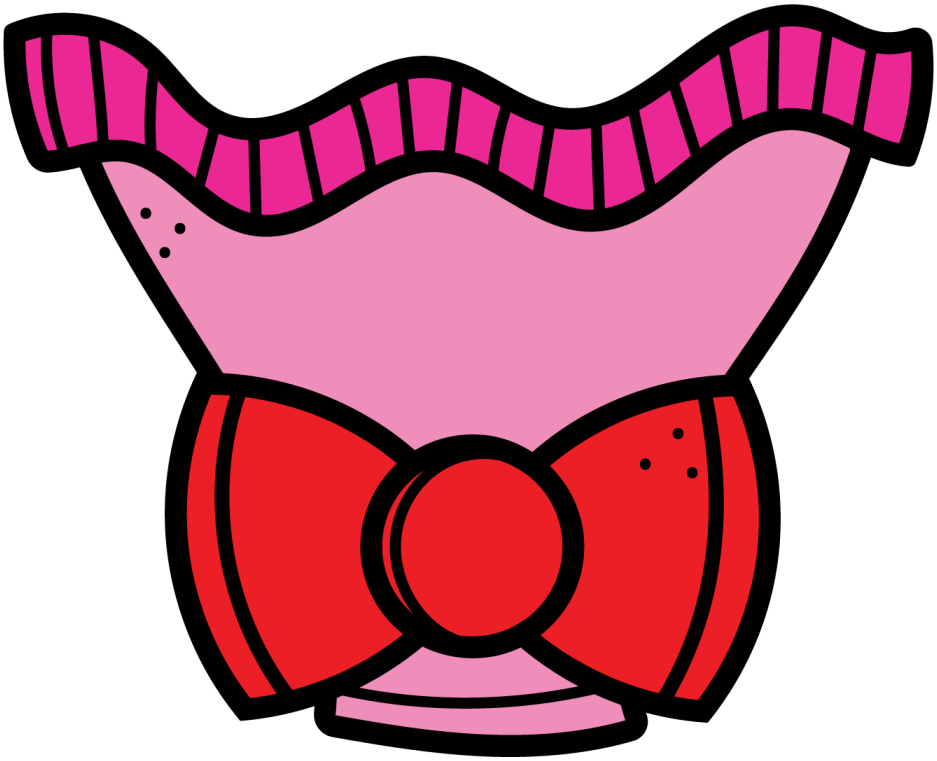

2

Seomra Ranga © Seomra Ranga 2020 www.seomraranga.com

Put the correct number of roses in the bouquet

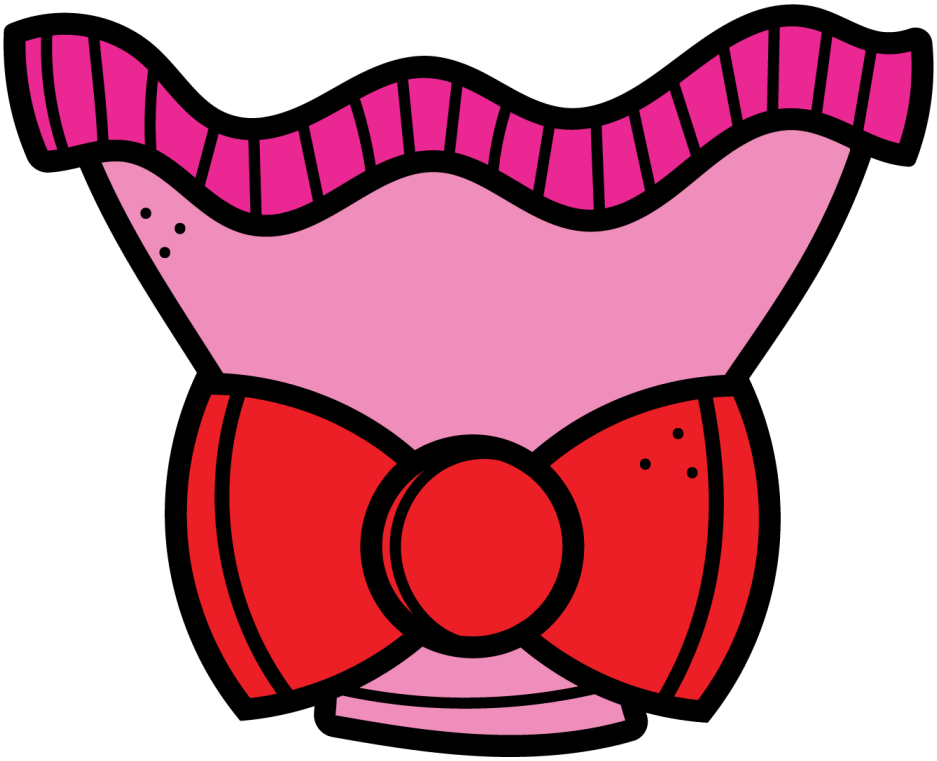

3

Seomra Ranga © Seomra Ranga 2020 www.seomraranga.com

Put the correct number of roses in the bouquet

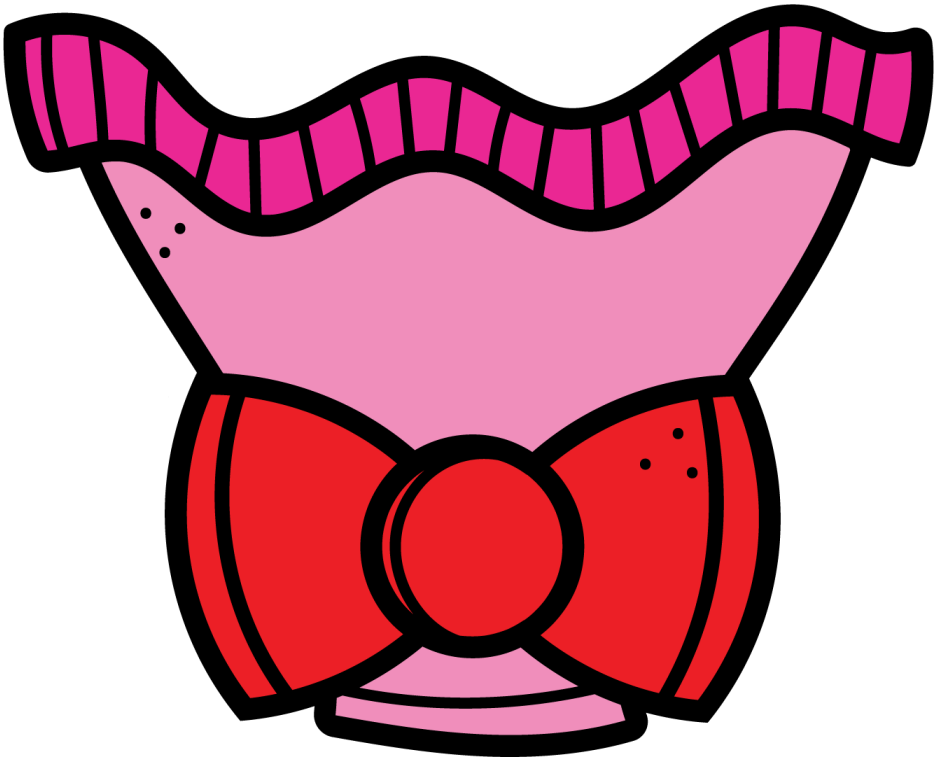

4

Seomra Ranga © Seomra Ranga 2020 www.seomraranga.com

Put the correct number of roses in the bouquet

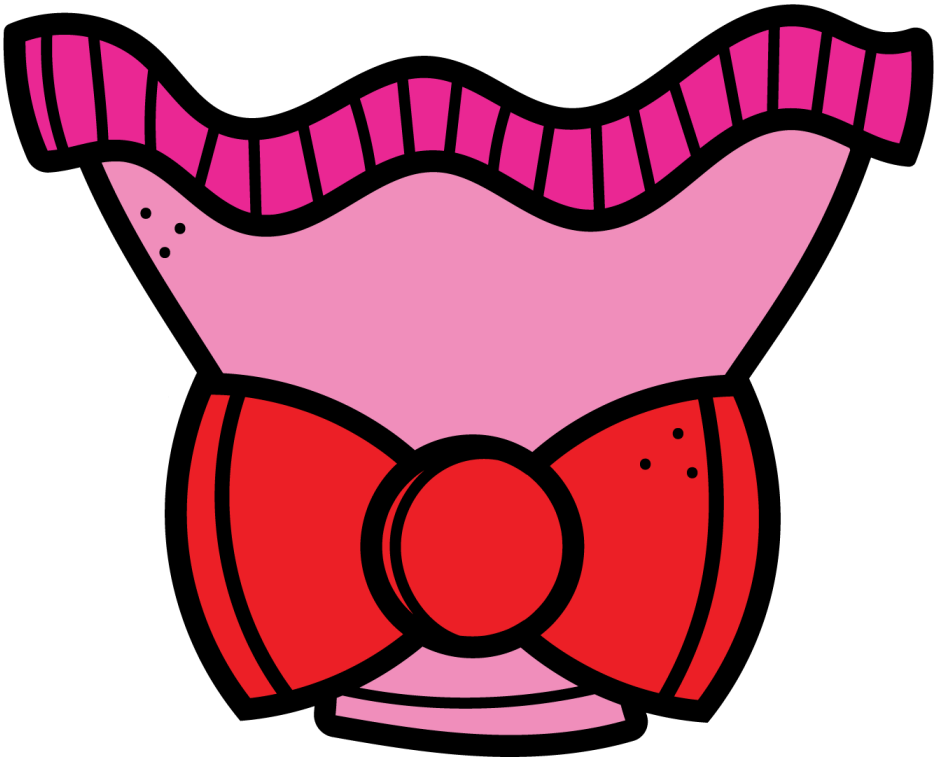

5

Seomra Ranga © Seomra Ranga 2020 www.seomraranga.com

Put the correct number of roses in the bouquet

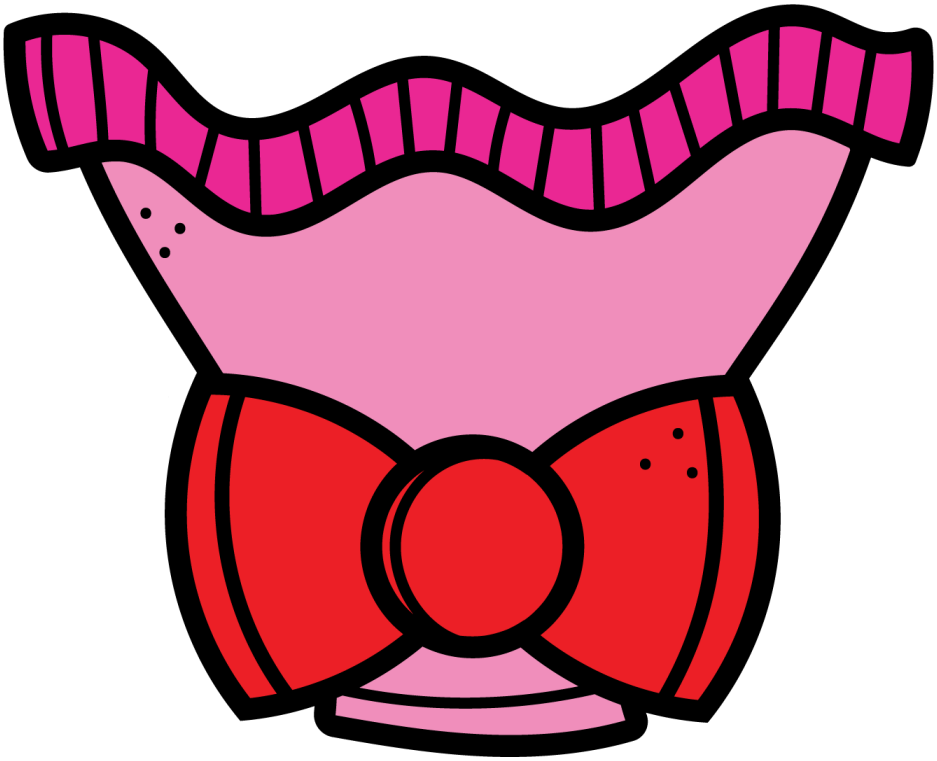

6

Seomra Ranga © Seomra Ranga 2020 www.seomraranga.com

Put the correct number of roses in the bouquet

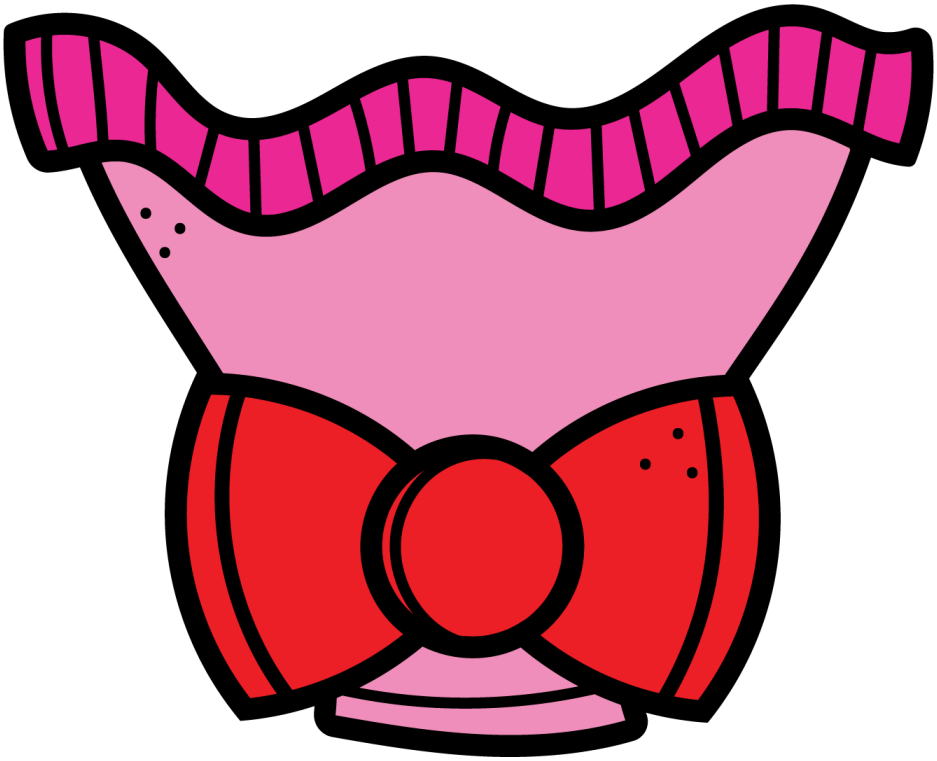

7

Seomra Ranga © Seomra Ranga 2020 www.seomraranga.com

Put the correct number of roses in the bouquet

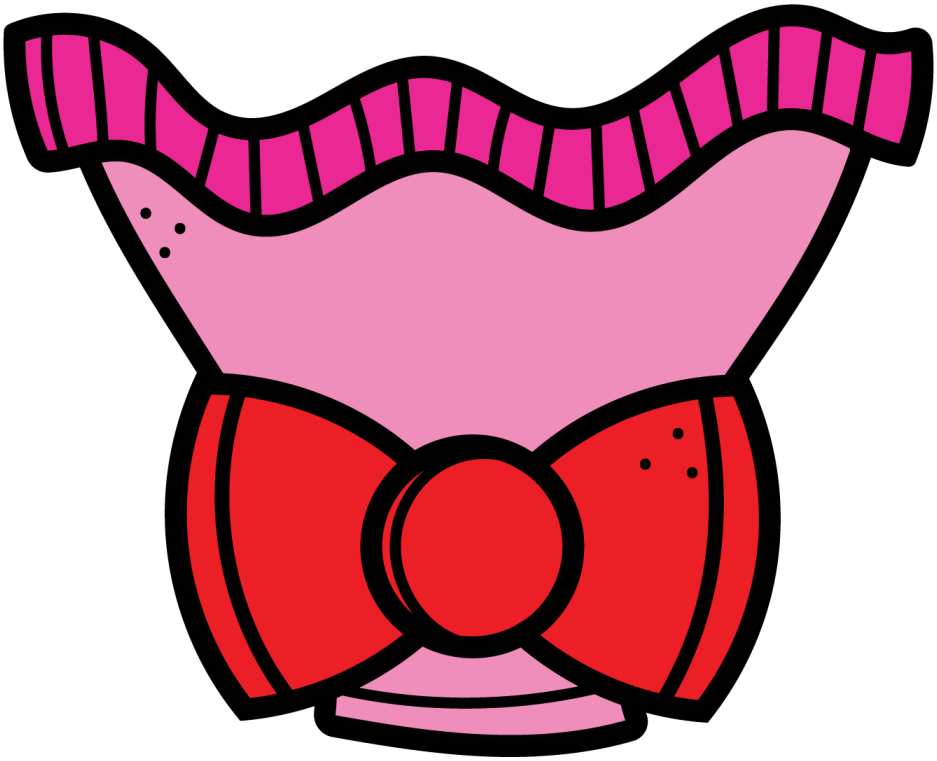

8

Seomra Ranga © Seomra Ranga 2020 www.seomraranga.com

Put the correct number of roses in the bouquet

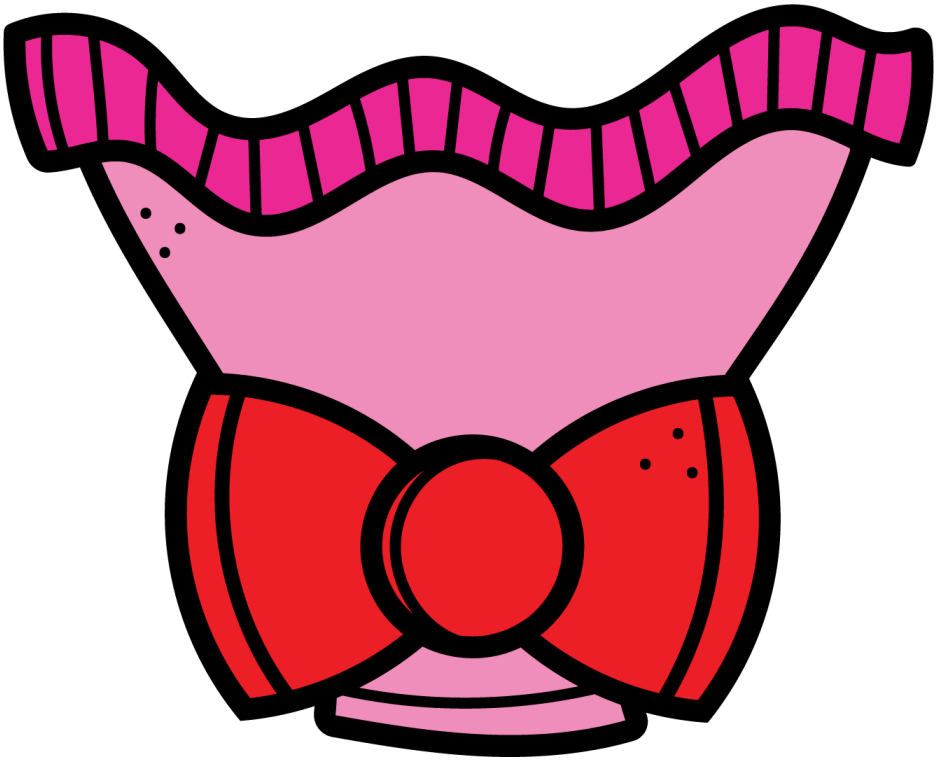

9

Seomra Ranga © Seomra Ranga 2020 www.seomraranga.com

Put the correct number of roses in the bouquet

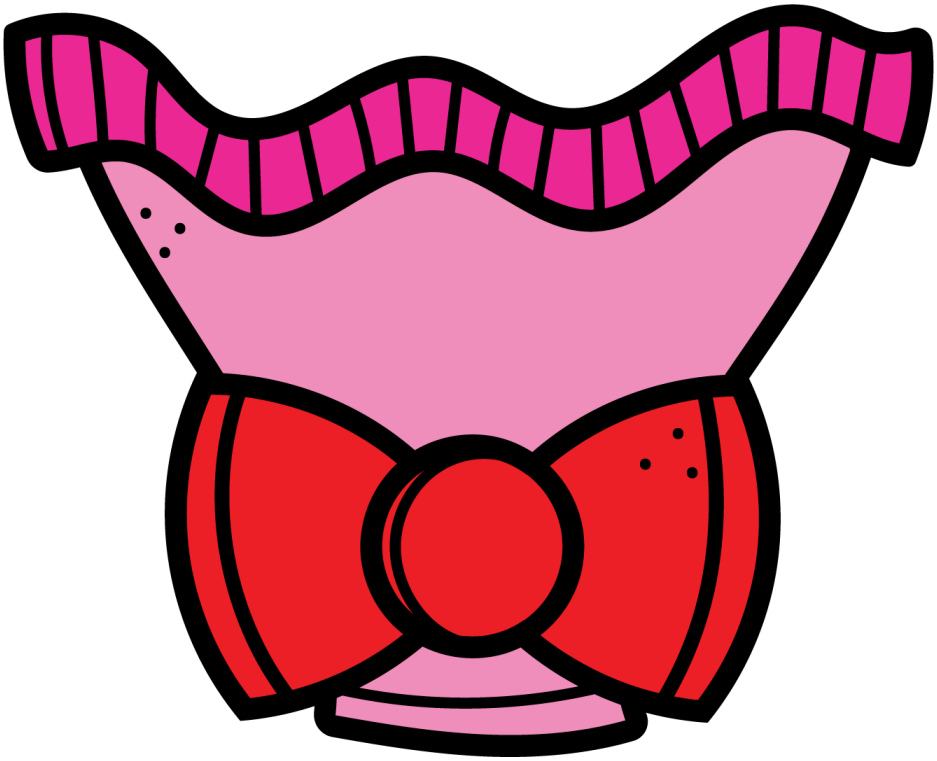

10

Seomra Ranga © Seomra Ranga 2020 www.seomraranga.com

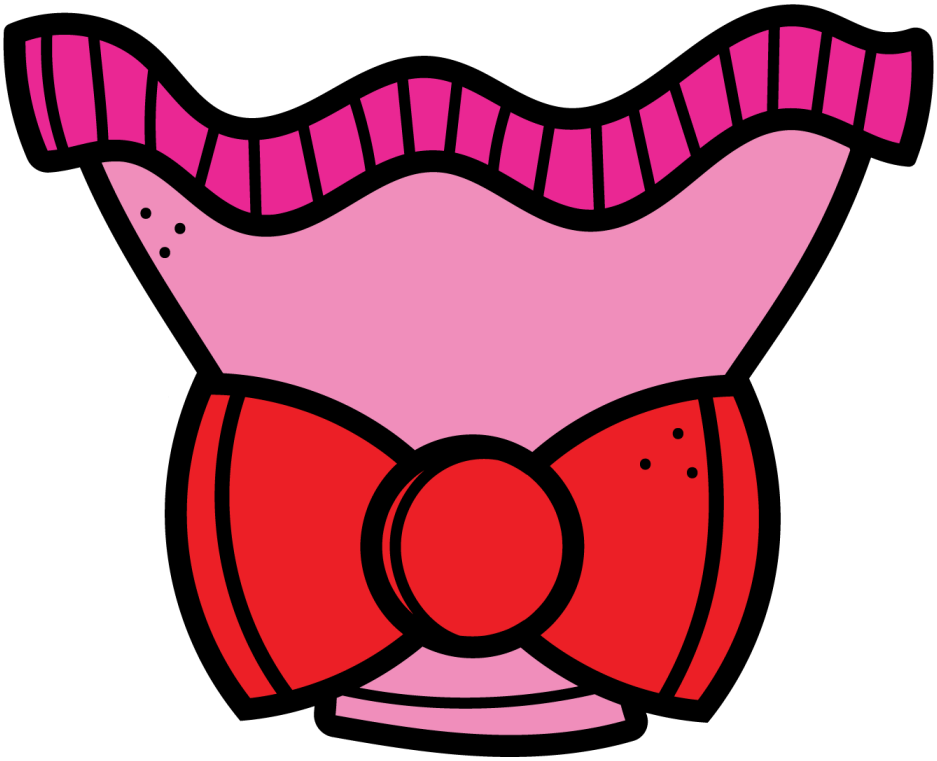

Put the correct number of roses in the bouquet

0 (zero)

Seomra Ranga © Seomra Ranga 2020 www.seomraranga.com

Put the correct number of roses in the bouquet

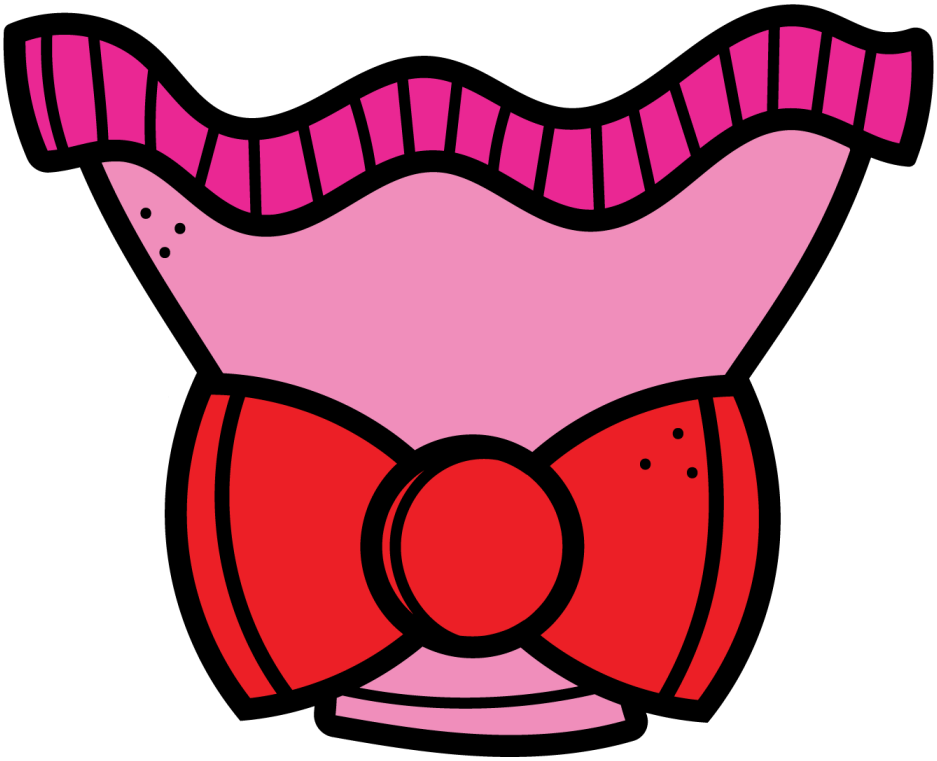

1 (one)

Seomra Ranga © Seomra Ranga 2020 www.seomraranga.com

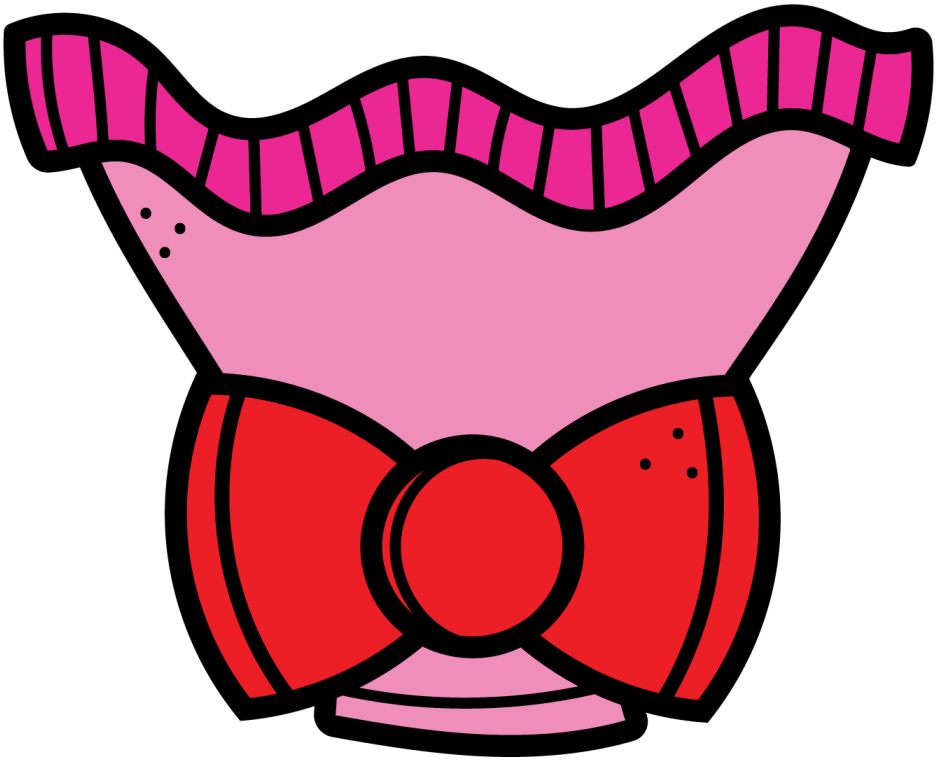

Put the correct number of roses in the bouquet

2 (two)

Seomra Ranga © Seomra Ranga 2020 www.seomraranga.com

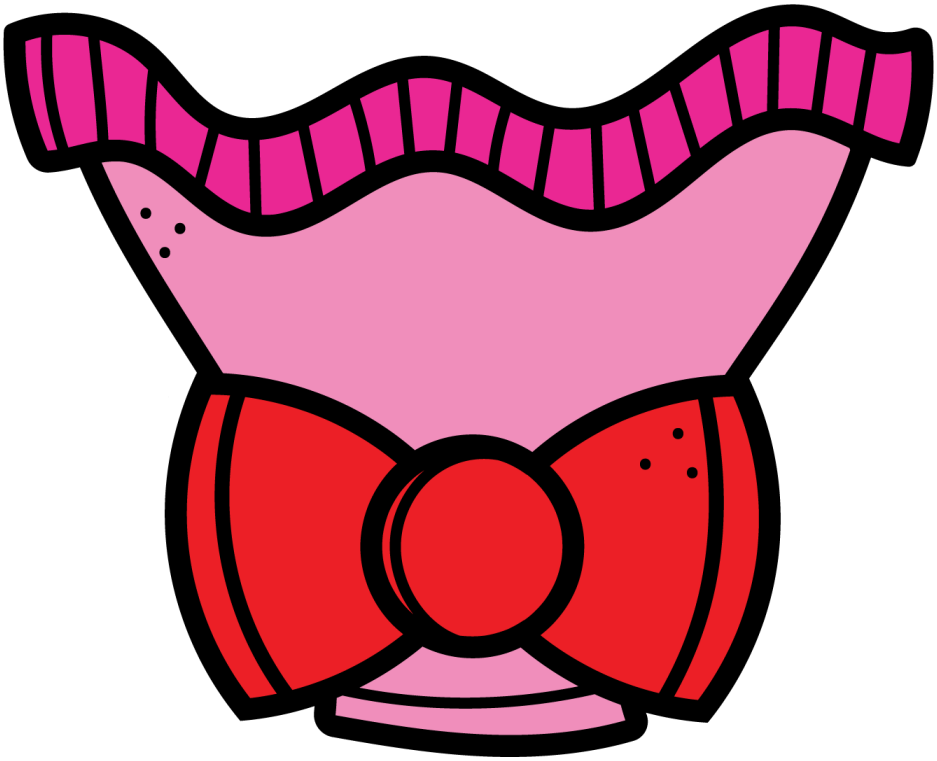

Put the correct number of roses in the bouquet

3 (three)

Seomra Ranga © Seomra Ranga 2020 www.seomraranga.com

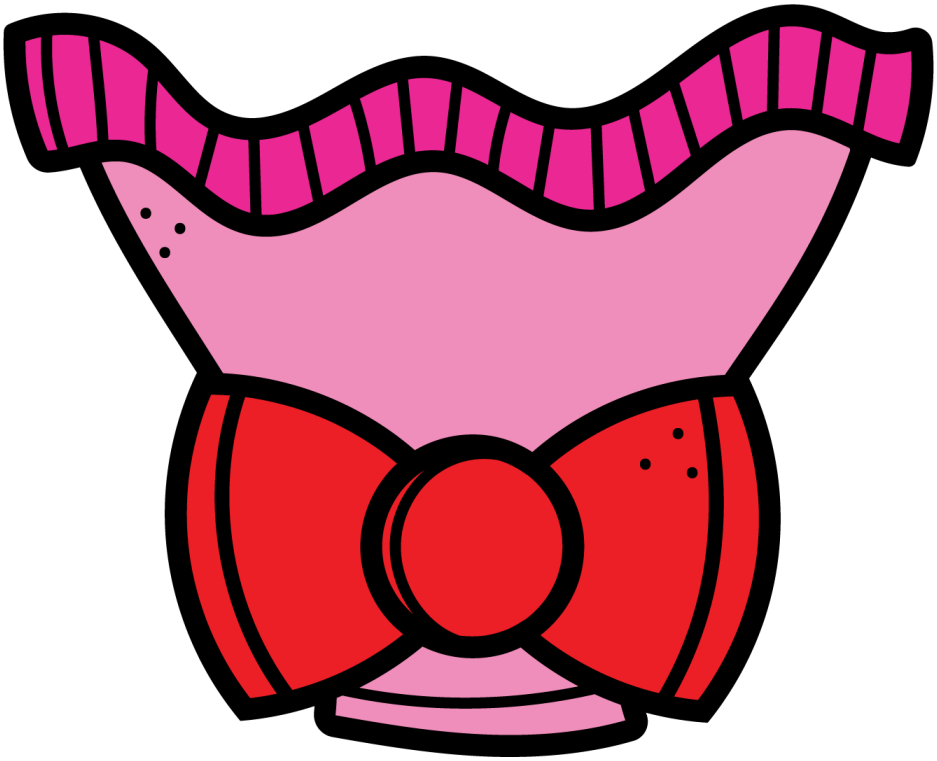

Put the correct number of roses in the bouquet

4 (four)

Seomra Ranga © Seomra Ranga 2020 www.seomraranga.com

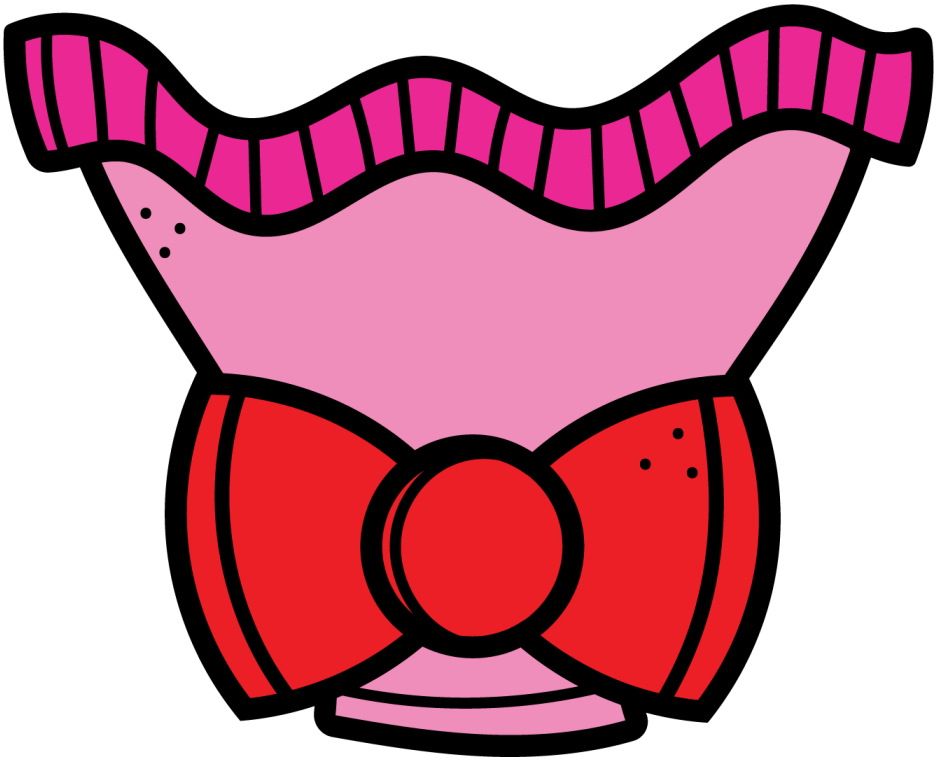

Put the correct number of roses in the bouquet

5 (five)

Seomra Ranga © Seomra Ranga 2020 www.seomraranga.com

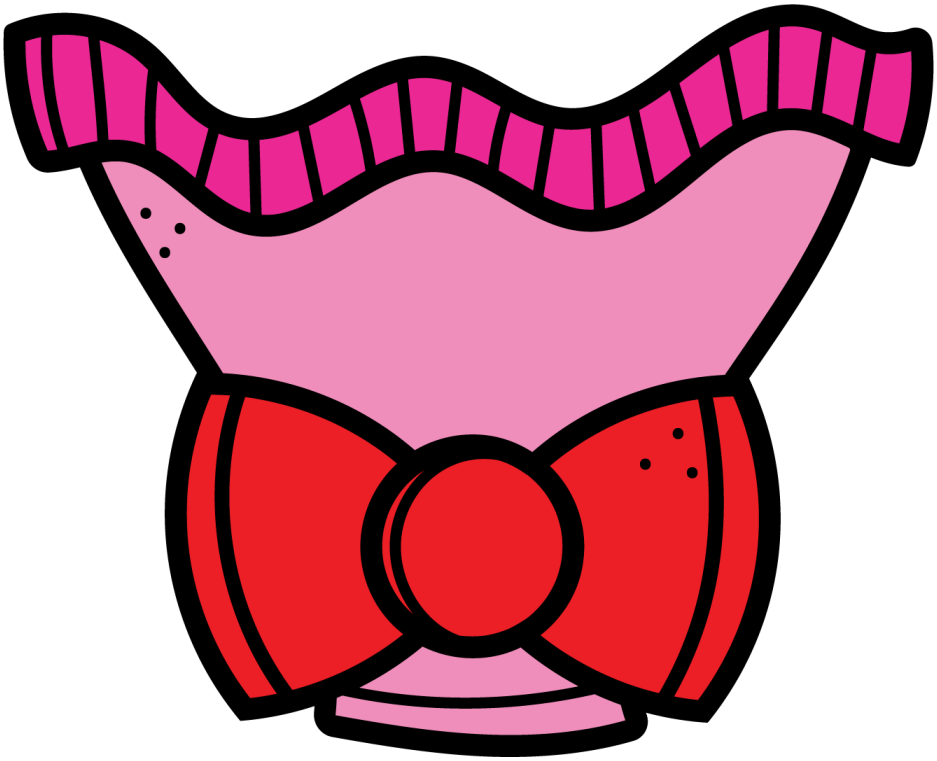

Put the correct number of roses in the bouquet

6 (Six)

Seomra Ranga © Seomra Ranga 2020 www.seomraranga.com

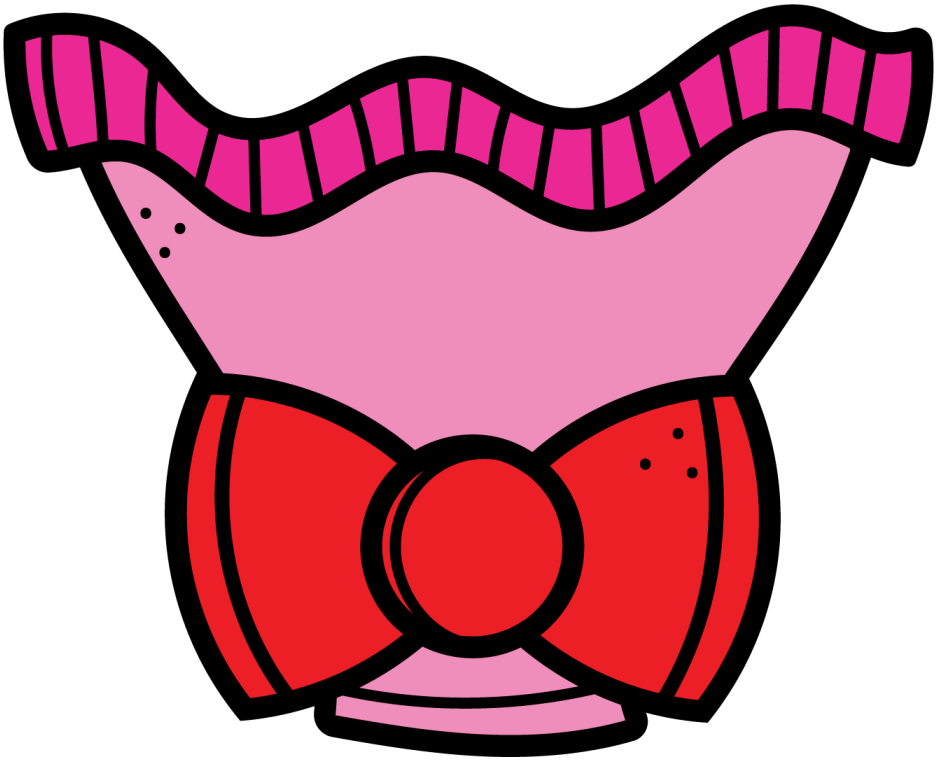

Put the correct number of roses in the bouquet

7 (Seven)

Seomra Ranga © Seomra Ranga 2020 www.seomraranga.com

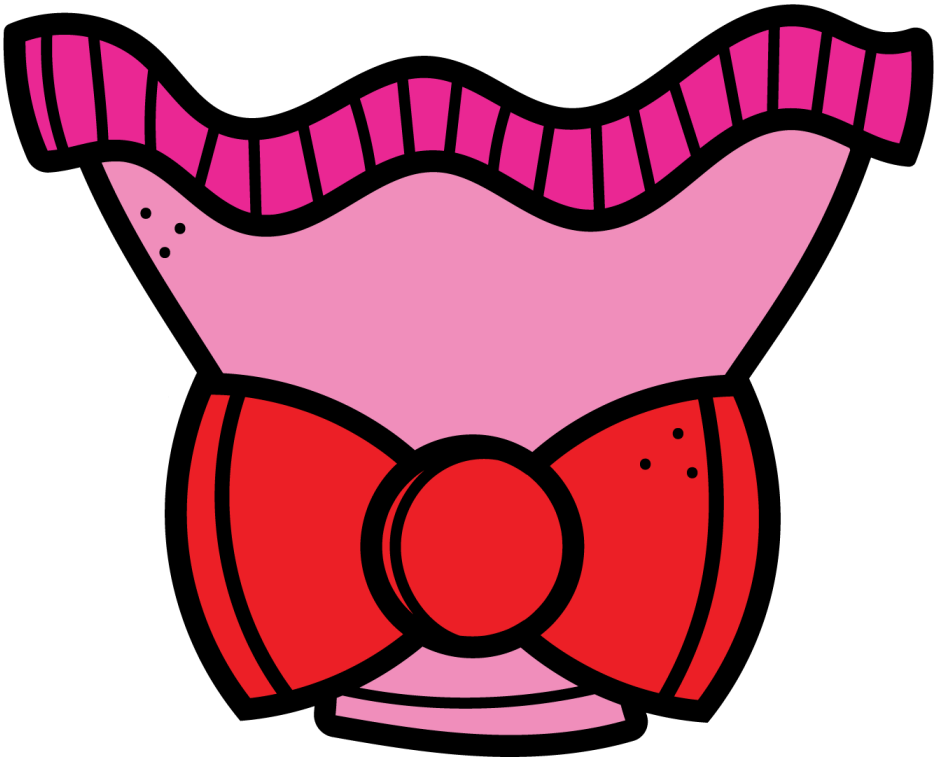

Put the correct number of roses in the bouquet

8 (eight)

Seomra Ranga © Seomra Ranga 2020 www.seomraranga.com

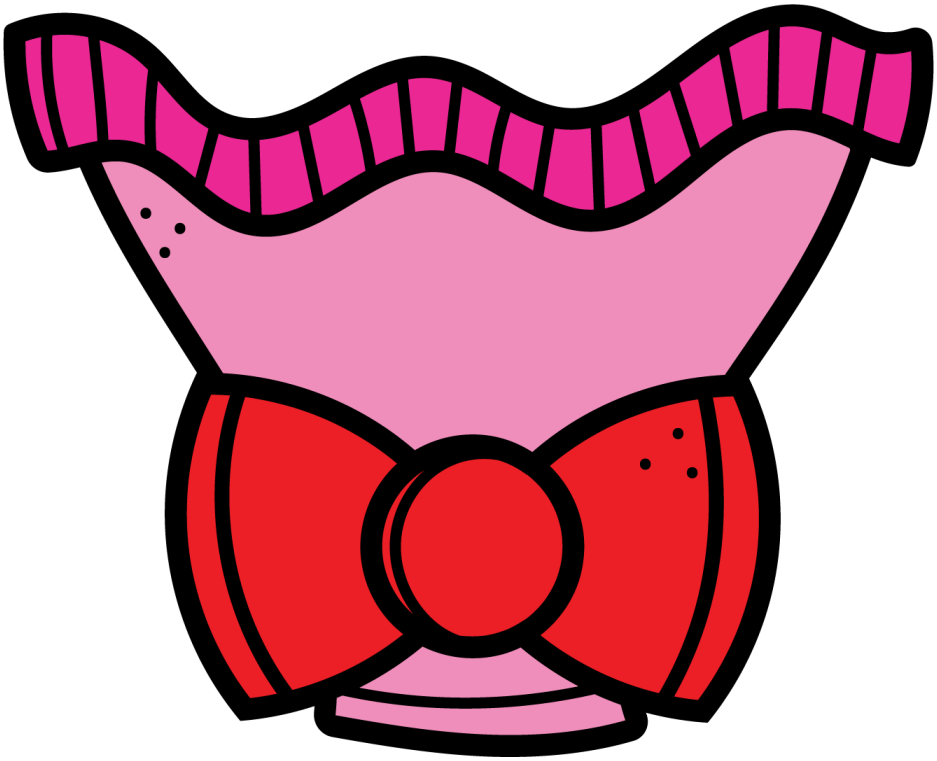

Put the correct number of roses in the bouquet

9 (nine)

Seomra Ranga © Seomra Ranga 2020 www.seomraranga.com

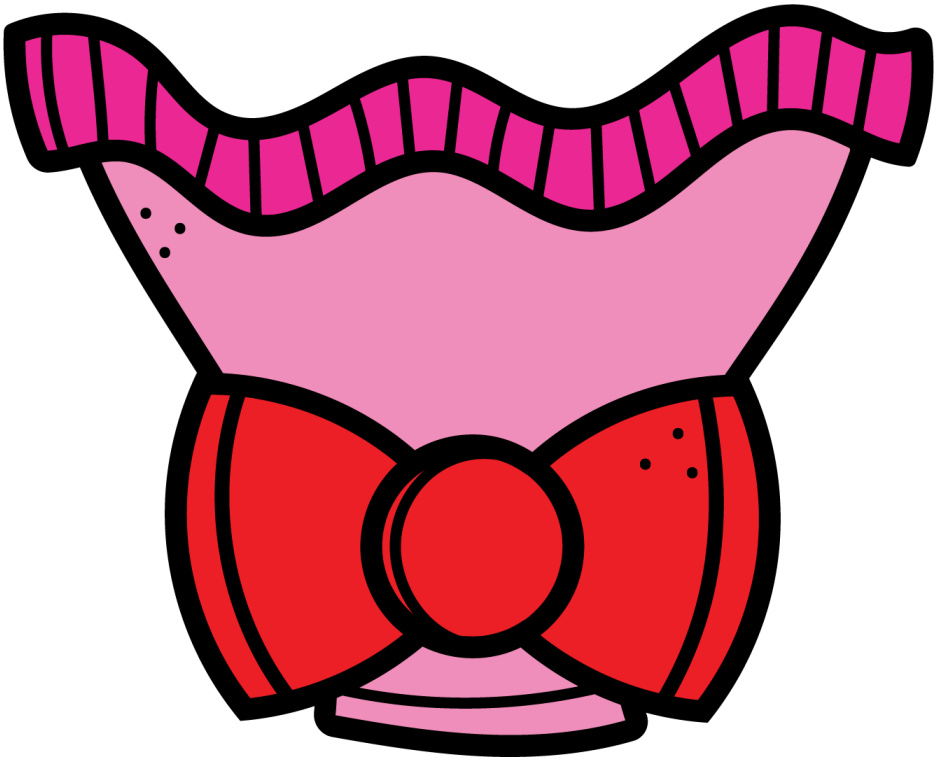

Put the correct number of roses in the bouquet

10 (ten)

Seomra Ranga © Seomra Ranga 2020 www.seomraranga.com

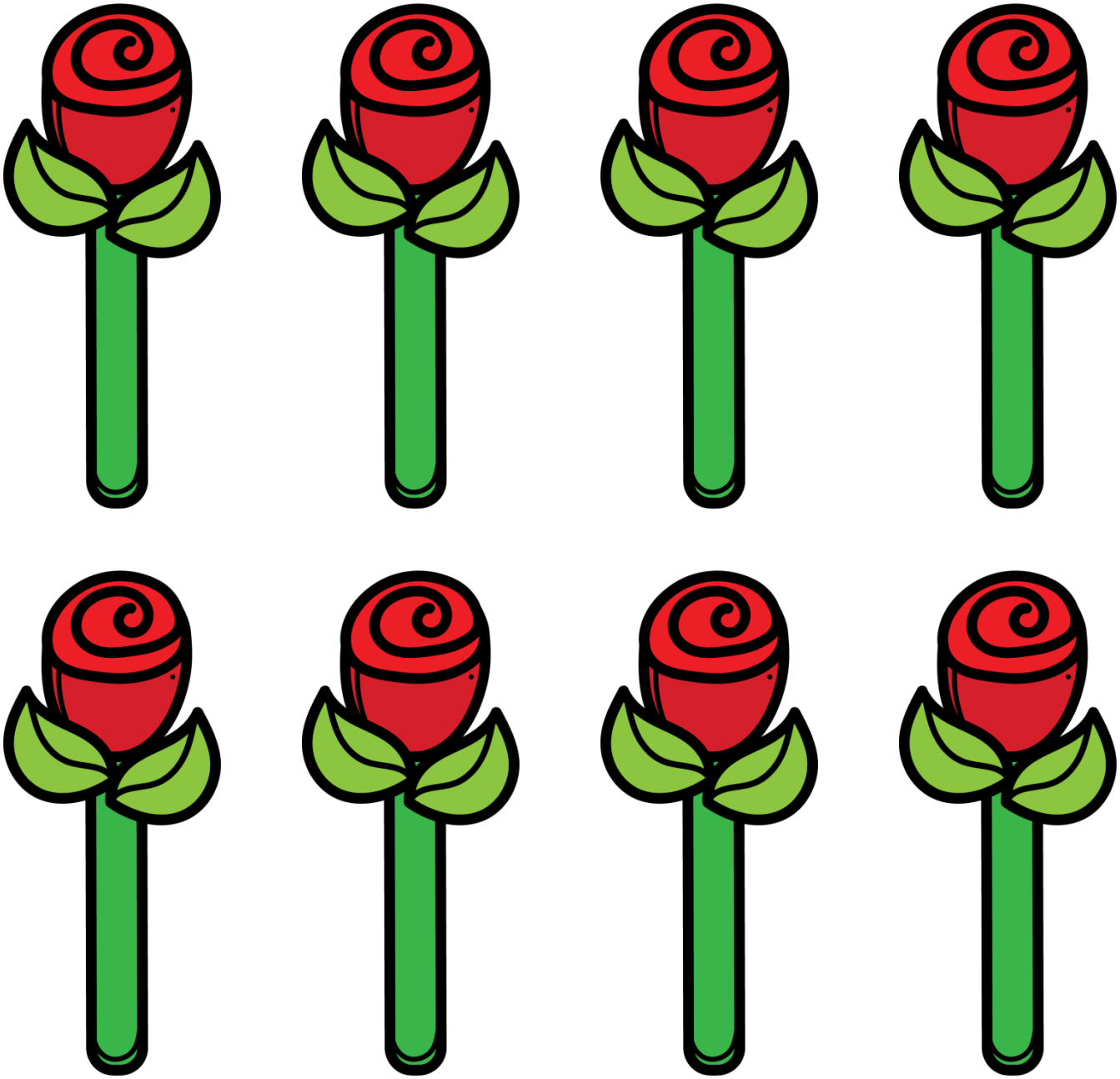

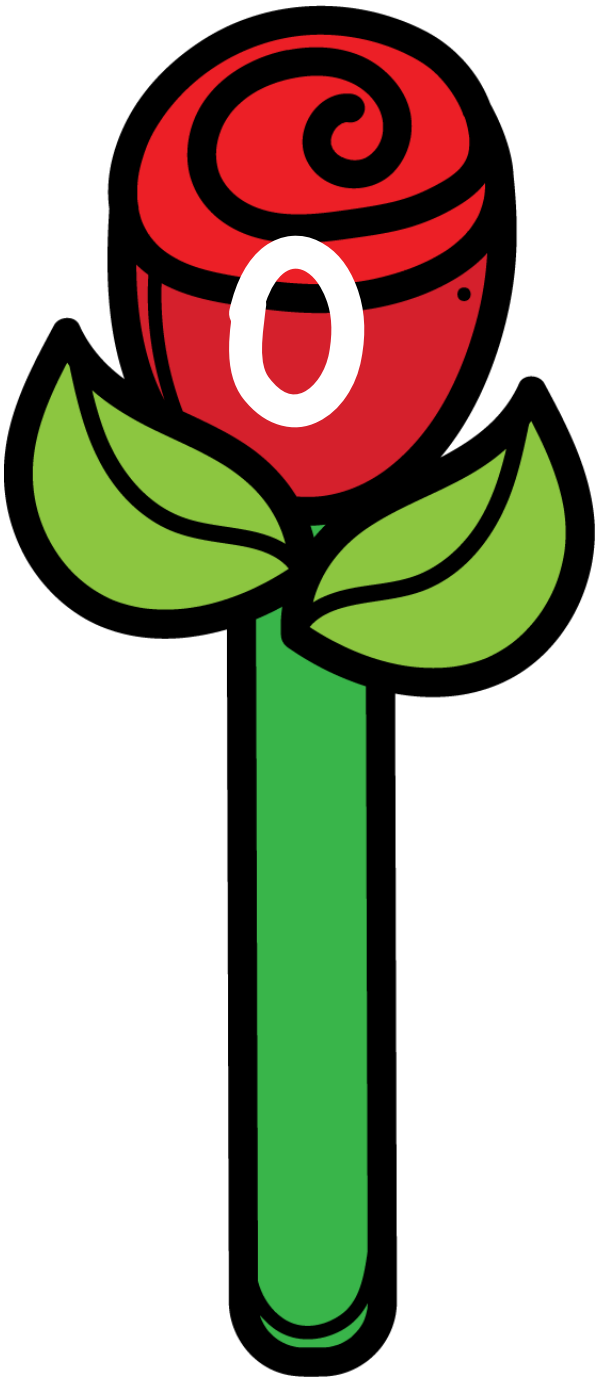
0

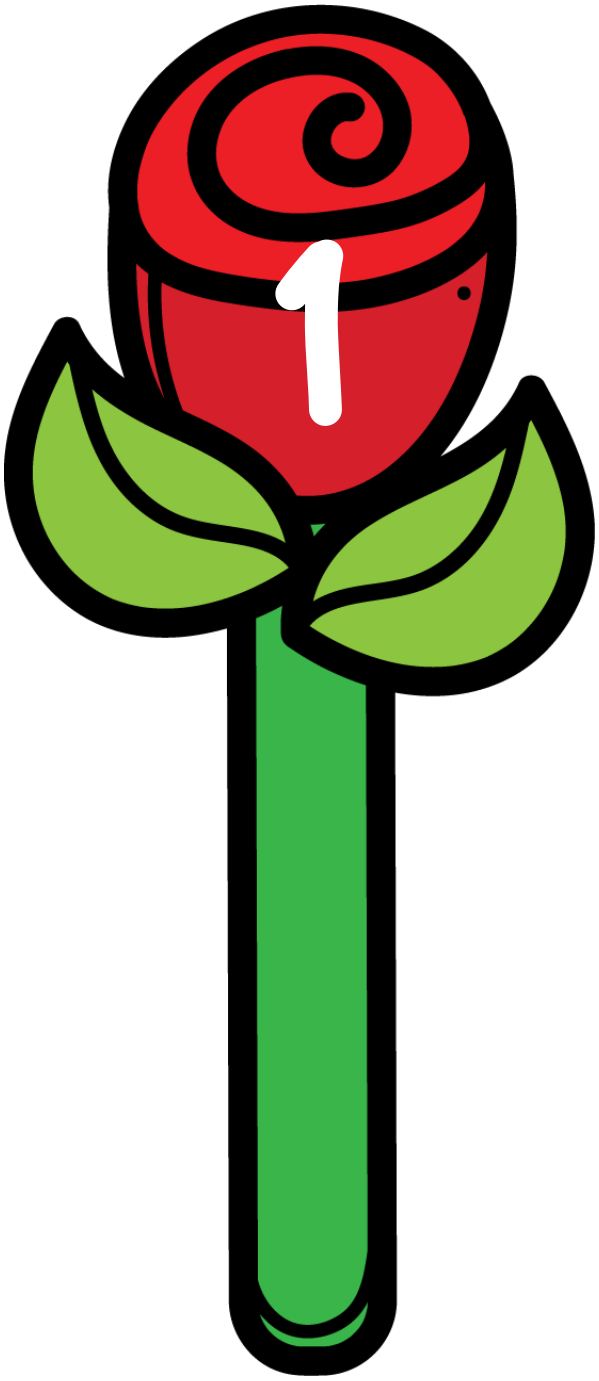
1

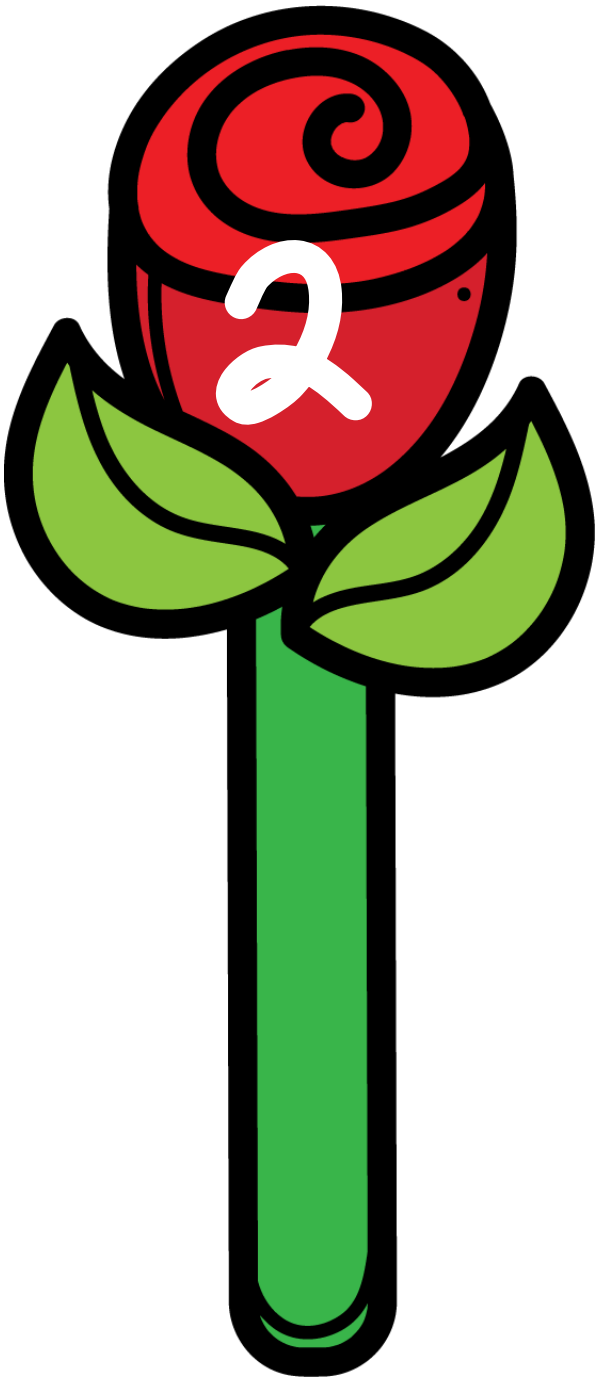
2

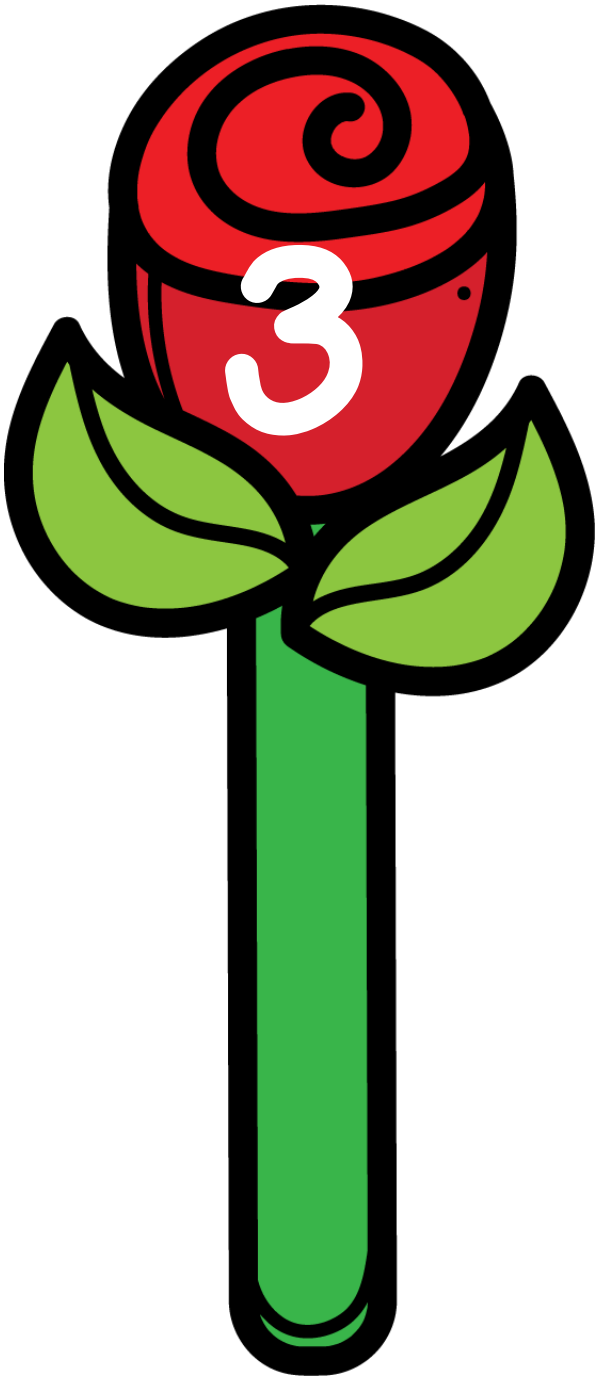
3

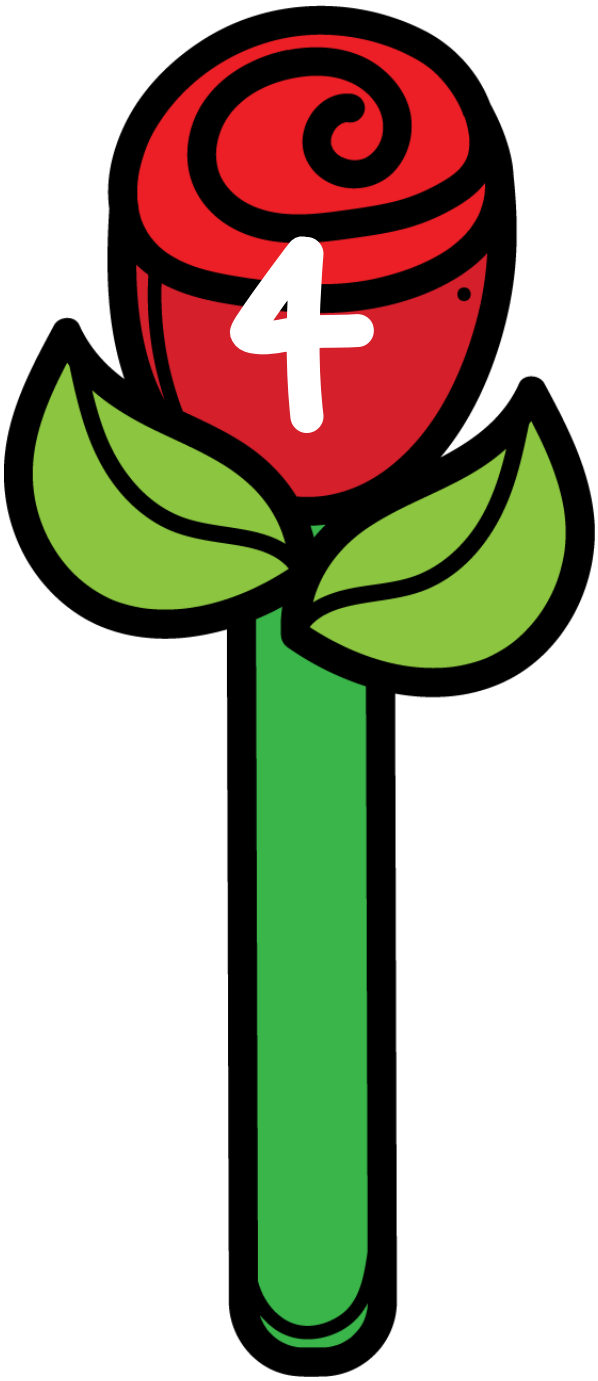
4

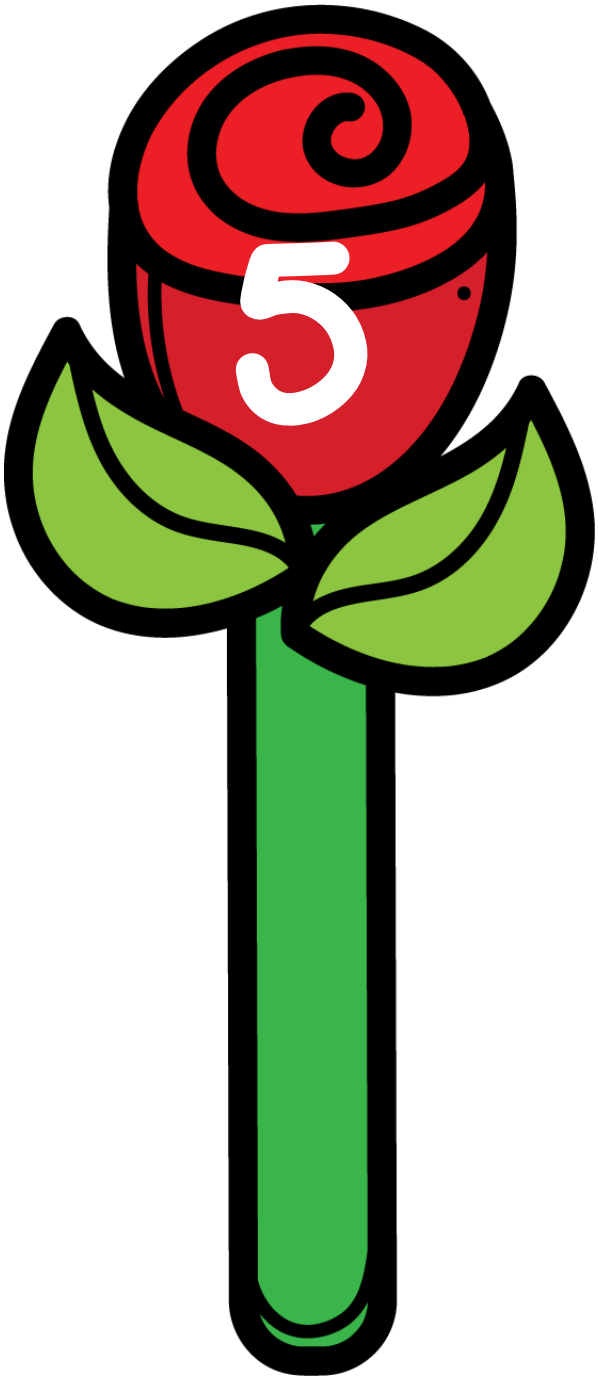
5

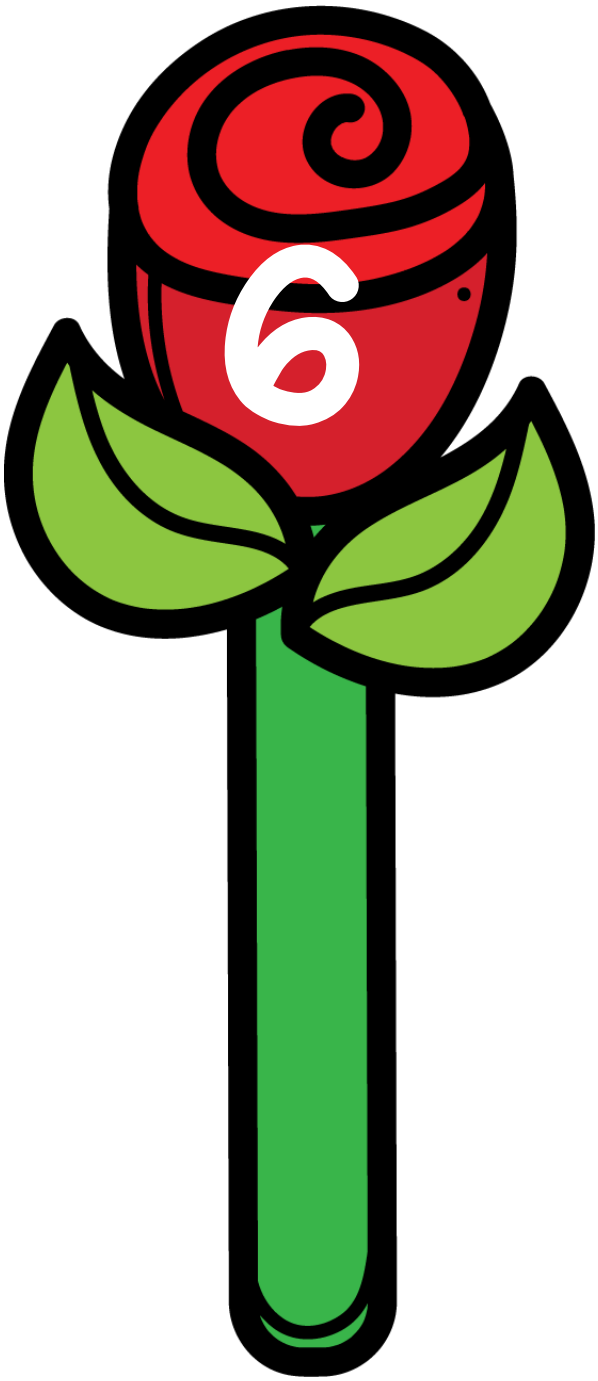
6

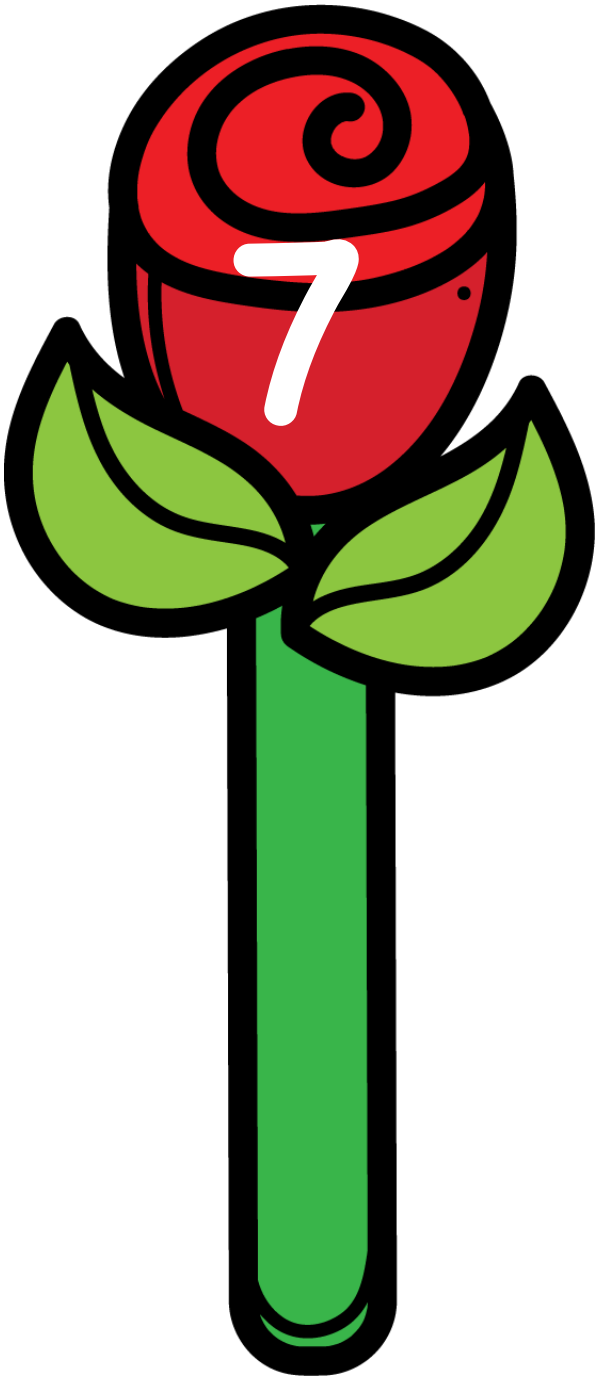
7

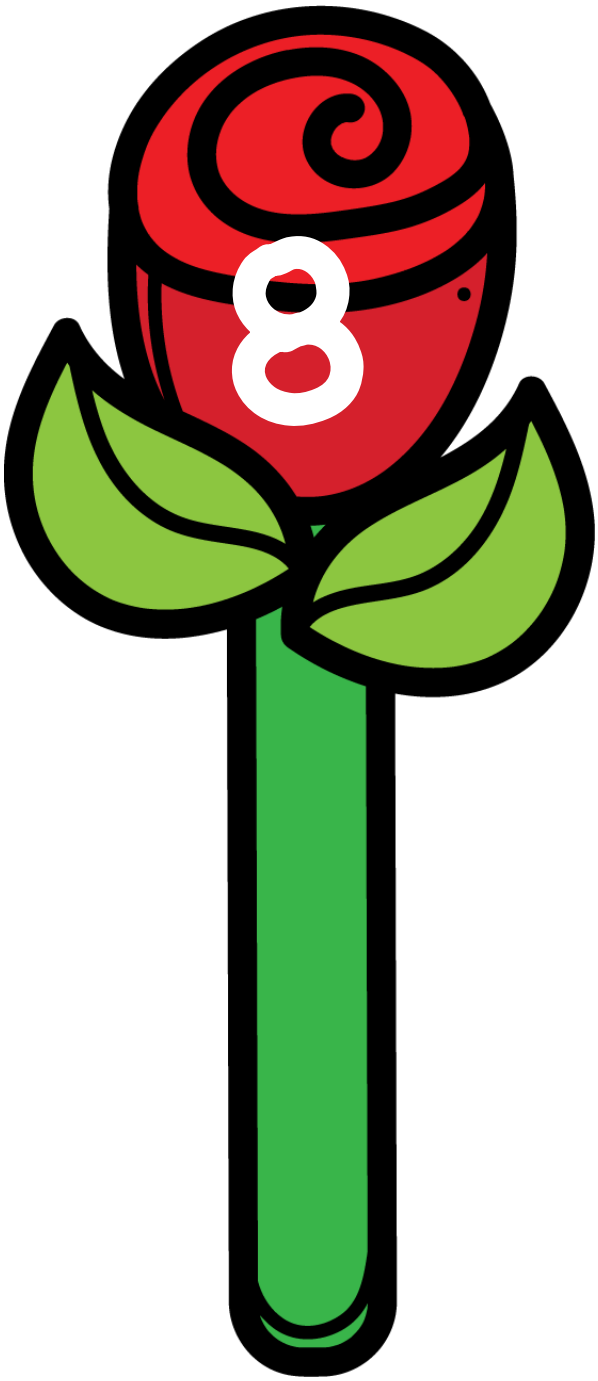
8

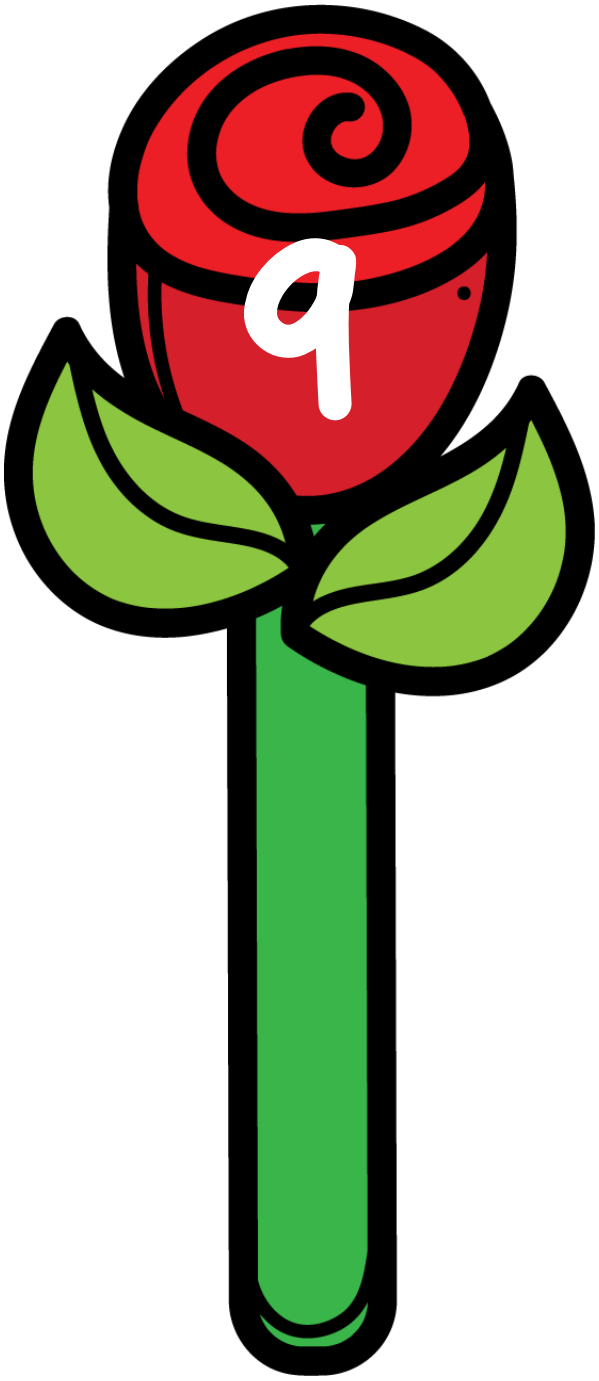
9

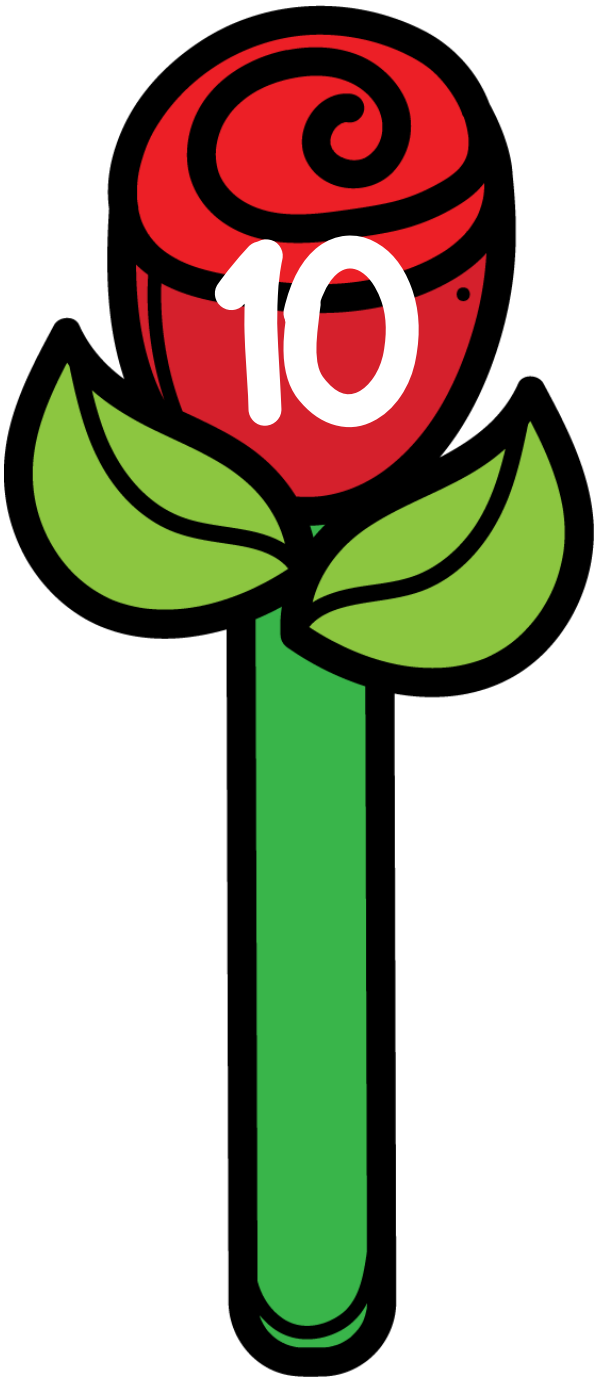
10

Resources used in this file from:

https://www.teacherspayteachers.com/Store/Creating4-The-Classroom

https://www.teacherspayteachers.com/Store/Jax-And-Jake

https://www.teacherspayteachers.com/Store/Hello-Literacy