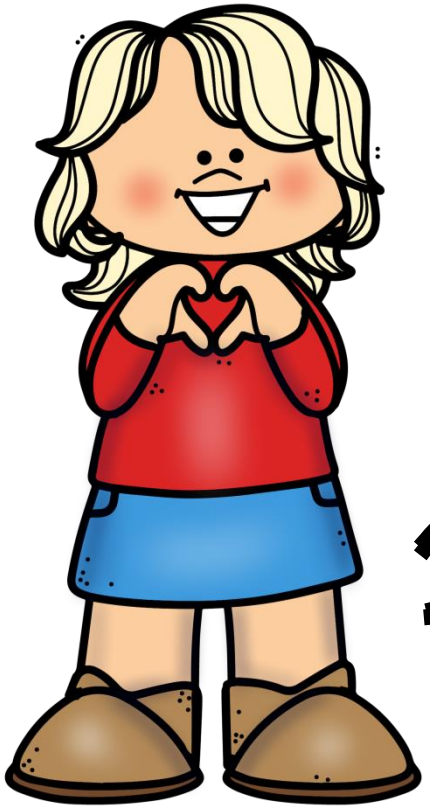

Maths Task Cards

100 Square

No. 2

Seomra Ranga

© Seomra Ranga 2020 www.seomraranga.com

Maths Task Cards

What number is missing in the 100 Square?

12	13	14
22	★	24
32	33	34

Seomra Ranga

© Seomra Ranga 2020 www.seomraranga.com

Maths Task Cards

What number is missing in the 100 Square?

34	35	36
44	★	46
54	55	56

Seomra Ranga

© Seomra Ranga 2020 www.seomraranga.com

Maths Task Cards

What number is missing in the 100 Square?

63	64	65
73	★	75
83	84	85

Seomra Ranga

© Seomra Ranga 2020 www.seomraranga.com

Maths Task Cards

What number is missing in the 100 Square?

76	77	78
86	★	88
96	97	98

Seomra Ranga

© Seomra Ranga 2020 www.seomraranga.com

Maths Task Cards

What number is missing in the 100 Square?

★	3	4
12	13	14
22	23	24

Seomra Ranga

© Seomra Ranga 2020 www.seomraranga.com

Maths Task Cards

What number is missing in the 100 Square?

★	34	35
43	44	45
53	54	55

Seomra Ranga

© Seomra Ranga 2020 www.seomraranga.com

Maths Task Cards

What number is missing in the 100 Square?

★	67	68
76	77	78
86	87	88

Seomra Ranga

© Seomra Ranga 2020 www.seomraranga.com

Maths Task Cards

What number is missing in the 100 Square?

★	48	49
57	58	59
67	68	69

Seomra Ranga

© Seomra Ranga 2020 www.seomraranga.com

Maths Task Cards

What number is missing in the 100 Square?

68	69	70
78	79	80
88	89	★

Seomra Ranga

© Seomra Ranga 2020 www.seomraranga.com

Maths Task Cards

What number is missing in the 100 Square?

55	56	57
65	66	67
75	76	★

Seomra Ranga

© Seomra Ranga 2020 www.seomraranga.com

Maths Task Cards

What number is missing in the 100 Square?

61	62	63
71	72	73
81	82	★

Seomra Ranga

© Seomra Ranga 2020 www.seomraranga.com

Maths Task Cards

What number is missing in the 100 Square?

37	38	39
47	48	49
57	58	★

Seomra Ranga

© Seomra Ranga 2020 www.seomraranga.com

Maths Task Cards

What number is missing in the 100 Square?

11	12	13
21	22	23
★	32	33

Seomra Ranga

© Seomra Ranga 2020 www.seomraranga.com

Maths Task Cards

What number is missing in the 100 Square?

22	23	24
32	33	34
★	43	44

Seomra Ranga

© Seomra Ranga 2020 www.seomraranga.com

Maths Task Cards

What number is missing in the 100 Square?

78	79	80
88	89	90
★	99	100

Seomra Ranga

© Seomra Ranga 2020 www.seomraranga.com

Maths Task Cards

What number is missing in the 100 Square?

35	36	37
45	46	47
★	56	57

Seomra Ranga

© Seomra Ranga 2020 www.seomraranga.com

Maths Task Cards

What number is missing in the 100 Square?

15	16	17
25	26	★
35	36	37

Seomra Ranga

© Seomra Ranga 2020 www.seomraranga.com

Maths Task Cards

What number is missing in the 100 Square?

68	69	70
78	79	★
88	89	90

Seomra Ranga

© Seomra Ranga 2020 www.seomraranga.com

Maths Task Cards

What number is missing in the 100 Square?

51	52	53
61	62	★
71	72	73

Seomra Ranga

© Seomra Ranga 2020 www.seomraranga.com

Maths Task Cards

What number is missing in the 100 Square?

56	57	58
66	67	★
76	77	78

Seomra Ranga

© Seomra Ranga 2020 www.seomraranga.com

Maths Task Cards

What number is missing in the 100 Square?

11	12	13
★	22	23
31	32	33

Seomra Ranga

© Seomra Ranga 2020 www.seomraranga.com

Maths Task Cards

What number is missing in the 100 Square?

4	5	6
★	15	16
24	25	26

Seomra Ranga

© Seomra Ranga 2020 www.seomraranga.com

Maths Task Cards

What number is missing in the 100 Square?

33	34	35
★	44	45
53	54	55

Seomra Ranga

© Seomra Ranga 2020 www.seomraranga.com

Maths Task Cards

What number is missing in the 100 Square?

18	19	20
★	29	30
38	39	40

Seomra Ranga

© Seomra Ranga 2020 www.seomraranga.com

Maths Task Cards

What number is missing in the 100 Square?

18	19	★
28	29	30
38	39	40

Seomra Ranga

© Seomra Ranga 2020 www.seomraranga.com

Maths Task Cards

What number is missing in the 100 Square?

34	35	★
44	45	46
54	55	56

Seomra Ranga

© Seomra Ranga 2020 www.seomraranga.com

Maths Task Cards

What number is missing in the 100 Square?

2	3	★
12	13	14
22	23	24

Seomra Ranga

© Seomra Ranga 2020 www.seomraranga.com

Maths Task Cards

What number is missing in the 100 Square?

47	48	★
57	58	59
67	68	69

Seomra Ranga

© Seomra Ranga 2020 www.seomraranga.com

Maths Task Cards

What number is missing in the 100 Square?

75	76	77
85	86	87
95	★	97

Seomra Ranga

© Seomra Ranga 2020 www.seomraranga.com

Maths Task Cards

What number is missing in the 100 Square?

71	72	73
81	82	83
91	★	93

Seomra Ranga

© Seomra Ranga 2020 www.seomraranga.com

Maths Task Cards

What number is missing in the 100 Square?

31	32	33
41	42	43
51	★	53

Seomra Ranga

© Seomra Ranga 2020 www.seomraranga.com

Maths Task Cards

What number is missing in the 100 Square?

18	19	20
28	29	30
38	★	40

Seomra Ranga

© Seomra Ranga 2020 www.seomraranga.com

Maths Task Cards

What number is missing in the 100 Square?

5	★	7
15	16	17
25	26	27

Seomra Ranga

© Seomra Ranga 2020 www.seomraranga.com

Maths Task Cards

What number is missing in the 100 Square?

7	★	9
17	18	19
27	28	29

Seomra Ranga

© Seomra Ranga 2020 www.seomraranga.com

Maths Task Cards

What number is missing in the 100 Square?

71	★	73
81	82	83
91	92	93

Seomra Ranga

© Seomra Ranga 2020 www.seomraranga.com

Maths Task Cards

What number is missing in the 100 Square?

23	★	25
33	34	35
43	44	45

Seomra Ranga

© Seomra Ranga 2020 www.seomraranga.com

Maths Task Cards

What number is missing in the 100 Square?

11	★	13
21	22	23
31	32	33

Seomra Ranga

© Seomra Ranga 2020 www.seomraranga.com

Maths Task Cards

What number is missing in the 100 Square?

16	★	18
26	27	28
36	37	38

Seomra Ranga

© Seomra Ranga 2020 www.seomraranga.com

Maths Task Cards

What number is missing in the 100 Square?

14	★	16
24	25	26
34	35	36

Seomra Ranga

© Seomra Ranga 2020 www.seomraranga.com

Maths Task Cards

What number is missing in the 100 Square?

78	79	80
★	89	90
98	99	100

Seomra Ranga

© Seomra Ranga 2020 www.seomraranga.com

Maths Task Cards

What number is missing in the 100 Square?

★	52	53
61	62	63
71	72	73

Seomra Ranga

© Seomra Ranga 2020 www.seomraranga.com

Maths Task Cards

What number is missing in the 100 Square?

67	68	69
77	78	79
87	88	★

Seomra Ranga

© Seomra Ranga 2020 www.seomraranga.com

Maths Task Cards

What number is missing in the 100 Square?

17	18	★
27	28	29
37	38	39

Seomra Ranga

© Seomra Ranga 2020 www.seomraranga.com

Maths Task Cards

What number is missing in the 100 Square?

38	39	★
48	49	50
58	59	60

Seomra Ranga

© Seomra Ranga 2020 www.seomraranga.com

Maths Task Cards

What number is missing in the 100 Square?

★	72	73
81	82	83
91	92	93

Seomra Ranga

© Seomra Ranga 2020 www.seomraranga.com

Maths Task Cards

What number is missing in the 100 Square?

72	73	74
82	83	84
92	93	★

Seomra Ranga

© Seomra Ranga 2020 www.seomraranga.com

Maths Task Cards

What number is missing in the 100 Square?

58	59	★
68	69	70
78	79	80

Seomra Ranga

© Seomra Ranga 2020 www.seomraranga.com

Maths Task Cards

What number is missing in the 100 Square?

71	72	73
★	82	83
91	92	93

Seomra Ranga

© Seomra Ranga 2020 www.seomraranga.com

Maths Task Cards

What number is missing in the 100 Square?

★	45	46
54	55	56
64	65	66

Seomra Ranga

© Seomra Ranga 2020 www.seomraranga.com

Maths Task Cards

What number is missing in the 100 Square?

47	48	49
57	58	59
67	68	★

Seomra Ranga

© Seomra Ranga 2020 www.seomraranga.com

Resources used in this file from:

https://www.teacherspayteachers.com/Store/Hello-Literacy

https://www.teacherspayteachers.com/Store/Kb-Konnected

https://www.teacherspayteachers.com/Store/Educlips