Maths Task Cards

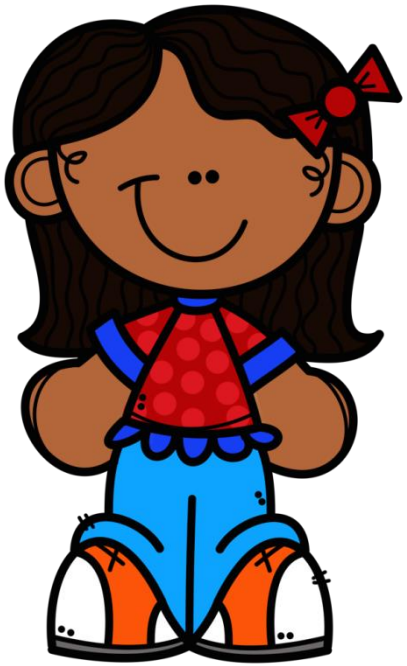

Place Value
(Decimals)

Set 3

Seomra Ranga

© Seomra Ranga 2021 www.seomraranga.com

Maths Task Cards

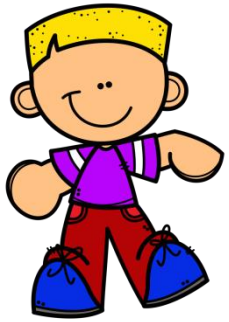

What is the place value of the underlined number?

15.1<u>9</u>9

Seomra Ranga

© Seomra Ranga 2021 www.seomraranga.com

Maths Task Cards

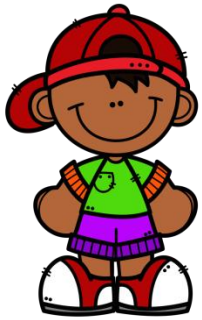

What is the place value of the underlined number?

61.<u>8</u>71

Seomra Ranga

© Seomra Ranga 2021 www.seomraranga.com

Maths Task Cards

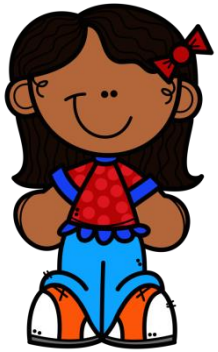

What is the place value of the underlined number?

<u>9</u>4.456

Seomra Ranga

© Seomra Ranga 2021 www.seomraranga.com

Maths Task Cards

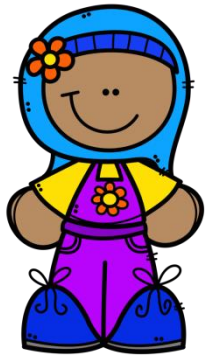

What is the place value of the underlined number?

510.5<u>4</u>

Seomra Ranga

© Seomra Ranga 2021 www.seomraranga.com

Maths Task Cards

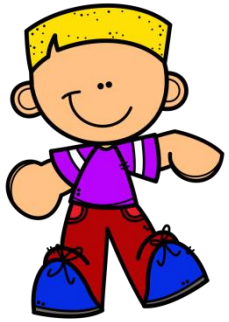

What is the place value of the underlined number?

48.675

Seomra Ranga

© Seomra Ranga 2021 www.seomraranga.com

Maths Task Cards

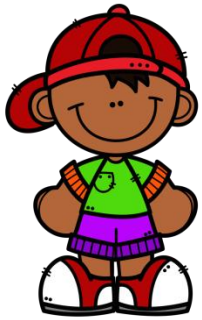

What is the place value of the underlined number?

1537.1

Seomra Ranga

© Seomra Ranga 2021 www.seomraranga.com

Maths Task Cards

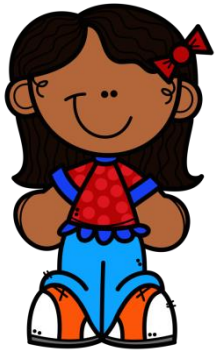

What is the place value of the underlined number?

3.938

Seomra Ranga

© Seomra Ranga 2021 www.seomraranga.com

Maths Task Cards

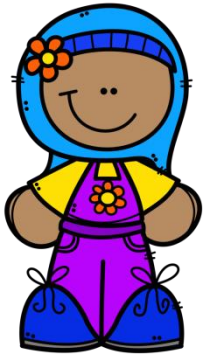

What is the place value of the underlined number?

61.511

Seomra Ranga

© Seomra Ranga 2021 www.seomraranga.com

Maths Task Cards

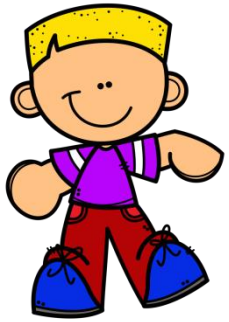

What is the place value of the underlined number?

9.32 16

Seomra Ranga

© Seomra Ranga 2021 www.seomraranga.com

Maths Task Cards

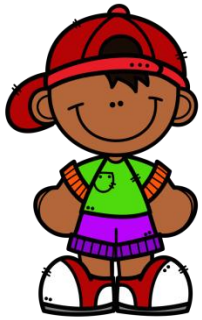

What is the place value of the underlined number?

94.63 1

Seomra Ranga

© Seomra Ranga 2021 www.seomraranga.com

Maths Task Cards

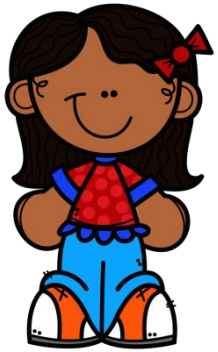

What is the place value of the underlined number?

37.750

Seomra Ranga

© Seomra Ranga 2021 www.seomraranga.com

Maths Task Cards

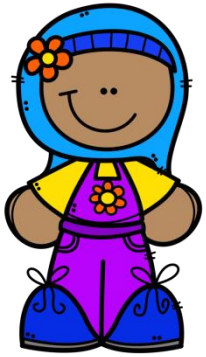

What is the place value of the underlined number?

6 17.87

Seomra Ranga

© Seomra Ranga 2021 www.seomraranga.com

Maths Task Cards

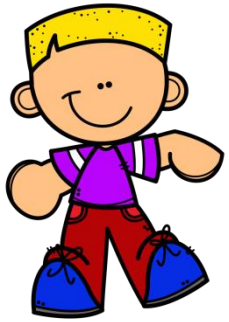

What is the place value of the underlined number?

83.269

Seomra Ranga

© Seomra Ranga 2021 www.seomraranga.com

Maths Task Cards

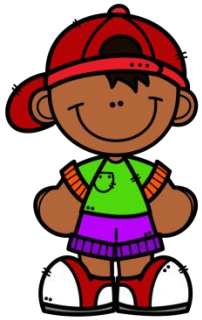

What is the place value of the underlined number?

1.6018

Seomra Ranga

© Seomra Ranga 2021 www.seomraranga.com

Maths Task Cards

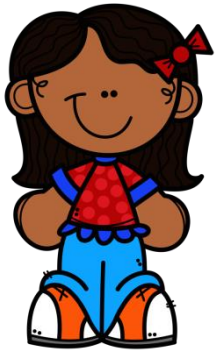

What is the place value of the underlined number?

94.723

Seomra Ranga

© Seomra Ranga 2021 www.seomraranga.com

Maths Task Cards

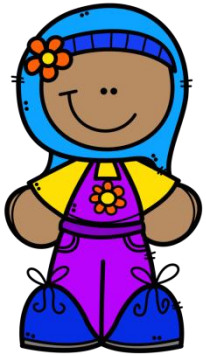

What is the place value of the underlined number?

599.56

Seomra Ranga

© Seomra Ranga 2021 www.seomraranga.com

Maths Task Cards

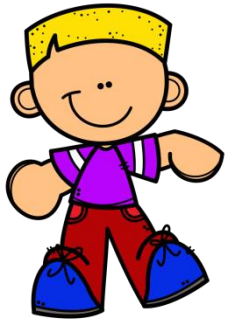

What is the place value of the underlined number?

4<u>8</u>7.69

Seomra Ranga

© Seomra Ranga 2021 www.seomraranga.com

Maths Task Cards

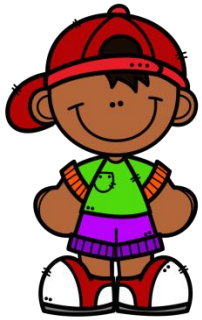

What is the place value of the underlined number?

<u>4</u>858.9

Seomra Ranga

© Seomra Ranga 2021 www.seomraranga.com

Maths Task Cards

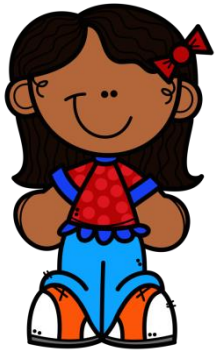

What is the place value of the underlined number?

84.0<u>8</u>1

Seomra Ranga

© Seomra Ranga 2021 www.seomraranga.com

Maths Task Cards

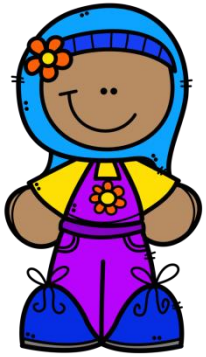

What is the place value of the underlined number?

61.60<u>6</u>

Seomra Ranga

© Seomra Ranga 2021 www.seomraranga.com

Maths Task Cards

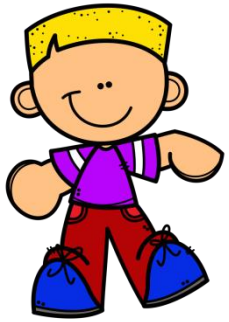

What is the place value of the underlined number?

16.101

Seomra Ranga

© Seomra Ranga 2021 www.seomraranga.com

Maths Task Cards

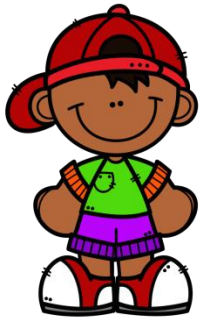

What is the place value of the underlined number?

151.00

Seomra Ranga

© Seomra Ranga 2021 www.seomraranga.com

Maths Task Cards

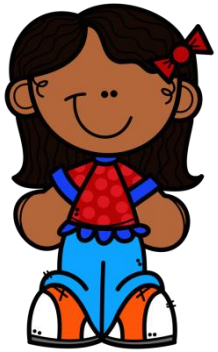

What is the place value of the underlined number?

1.5910

Seomra Ranga

© Seomra Ranga 2021 www.seomraranga.com

Maths Task Cards

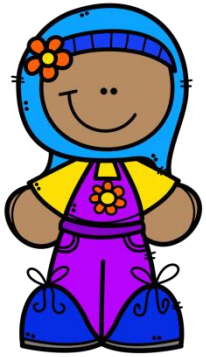

What is the place value of the underlined number?

83.714

Seomra Ranga

© Seomra Ranga 2021 www.seomraranga.com

Maths Task Cards

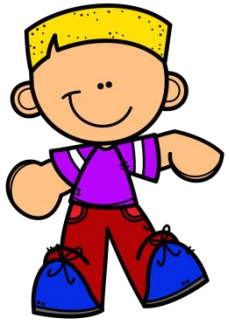

What is the place value of the underlined number?

945.45

Seomra Ranga

© Seomra Ranga 2021 www.seomraranga.com

Maths Task Cards

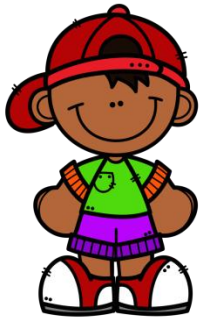

What is the place value of the underlined number?

155.54

Seomra Ranga

© Seomra Ranga 2021 www.seomraranga.com

Maths Task Cards

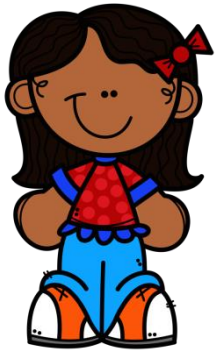

What is the place value of the underlined number?

94.909

Seomra Ranga

© Seomra Ranga 2021 www.seomraranga.com

Maths Task Cards

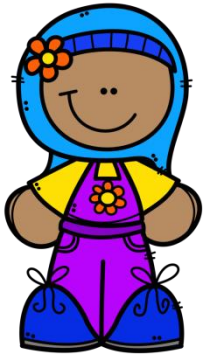

What is the place value of the underlined number?

48.496

Seomra Ranga

© Seomra Ranga 2021 www.seomraranga.com

Maths Task Cards

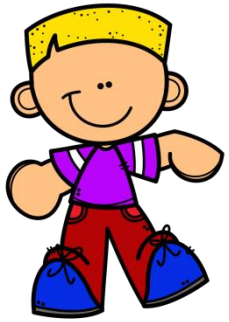

What is the place value of the underlined number?

73.0<u>7</u>2

Seomra Ranga

© Seomra Ranga 2021 www.seomraranga.com

Maths Task Cards

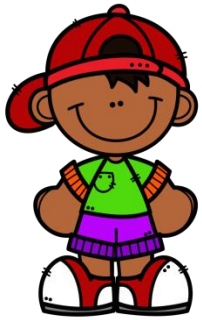

What is the place value of the underlined number?

1<u>5</u>.287

Seomra Ranga

© Seomra Ranga 2021 www.seomraranga.com

Maths Task Cards

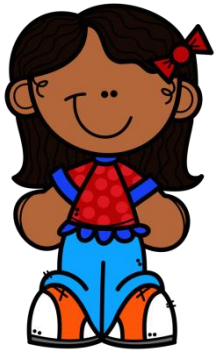

What is the place value of the underlined number?

<u>2</u>.2119

Seomra Ranga

© Seomra Ranga 2021 www.seomraranga.com

Maths Task Cards

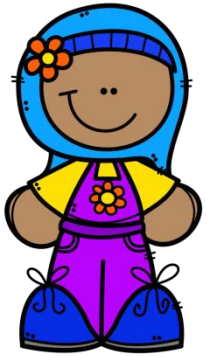

What is the place value of the underlined number?

614.2<u>9</u>

Seomra Ranga

© Seomra Ranga 2021 www.seomraranga.com

Maths Task Cards

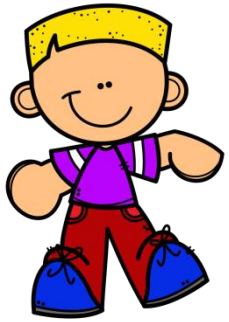

What is the place value of the underlined number?

15.642

Seomra Ranga

© Seomra Ranga 2021 www.seomraranga.com

Maths Task Cards

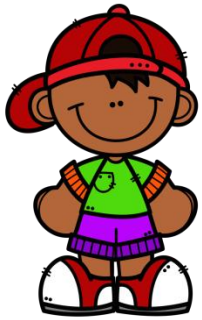

What is the place value of the underlined number?

376.64

Seomra Ranga

© Seomra Ranga 2021 www.seomraranga.com

Maths Task Cards

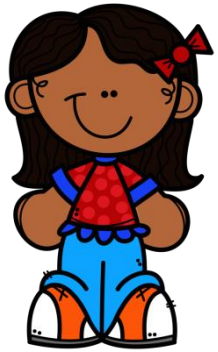

What is the place value of the underlined number?

6124.1

Seomra Ranga

© Seomra Ranga 2021 www.seomraranga.com

Maths Task Cards

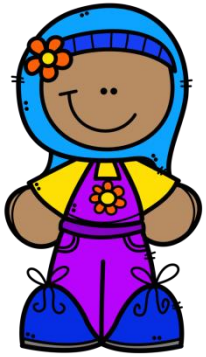

What is the place value of the underlined number?

154.65

Seomra Ranga

© Seomra Ranga 2021 www.seomraranga.com

Maths Task Cards

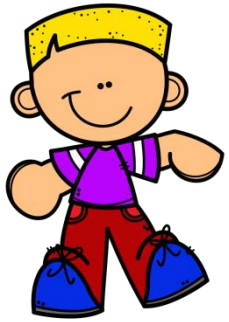

What is the place value of the underlined number?

9<u>4</u>2.78

Seomra Ranga

© Seomra Ranga 2021 www.seomraranga.com

Maths Task Cards

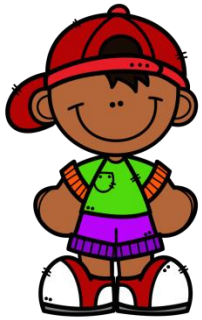

What is the place value of the underlined number?

0.98<u>3</u>

Seomra Ranga

© Seomra Ranga 2021 www.seomraranga.com

Maths Task Cards

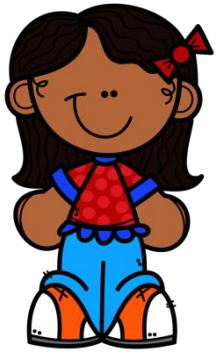

What is the place value of the underlined number?

7.2<u>7</u>93

Seomra Ranga

© Seomra Ranga 2021 www.seomraranga.com

Maths Task Cards

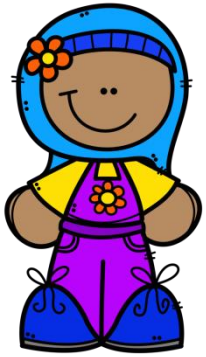

What is the place value of the underlined number?

2<u>6</u>.474

Seomra Ranga

© Seomra Ranga 2021 www.seomraranga.com

Maths Task Cards

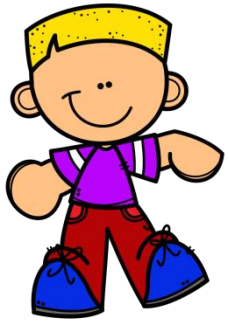

What is the place value of the underlined number?

94.186

Seomra Ranga

© Seomra Ranga 2021 www.seomraranga.com

Maths Task Cards

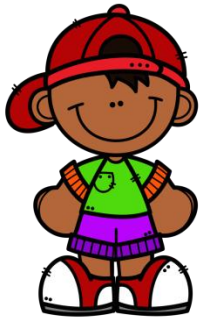

What is the place value of the underlined number?

3.7397

Seomra Ranga

© Seomra Ranga 2021 www.seomraranga.com

Maths Task Cards

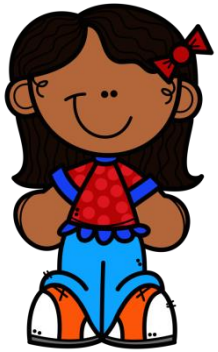

What is the place value of the underlined number?

26.929

Seomra Ranga

© Seomra Ranga 2021 www.seomraranga.com

Maths Task Cards

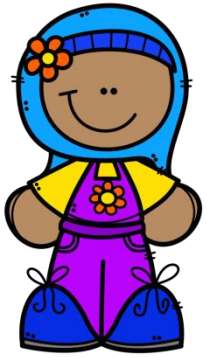

What is the place value of the underlined number?

83.620

Seomra Ranga

© Seomra Ranga 2021 www.seomraranga.com

Maths Task Cards

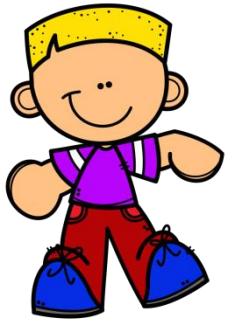

What is the place value of the underlined number?

72.438

Seomra Ranga

© Seomra Ranga 2021 www.seomraranga.com

Maths Task Cards

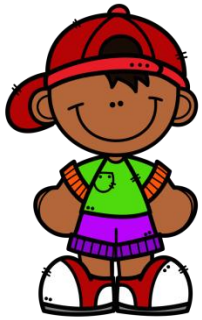

What is the place value of the underlined number?

2665.3

Seomra Ranga

© Seomra Ranga 2021 www.seomraranga.com

Maths Task Cards

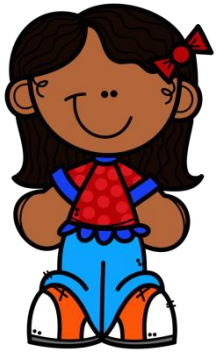

What is the place value of the underlined number?

8.3359

Seomra Ranga

© Seomra Ranga 2021 www.seomraranga.com

Maths Task Cards

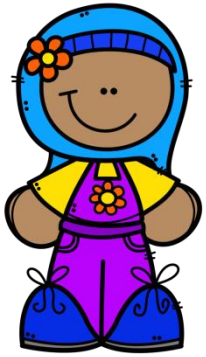

What is the place value of the underlined number?

5514.2

Seomra Ranga

© Seomra Ranga 2021 www.seomraranga.com

Maths Task Cards

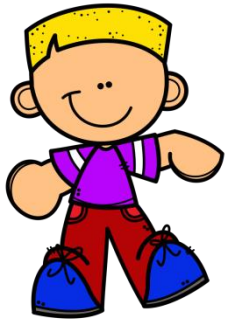

What is the place value of the underlined number?

4904.5

Seomra Ranga

© Seomra Ranga 2021 www.seomraranga.com

Maths Task Cards

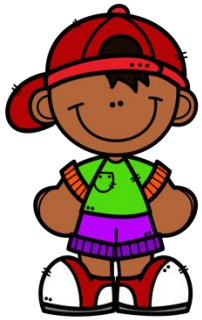

What is the place value of the underlined number?

72.250

Seomra Ranga

© Seomra Ranga 2021 www.seomraranga.com

Maths Task Cards

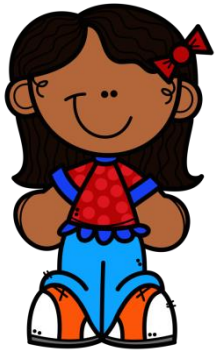

What is the place value of the underlined number?

59.860

Seomra Ranga

© Seomra Ranga 2021 www.seomraranga.com

Maths Task Cards

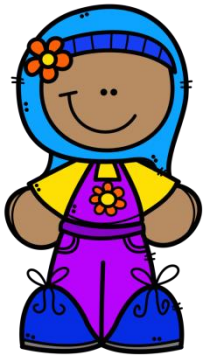

What is the place value of the underlined number?

7.2882

Seomra Ranga

© Seomra Ranga 2021 www.seomraranga.com

Maths Task Cards

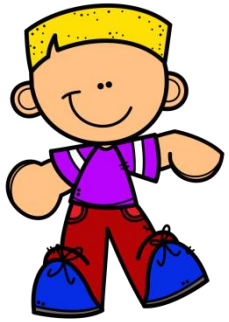

What is the place value of the underlined number?

94.991

Seomra Ranga

© Seomra Ranga 2021 www.seomraranga.com

Maths Task Cards

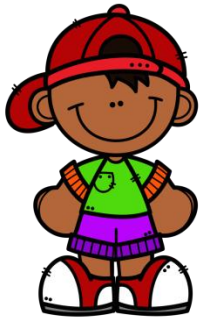

What is the place value of the underlined number?

37.576

Seomra Ranga

© Seomra Ranga 2021 www.seomraranga.com

Maths Task Cards

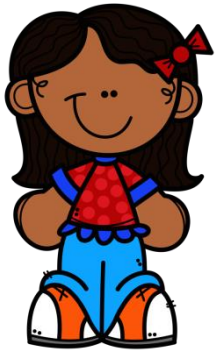

What is the place value of the underlined number?

2683.7

Seomra Ranga

© Seomra Ranga 2021 www.seomraranga.com

Maths Task Cards

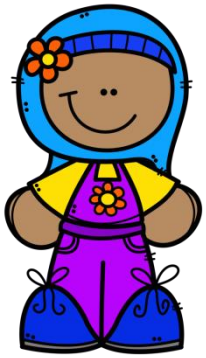

What is the place value of the underlined number?

83,533.0

Seomra Ranga

© Seomra Ranga 2021 www.seomraranga.com

Maths Task Cards

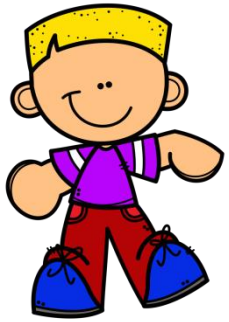

What is the place value of the underlined number?

72.348

Seomra Ranga

© Seomra Ranga 2021 www.seomraranga.com

Maths Task Cards

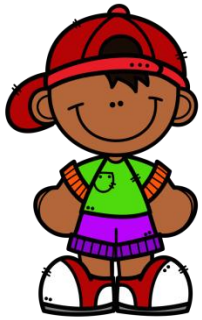

What is the place value of the underlined number?

0.2312

Seomra Ranga

© Seomra Ranga 2021 www.seomraranga.com

Maths Task Cards

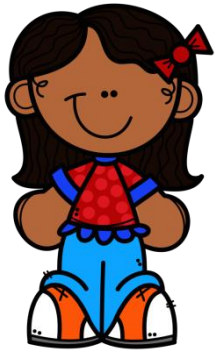

What is the place value of the underlined number?

0.1848

Seomra Ranga

© Seomra Ranga 2021 www.seomraranga.com

Maths Task Cards

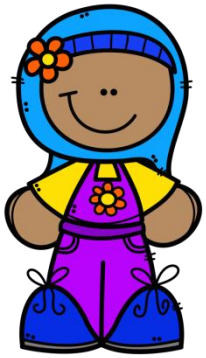

What is the place value of the underlined number?

267.41

Seomra Ranga

© Seomra Ranga 2021 www.seomraranga.com

Maths Task Cards

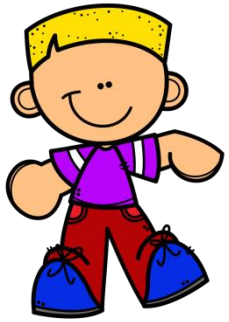

What is the place value of the underlined number?

61.15<u>3</u>

Seomra Ranga

© Seomra Ranga 2021 www.seomraranga.com

Maths Task Cards

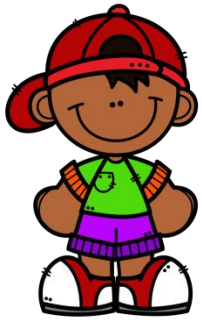

What is the place value of the underlined number?

7<u>2</u>7.07

Seomra Ranga

© Seomra Ranga 2021 www.seomraranga.com

Maths Task Cards

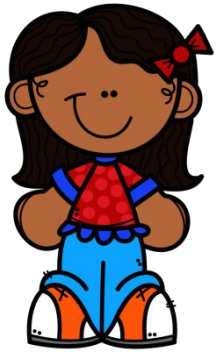

What is the place value of the underlined number?

<u>5</u>95.95

Seomra Ranga

© Seomra Ranga 2021 www.seomraranga.com

Maths Task Cards

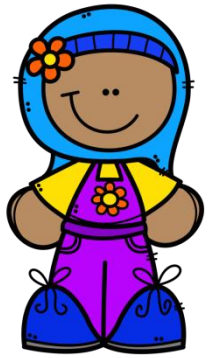

What is the place value of the underlined number?

0.1<u>2</u>98

Seomra Ranga

© Seomra Ranga 2021 www.seomraranga.com

Maths Task Cards

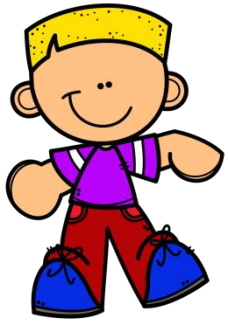

What is the place value of the underlined number?

95.090

Seomra Ranga

© Seomra Ranga 2021 www.seomraranga.com

Maths Task Cards

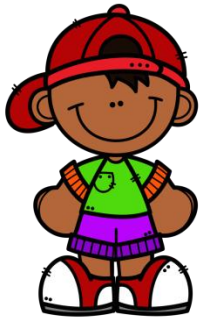

What is the place value of the underlined number?

59.505

Seomra Ranga

© Seomra Ranga 2021 www.seomraranga.com

Maths Task Cards

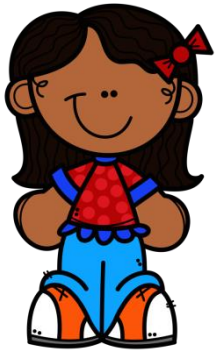

What is the place value of the underlined number?

72.974

Seomra Ranga

© Seomra Ranga 2021 www.seomraranga.com

Maths Task Cards

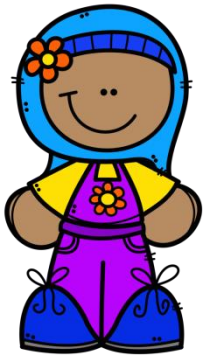

What is the place value of the underlined number?

48.859

Seomra Ranga

© Seomra Ranga 2021 www.seomraranga.com

Maths Task Cards

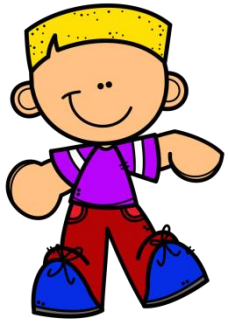

What is the place value of the underlined number?

83.447

Seomra Ranga

© Seomra Ranga 2021 www.seomraranga.com

Maths Task Cards

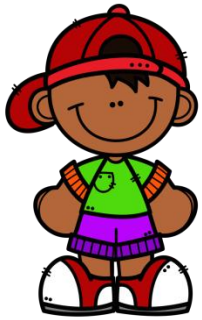

What is the place value of the underlined number?

9.4360

Seomra Ranga

© Seomra Ranga 2021 www.seomraranga.com

Maths Task Cards

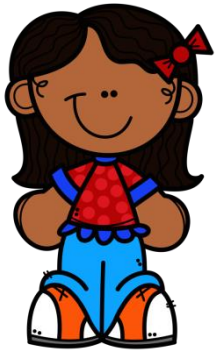

What is the place value of the underlined number?

37.483

Seomra Ranga

© Seomra Ranga 2021 www.seomraranga.com

Maths Task Cards

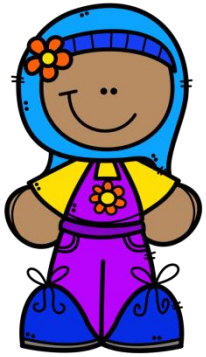

What is the place value of the underlined number?

263.82

Seomra Ranga

© Seomra Ranga 2021 www.seomraranga.com

Maths Task Cards

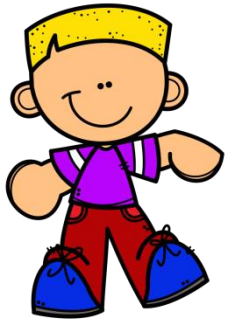

What is the place value of the underlined number?

6.20<u>6</u>3

Seomra Ranga

© Seomra Ranga 2021 www.seomraranga.com

Maths Task Cards

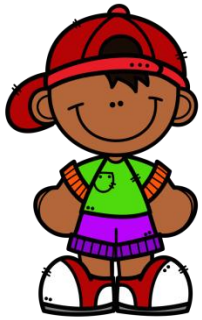

What is the place value of the underlined number?

0.0<u>0</u>36

Seomra Ranga

© Seomra Ranga 2021 www.seomraranga.com

Maths Task Cards

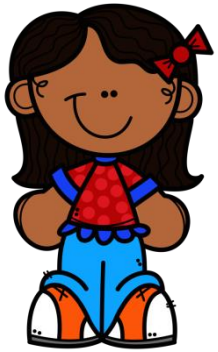

What is the place value of the underlined number?

<u>4</u>4.131

Seomra Ranga

© Seomra Ranga 2021 www.seomraranga.com

Maths Task Cards

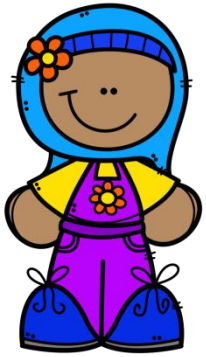

What is the place value of the underlined number?

597.7<u>8</u>

Seomra Ranga

© Seomra Ranga 2021 www.seomraranga.com

Maths Task Cards

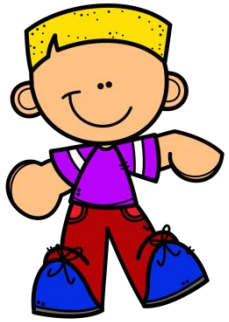

What is the place value of the underlined number?

83.175

Seomra Ranga

© Seomra Ranga 2021 www.seomraranga.com

Maths Task Cards

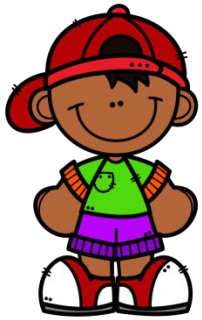

What is the place value of the underlined number?

0.61694

Seomra Ranga

© Seomra Ranga 2021 www.seomraranga.com

Maths Task Cards

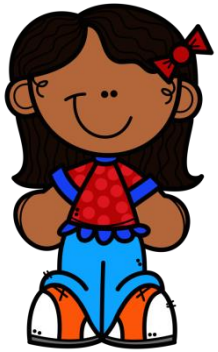

What is the place value of the underlined number?

2.7027

Seomra Ranga

© Seomra Ranga 2021 www.seomraranga.com

Maths Task Cards

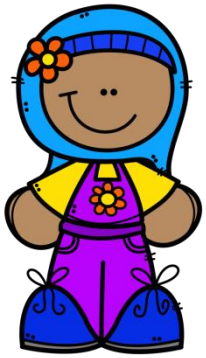

What is the place value of the underlined number?

5.9410

Seomra Ranga

© Seomra Ranga 2021 www.seomraranga.com

Maths Task Cards

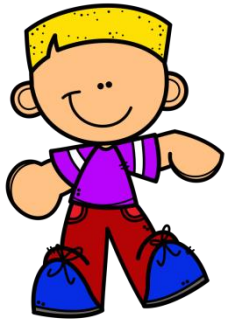

What is the place value of the underlined number?

26.5<u>6</u>7

Seomra Ranga

© Seomra Ranga 2021 www.seomraranga.com

Maths Task Cards

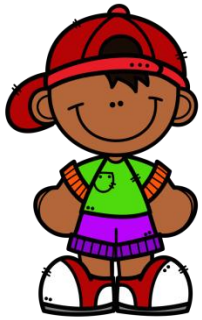

What is the place value of the underlined number?

59.<u>6</u>86

Seomra Ranga

© Seomra Ranga 2021 www.seomraranga.com

Maths Task Cards

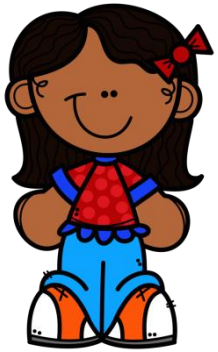

What is the place value of the underlined number?

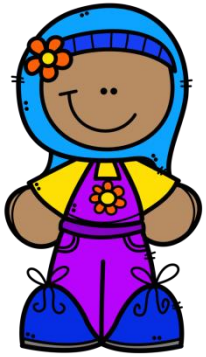

4<u>8</u>40.4

Seomra Ranga

© Seomra Ranga 2021 www.seomraranga.com

Maths Task Cards

What is the place value of the underlined number?

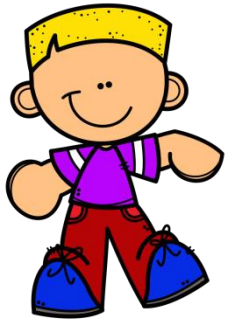

72 16.<u>4</u>

Seomra Ranga

© Seomra Ranga 2021 www.seomraranga.com

Maths Task Cards

What is the place value of the underlined number?

3.

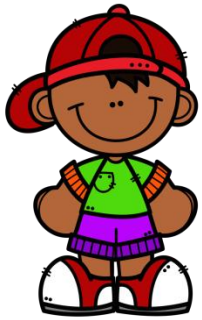

72 14

Seomra Ranga

© Seomra Ranga 2021 www.seomraranga.com

Maths Task Cards

What is the place value of the underlined number?

158.26

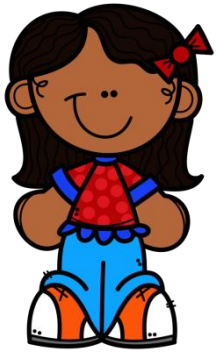

Seomra Ranga

© Seomra Ranga 2021 www.seomraranga.com

Maths Task Cards

What is the place value of the underlined number?

94.8 15

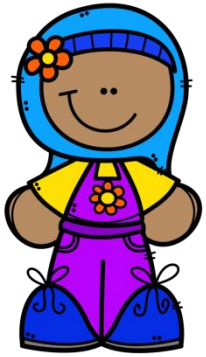

Seomra Ranga

© Seomra Ranga 2021 www.seomraranga.com

Maths Task Cards

What is the place value of the underlined number?

61.965

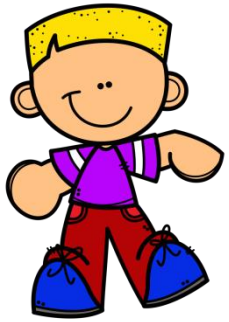

Seomra Ranga

© Seomra Ranga 2021 www.seomraranga.com

Maths Task Cards

What is the place value of the underlined number?

8<u>3</u>8.92

Seomra Ranga

© Seomra Ranga 2021 www.seomraranga.com

Maths Task Cards

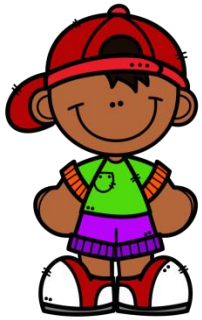

What is the place value of the underlined number?

1.5<u>7</u>32

Seomra Ranga

© Seomra Ranga 2021 www.seomraranga.com

Maths Task Cards

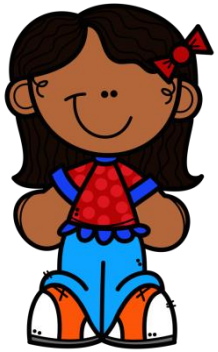

What is the place value of the underlined number?

7252.<u>2</u>

Seomra Ranga

© Seomra Ranga 2021 www.seomraranga.com

Maths Task Cards

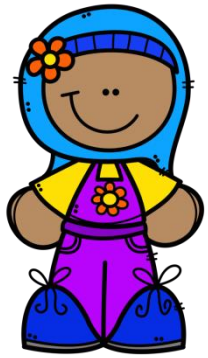

What is the place value of the underlined number?

3.73<u>0</u>3

Seomra Ranga

© Seomra Ranga 2021 www.seomraranga.com

Maths Task Cards

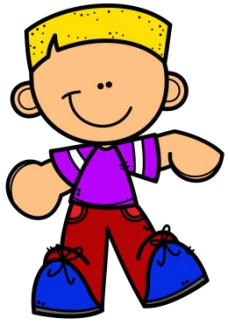

What is the place value of the underlined number?

48.9<u>4</u>7

Seomra Ranga

© Seomra Ranga 2021 www.seomraranga.com

Maths Task Cards

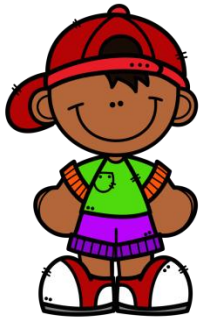

What is the place value of the underlined number?

2<u>6</u>2.02

Seomra Ranga

© Seomra Ranga 2021 www.seomraranga.com

Maths Task Cards

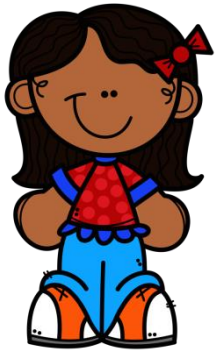

What is the place value of the underlined number?

<u>6</u>133.7

Seomra Ranga

© Seomra Ranga 2021 www.seomraranga.com

Maths Task Cards

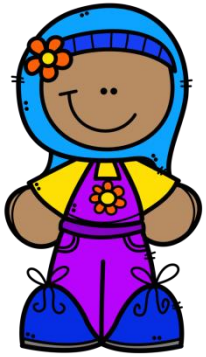

What is the place value of the underlined number?

33.<u>1</u>20

Seomra Ranga

© Seomra Ranga 2021 www.seomraranga.com

Maths Task Cards

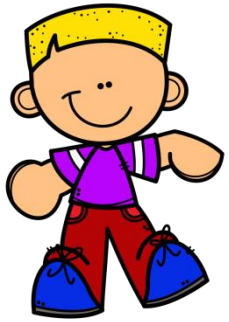

What is the place value of the underlined number?

7.26 1<u>8</u>

Seomra Ranga

© Seomra Ranga 2021 www.seomraranga.com

Maths Task Cards

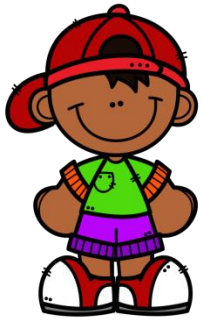

What is the place value of the underlined number?

4.<u>2</u>2 13

Seomra Ranga

© Seomra Ranga 2021 www.seomraranga.com

Maths Task Cards

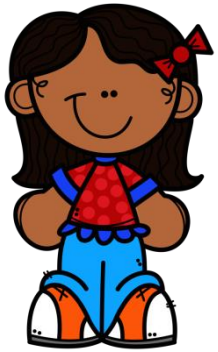

What is the place value of the underlined number?

<u>8</u>38.08

Seomra Ranga

© Seomra Ranga 2021 www.seomraranga.com

Maths Task Cards

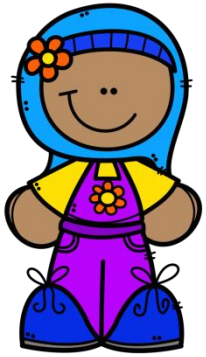

What is the place value of the underlined number?

4.83 <u>1</u>5

Seomra Ranga

© Seomra Ranga 2021 www.seomraranga.com

Resources used in this file from:

https://www.teacherspayteachers.com/Store/Hello-Literacy

https://www.teacherspayteachers.com/Store/Jax-And-Jake

https://www.teacherspayteachers.com/Store/Krista-Wallden-Creative-Clips